EVE VÄRV

MATEMAATIKA TÖÖRAAMAT

1. KLASSILE

2. OSA

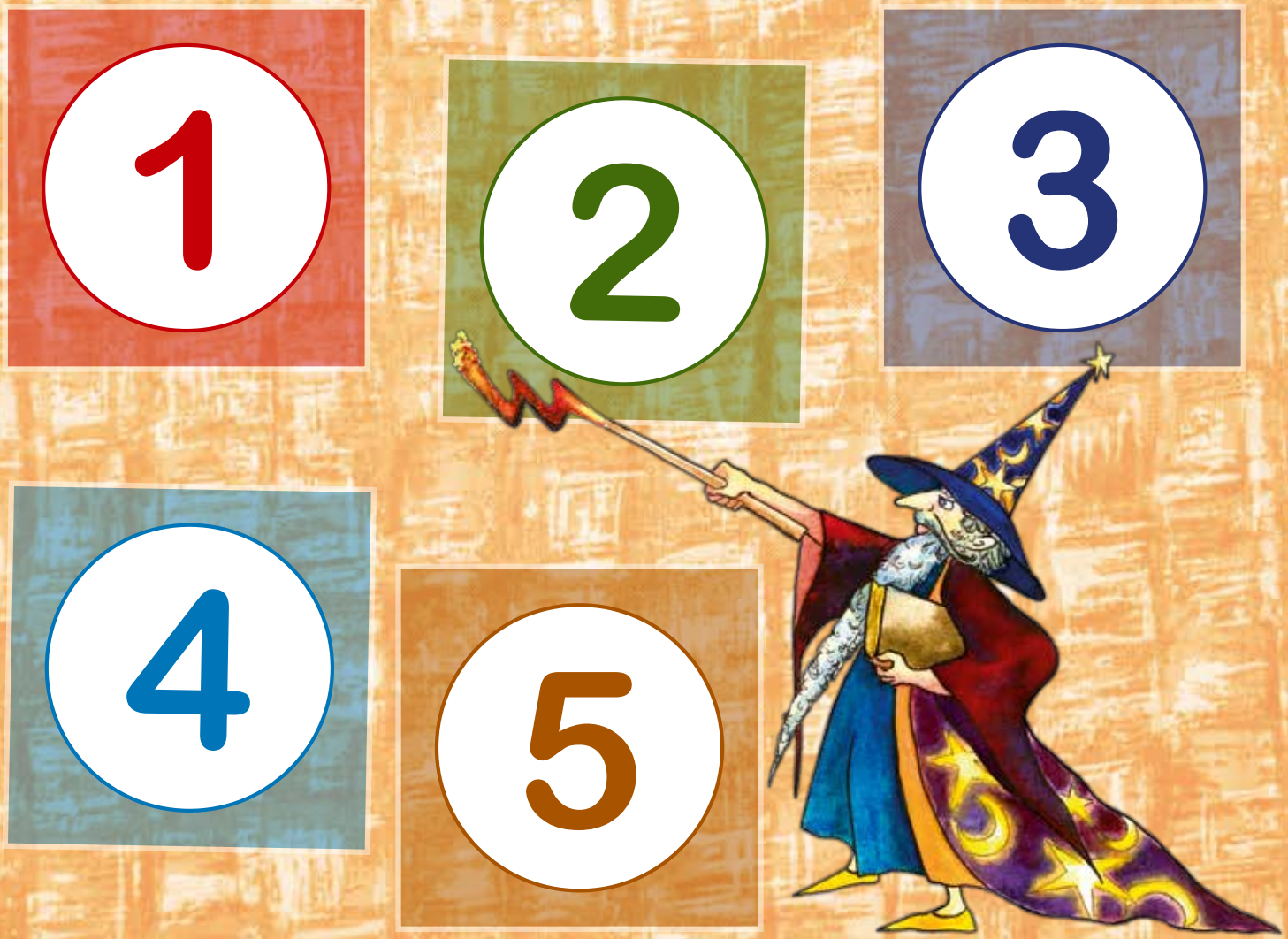

EVE VÄRV

MATEMAATIKA TÖÖRAAMAT

1. KLASSILE

2. OSA

2014

Euroopa Liit
Euroopa Sotsiaalfond

Eesti tuleviku heaks

Hariduslike erivajadustega
õpilaste õppevara arendamine

Eve Värv. **Matemaatika tööraamat 1. klassile.** II osa

Tööraamat vastab põhikooli lihtsustatud riikliku õppekava lihtsustatud õppele

Tööraamatu koostamist konsulteeris *Meelika Maila*
Retsenseerinud *Merje Hendrikson, Tiiu Kaljas*

Toimetanud ja küljendanud *Tiina Helekivi*
Illustreerinud *Ülle Meister, Vilve Aavik-Vadi*
Kaane kujundanud *Eve Kurm*
Tehniliselt toimetanud *Andero Kurm*

Raamatu väljaandmist on toetanud Euroopa Sotsiaalfond ja Eesti riik programmi „Hariduslike erivajadustega õpilaste õppevara arendamine“ kaudu.

Programmi viib ellu SA Innove.

Kõik õigused kaitstud. Igasugune autoriõigusega kaitstud materjali ebaseaduslik paljundamine ja levitamine toob kaasa seaduses ettenähtud vastutuse.

Autoriõigus: SA Innove, Eve Värv, 2014

ISBN 978-9949-547-55-5 (kogu teos)
ISBN 978-9949-547-56-2 (kogu teos: pdf)
ISBN 978-9949-547-57-9 (I osa)
ISBN 978-9949-547-58-6 (I osa: pdf)
ISBN 978-9949-547-59-3 (II osa)
ISBN 978-9949-547-60-9 (II osa: pdf)
ISBN 978-9949-547-61-6 (III osa)
ISBN 978-9949-547-62-3 (III osa: pdf)

Trükiettevalmistus:
Kirjastus Studium
Riia 15b
Tartu 51010

Trükitud: OÜ Greif trükikojas
Lohkva, Luunja vald
Tartumaa 62207

1 ÜKS

MIDA ON PILDIL ÜKS?

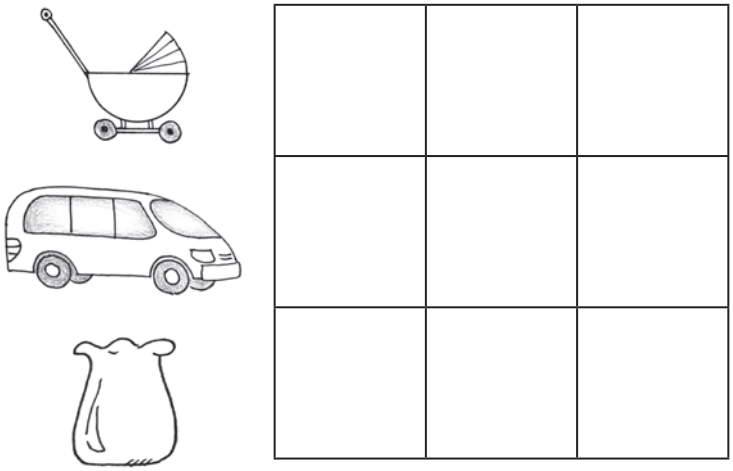

MIDA ON PILDIL PALJU?

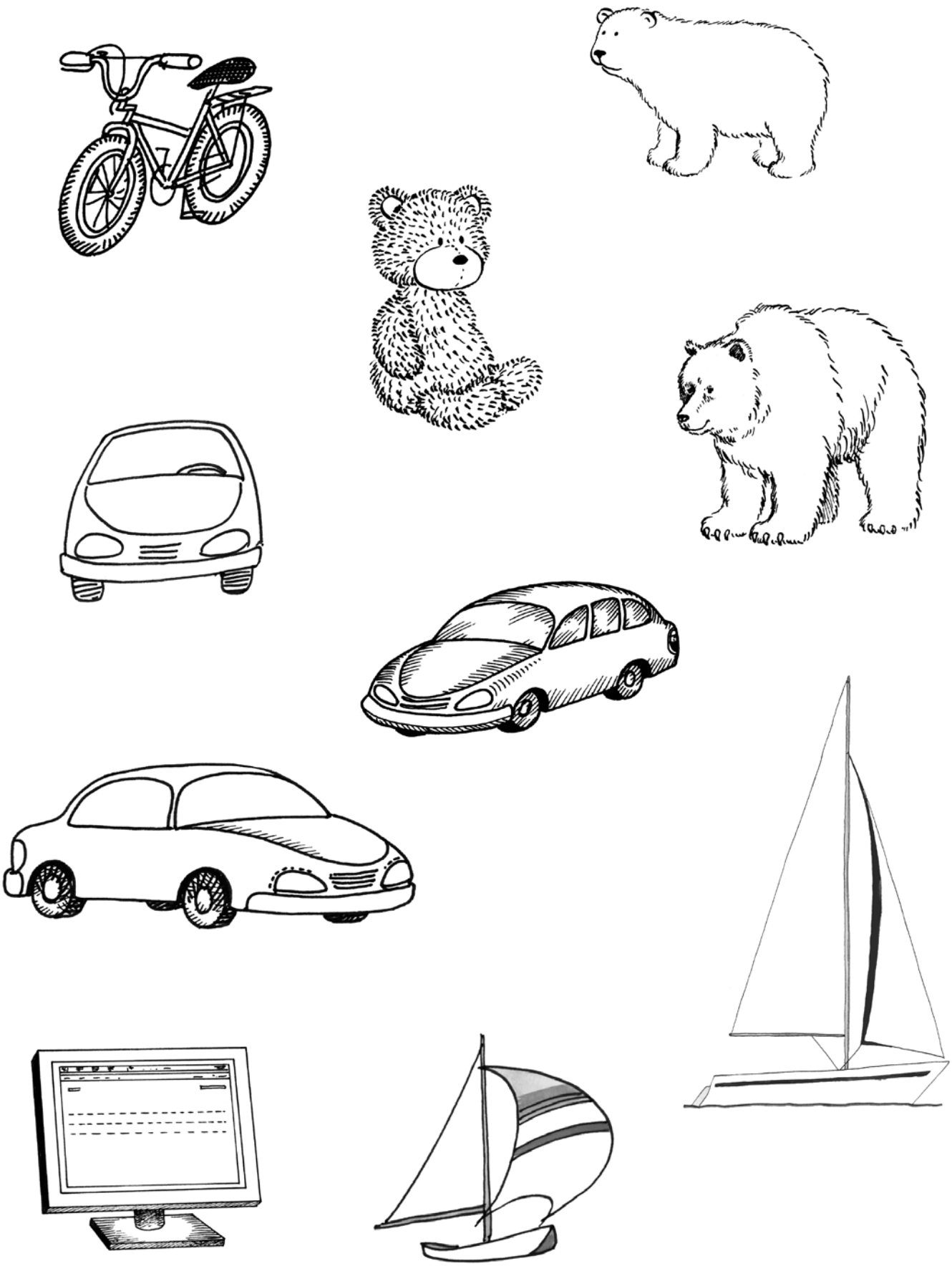

VÄRVI NII+SAMA PALJU RUUTE.

ERALDA HULGAD JOONEGA.

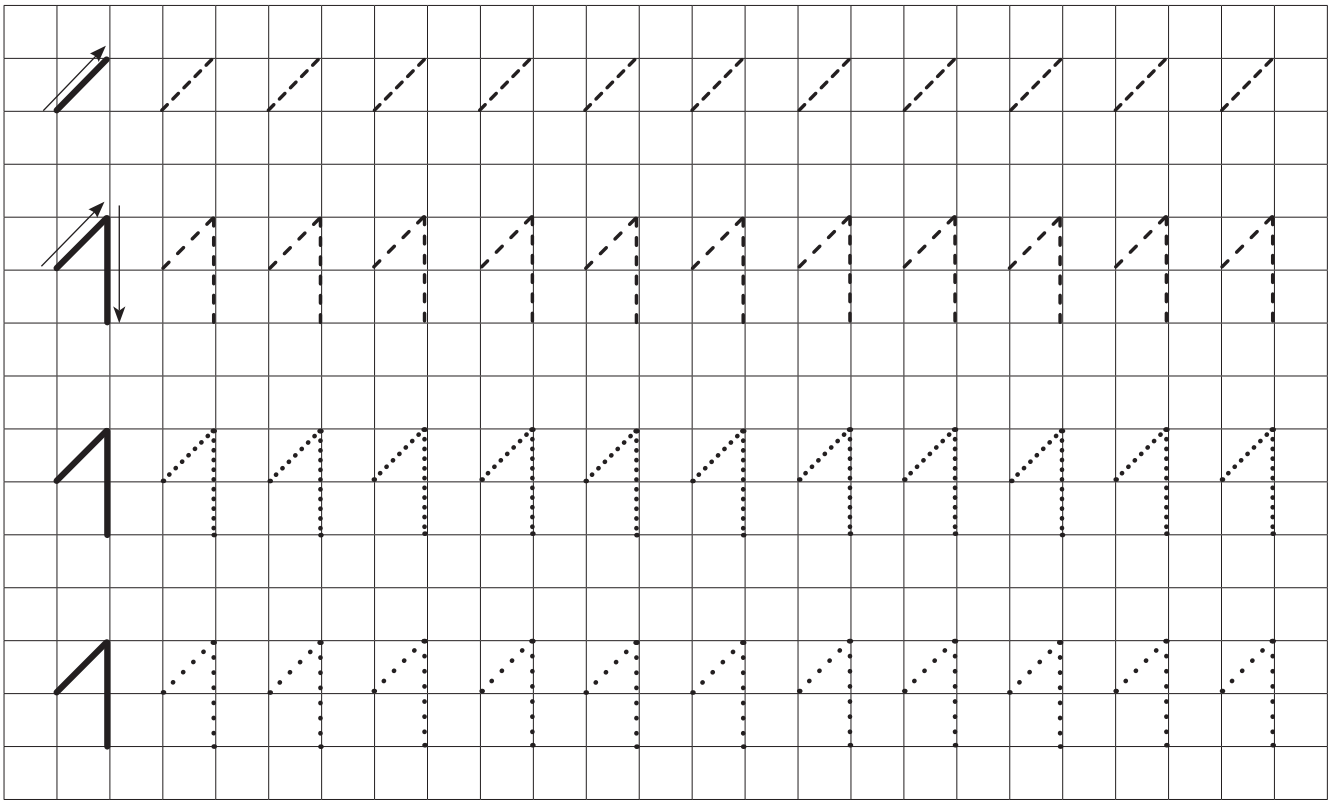

VÄRVI IGAS HULGAS ÜKS ESE.

JÄTKA RIDA.

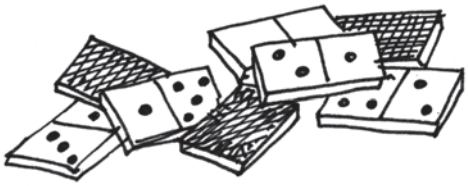

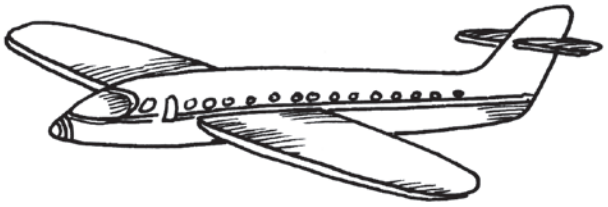

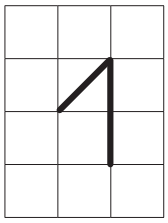

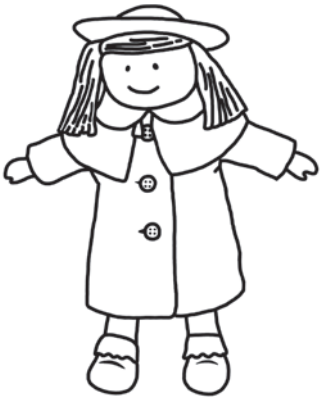

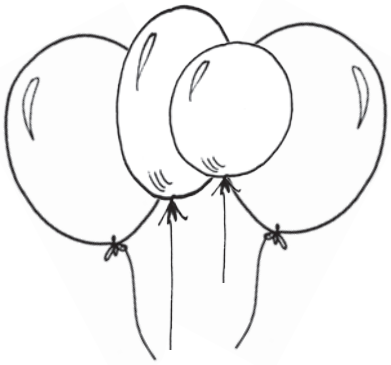

PIIRA SARNASED ESEMED JOONEGA.

ÜHENDA NUMBRIGA HULGAD, MILLES ON ÜKS ESE.

VÄRVI NEED HULGAD.

LEIA VALESTI KIRJUTATUD NUMBRID. **PÕHJENDA**.
ÕIGESTI KIRJUTATUD NUMBER KIRJUTA ÜLE.

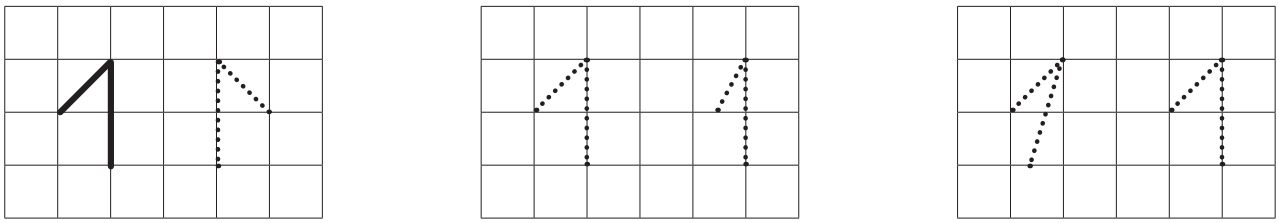

KIRJUTA ÕIGESTI.

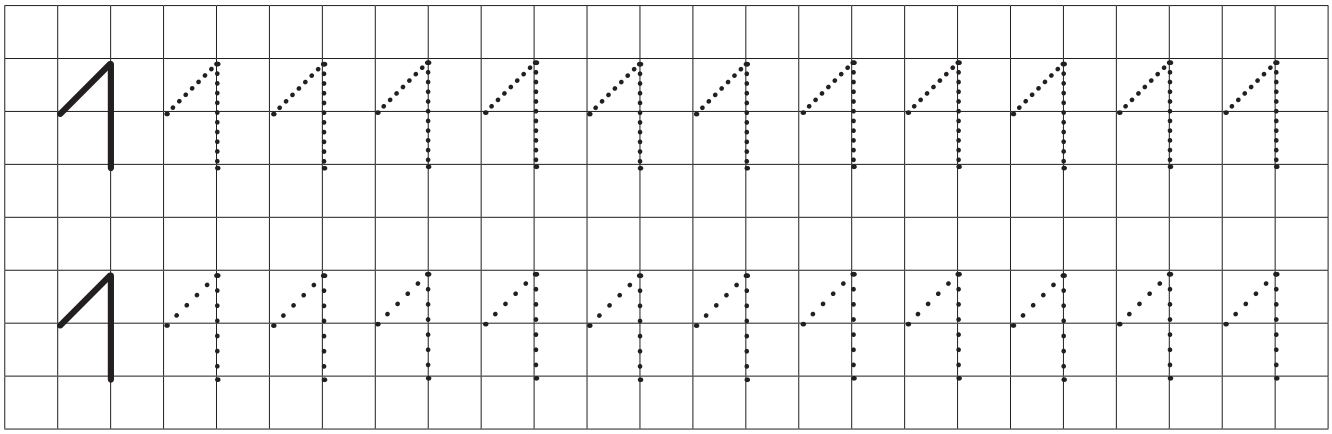

KIRJUTA NUMBER 1 PILDI JUURDE, KUS ON ÜKS ESE.

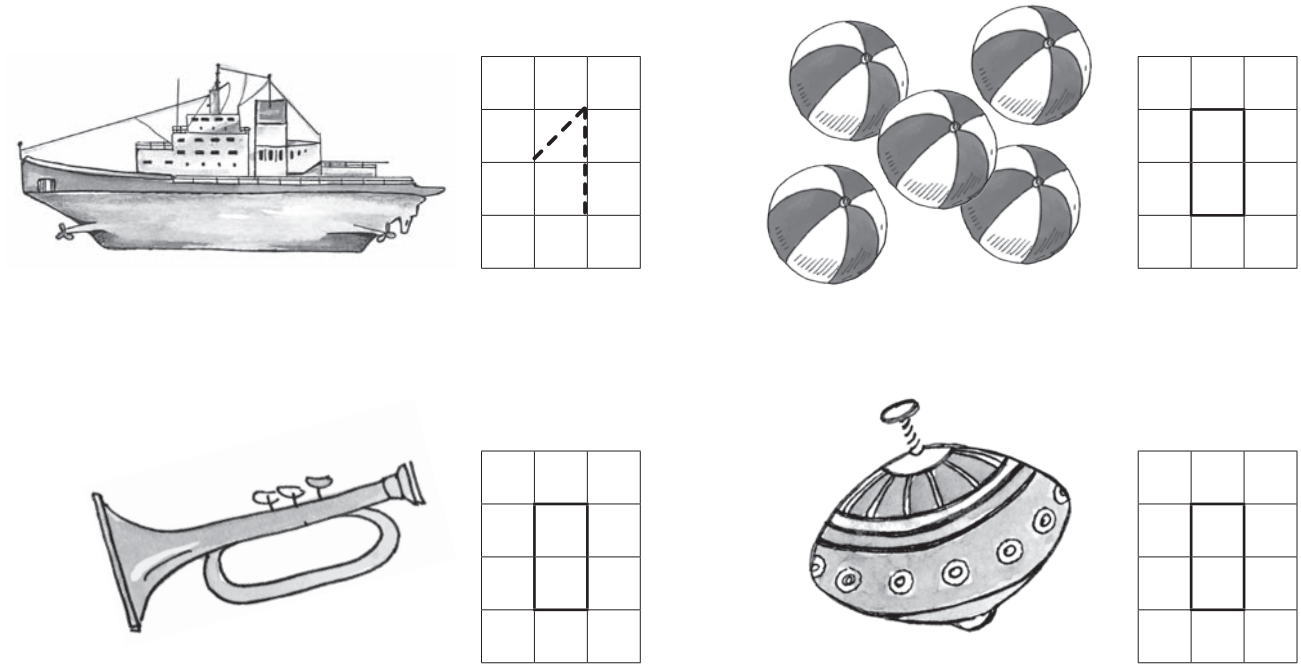

2 KAKS

1 2

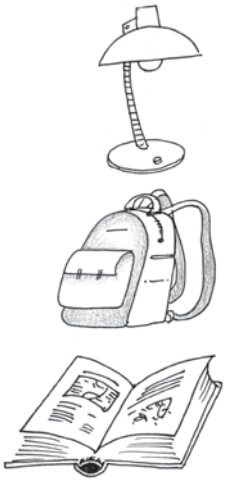

MIS ON PILDIL? MITU?

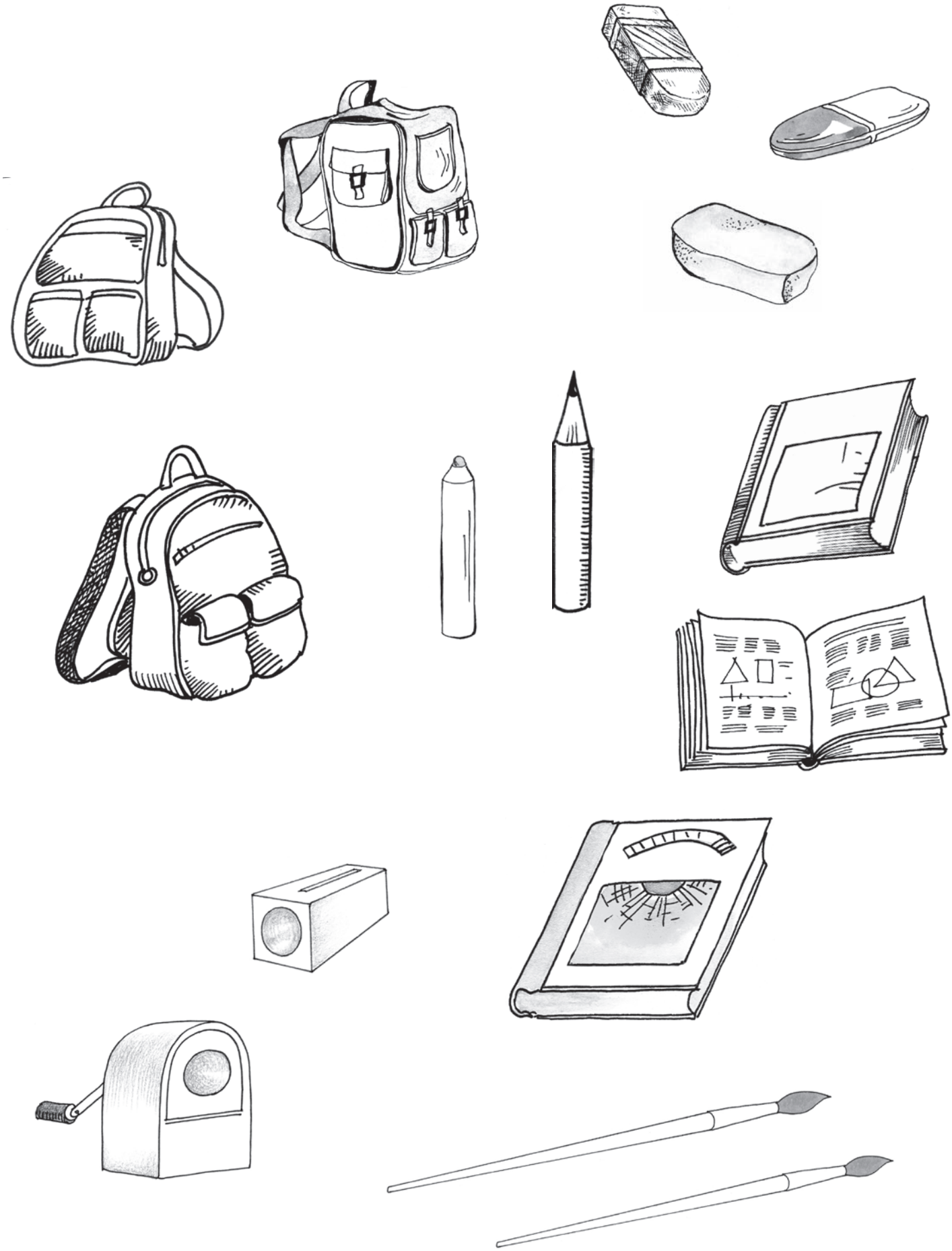

VÄRVI NII+SAMA PALJU RUUTE.

ERALDA HULGAD JOONEGA.

VÄRVI IGAS HULGAS KAKS ESET.

MITU ESET ON HULGAS?

TÕMBA ÕIGELE ARVULE RING ÜMBER.

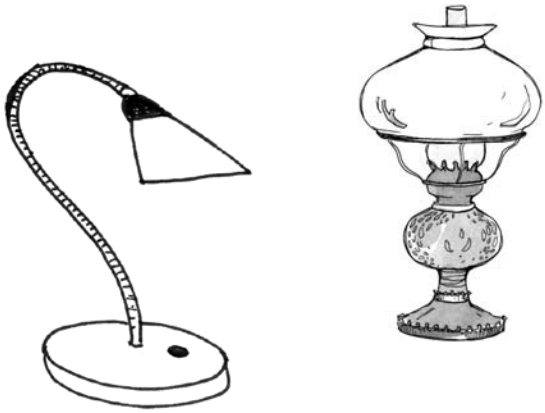

1 2

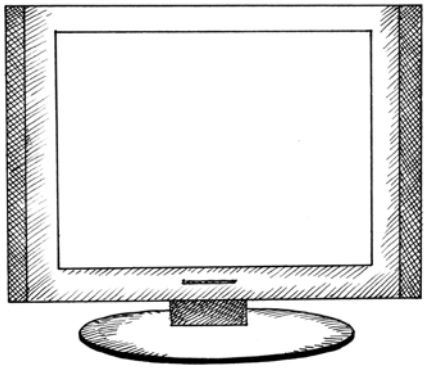

1 2

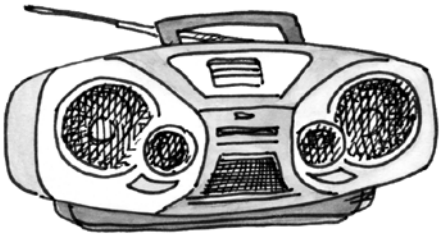

1 2

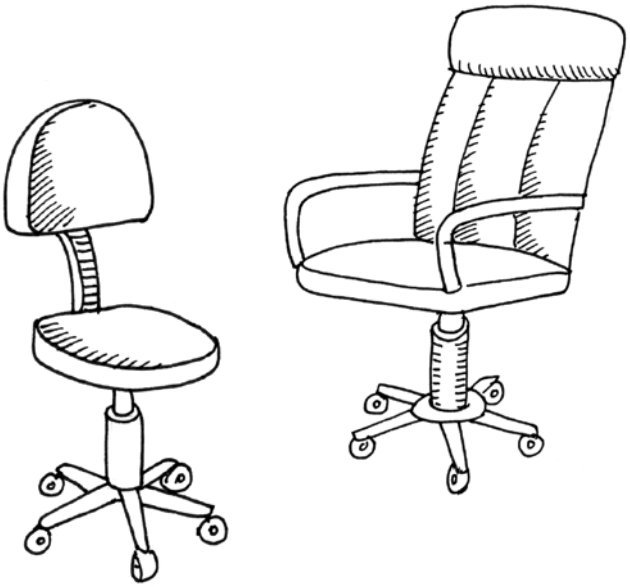

1 2

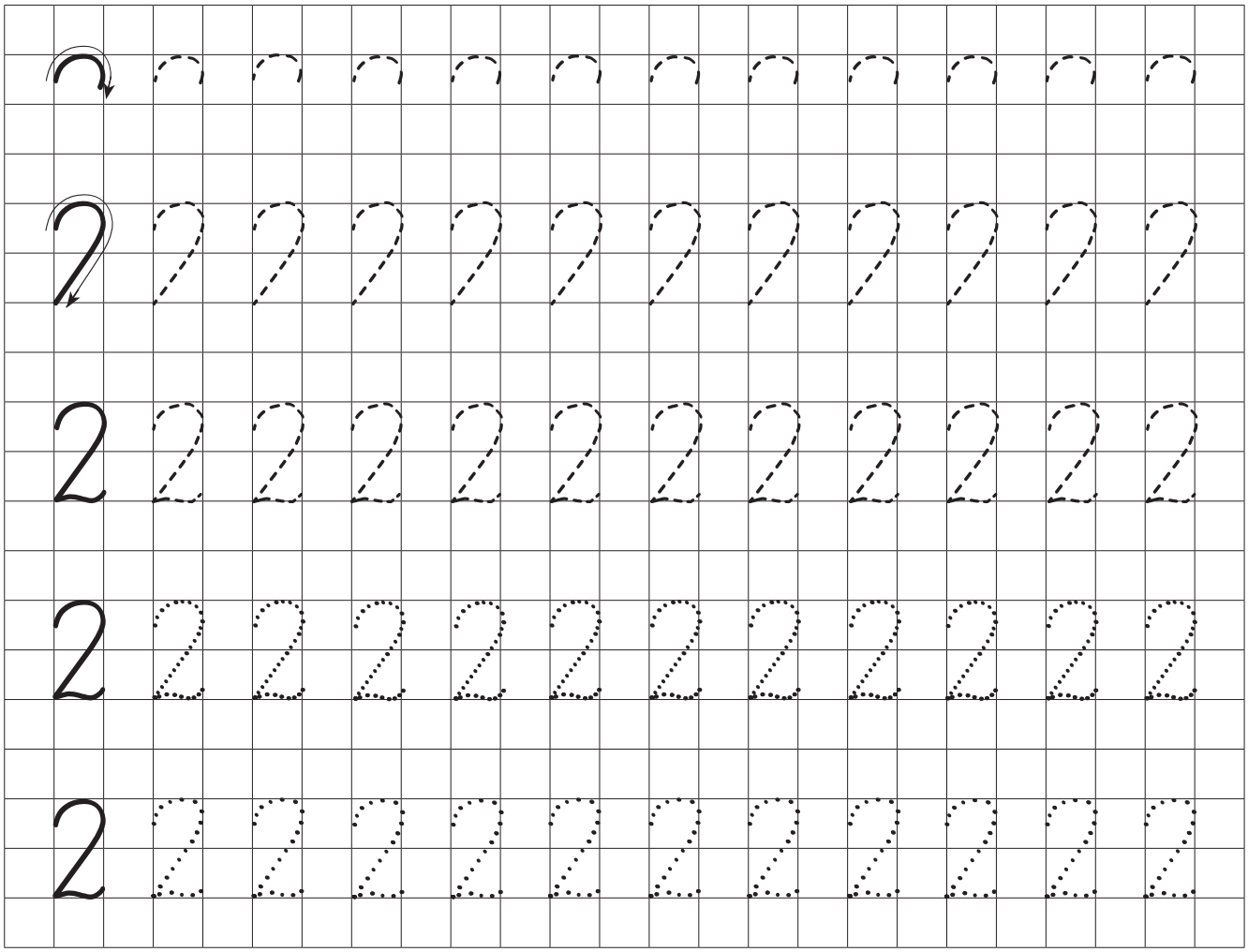

JÄTKA RIDA.

PIIRA SARNASED ESEMED JOONEGA. **ÜHENDA** ESEMETE HULK NUMBRIGA. **VÄRVI** HULGAD, MILLES ON KAKS ESET.

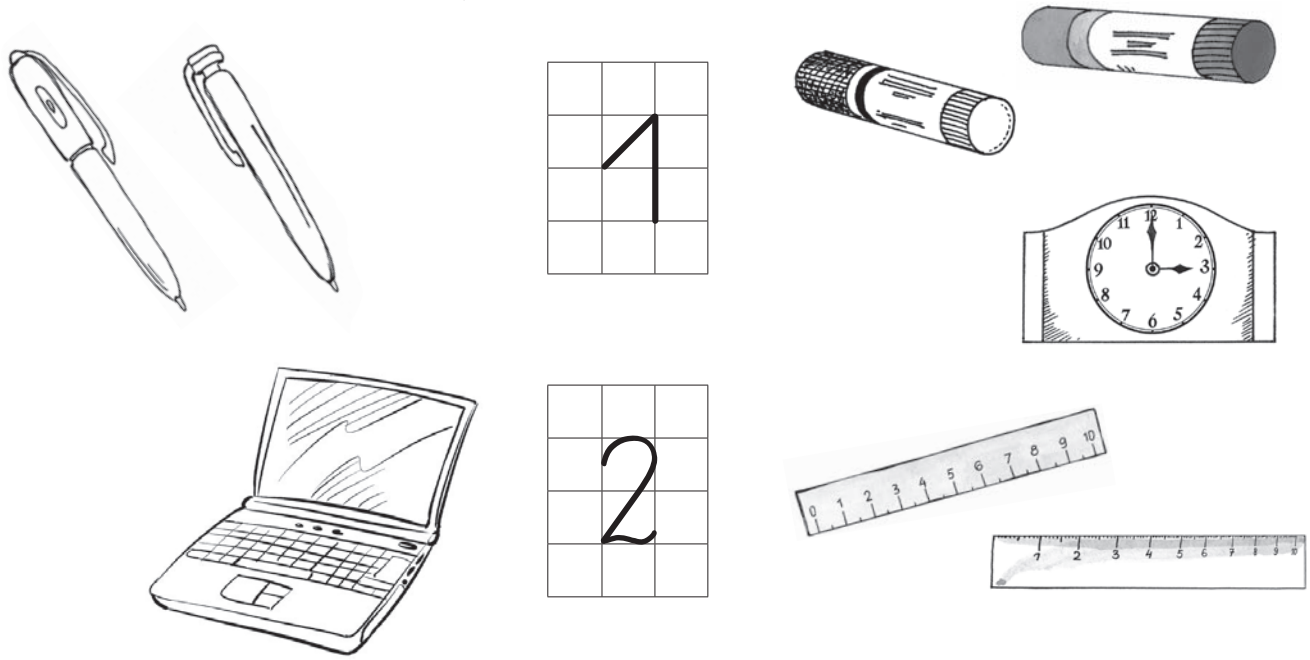

KIRJUTA ÕIGE ARV.

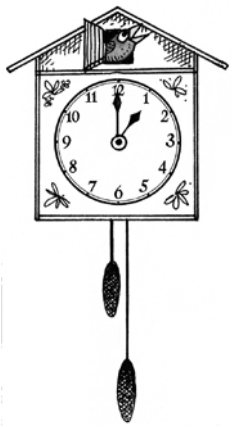

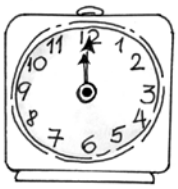

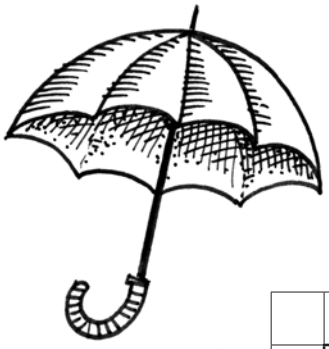

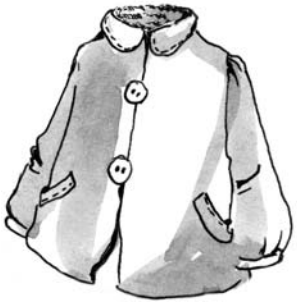

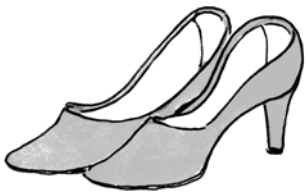

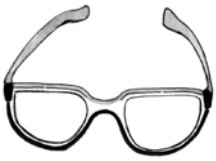

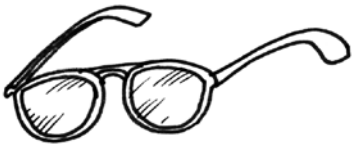

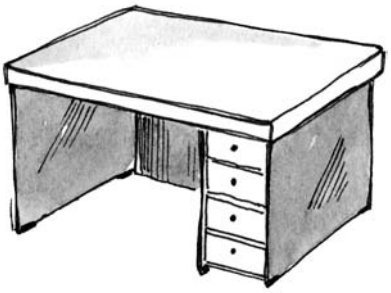

LEIA VALESTI KIRJUTATUD NUMBRID. **PÕHJENDA**.
ÕIGESTI KIRJUTATUD NUMBER KIRJUTA ÜLE.

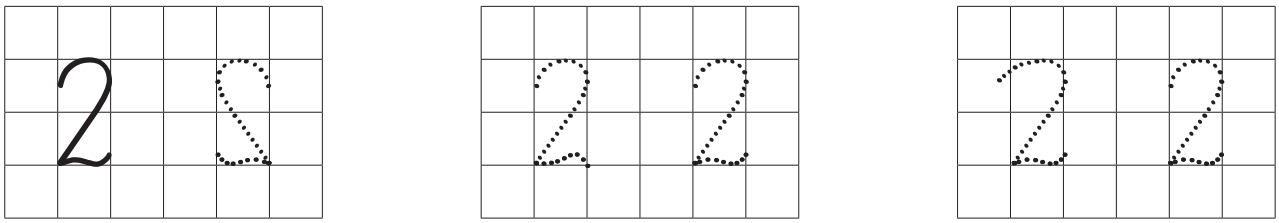

KIRJUTA ÕIGESTI.

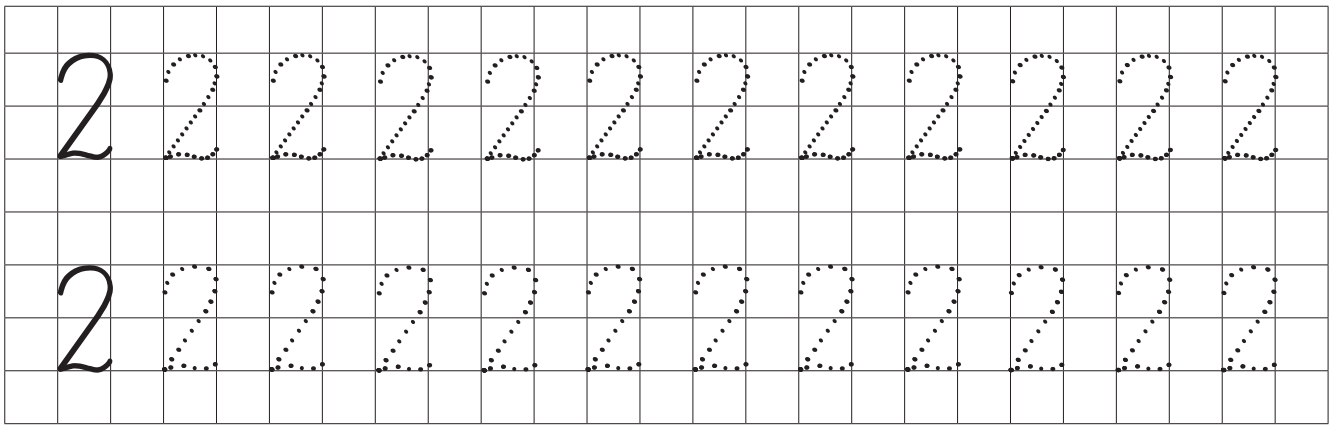

ÜHENDA JOONEGA ARV, SÕNA JA PILT.

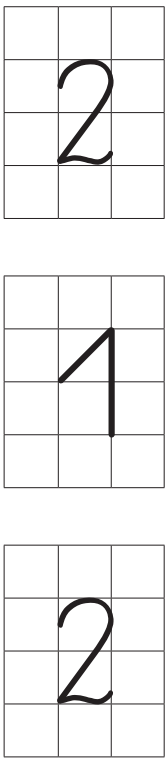

ÜKS

KAKS

KAKS

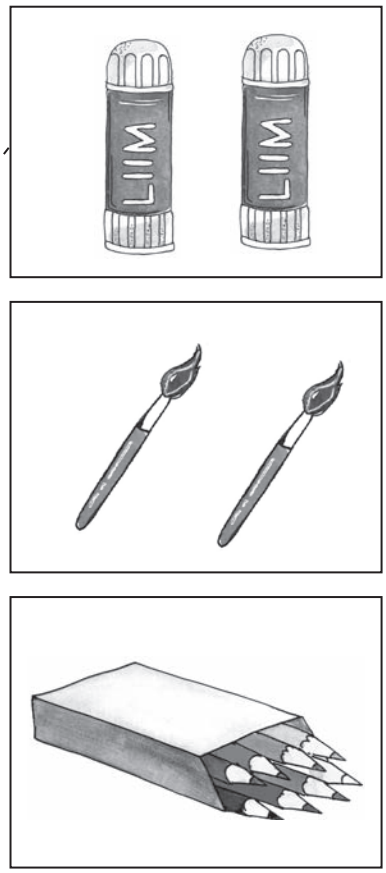

VÕRDLE HULKI.

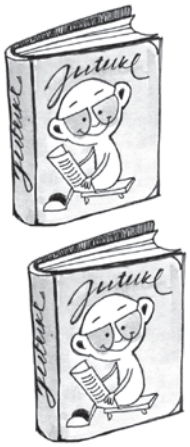

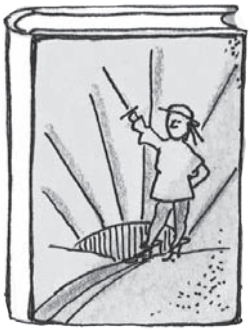

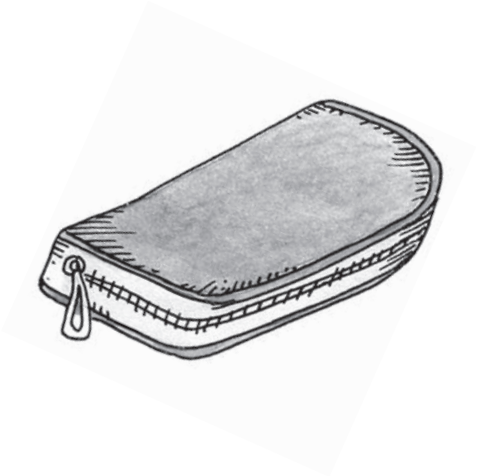

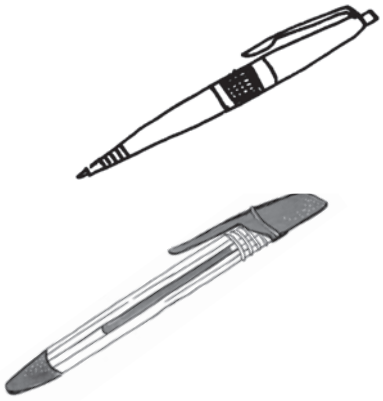

2 RAAMATUT ON ..... KUI 1 RAAMAT.

ROHKEM
VÄHEM
NII+SAMA PALJU

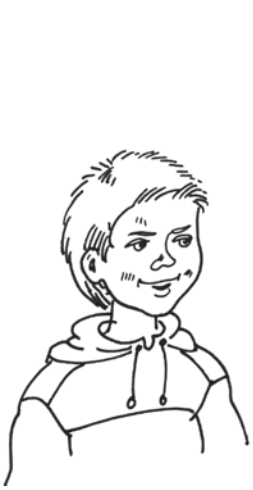

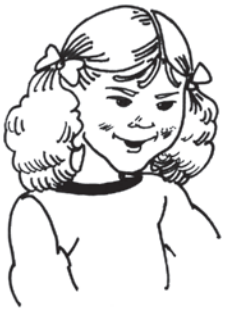

1 PINAL ON ..... KUI 2 PLIIATSIT.

ROHKEM
VÄHEM
NII+SAMA PALJU

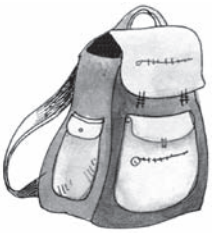

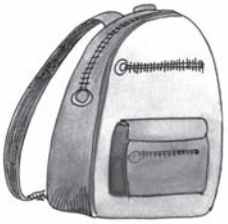

2 LAST ON ..... KUI 2 KOOLI+KOTTI.

ROHKEM
VÄHEM
NII+SAMA PALJU

VÄRVI SÕIDUKID.

PIIRA NUKK JOONEGA.

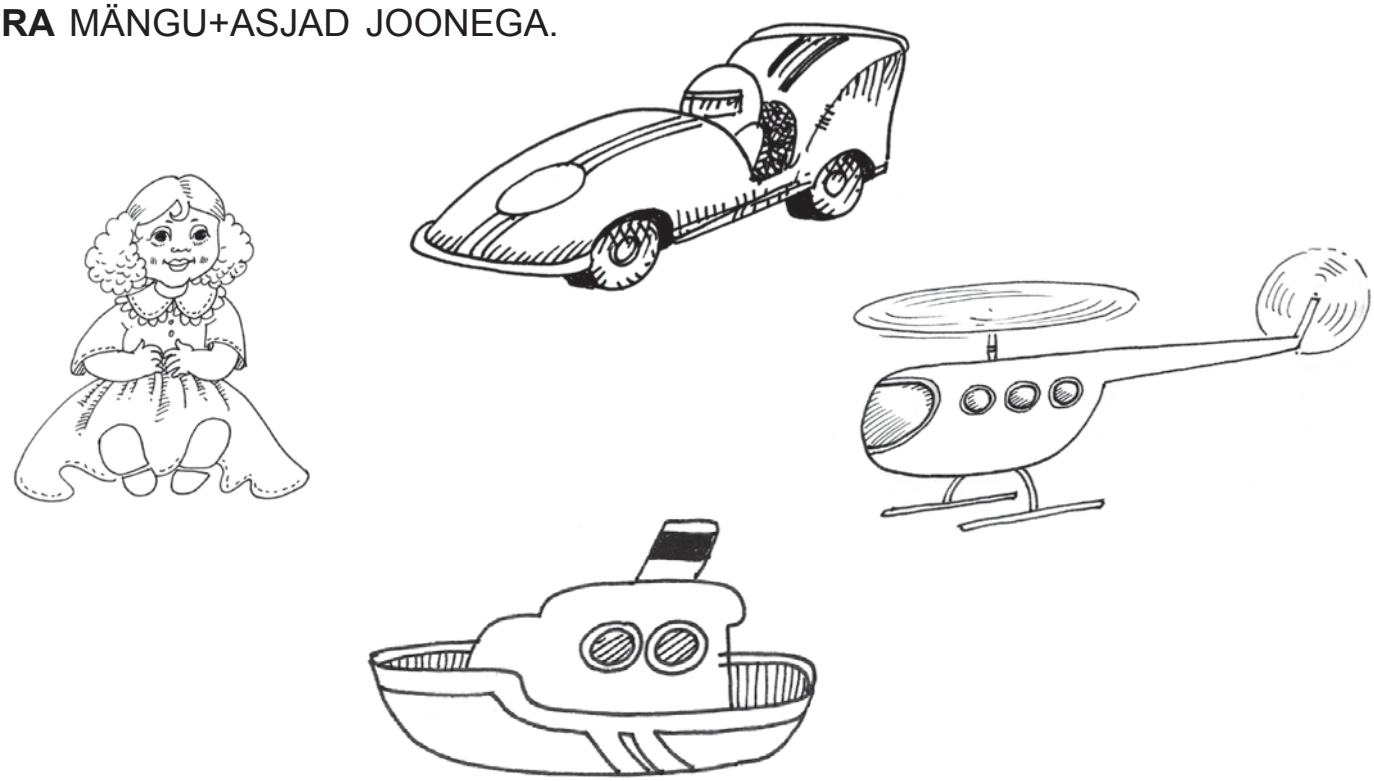

PIIRA MÄNGU+ASJAD JOONEGA.

PIIRA PLIIATSID JOONEGA.

VÄRVI PINAL.

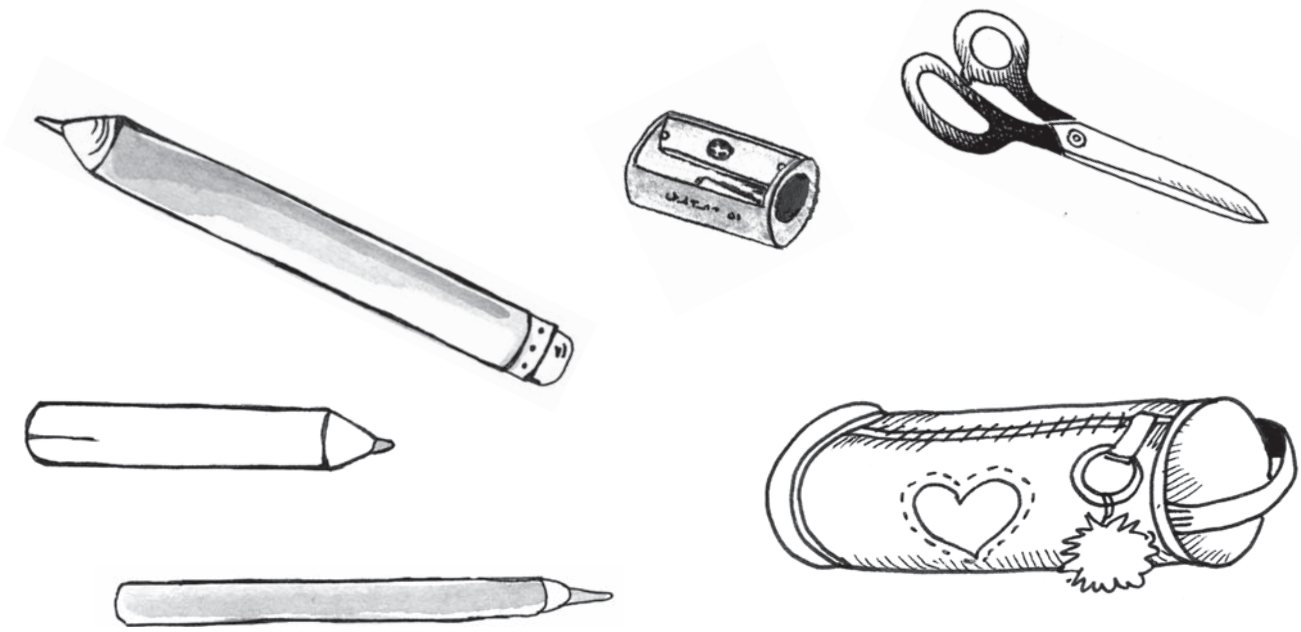

PIIRA KOOLI+TARBED JOONEGA.

PIIRA PLIIATSITE HULK JOONEGA.

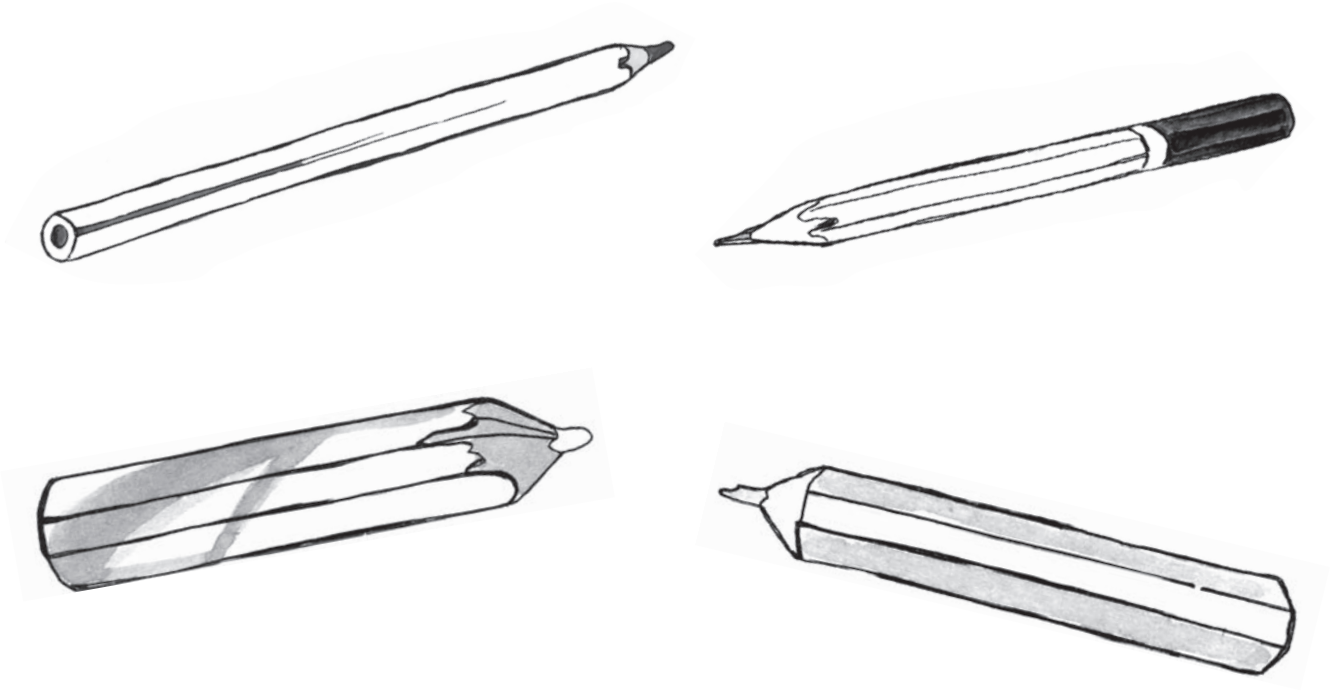

VÄRVI PEENIKESED PLIIATSID.

PIIRA ALBUMITE HULK JOONEGA.

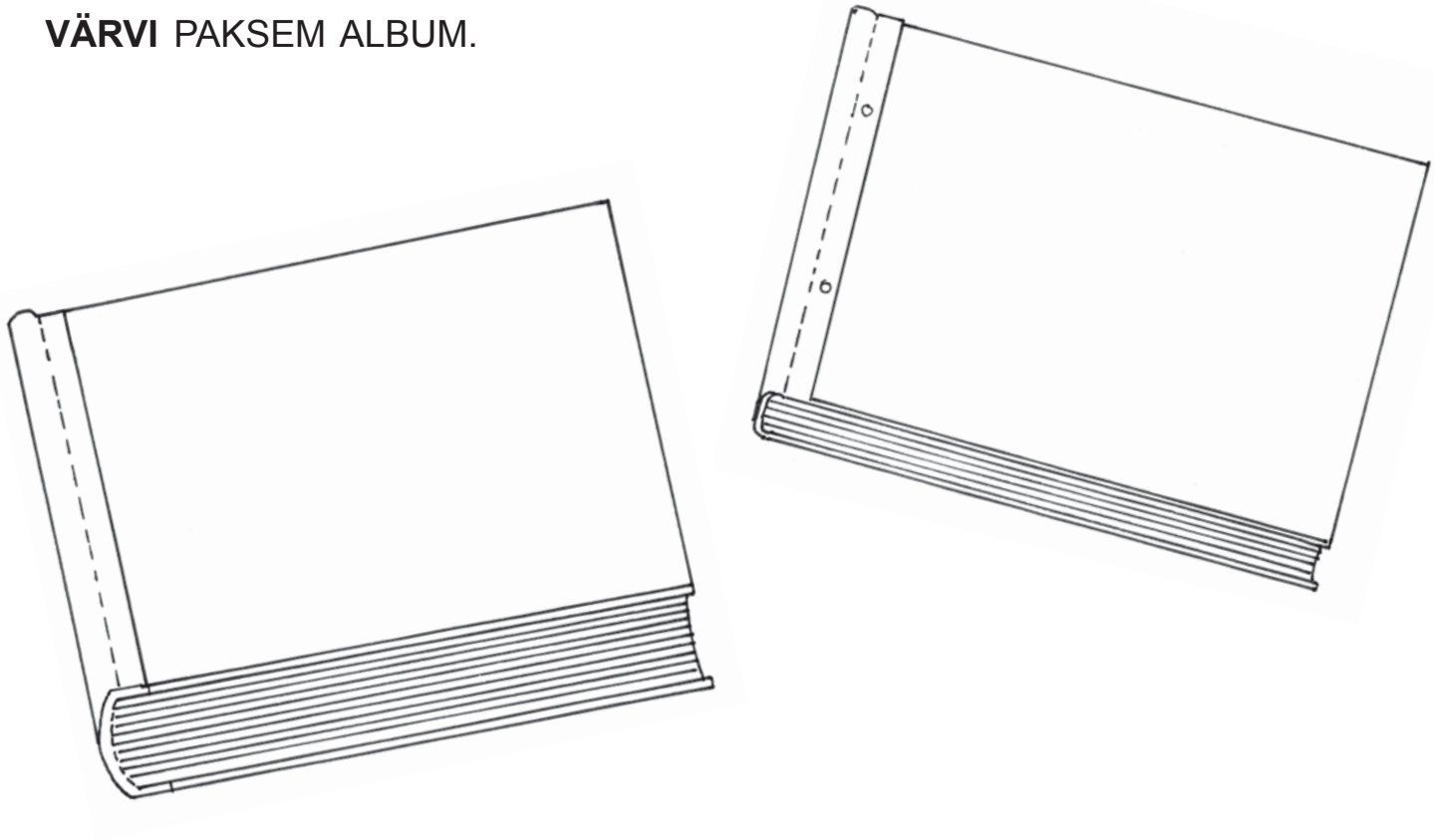

VÄRVI PAKSEM ALBUM.

MITMES?

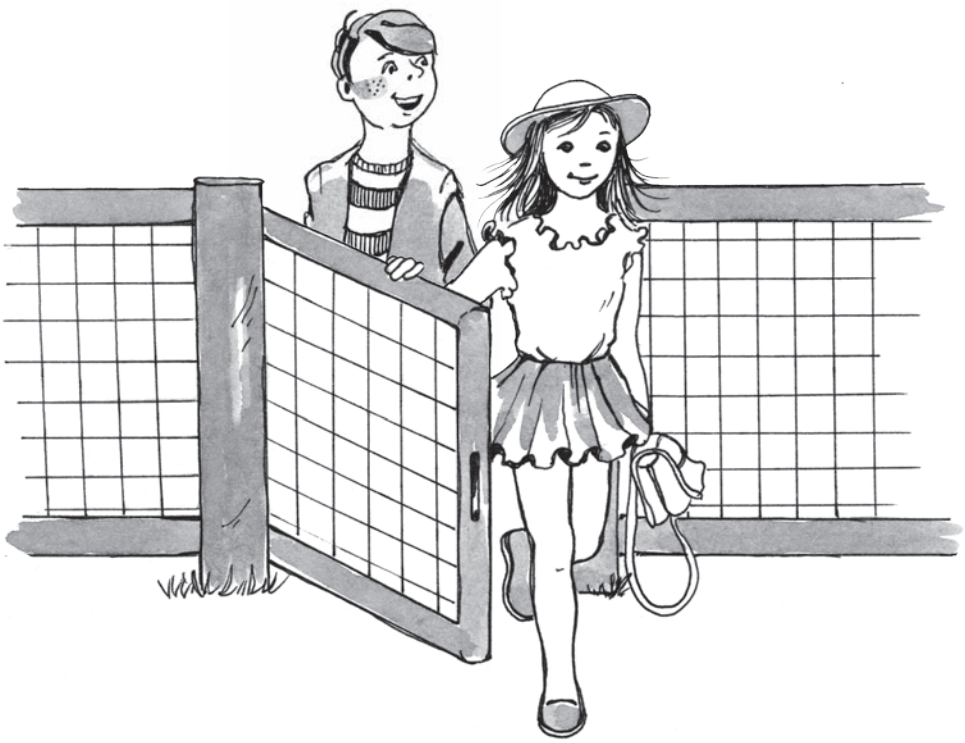

RÄÄGI. TÜDRUK ON **ESIMENE**.
POISS ON **TEINE**.

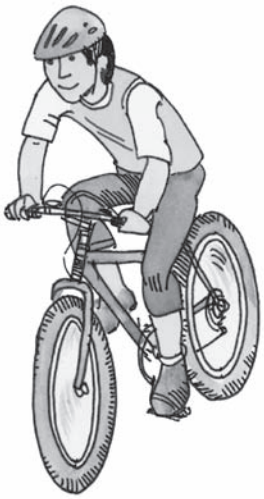

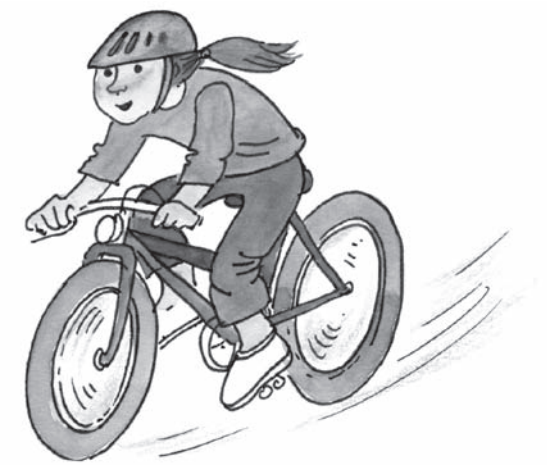

RÄÄGI. TÜDRUK ON ..... .
POISS ON ..... .

ESIMENE
TEINE

MITU? MITMES?

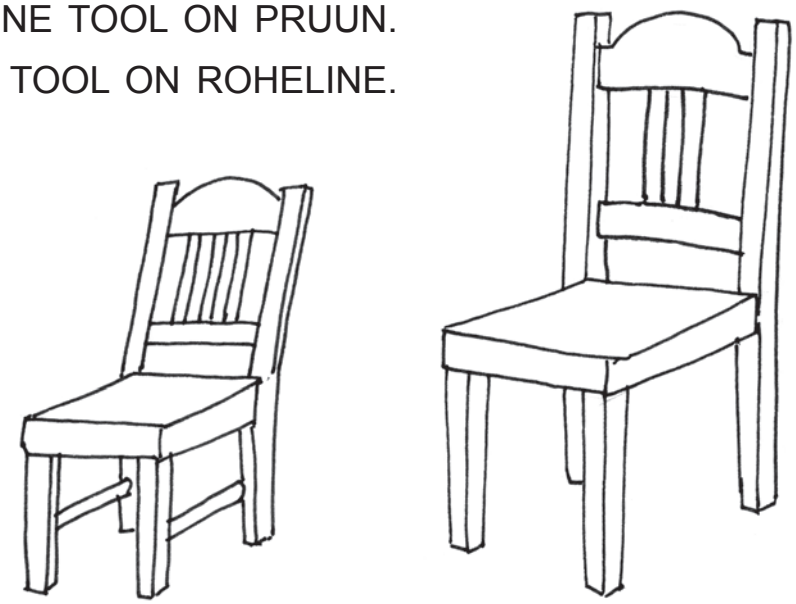

MITU TOOLI ON?

VÄRVI. ESIMENE TOOL ON PRUUN.
TEINE TOOL ON ROHELINE.

VÕRDLE. MADALAM TOOL ON ..... . | ESIMENE
KÕRGEM TOOL ON ..... . | TEINE

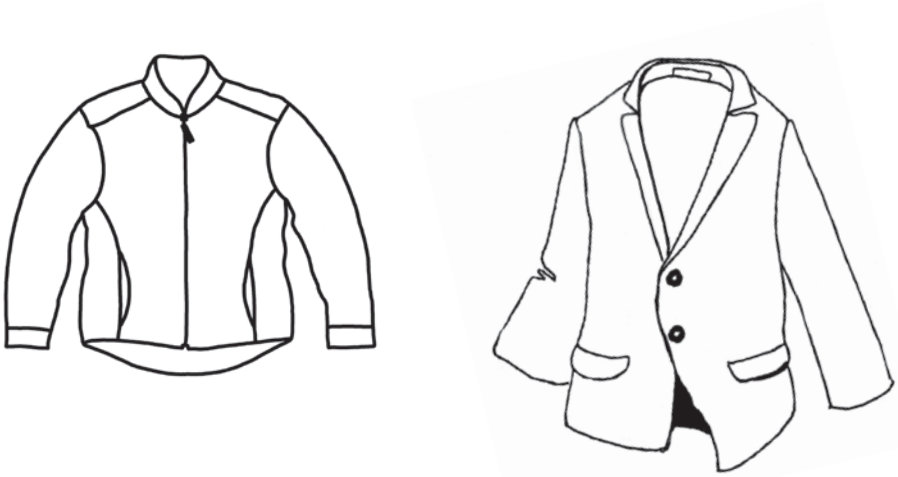

MITU JAKKI ON?

VÄRVI. ESIMENE JAKK ON SININE.
TEINE JAKK ON KOLLANE.

VÕRDLE. PIKEM JAKK ON ..... . | ESIMENE
LÜHEM JAKK ON ..... . | TEINE

RÄÄGI PILTIDE JÄRGI.

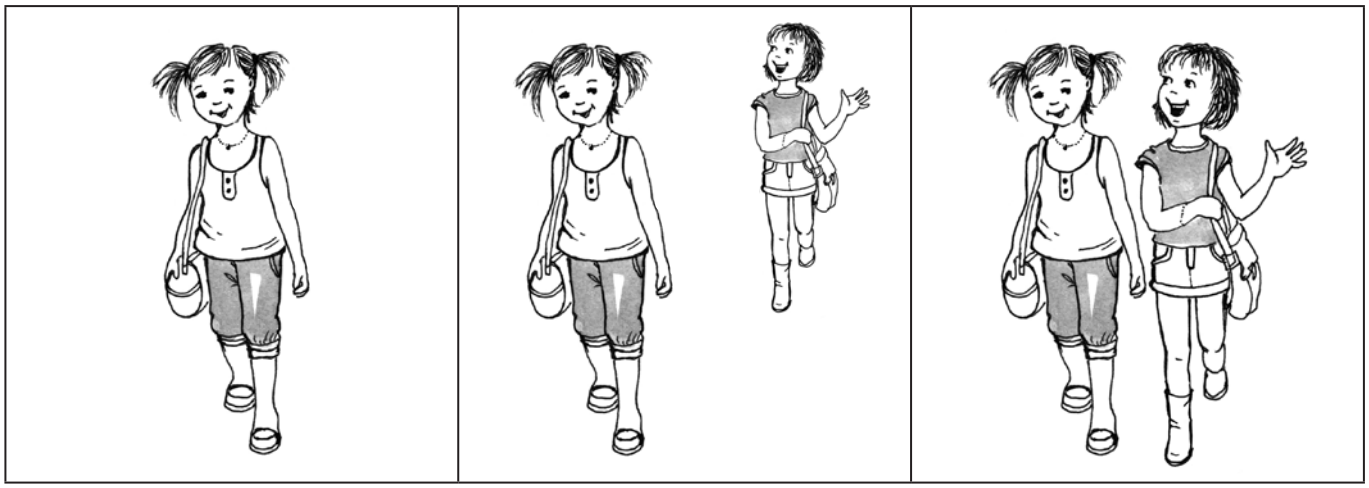

OLI _____ . _____ TULEB JUURDE. NÜÜD ON _____ .

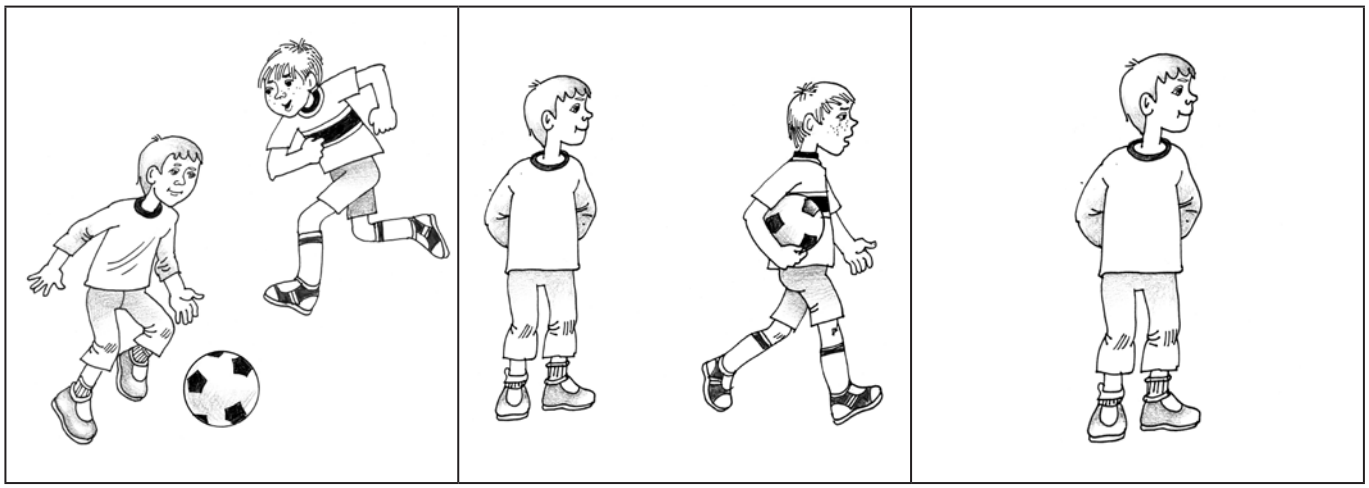

OLI _____ . _____ LÄHEB ÄRA. NÜÜD ON _____ .

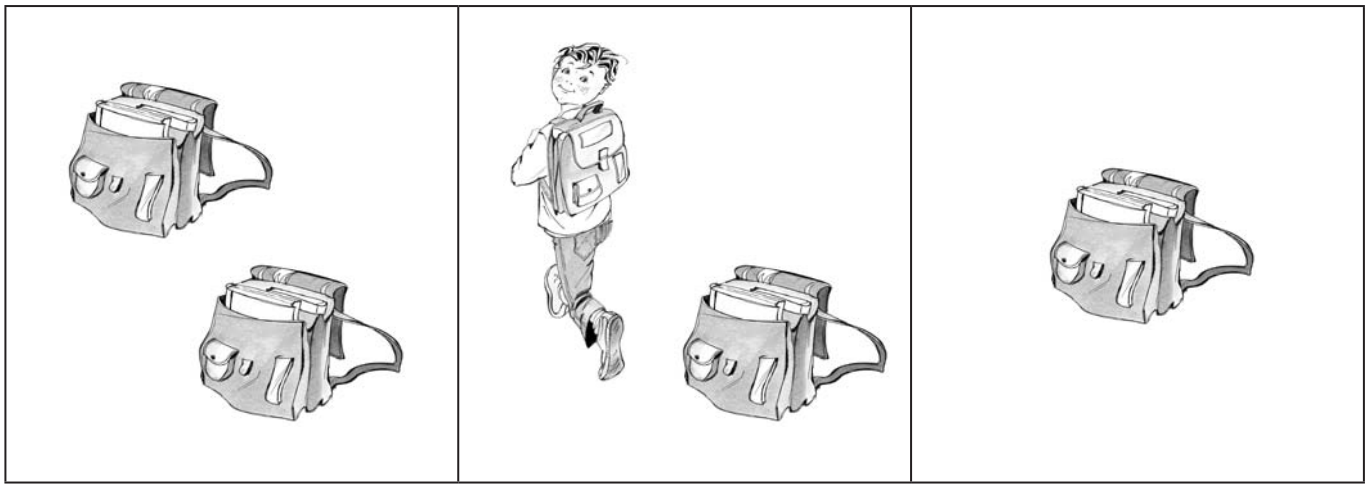

OLI _____ . _____ VIIB ÄRA. NÜÜD ON _____ .

3 KOLM

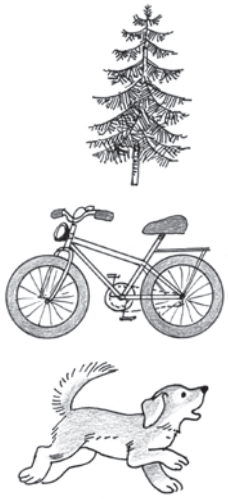

1 2 3

MIS ON PILDIL? MITU?

VÄRVI NII+SAMA PALJU RUUTE.

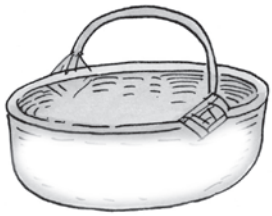

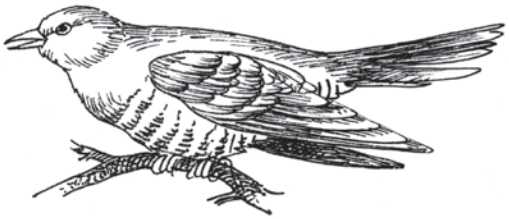

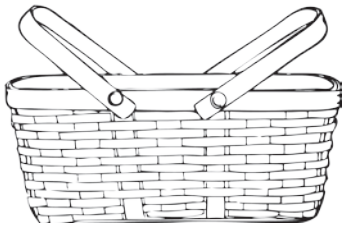

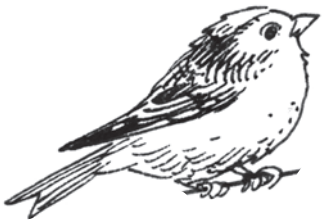

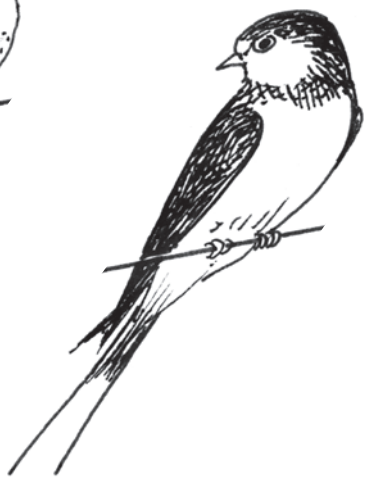

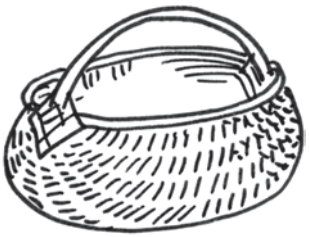

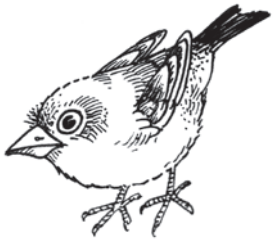

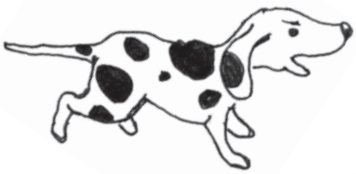

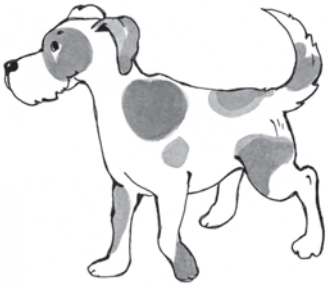

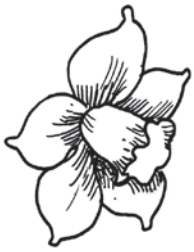

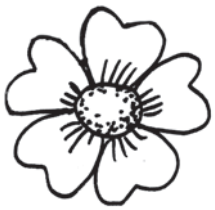

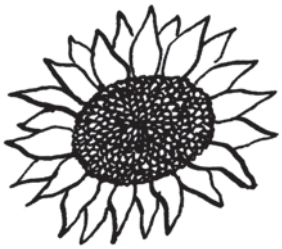

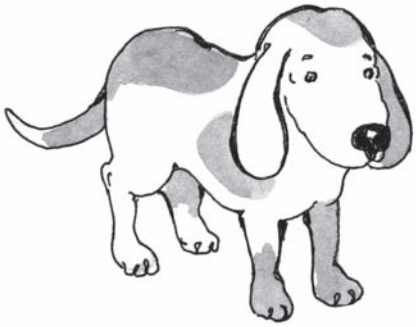

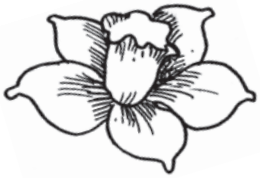

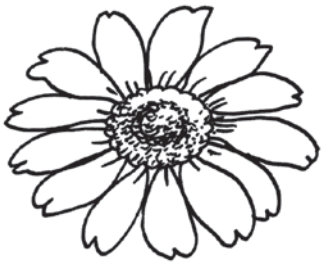

ERALDA HULGAD JOONEGA.

VÄRVI IGAS HULGAS KOLM ESET.

ERALDA HULK JOONEGA. MITU ESET ON HULGAS?

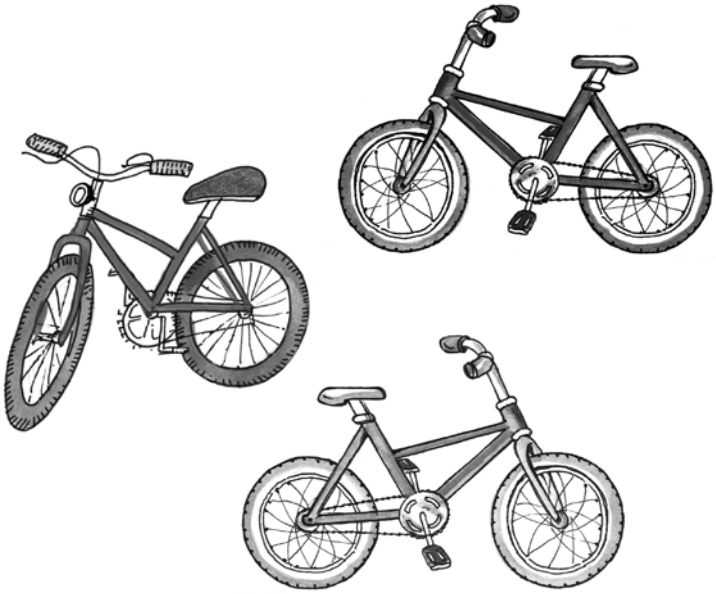

1 2 3

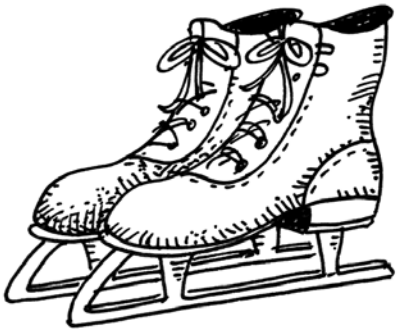

1 2 3

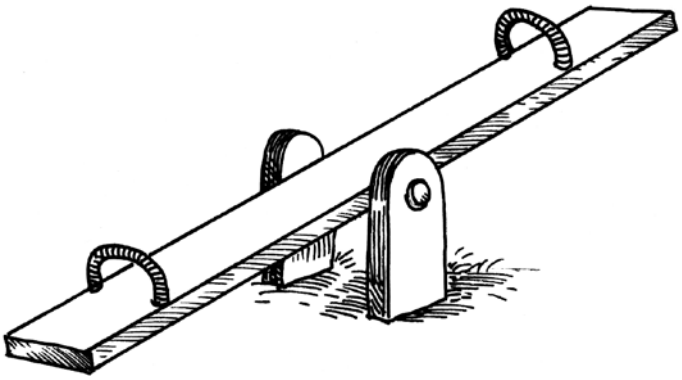

1 2 3

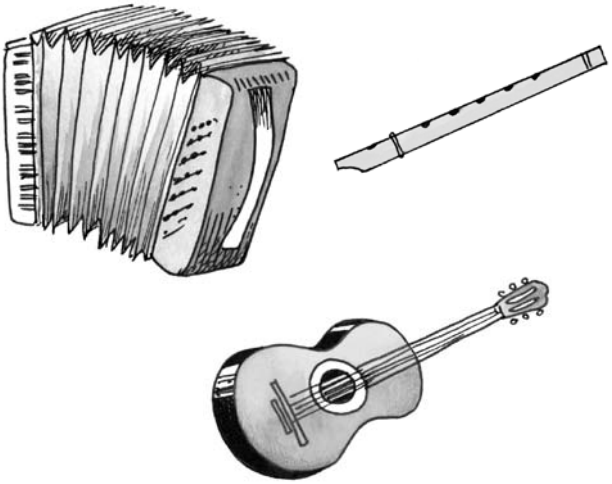

1 2 3

TÕMBA ÕIGELE ARVULE RING ÜMBER.

JÄTKA RIDA.

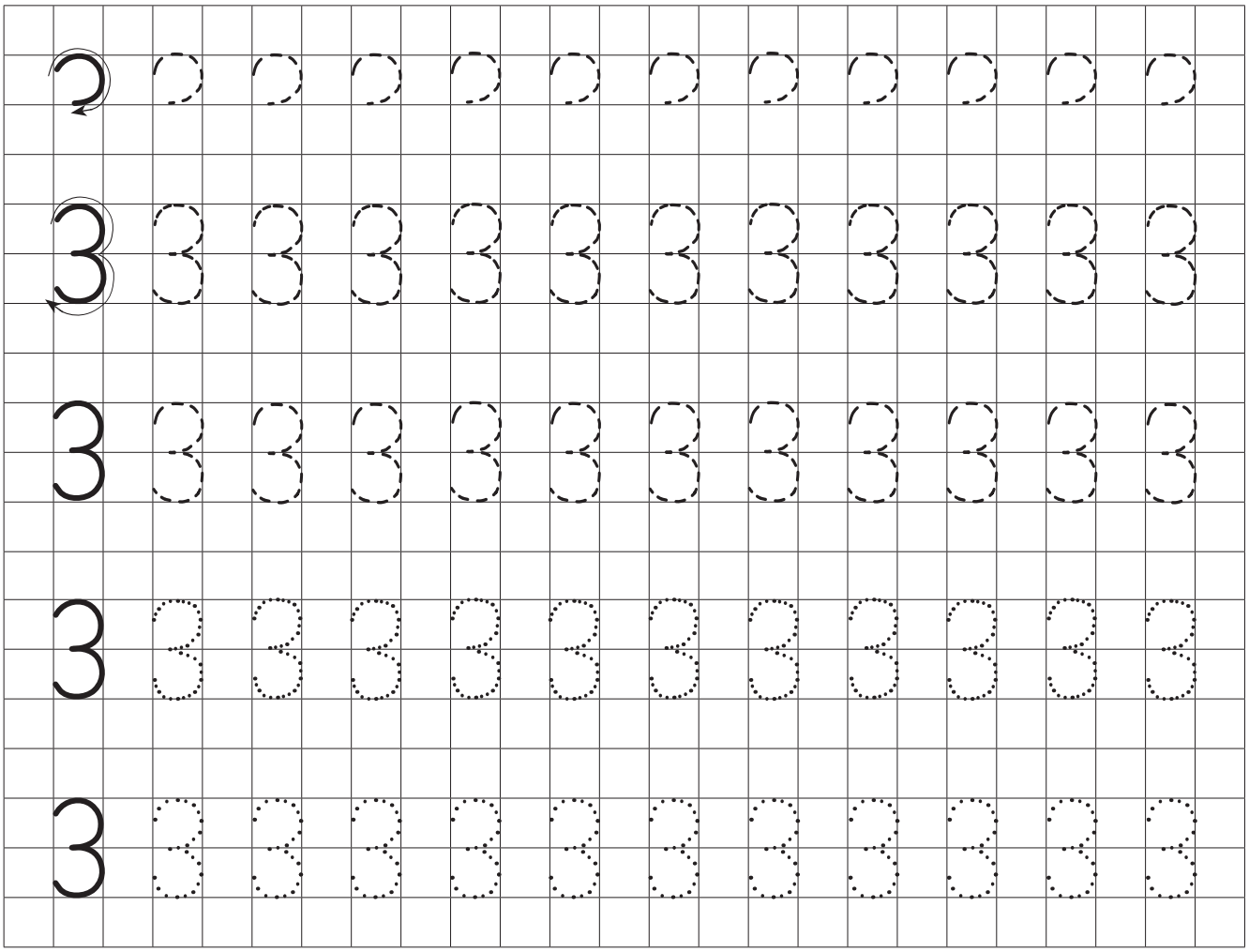

KIRJUTA PUUDUVAD ARVUD.

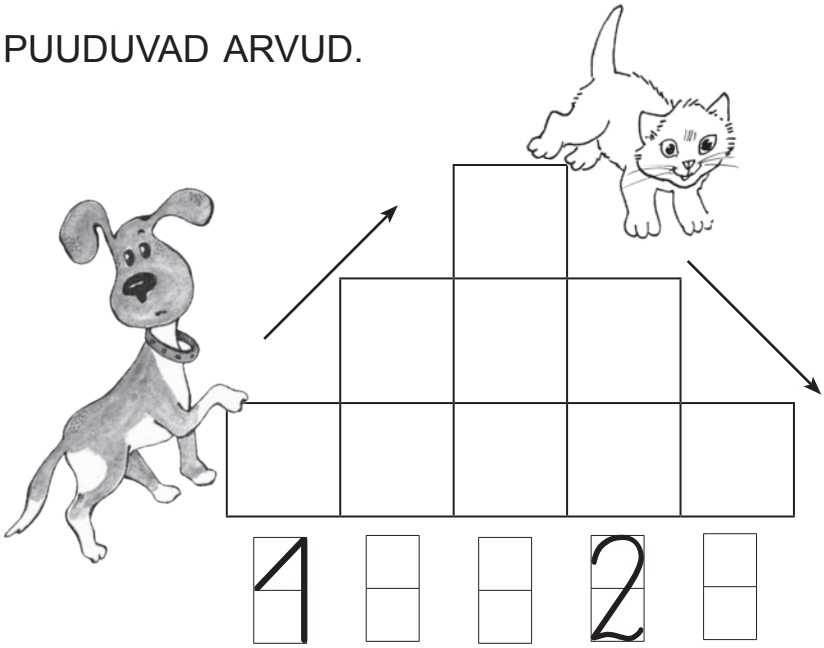

LOE ARVU+RIDA. **VÄRVI** RUUDUD.

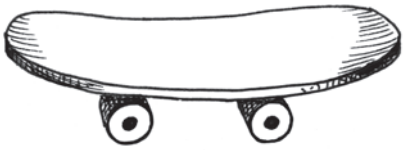

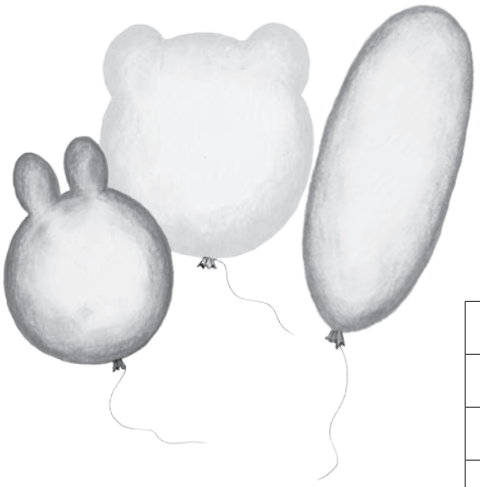

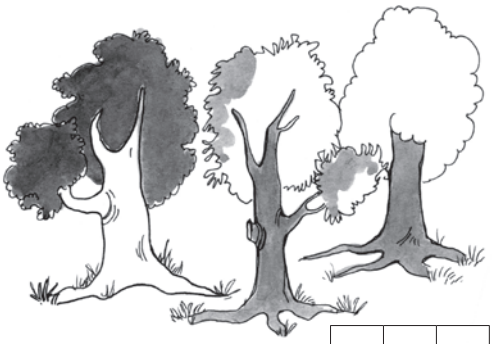

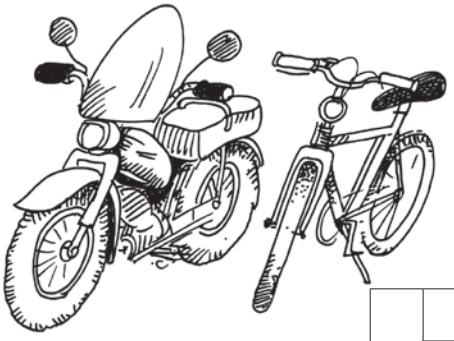

KIRJUTA ÕIGE ARV.

MITU RUUTU ON VÄRVITUD?

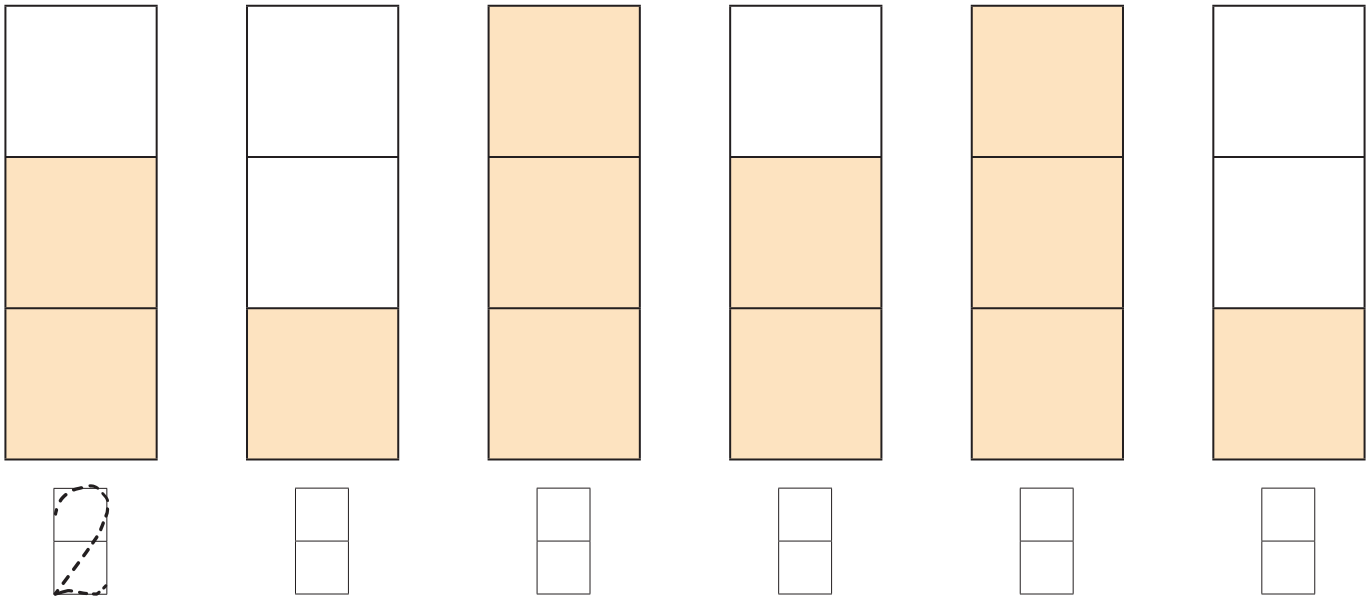

LEIA VALESTI KIRJUTATUD NUMBRID. **PÕHJENDA**.
ÕIGESTI KIRJUTATUD NUMBER KIRJUTA ÜLE.

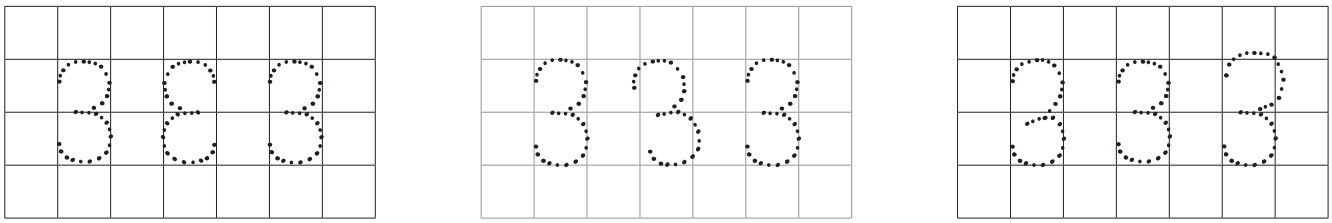

KIRJUTA ÕIGESTI.

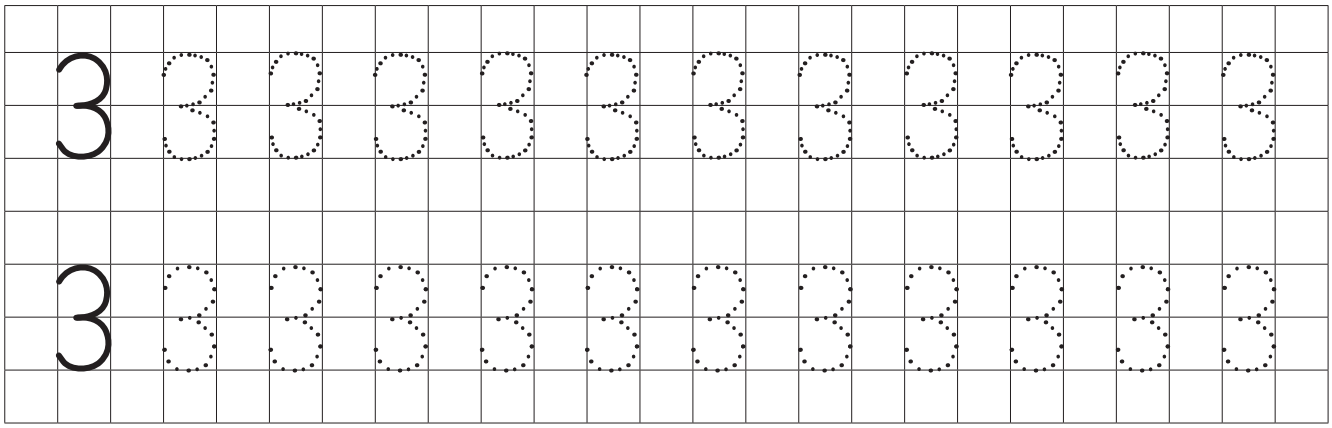

ÜHENDA JOONEGA ARV, SÕNA JA PILT.

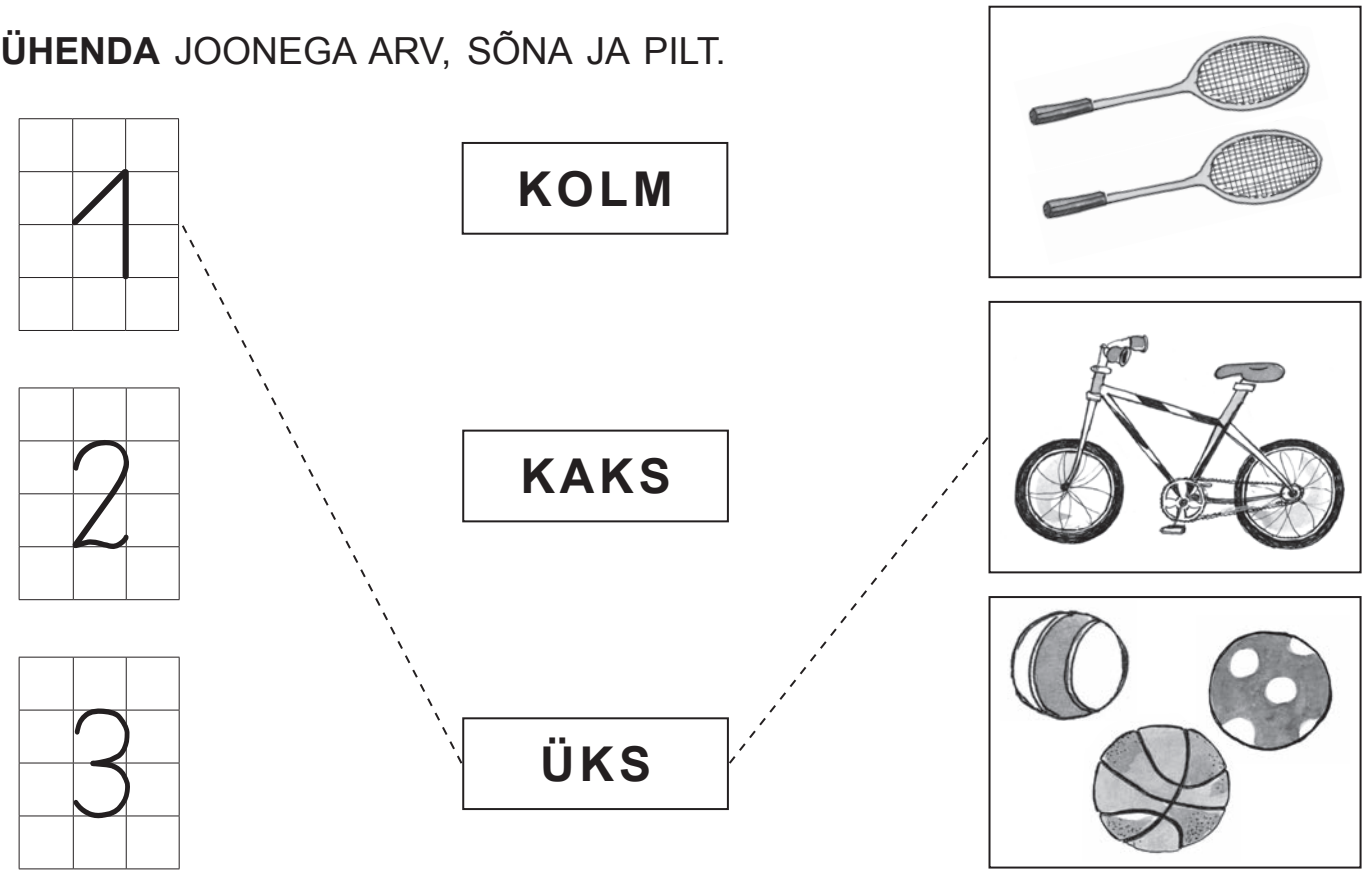

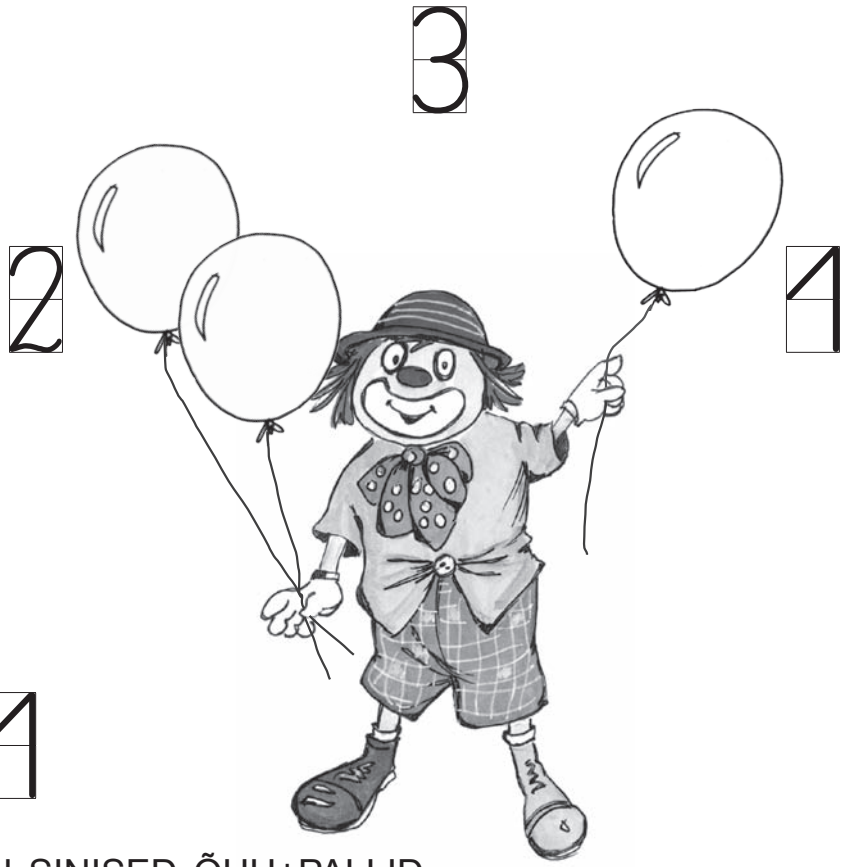

RÄÄGI. 3 ON 2 JA 1

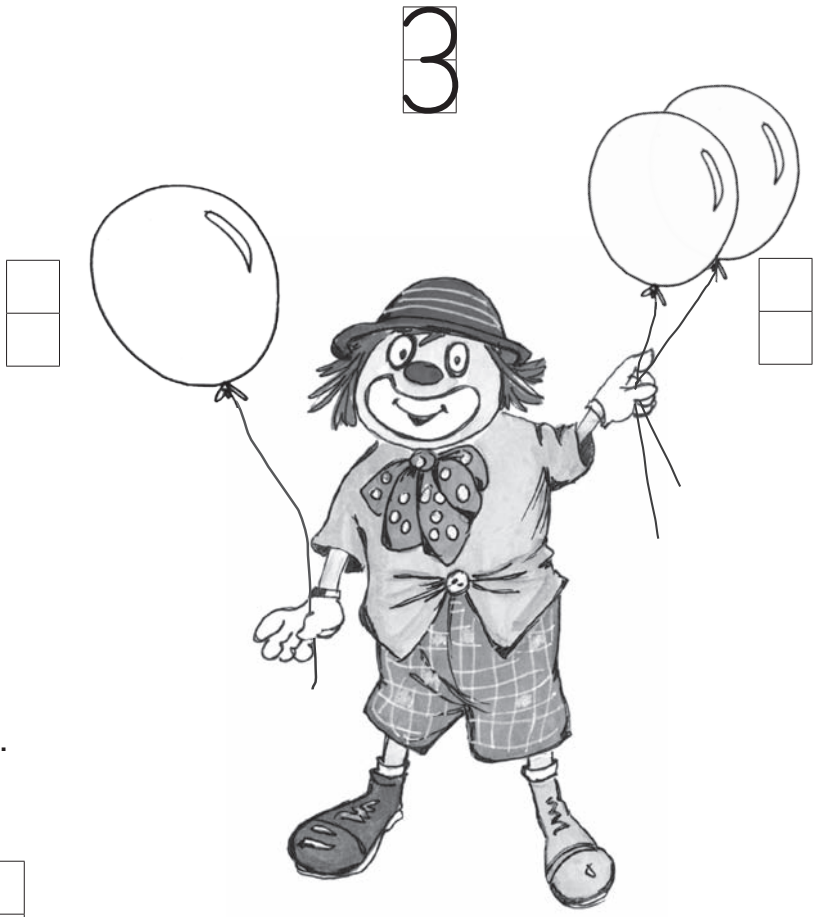

VÄRVI. PAREMAS KÄES ON SINISED ÕHU+PALLID.
VASAKUS KÄES ON ROHELINE ÕHU+PALL.

KIRJUTA PUUDUVAD ARVUD.

RÄÄGI. ON JA

KIRJUTA PUUDUVAD ARVUD.

3

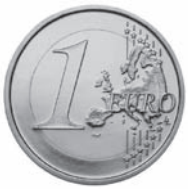

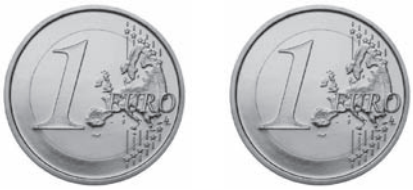

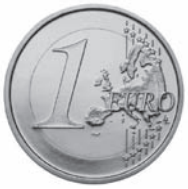

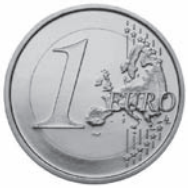

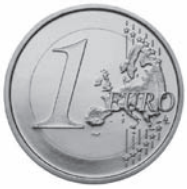

RÄÄGI.

ON

JA

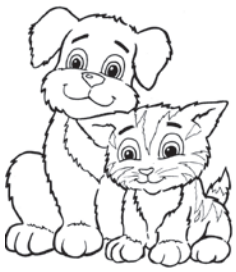

KIRJUTA PUUDUVAD ARVUD. **RÄÄGI.**

2

1 JA

3

1 JA

2 JA

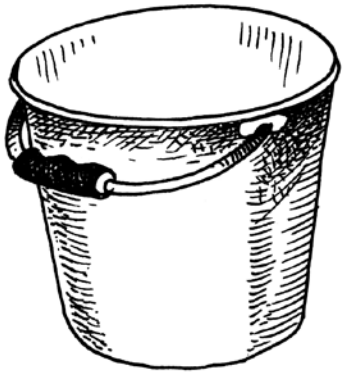

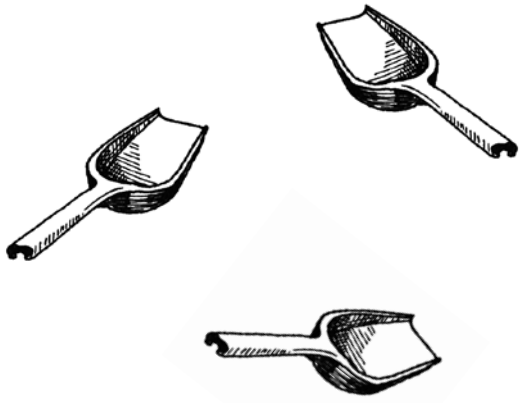

VÕRDLE HULKI.

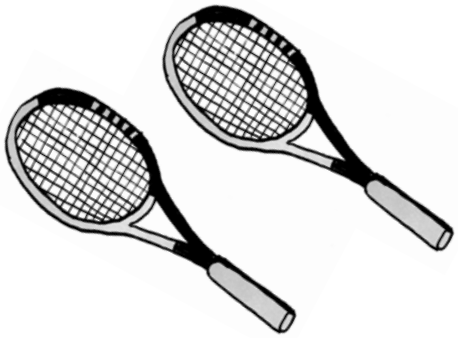

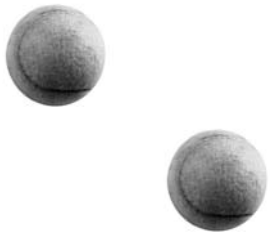

1 ÄMBER ON ..... KUI 3 KÜHVLIT.

ROHKEM
VÄHEM
NII+SAMA PALJU

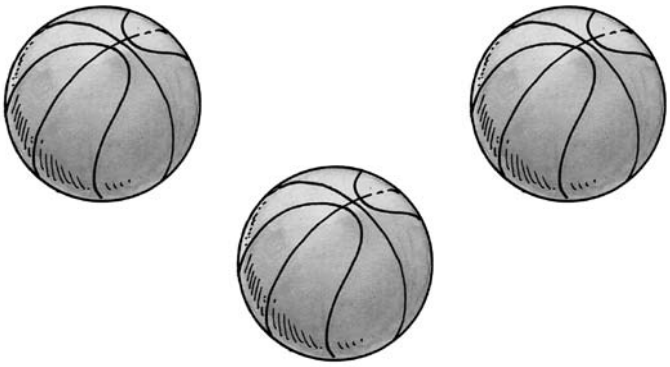

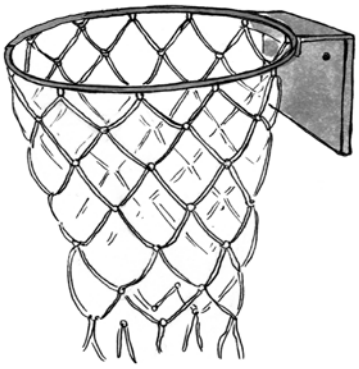

2 REKETIT ON ..... KUI 2 PALLI.

ROHKEM
VÄHEM
NII+SAMA PALJU

3 KORV+PALLI ON ..... KUI 1 KORV.

ROHKEM
VÄHEM
NII+SAMA PALJU

VÕRDLE HULKI.

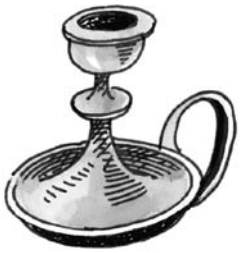

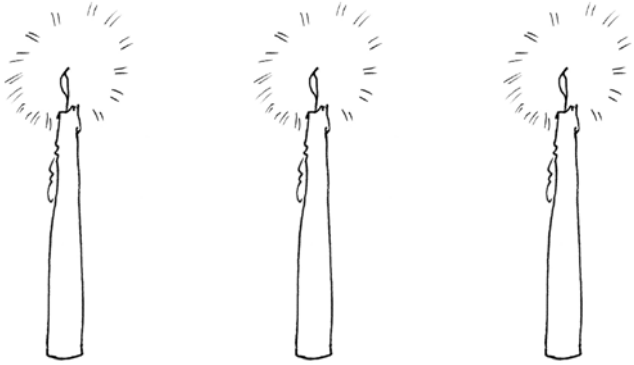

1 KÜÜNLA+JALG ON ..... KUI 3 KÜÜNALT.

ROHKEM
VÄHEM
NII+SAMA PALJU

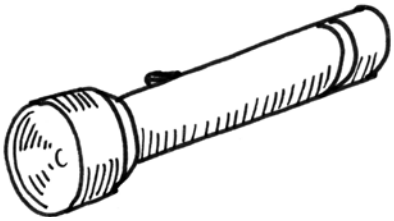

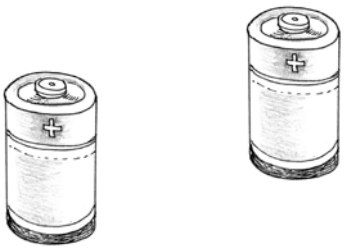

1 TASKU+LAMP ON ..... KUI 2 PATAREID.

ROHKEM
VÄHEM
NII+SAMA PALJU

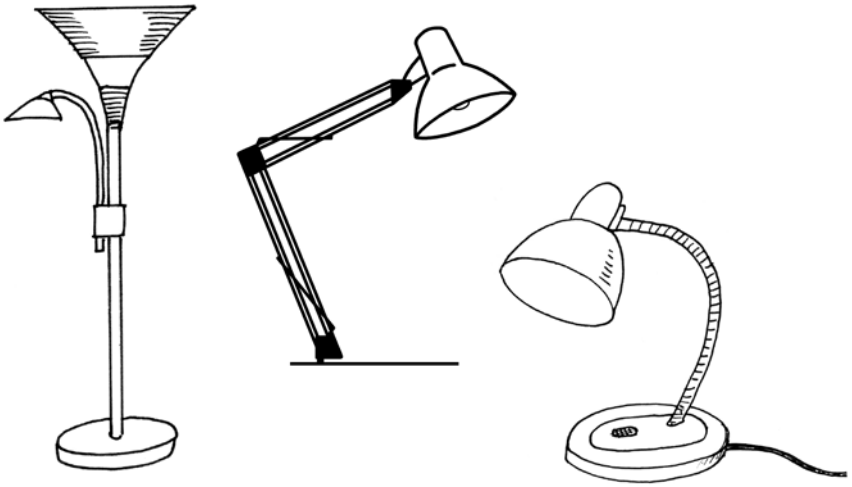

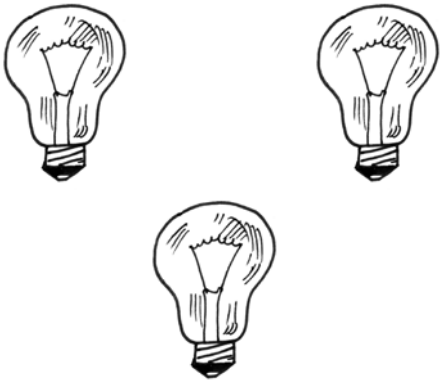

3 LAMPI ON ..... KUI 3 ELEKTRI+PIRNI.

ROHKEM
VÄHEM
NII+SAMA PALJU

VÕRDLE HULKI JA ARVE.

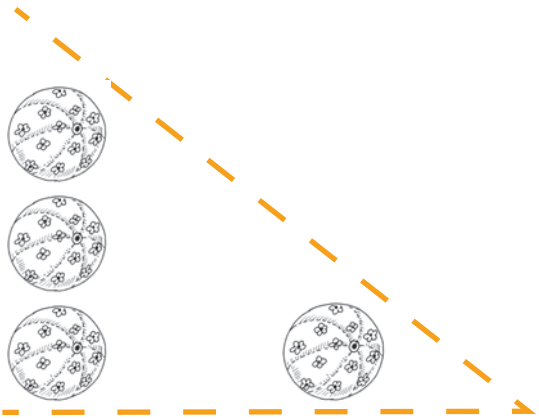

VÕRDLE HULKI.

KOLM PALLI ON **ROHKEM** KUI ÜKS PALL.

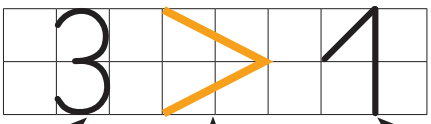

VÕRDLE ARVE.

KOLM ON **SUUREM** KUI **ÜKS**.

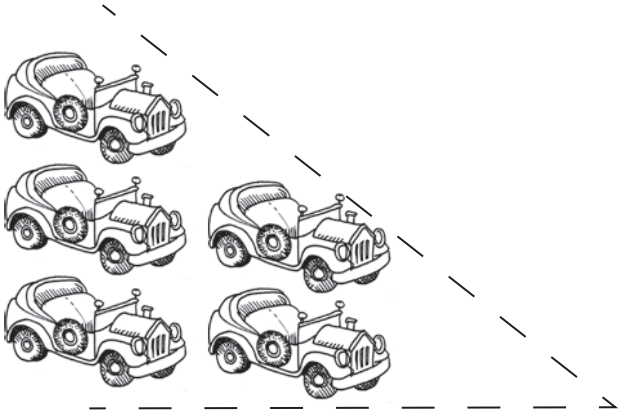

VÕRDLE HULKI.

KOLM AUTOT ON _____ KUI KAKS AUTOT.

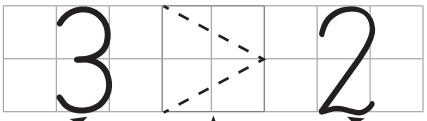

VÕRDLE ARVE.

KOLM ON _____ KUI KAKS.

JÄTKA RIDA.

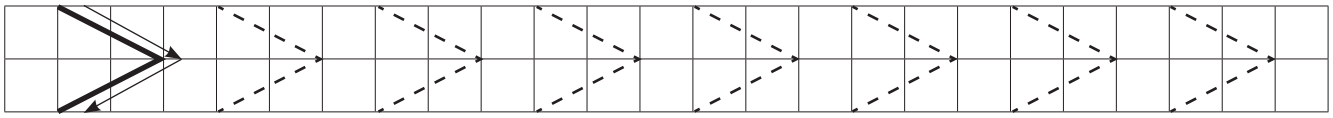

VÕRDLE HULKI JA ARVE.

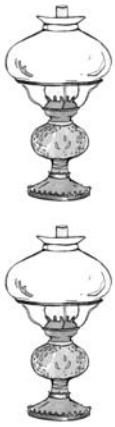

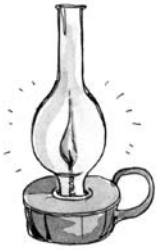

KAKS LAMPI ON _____ KUI ÜKS LAMP.

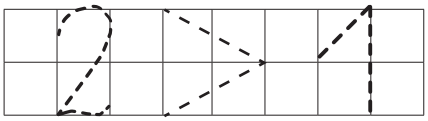

KAKS ON _____ KUI ÜKS.

SUUREM

ROHKEM

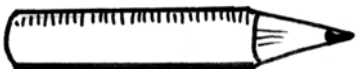

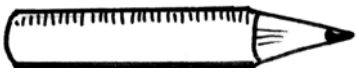

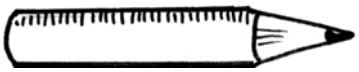

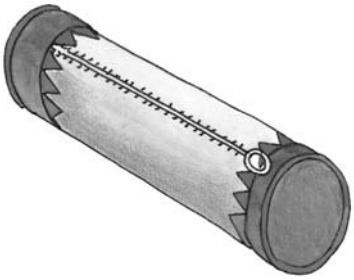

KOLM PLIIATSIT ON _____ KUI ÜKS PINAL.

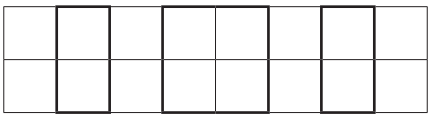

KOLM ON _____ KUI ÜKS.

ROHKEM

SUUREM

VÄRVI NEED, MIDA ON ROHKEM.

VÕRDLE HULKI JA ARVE.

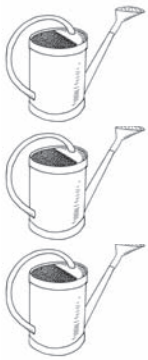

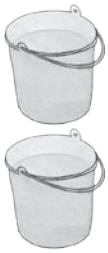

..... ON ☐ KUI ..... .

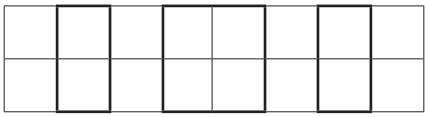

..... ON ☐ KUI ..... .

SUUREM

ROHKEM

KIRJUTA PUUDUVAD ARVUD JA MÄRGID.

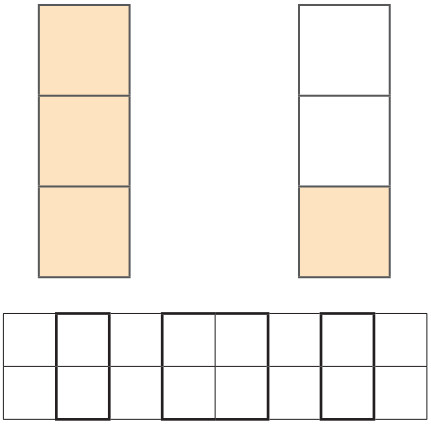

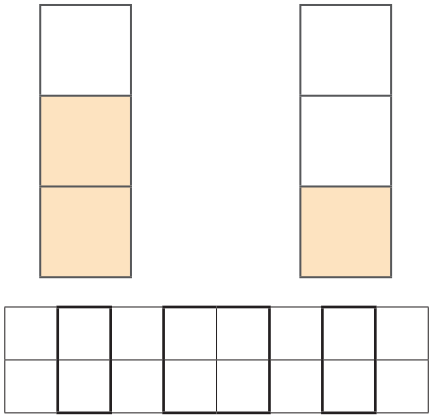

VÄRVI VAJALIK ARV RUUTE. **VÕRDLE** ARVE. **KIRJUTA** MÄRK.

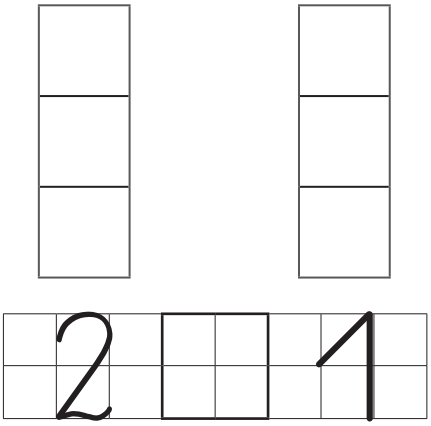

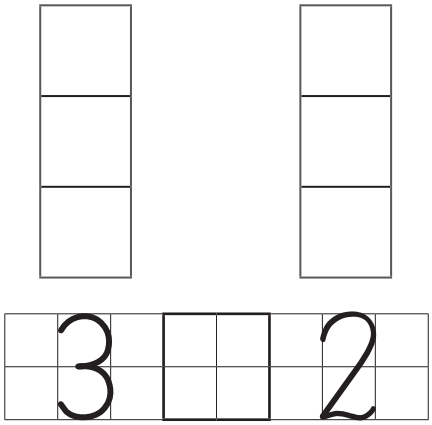

VÕRDLE HULKI JA ARVE.

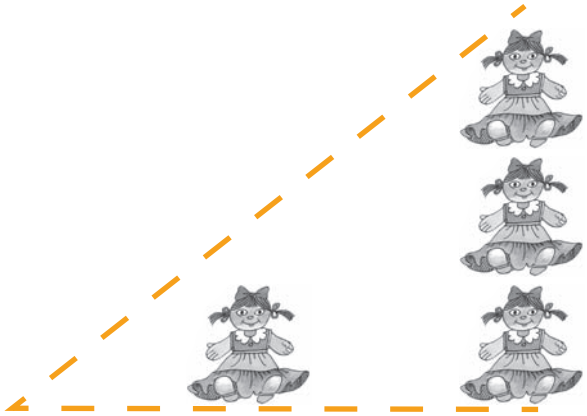

VÕRDLE HULKI.

ÜKS NUKK ON **VÄHEM** KUI KOLM NUKKU.

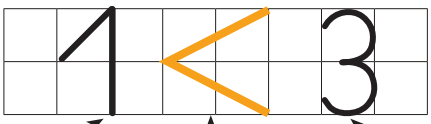

VÕRDLE ARVE.

ÜKS ON **VÄIKSEM** KUI **KOLM**.

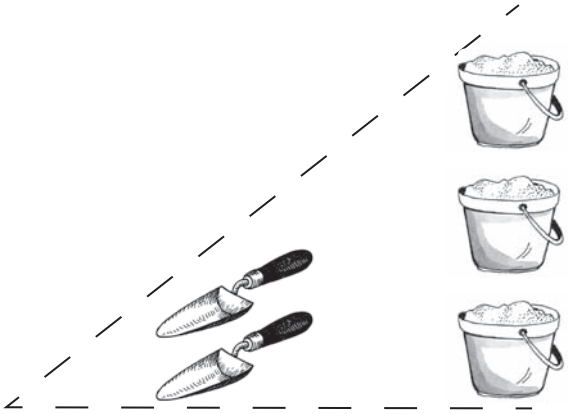

VÕRDLE HULKI.

KAKS KÜHVLIT ON _____ KUI KOLM ÄMBRIT.

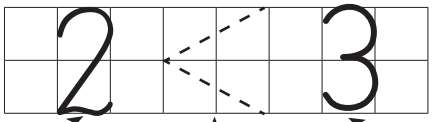

VÕRDLE ARVE.

KAKS ON _____ KUI KOLM.

VÄIKSEM

VÄHEM

JÄTKA RIDA.

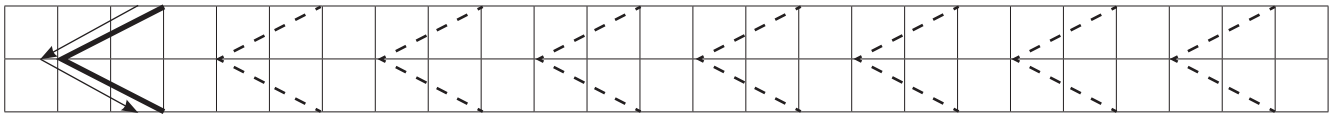

VÕRDLE HULKI JA ARVE.

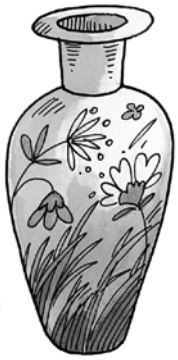

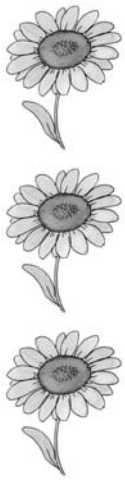

ÜKS VAAS ON _____ KUI KOLM LILLE.

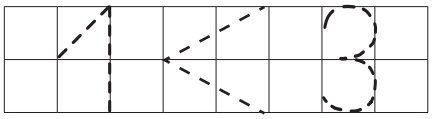

ÜKS ON _____ KUI KOLM.

VÄIKSEM

VÄHEM

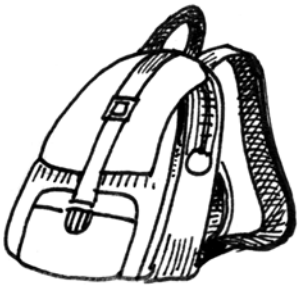

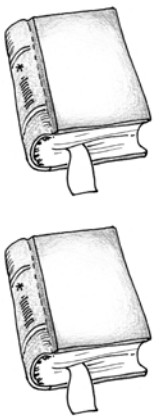

ÜKS KOTT ON _____ KUI KAKS RAAMATUT.

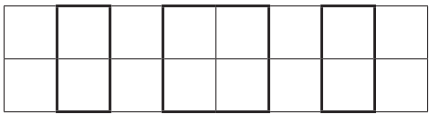

ÜKS ON _____ KUI KAKS.

VÄHEM

VÄIKSEM

VÄRVI NEED, MIDA ON VÄHEM.

VÕRDLE HULKI JA ARVE.

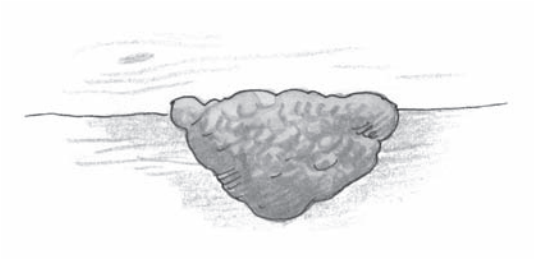

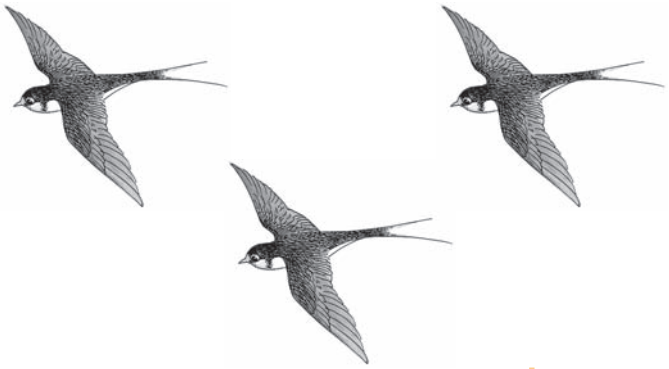

..... ON ☐ KUI ..... .

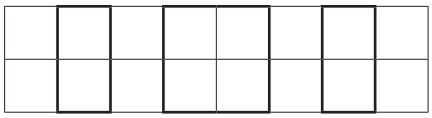

..... ON ☐ KUI ..... .

VÄIKSEM

VÄHEM

KIRJUTA PUUDUVAD ARVUD JA MÄRGID.

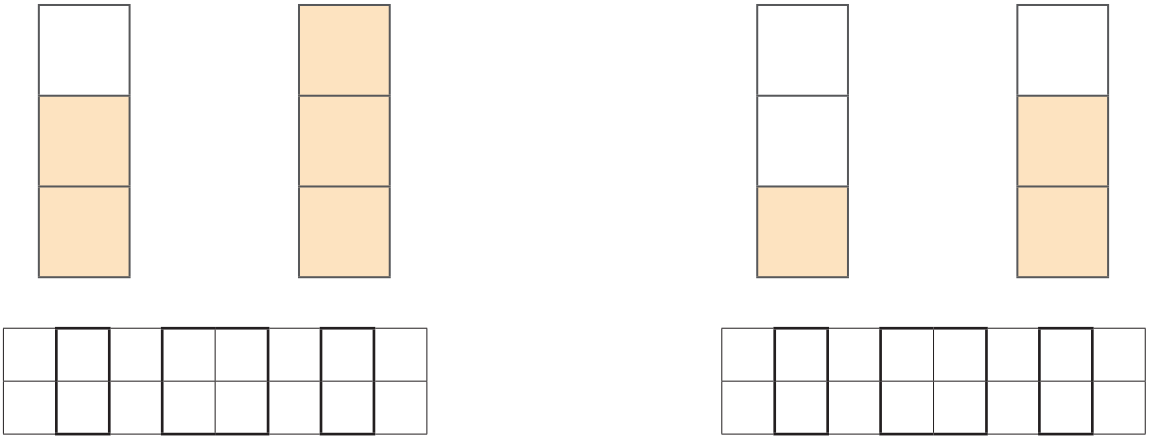

VÄRVI VAJALIK ARV RUUTE. **VÕRDLE** ARVE. **KIRJUTA** MÄRK.

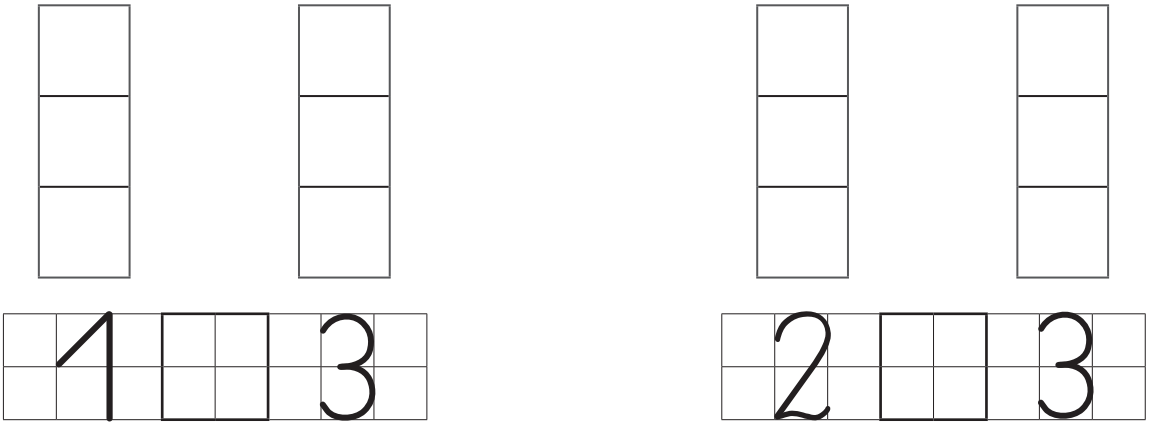

VÕRDLE HULKI JA ARVE.

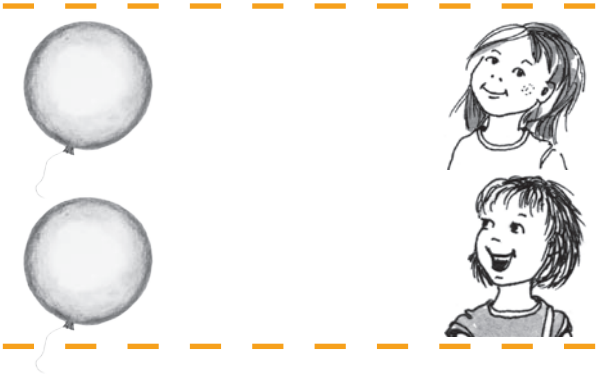

KAKS ÕHU+PALLI ON **NII+SAMA PALJU** KUI KAKS TÜDRUKUT.
ÕHU+PALLE JA TÜDRUKUID ON **VÕRDSELT**.

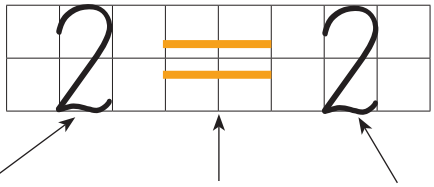

KAKS ON **VÕRDNE** KAHE**GA**.

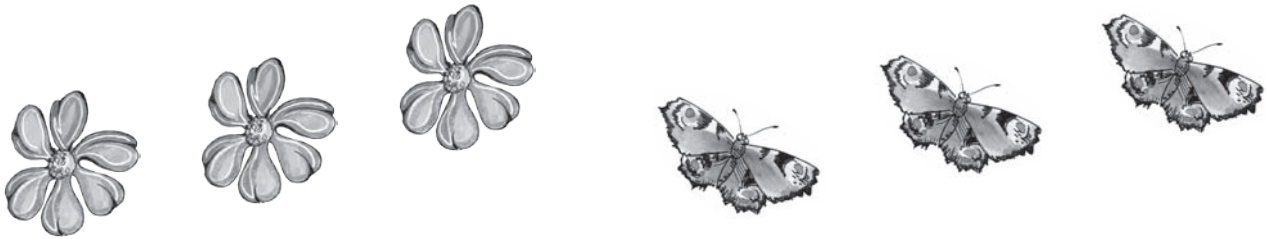

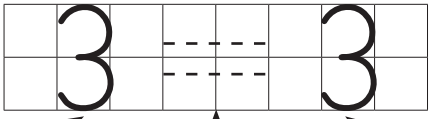

KOLM LILLE ON _____ KUI KOLM LIBLIKAT.

LILLI JA LIBLIKAID ON _____.

KOLM ON _____ KOLME**GA**.

NII+SAMA PALJU
VÕRDSELT
VÕRDNE

JÄTKA RIDA.

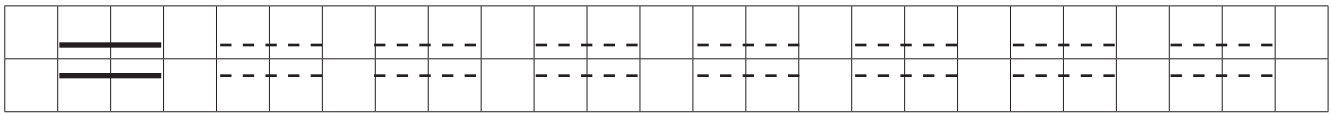

VÕRDLE HULKI JA ARVE.

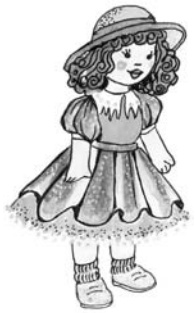

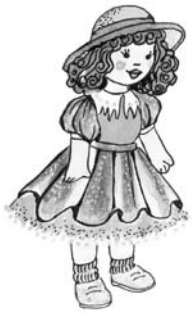

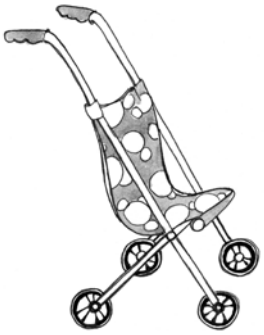

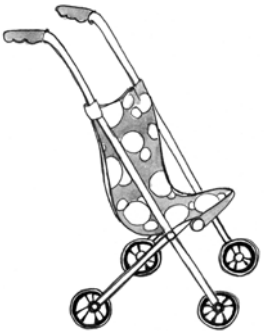

KAKS NUKKU ON ☐ KUI KAKS VANKRIT.

2 = 2

KAKS ON ☐ KAHE**GA**.

NII+SAMA PALJU VÕRDNE

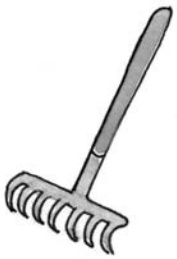

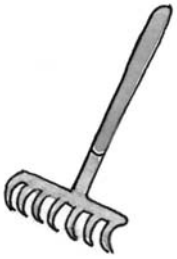

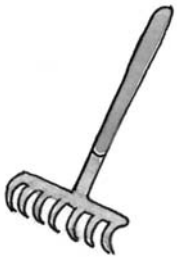

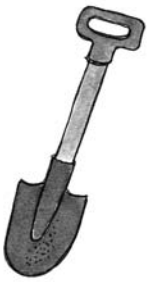

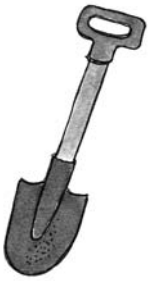

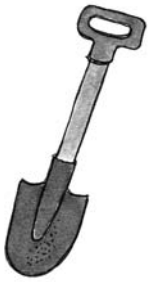

..... ON ☐ KUI ..... .

..... ON ☐ .....**GA**.

NII+SAMA PALJU VÕRDNE

VÕRDLE HULKI JA ARVE.

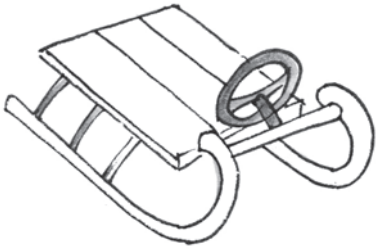

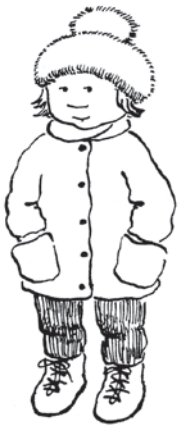

..... ON ☐ KUI ..... .

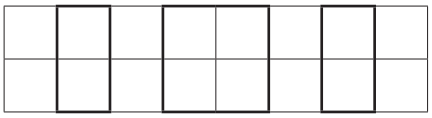

..... ON ☐ .....**GA**.

NII+SAMA PALJU VÕRDNE

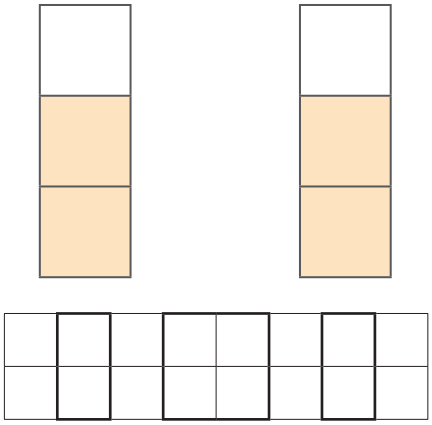

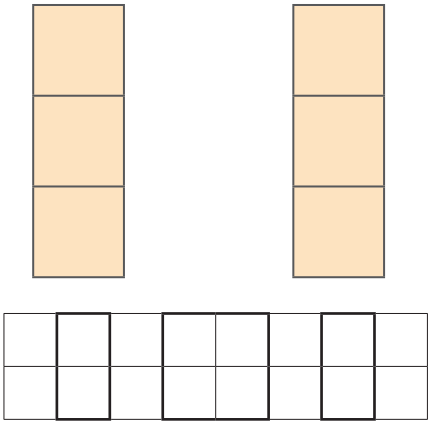

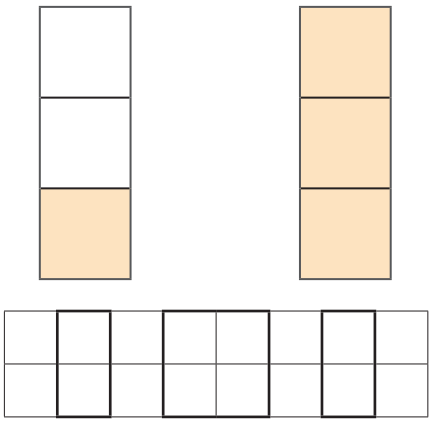

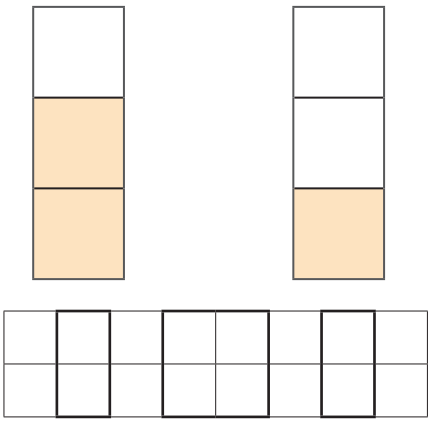

KIRJUTA PUUDUVAD ARVUD JA MÄRGID.

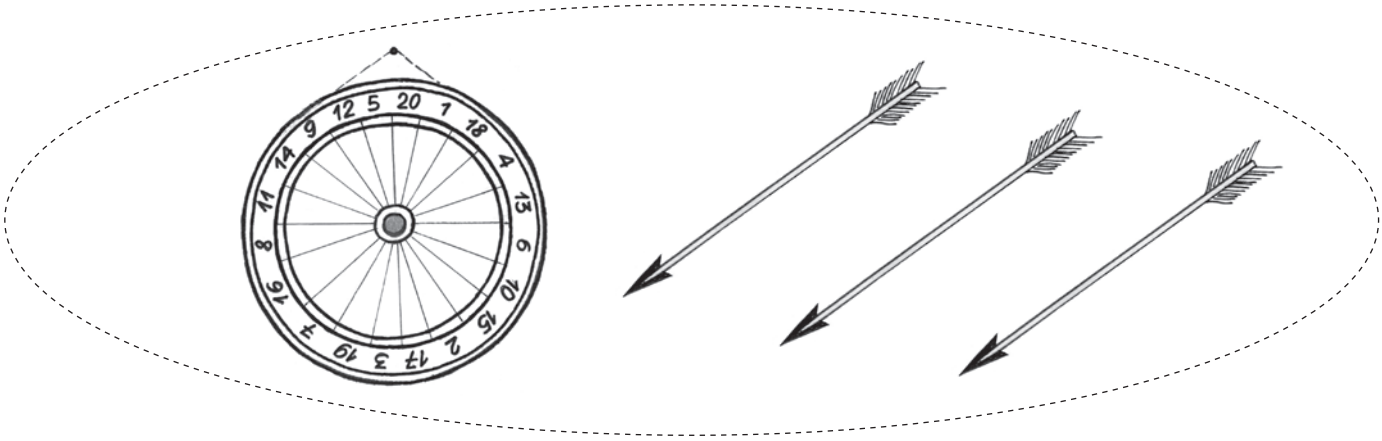

PIIRA NOOLE+MÄNG JOONEGA.

VÄRVI NOOLED.

PIIRA KURIKA+MÄNG JOONEGA.

PIIRA KURIKAD JOONEGA.

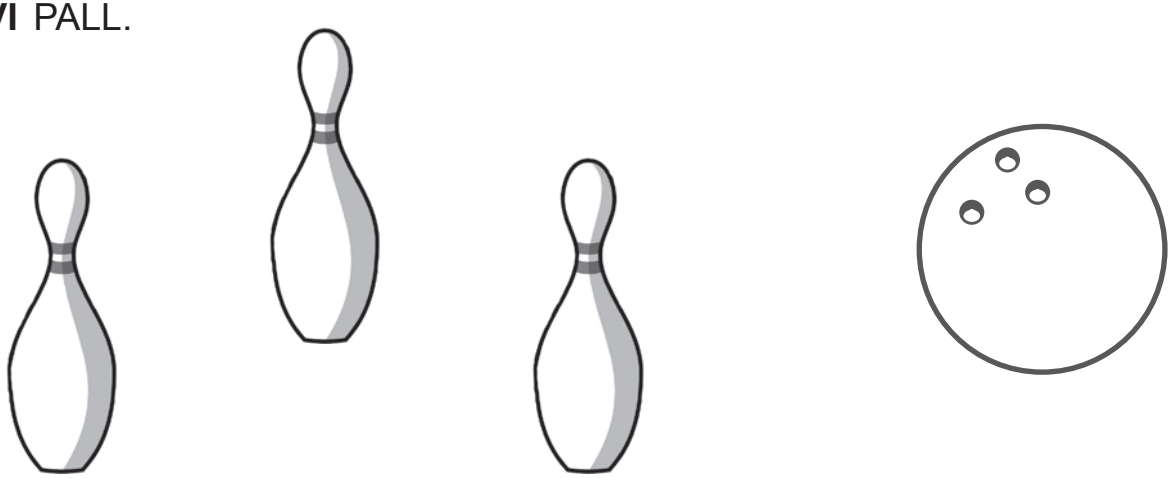

VÄRVI PALL.

PIIRA TÄRINGUD JOONEGA.

VÄRVI NUPUD.

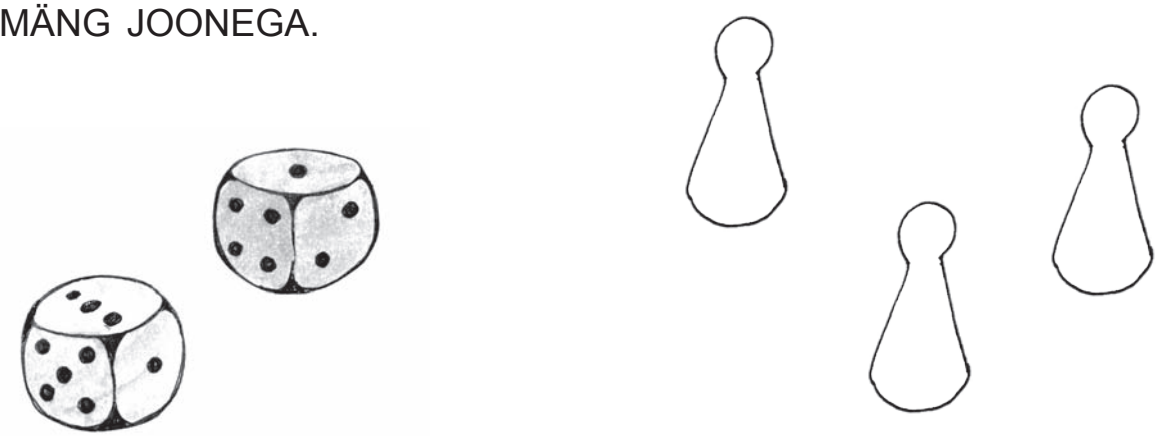

PIIRA MÄNG JOONEGA.

MITMES?

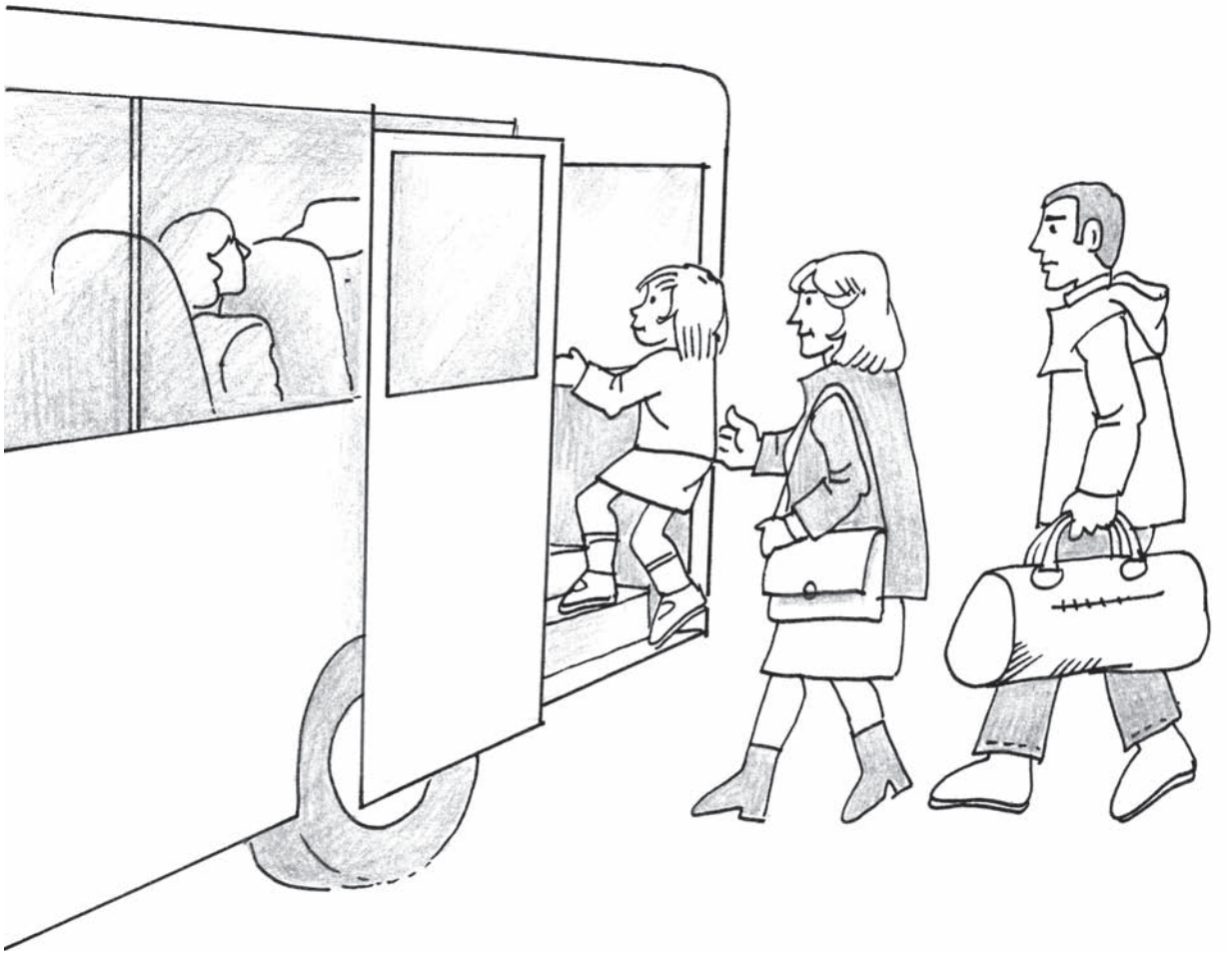

RÄÄGI. TÜDRUK ON ..... .
EMA ON ..... .
ISA ON **KOLMAS**.

TEINE
ESIMENE

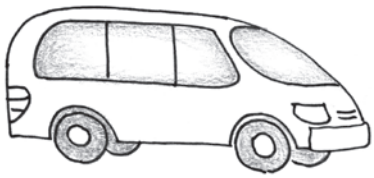

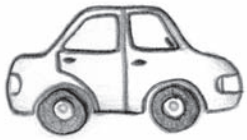

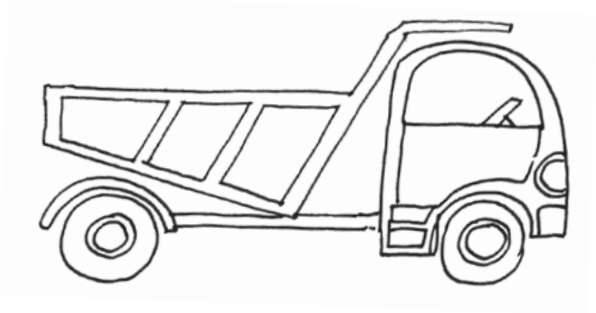

RÄÄGI. ..... ON TEINE.
..... ON KOLMAS.
..... ON ESIMENE.

AUTO+BUSS
VEO+AUTO
SÕIDU+AUTO

VÄRVI KOLMAS SÕIDUK.

MITU? MITMES?

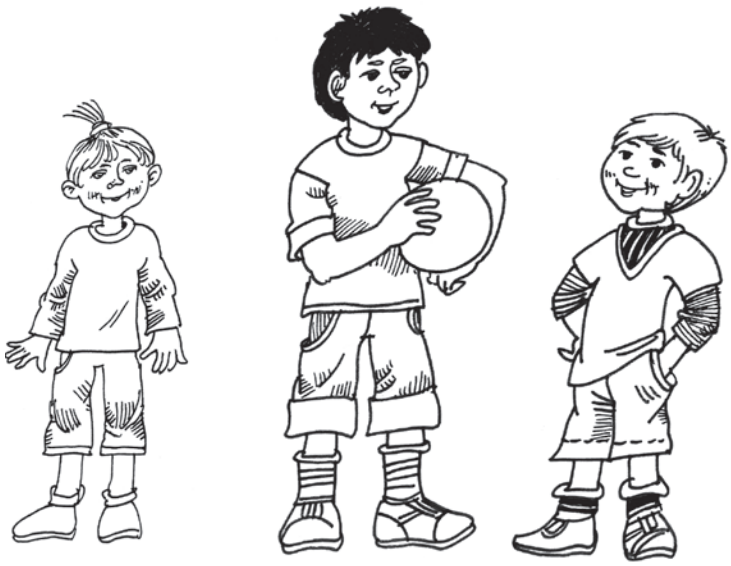

MITU LAST ON REAS? MITU POISSI ON? MITU TÜDRUKUT ON?

RÄÄGI. PIKK POISS ON ..... .
LÜHIKE POISS ON .....
TÜDRUK ON ..... .

ESIMENE
TEINE
KOLMAS

VÄRVI. KOLMEL LAPSEL ON SINISED PÜKSID.
KOLMANDAL LAPSEL ON KOLLANE SÄRK.

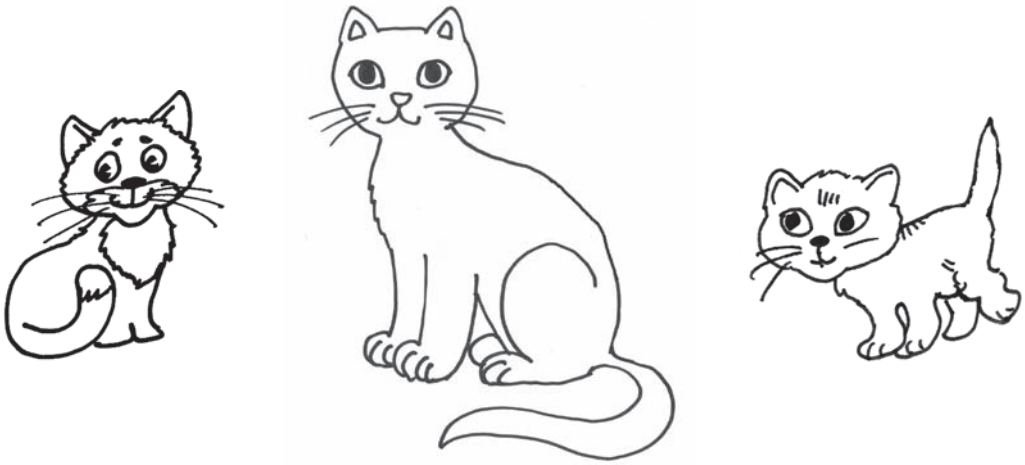

MITU KASSI ON REAS? MITU VÄIKEST KASSI ON? MITU SUURT KASSI ON?

RÄÄGI. ESIMENE KASS ON ..... .
TEINE KASS ON ..... .
KOLMAS KASS ON ..... .

SUUR
VÄIKE

VÄRVI KOLMAS KASS.

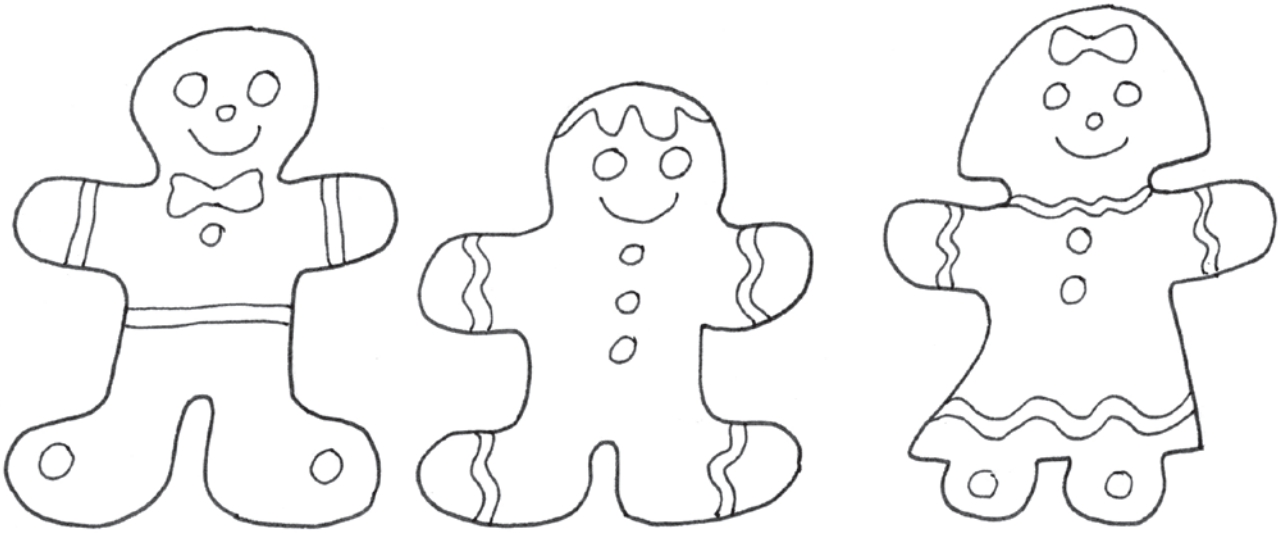

MITU PIPAR+KOOKI ON REAS? MITU PIPAR+KOOGI+POISSI ON?
MITU PIPAR+KOOGI+TÜDRUKUT ON?

VÄRVI. TEISEL PIPAR+KOOGIL ON KOLLASED NÖÖBID.
ESIMESEL PIPAR+KOOGIL ON ROHELINE NÖÖP.
KOLMANDAL PIPAR+KOOGIL ON PUNASED NÖÖBID.

VÄRVI ESIMENE JA KOLMAS PIPAR+KOOK.

MITU LUME+MEMME ON REAS? MITMES LUME+MEMM ON VÄIKE?

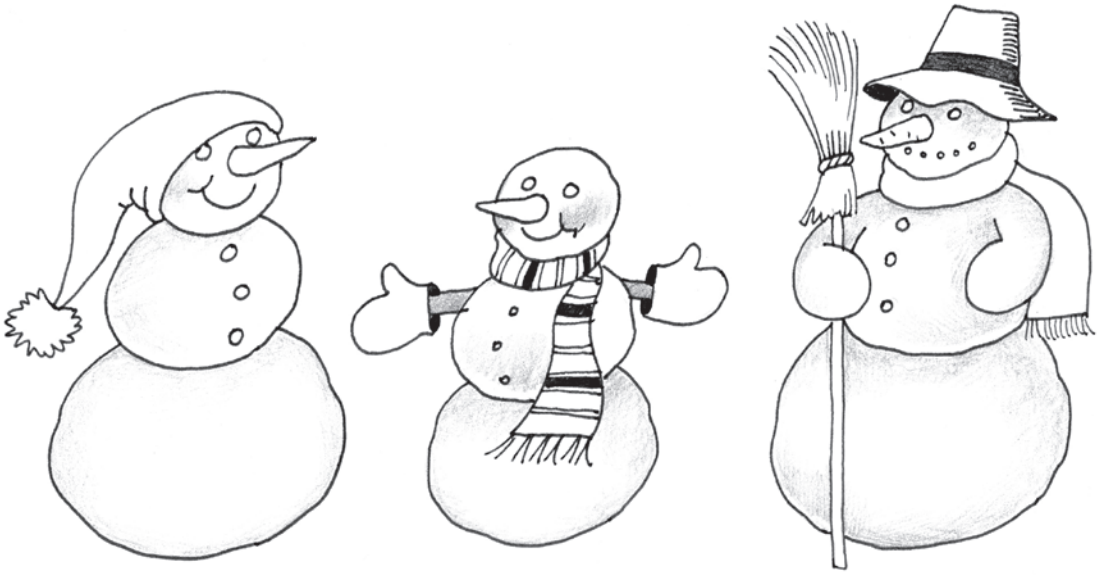

RÄÄGI. ..... LUME+MEMMEL ON KINDAD.
..... LUME+MEMMEL ON TUTI+MÜTS.
..... LUME+MEMMEL ON LUUD.

ESIMESEL
TEISEL
KOLMANDAL

VÄRVI KOLM LUME+MEMME.

RÄÄGI PILTIDE JÄRGI.

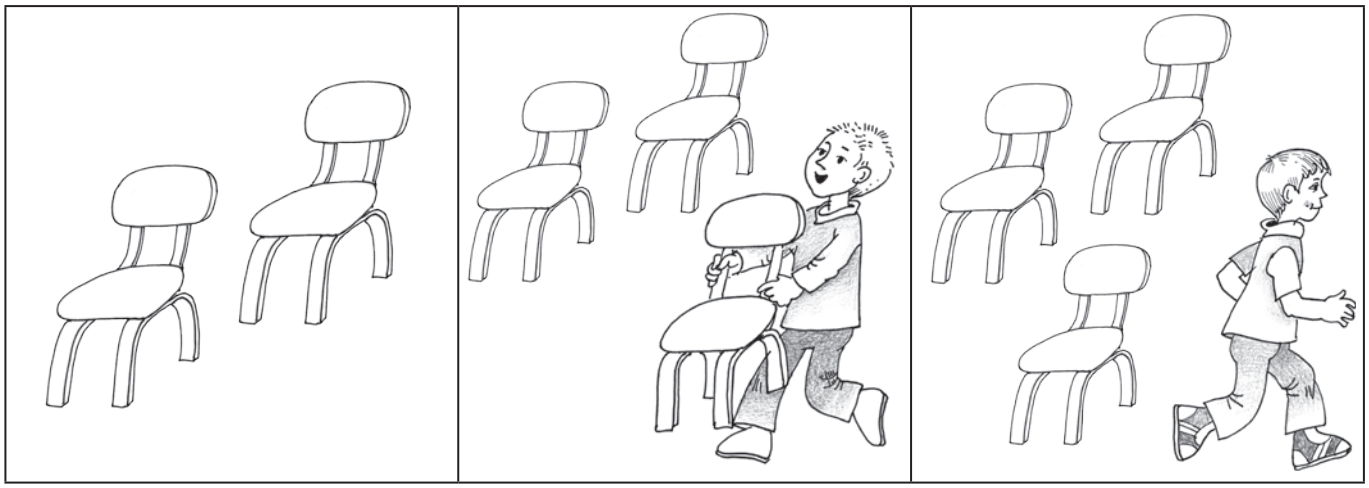

OLI _____ . _____ TOOB JUURDE _____ . NÜÜD ON _____ .

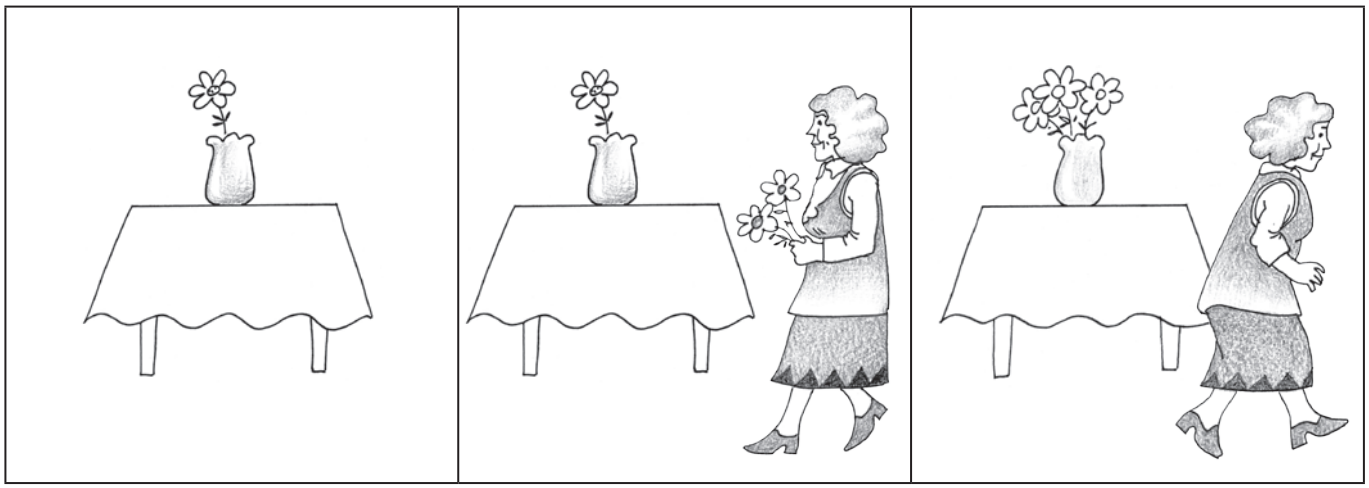

OLI _____ . _____ PANEB JUURDE _____ . NÜÜD ON _____ .

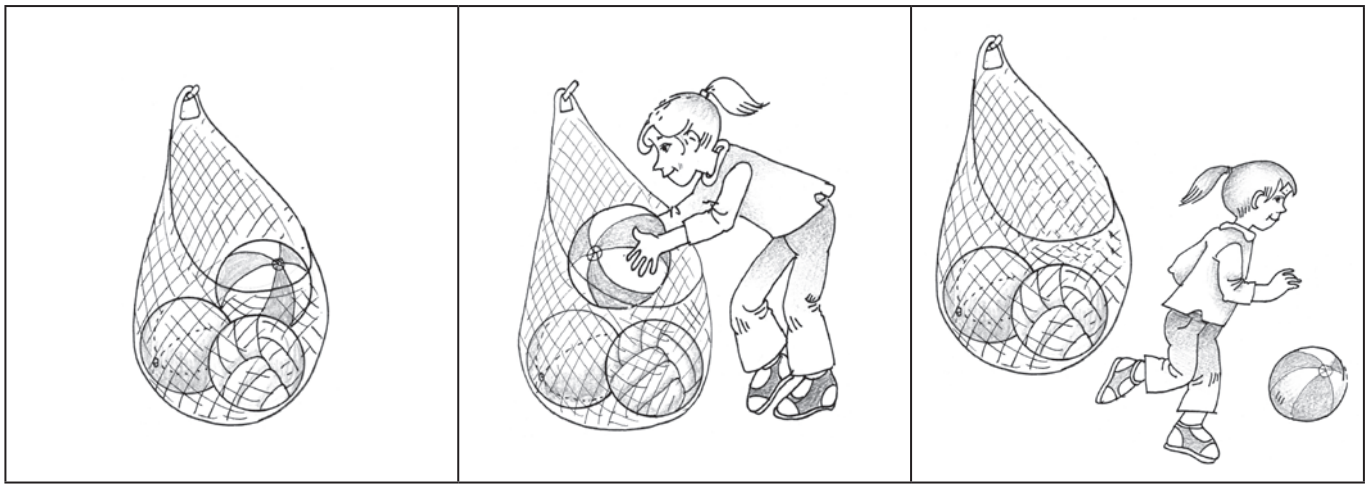

OLI _____ . _____ VÕTAB ÄRA _____ . NÜÜD ON _____ .

RÄÄGI PILTIDE JÄRGI. **ARVA** ÄRA, MIS ON PILDIL PEIDUS.

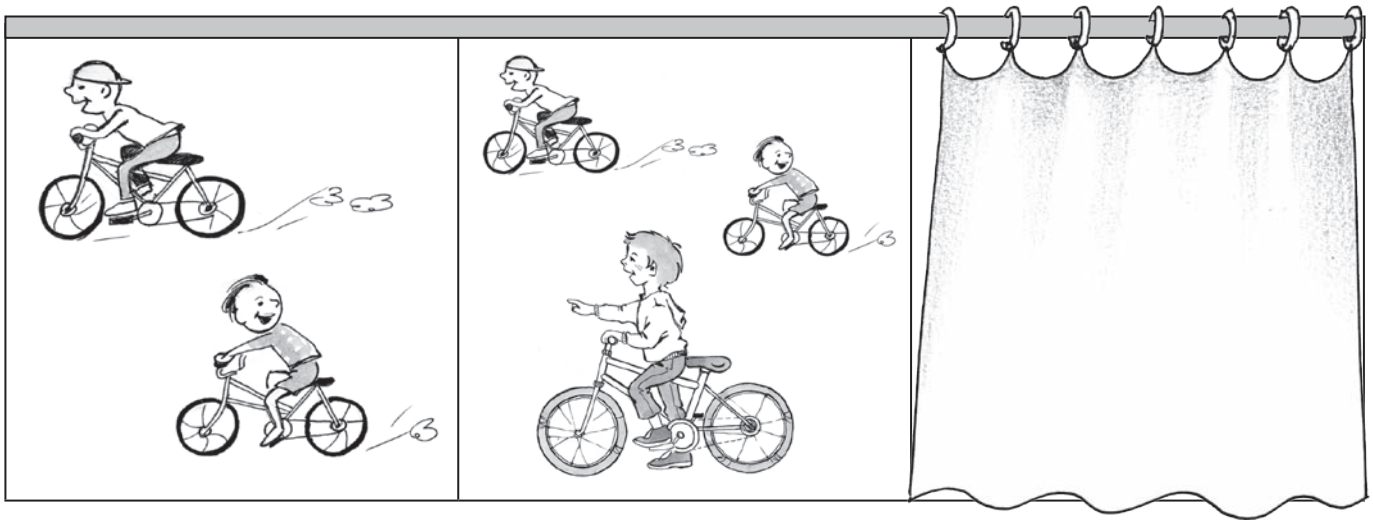

OLI _____ . _____ SÕIDAB JUURDE. NÜÜD ON _____ .

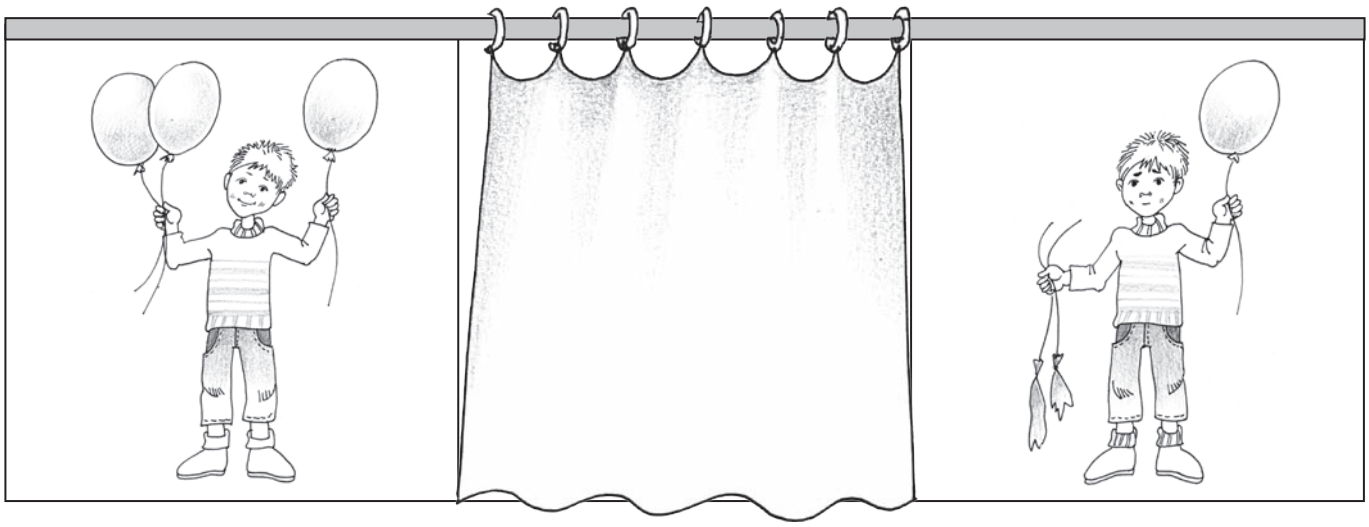

OLI _____ . _____ TEEB KATKI _____ . NÜÜD ON _____ .

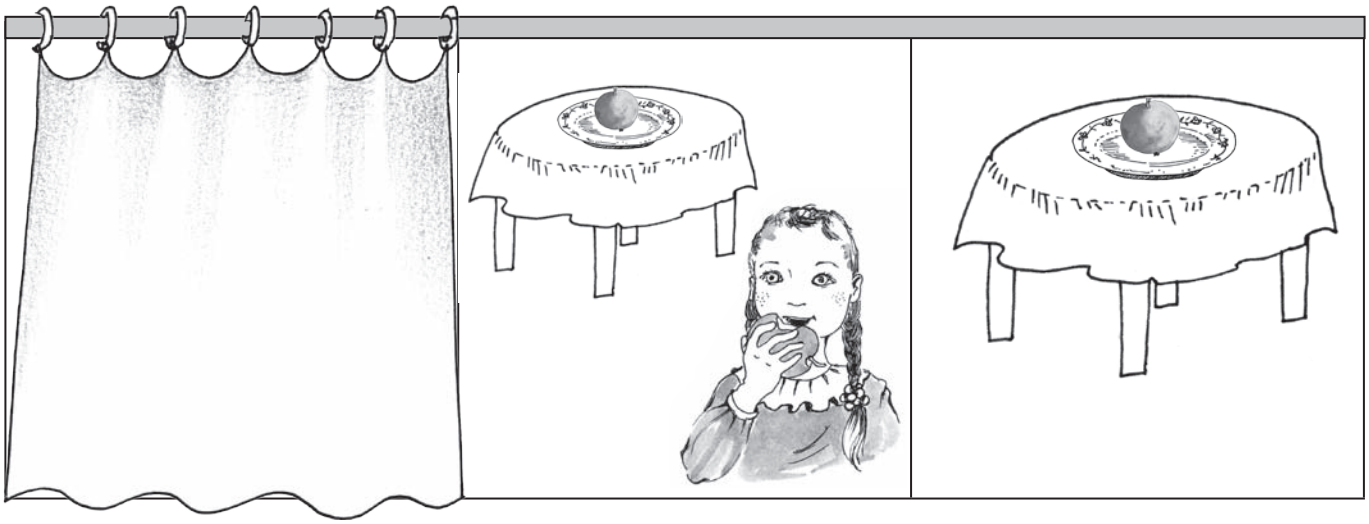

OLI _____ . _____ SÖÖB ÄRA _____ . NÜÜD ON _____ .

4 NELI

1 2 3 4

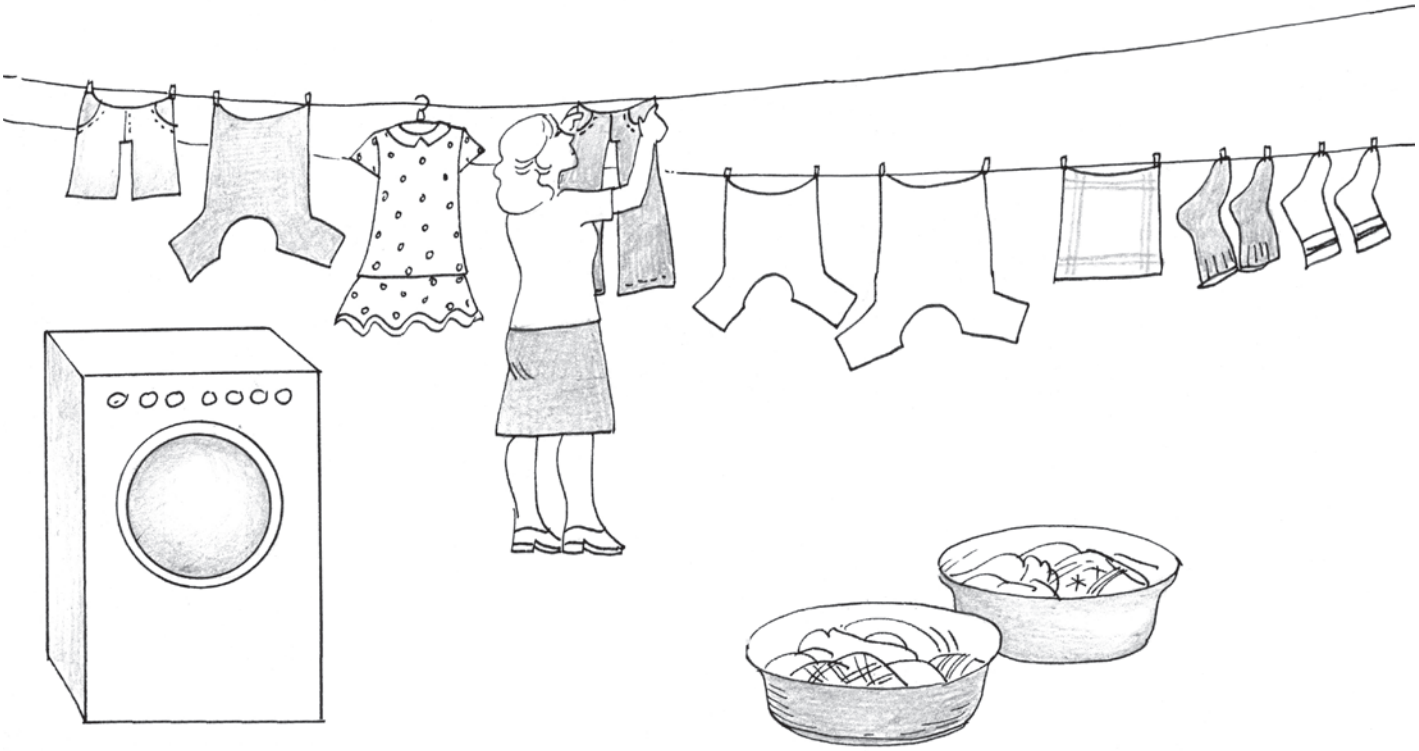

MIS ON PILDIL? MITU?

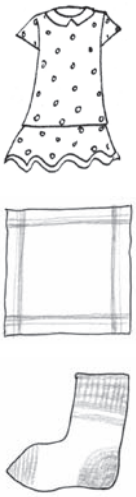

VÄRVI NII+SAMA PALJU RUUTE.

ERALDA IGAST HULGAST NELI ESET. **VÄRVI** NEED.

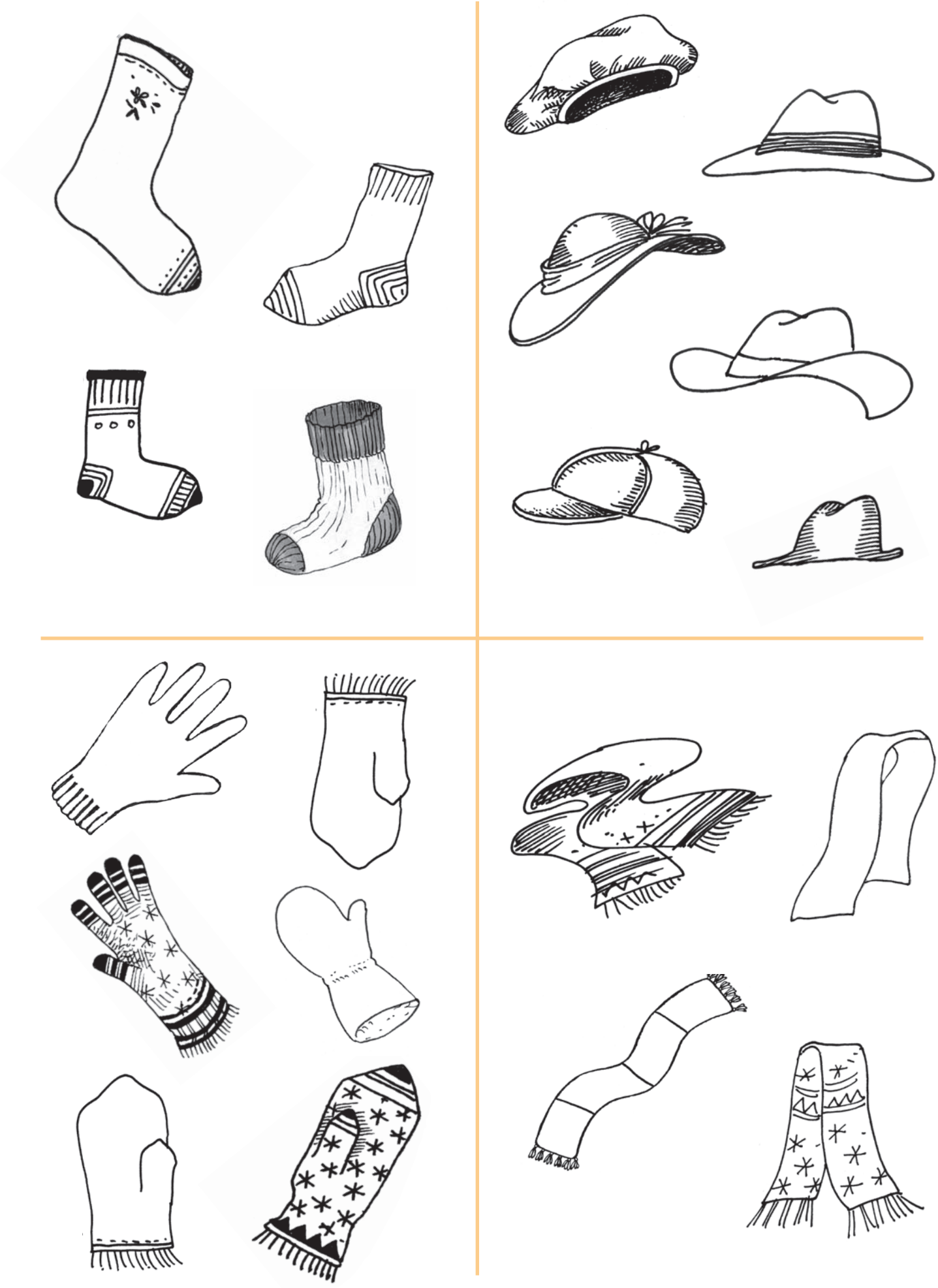

MITU ESET ON HULGAS? **TÕMBA** ÕIGELE ARVULE RING ÜMBER.

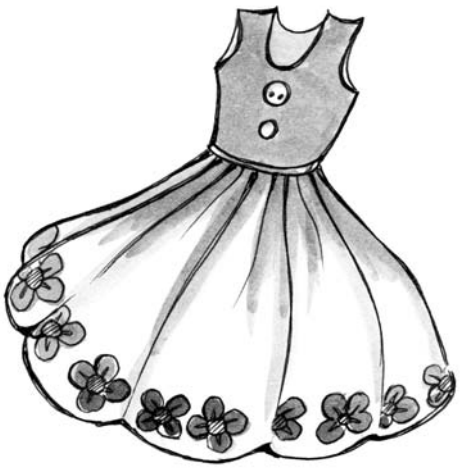

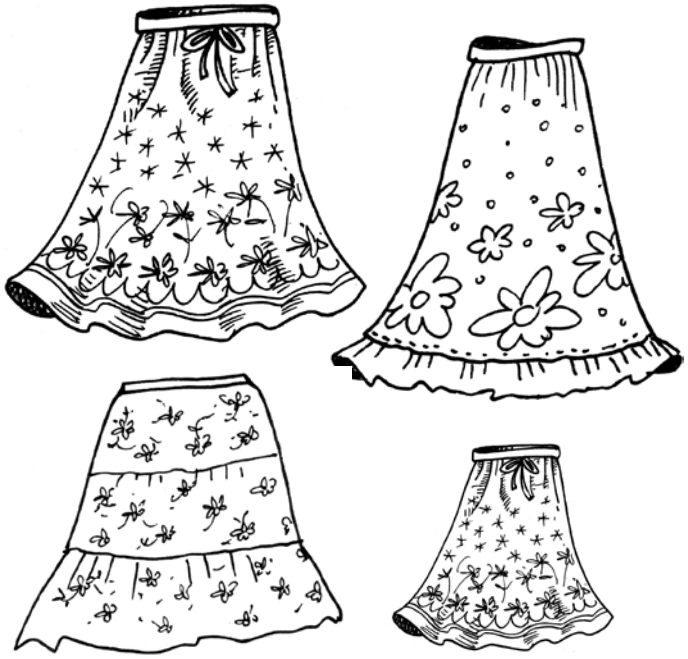

1 2 3 4

1 2 3 4

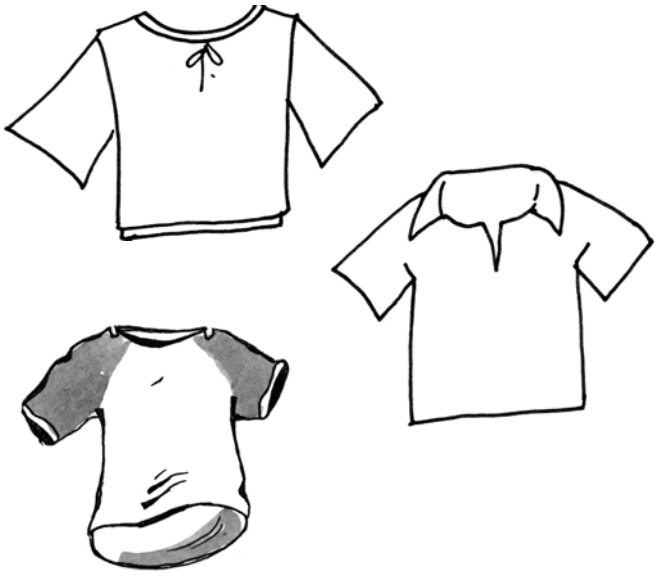

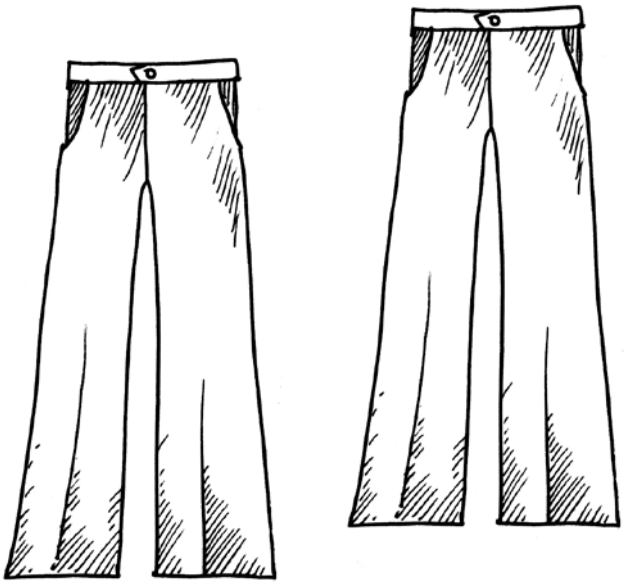

1 2 3 4

1 2 3 4

VÄRVI HULK, MILLES ON KOLM ESET.

JÄTKA RIDA.

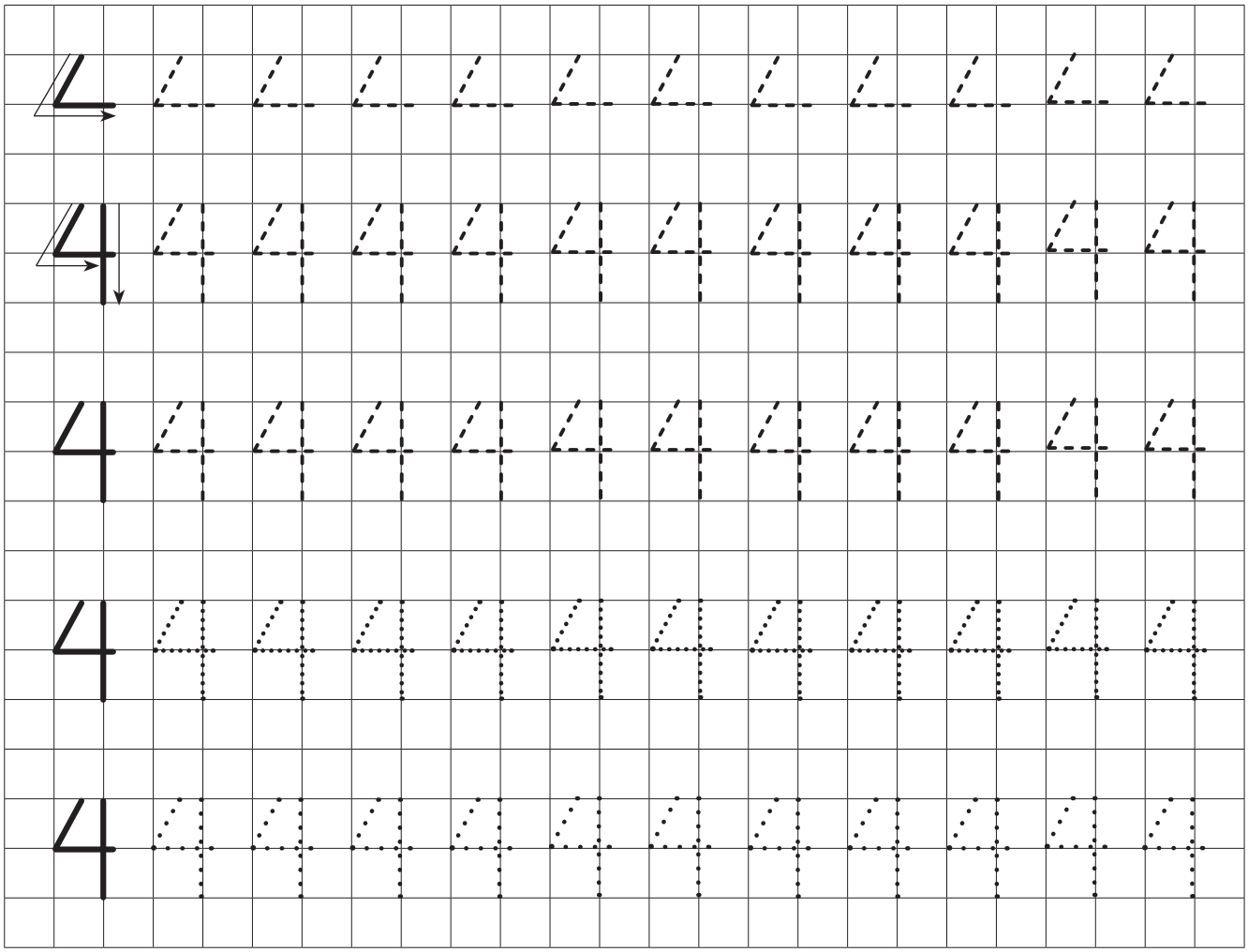

KIRJUTA PUUDUVAD NUMBRID.

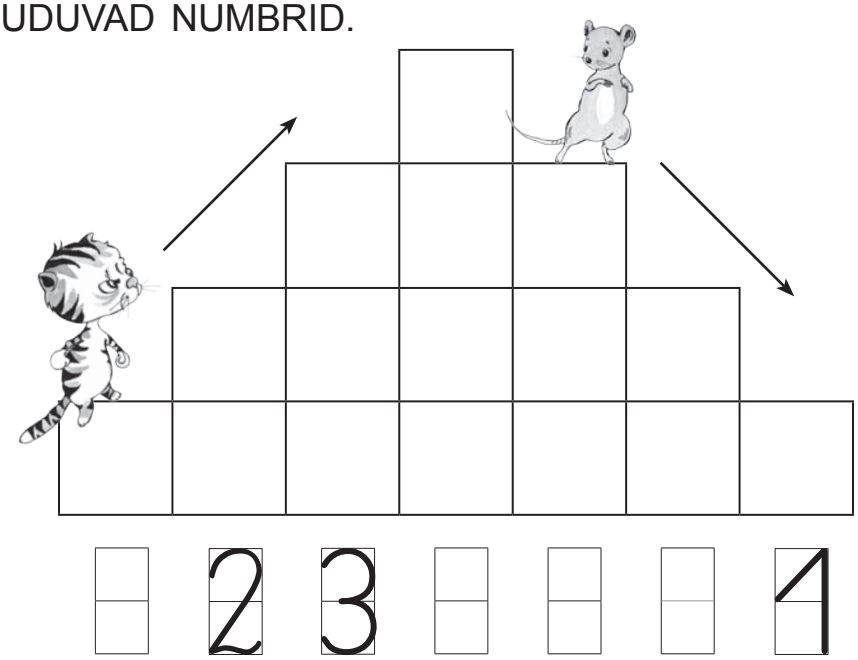

LOE ARVU+RIDA. **VÄRVI** RUUDUD.

KIRJUTA ÕIGE ARV.

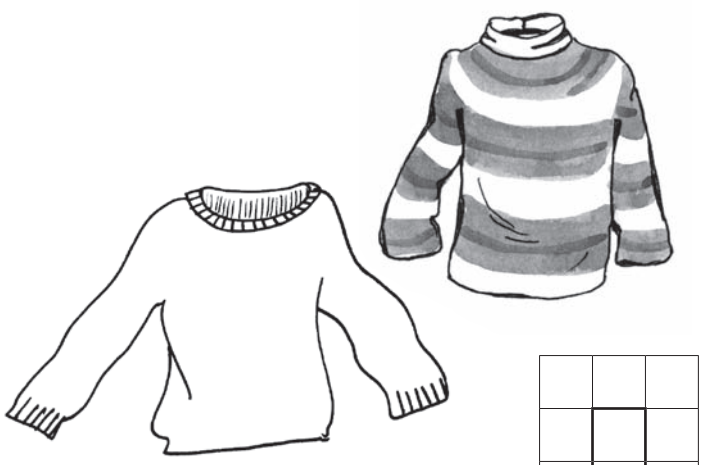

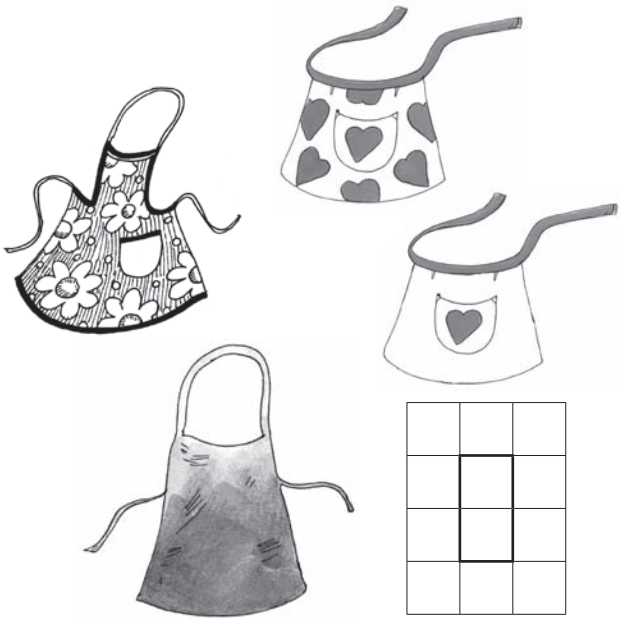

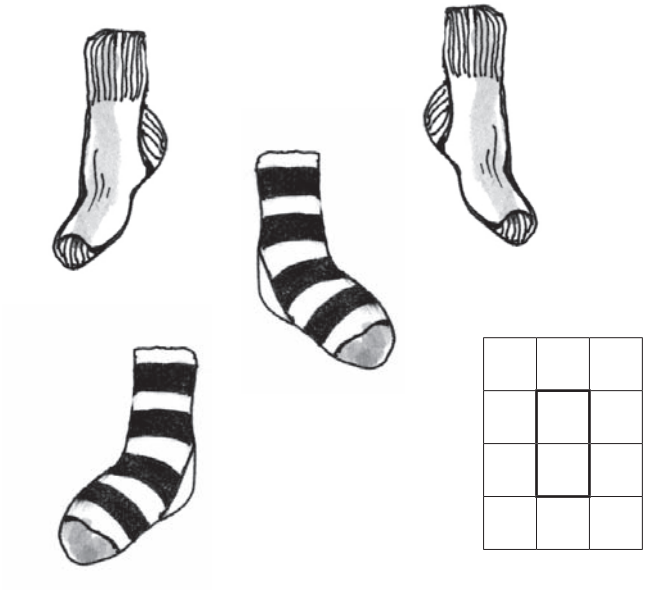

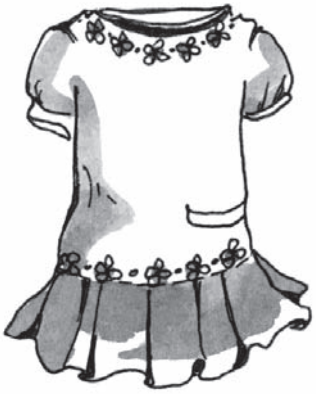

VÄRVI VAJALIK ARV RUUTE.

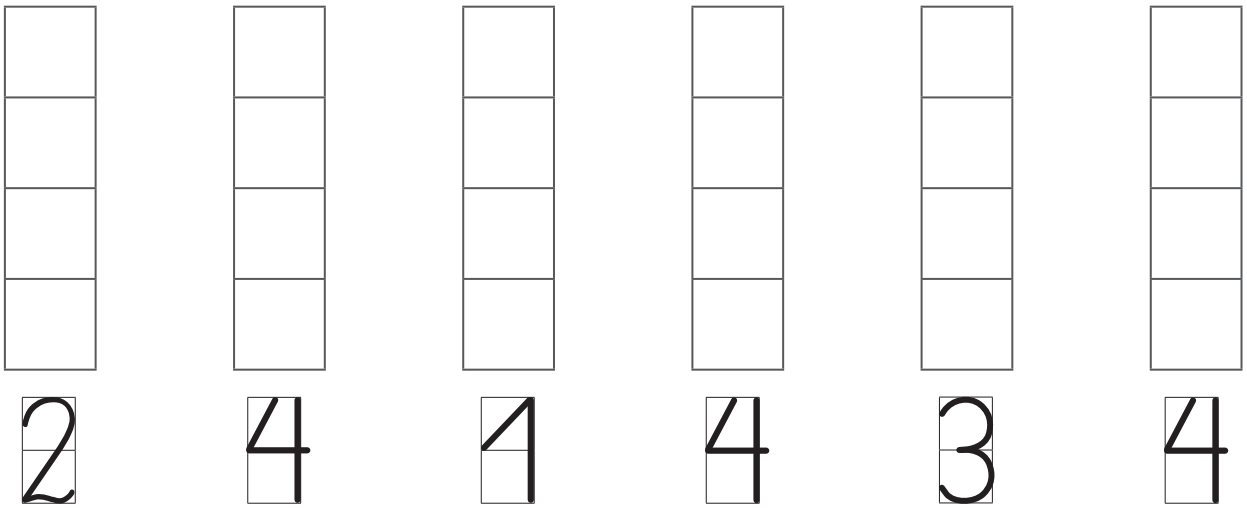

LEIA VALESTI KIRJUTATUD NUMBRID. **PÕHJENDA.**
ÕIGESTI KIRJUTATUD NUMBER KIRJUTA ÜLE.

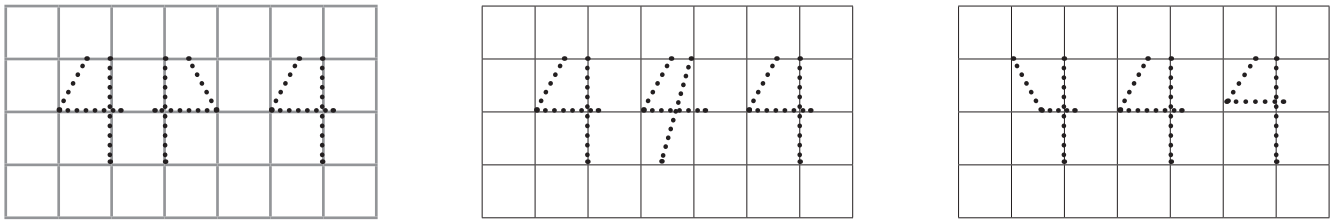

KIRJUTA ÕIGESTI.

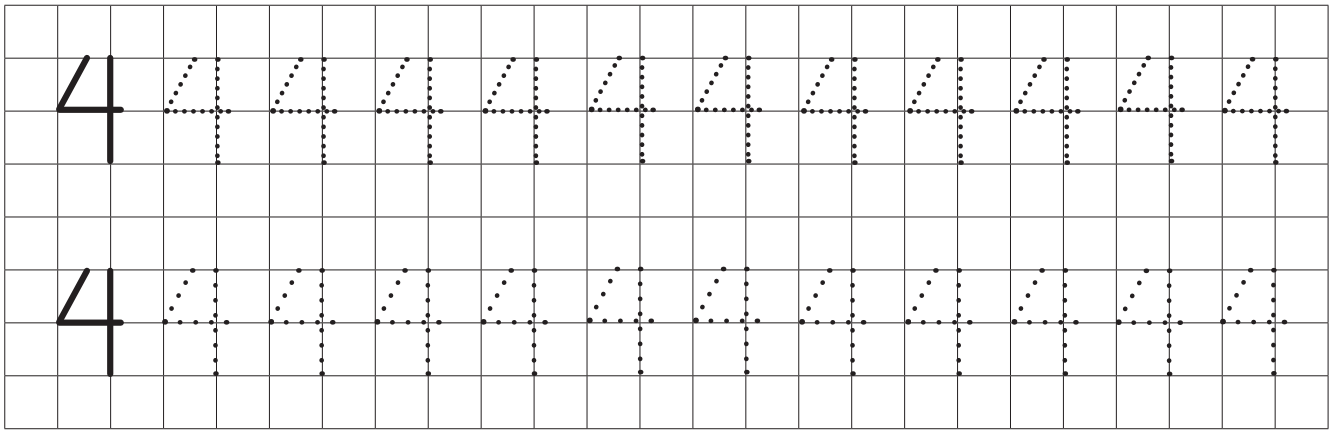

ÜHENDA JOONEGA ARV, SÕNA JA PILT.

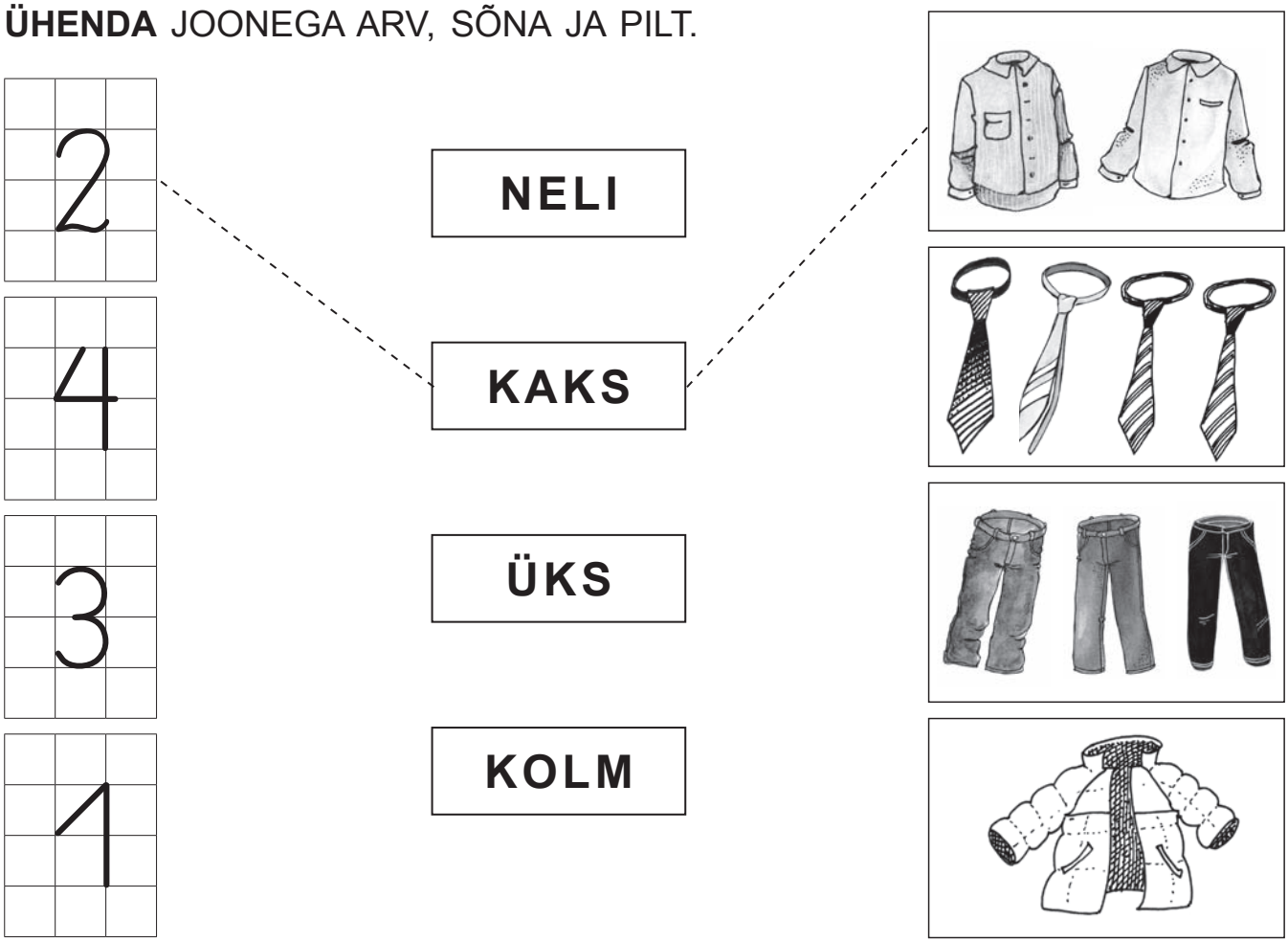

KIRJUTA PUUDUVAD ARVUD.

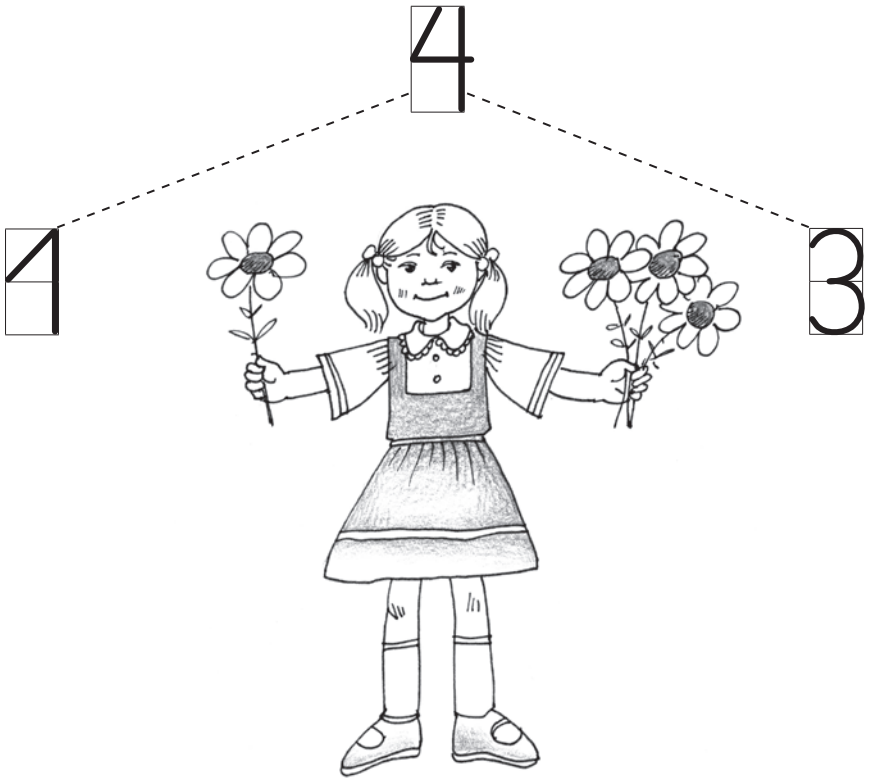

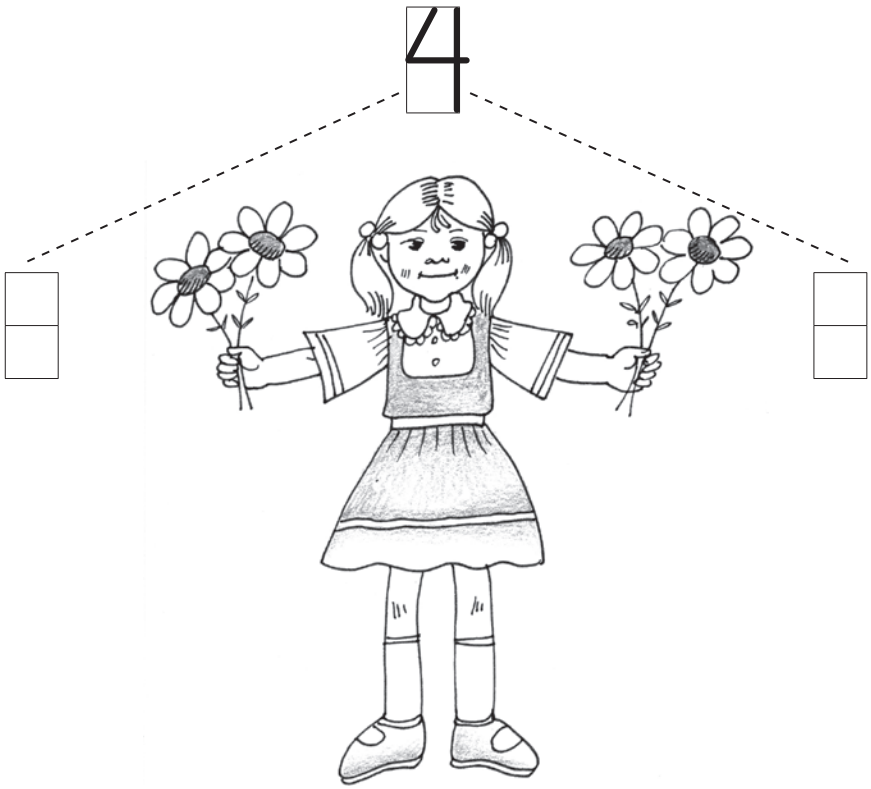

RÄÄGI.

4 ON 4 JA 3

RÄÄGI.

ON JA

JAOTA ESEMED JOONE ABIL. **KIRJUTA** PUUDUVAD ARVUD. **RÄÄGI.**

4

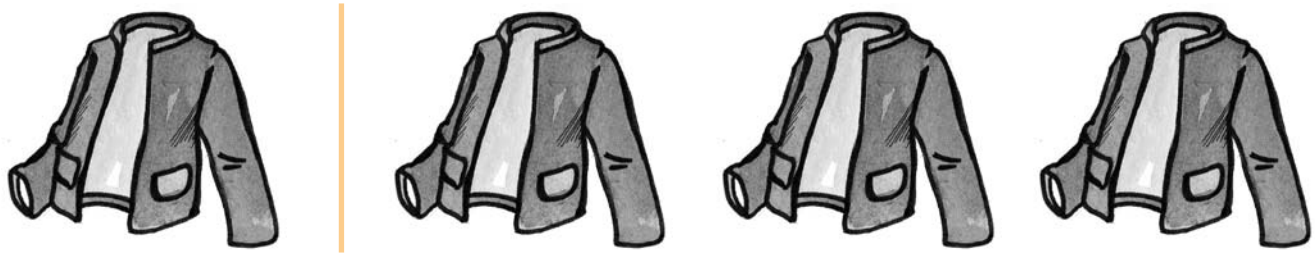

4 ON 1 JA

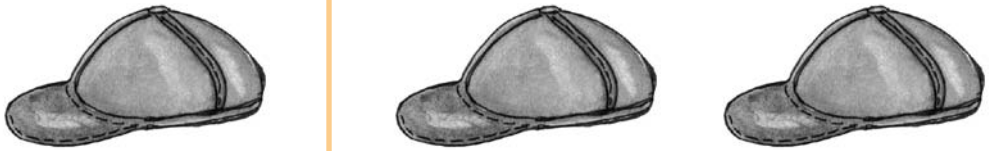

ON ON JA 2

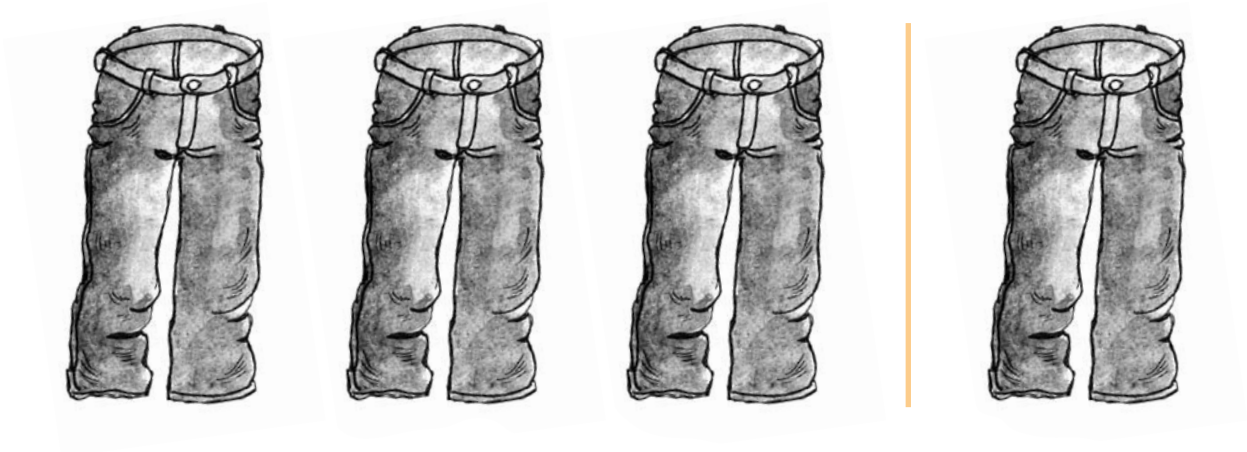

ON ON JA 1

JOONISTA VAJALIK ARV RINGE. **RÄÄGI.**

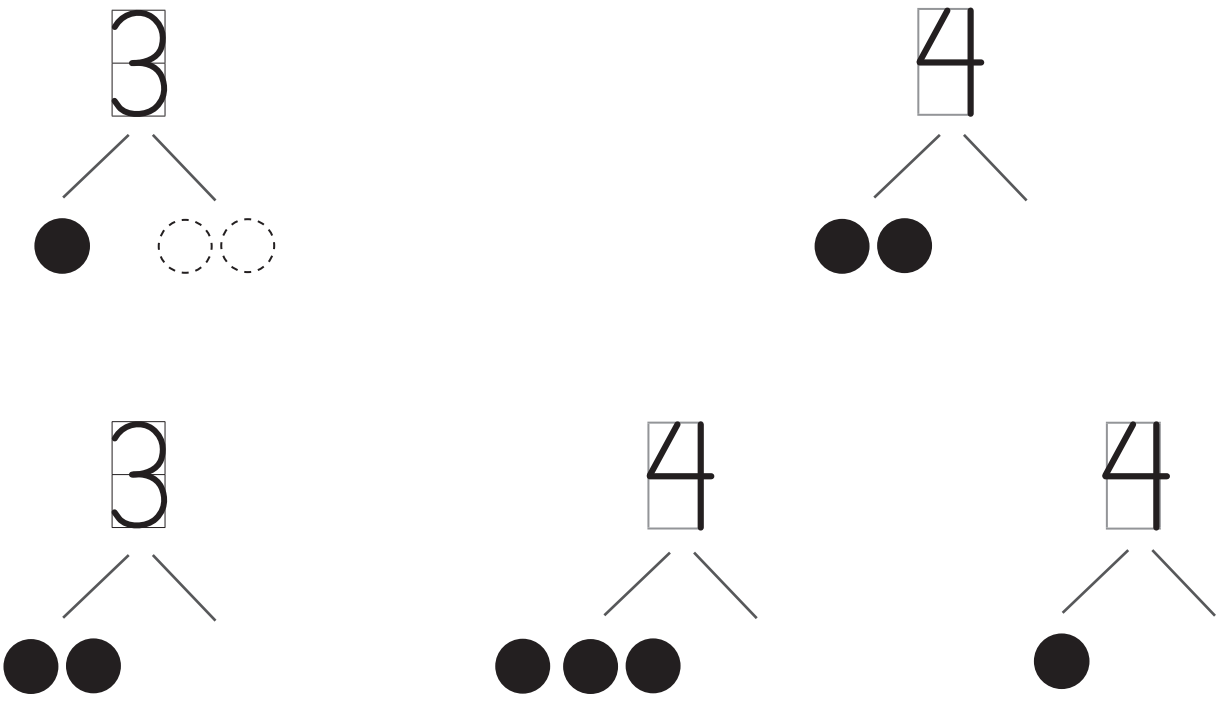

KIRJUTA PUUDUVAD NUMBRID. **RÄÄGI.**

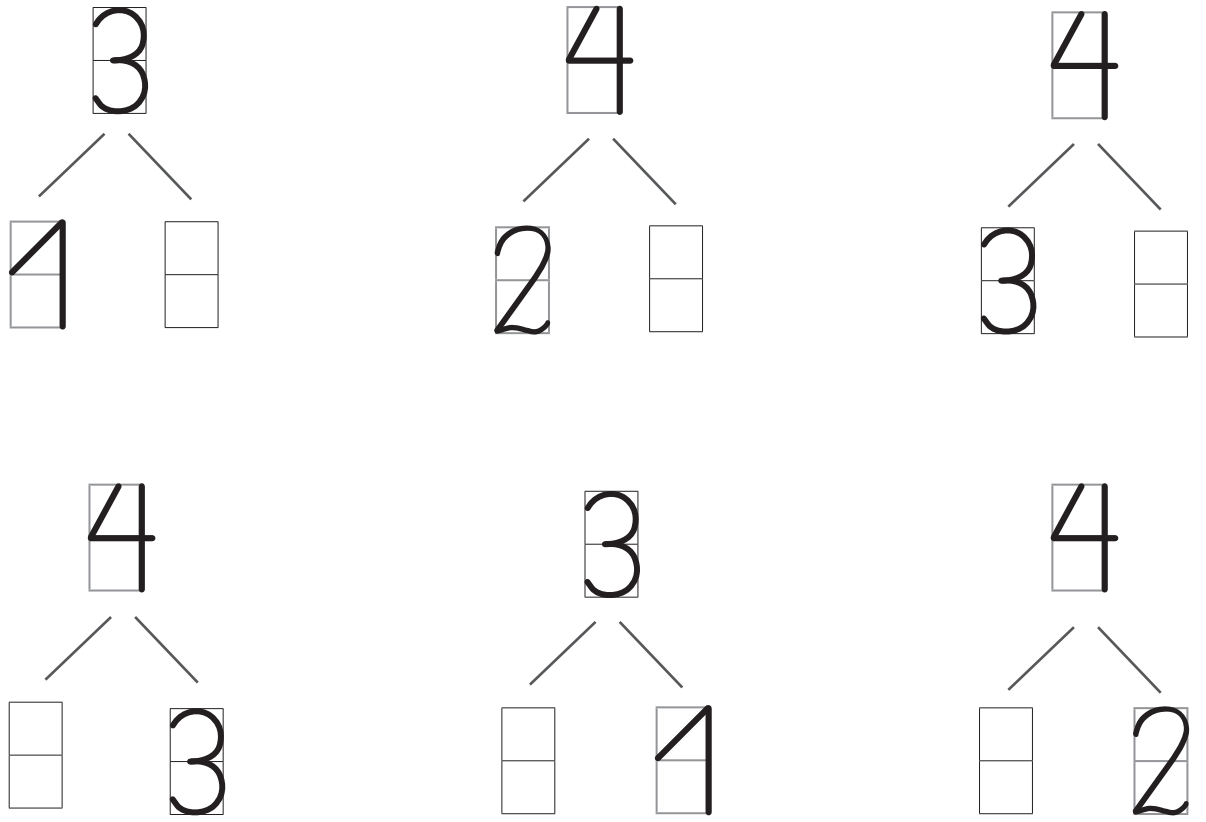

KIRJUTA PUUDUVAD ARVUD.

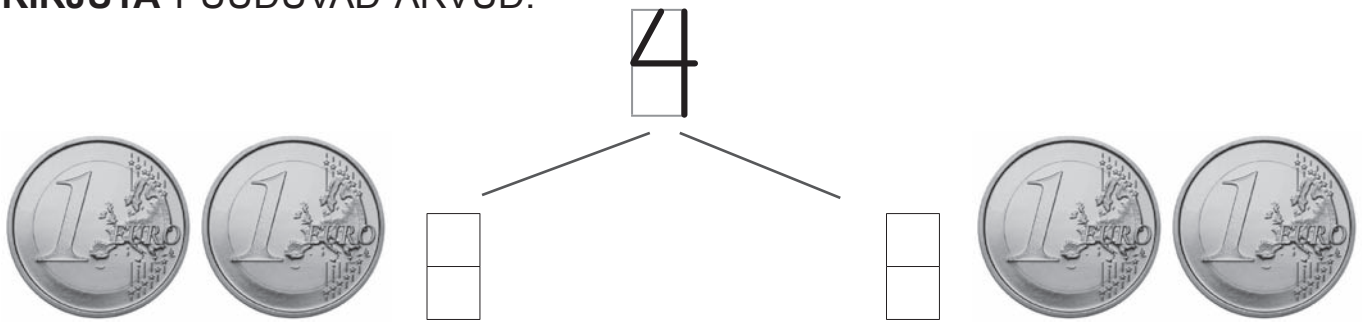

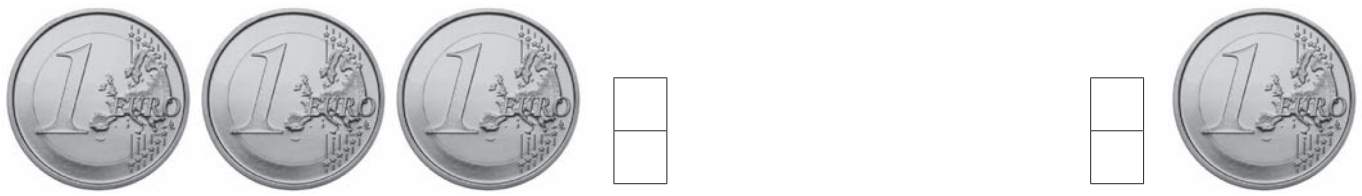

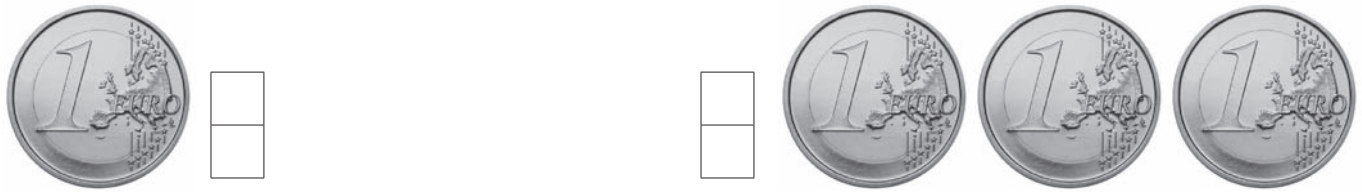

RÄÄGI.

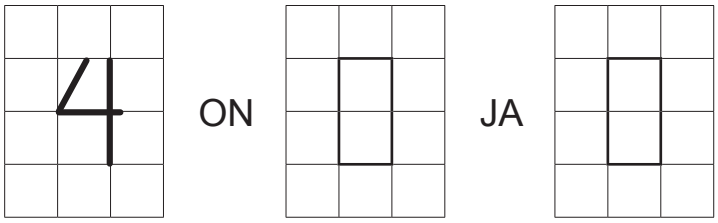

KIRJUTA PUUDUVAD ARVUD.

RÄÄGI.

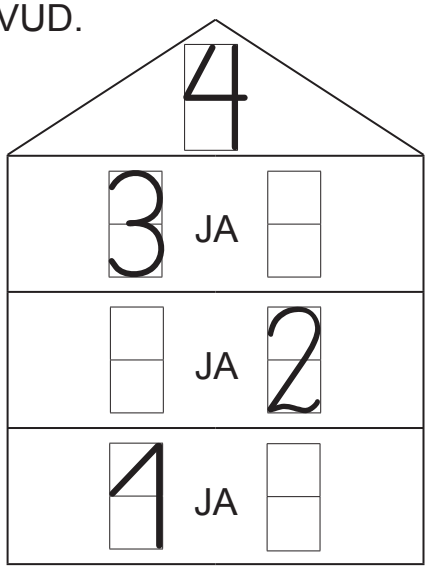

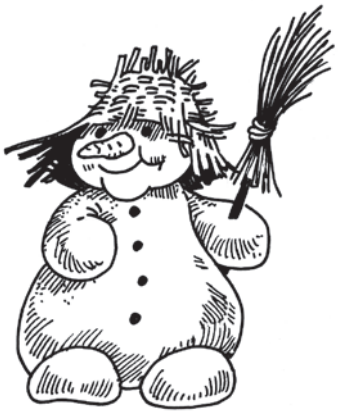

VÕRDLE HULKI JA ARVE. **KIRJUTA** PUUDUVAD ARVUD JA MÄRGID.

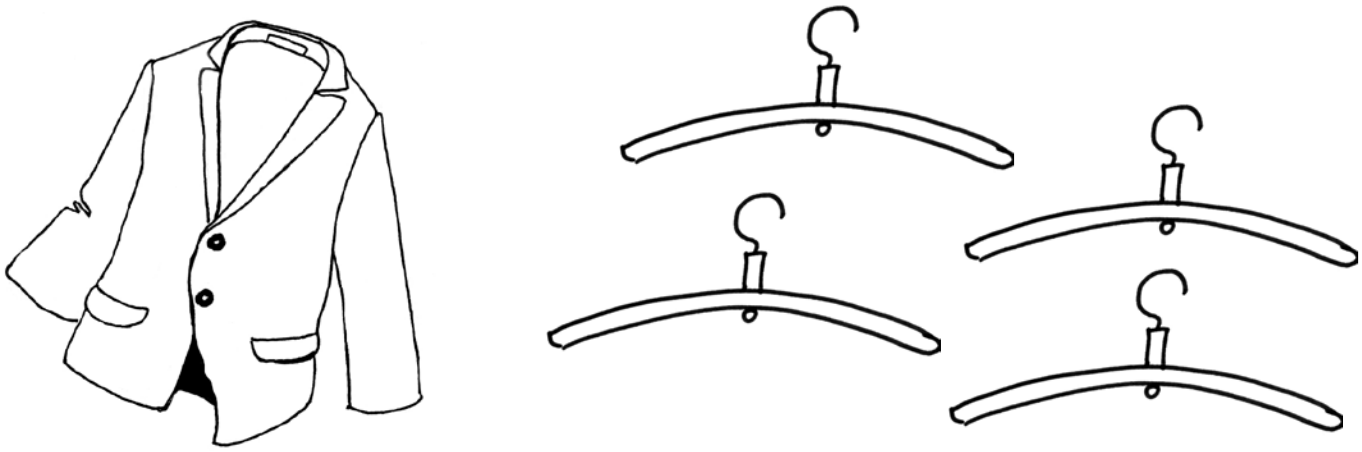

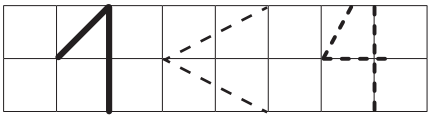

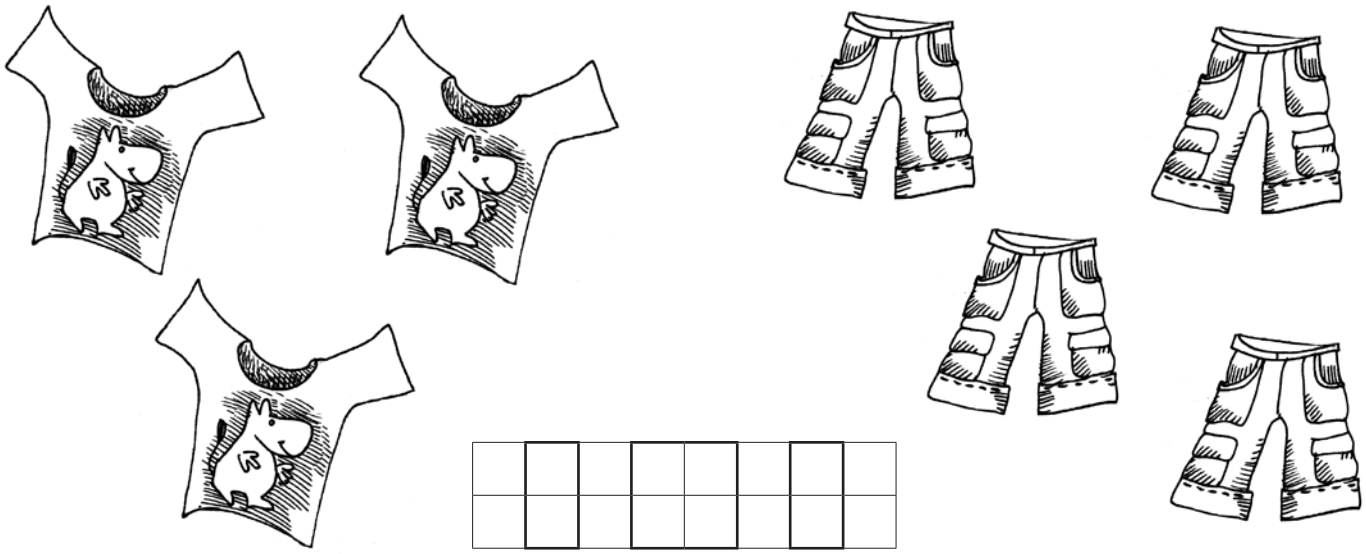

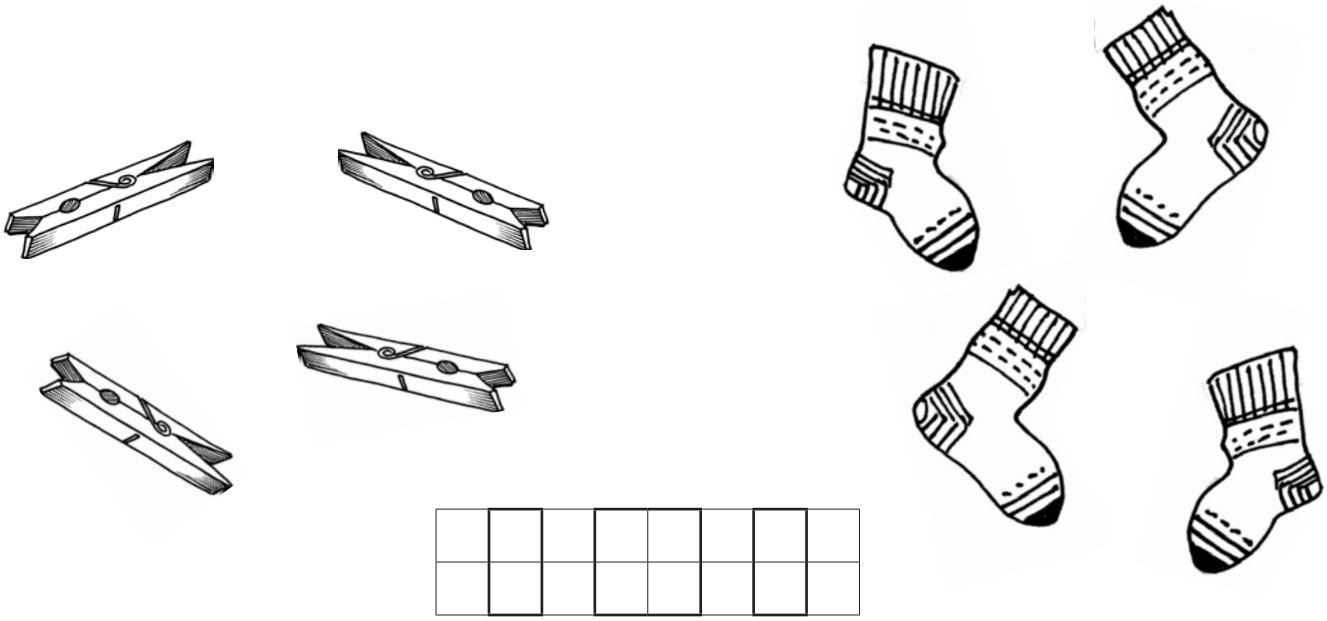

VÕRDLE HULKI JA ARVE. **KIRJUTA** PUUDUVAD ARVUD JA MÄRGID.

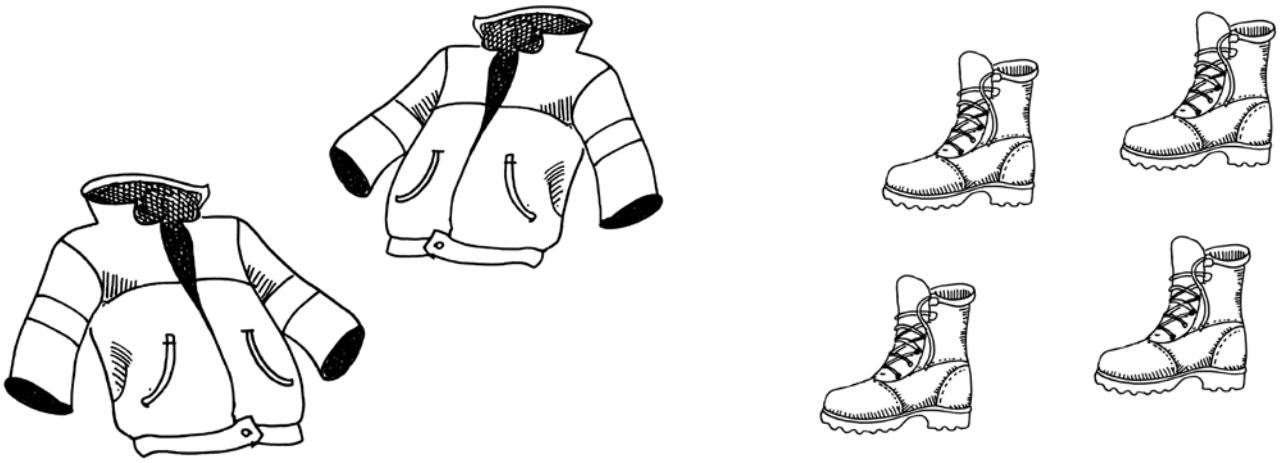

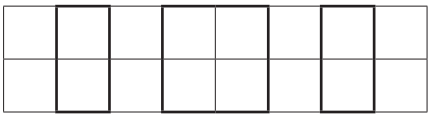

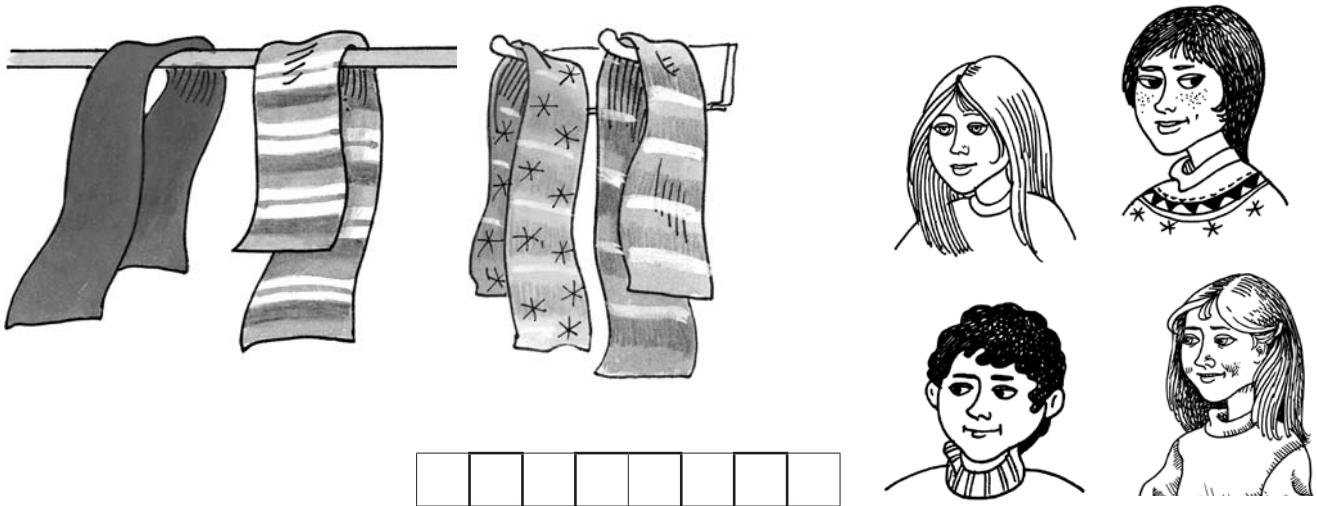

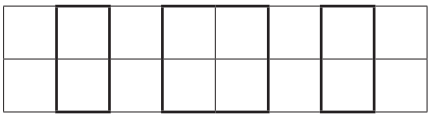

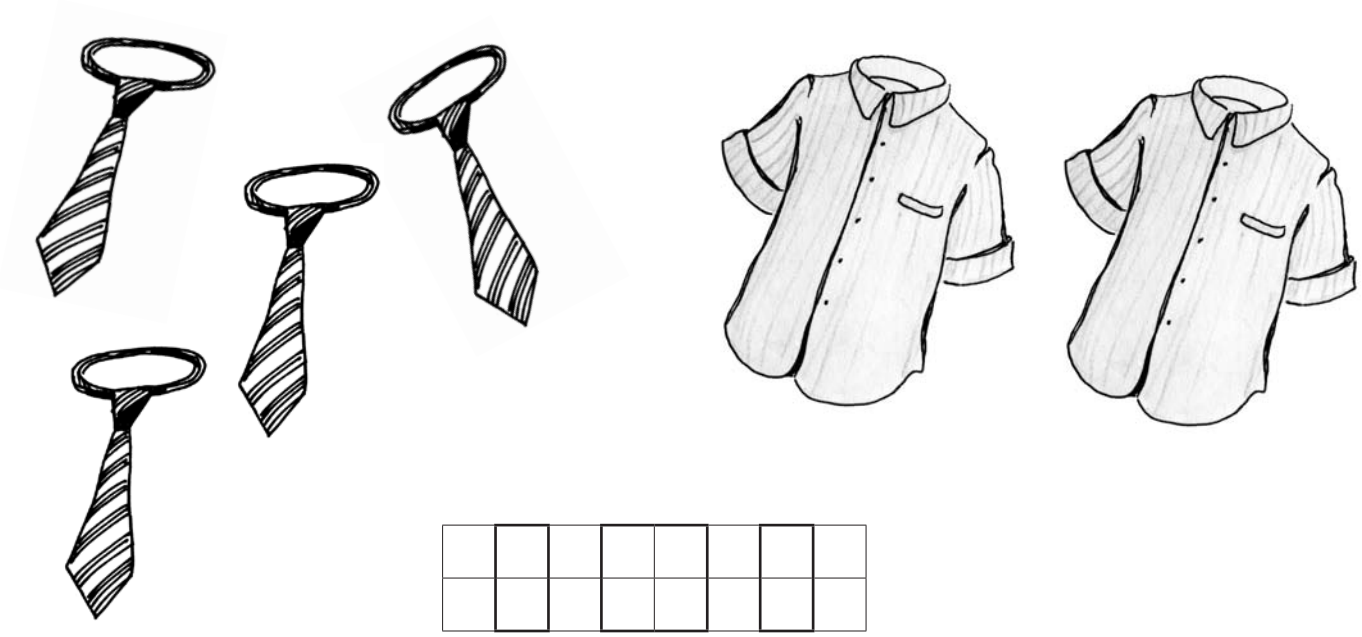

VÄRVI VAJALIK ARV RUUTE. **VÕRDLE**.

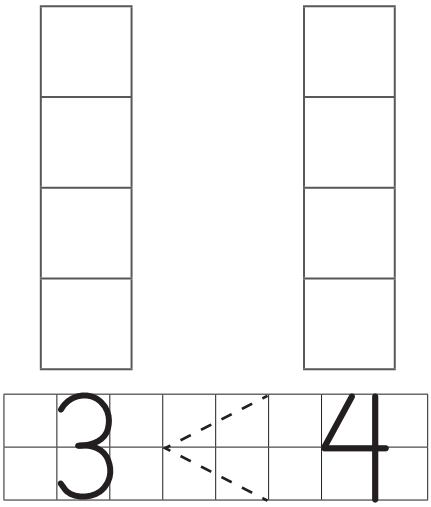

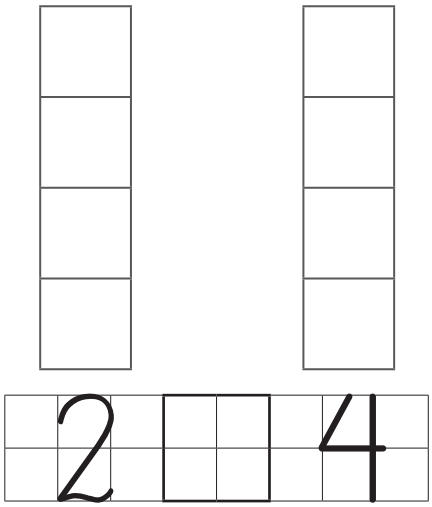

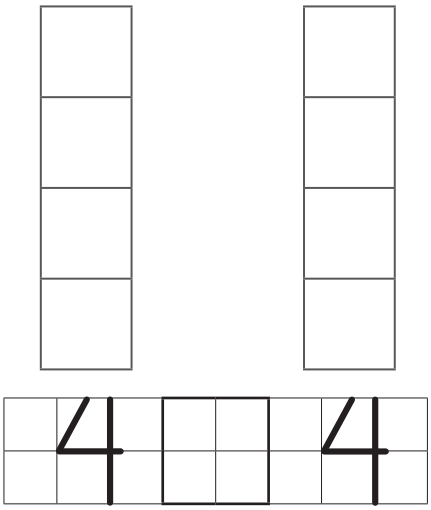

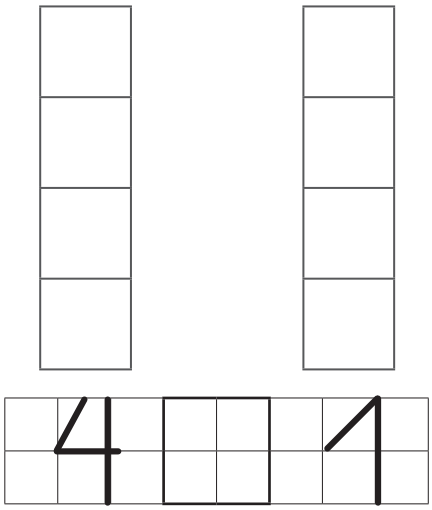

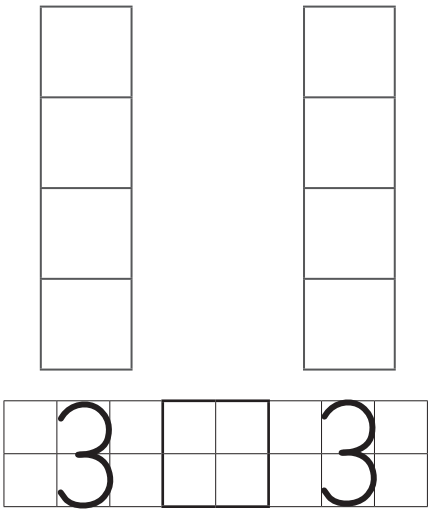

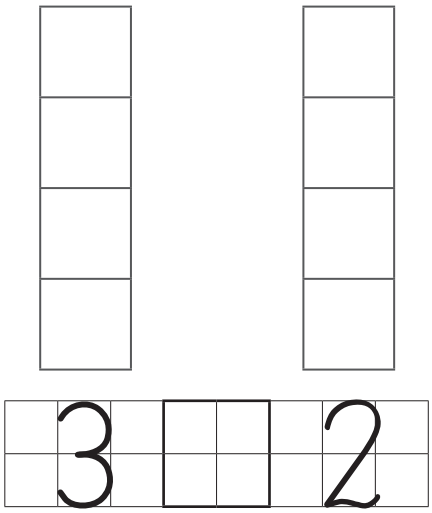

MITU? MITMES?

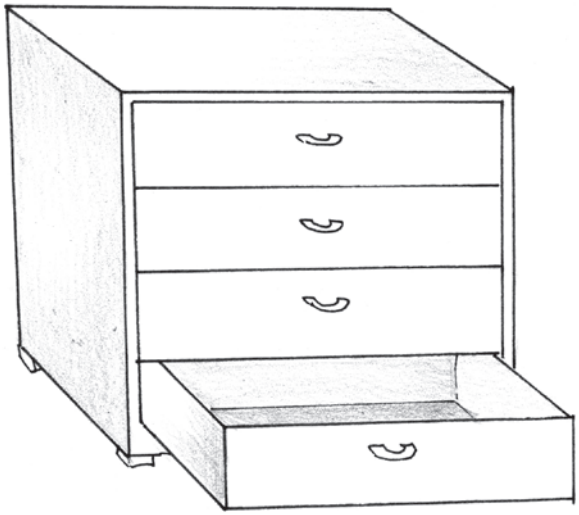

	KOLMAS
	ESIMENE
	TEINE
NELJAS	

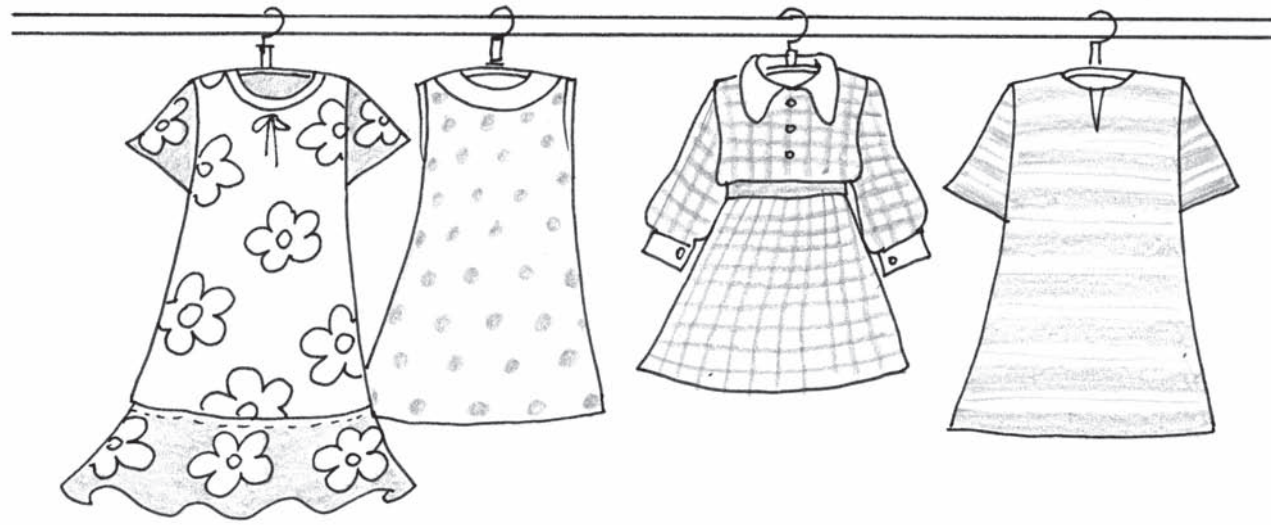

KIRJUTA PUUDUVAD SÕNAD.

MITU SAHTLIT KAPIL ON?
MITU SAHTLIT ON KINNI?
MITU SAHTLIT ON LAHTI?
MITMES SAHTEL ON LAHTI?

MITU KLEITI ON?

RÄÄGI. KOLMAS KLEIT ON ..... . TRIIBULINE.
TEINE KLEIT ON ..... . RUUDULINE.
ESIMENE KLEIT ON ..... . TÄPILINE.
NELJAS KLEIT ON ..... . LILLELINE.

RÄÄGI PILTIDE JÄRGI. **ARVA** ÄRA, MIS ON PILDIL PEIDUS.

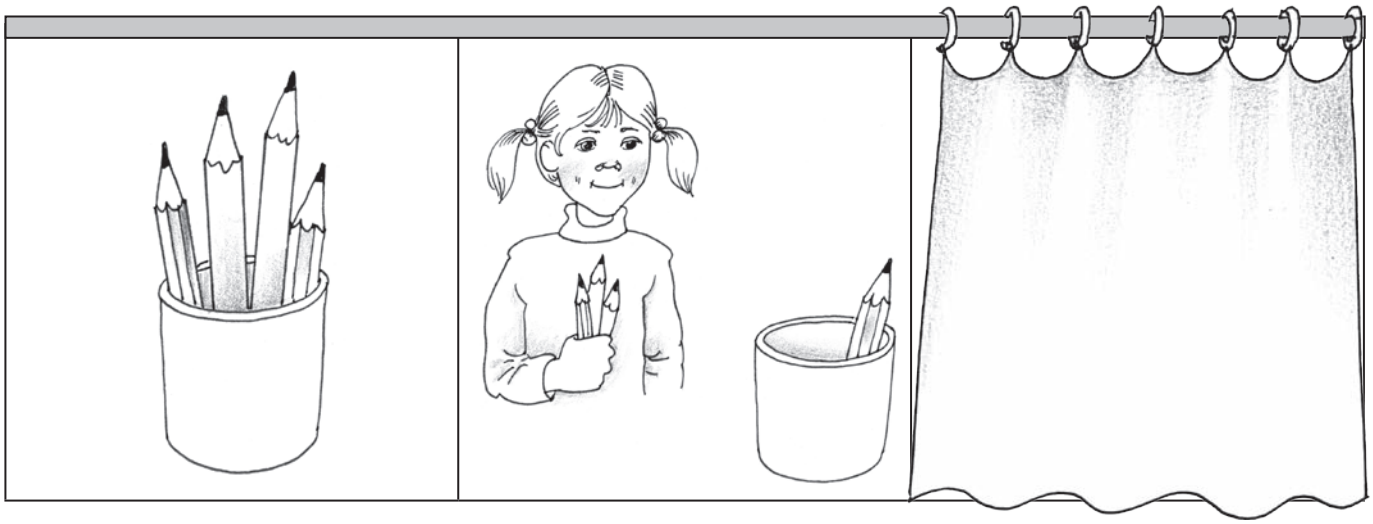

OLI _____ . _____ VÕTAB ÄRA _____ . NÜÜD ON _____ .

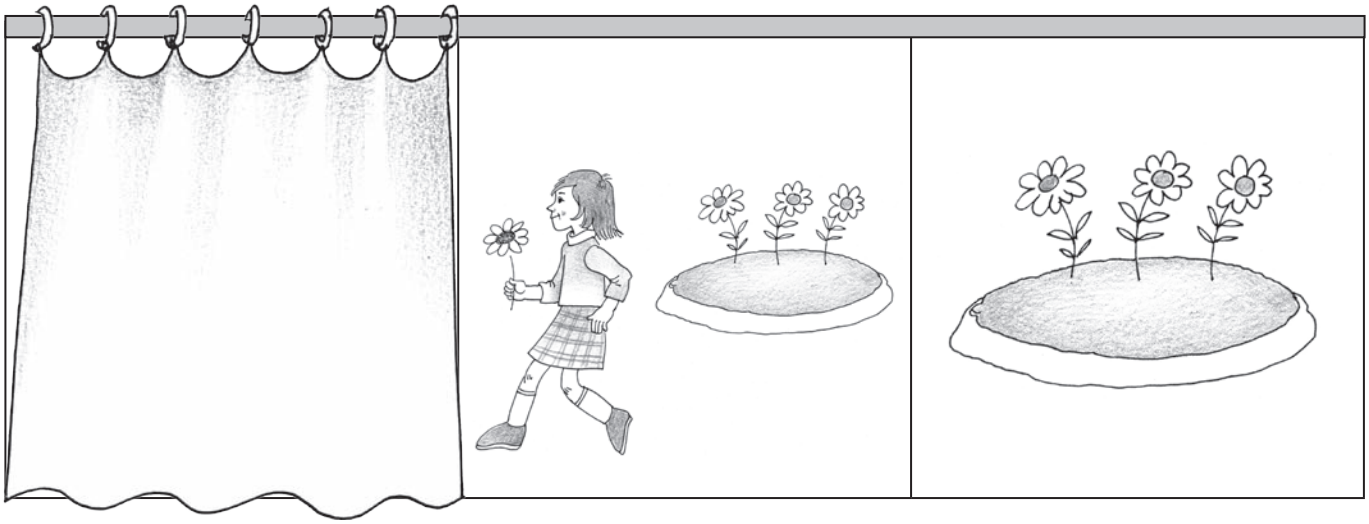

OLI _____ . _____ NOPIB ÄRA _____ . NÜÜD ON _____ .

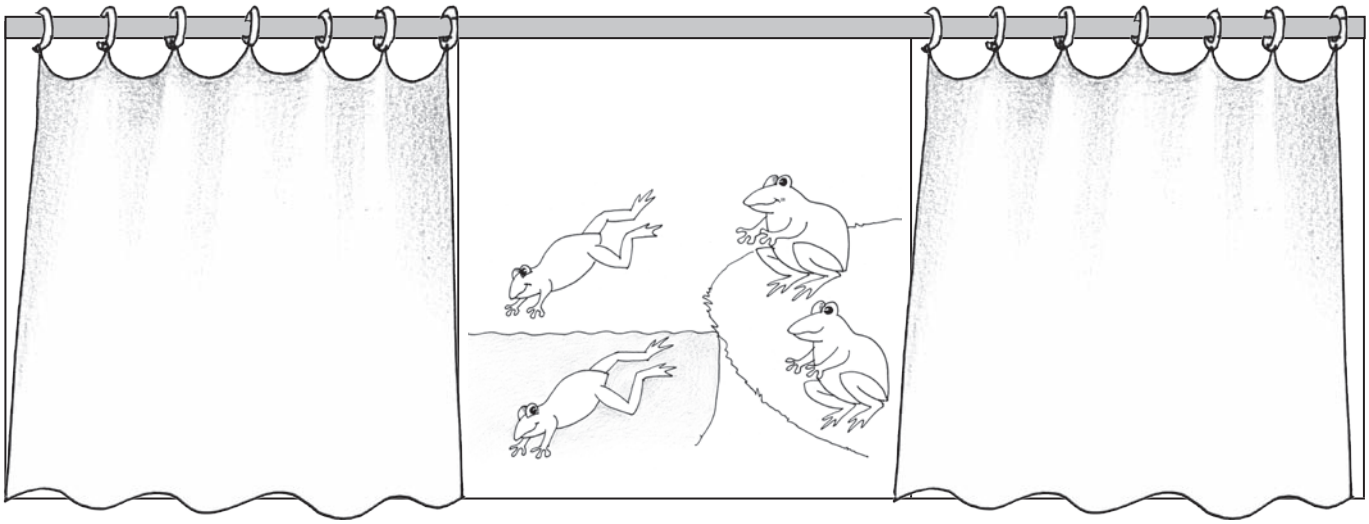

OLI _____ . _____ HÜPPAB VETTE. NÜÜD ON _____ .

KEVAD SUVI SÜGIS TALV

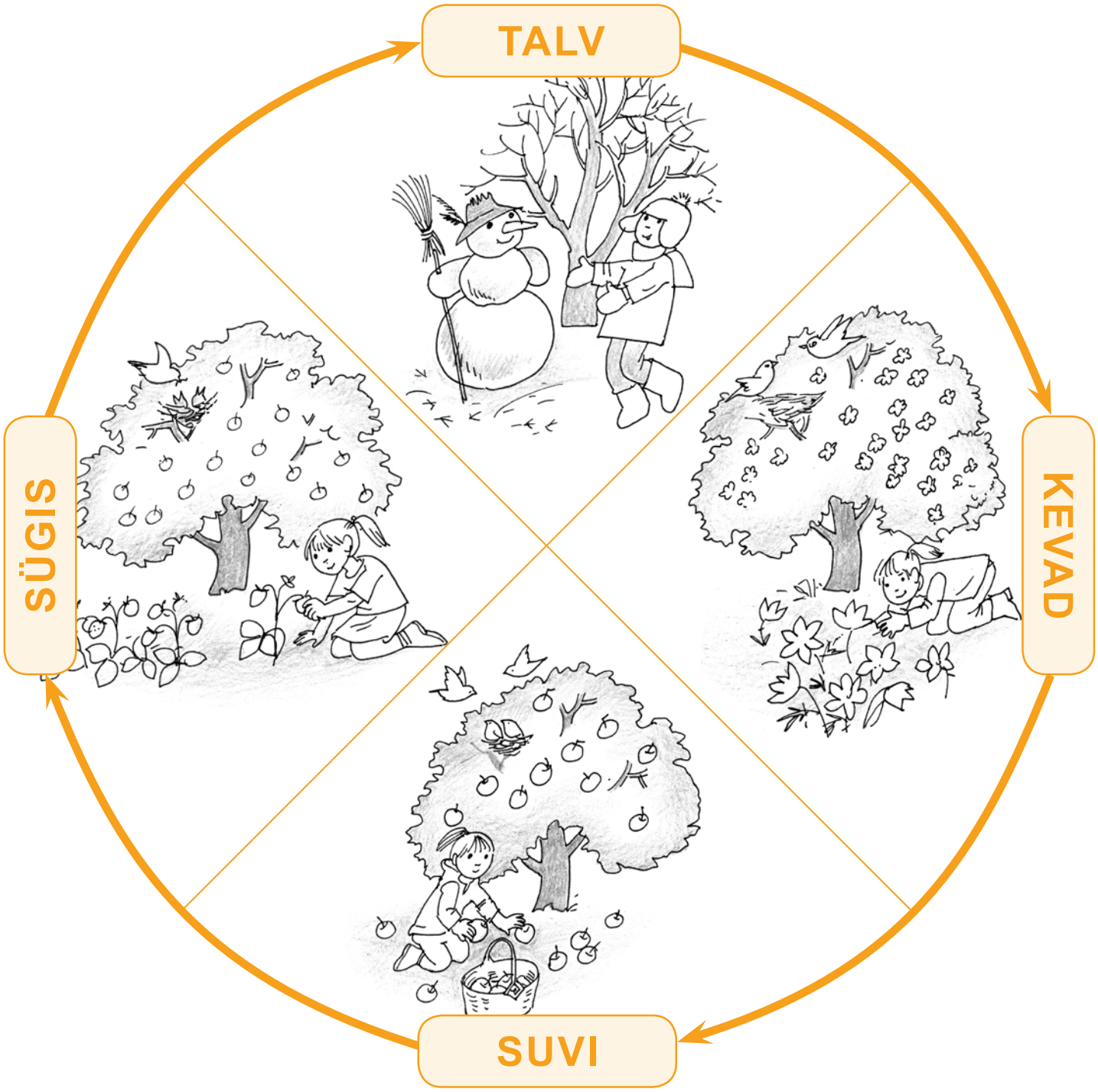

MITU AASTA+AEGA MEIL ON?

NIMETA JÄRJE+KORRAS KÕIK AASTA+AJAD.

MIS AASTA+AEG ON PRAEGU?

MIS AASTA+AEG TULEB VARSTI?

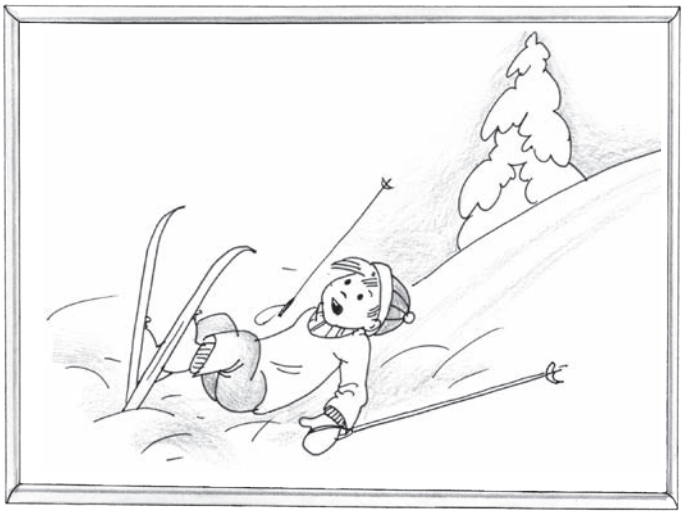

MIS AASTA+AJAL PILDISTATI PEEPU?

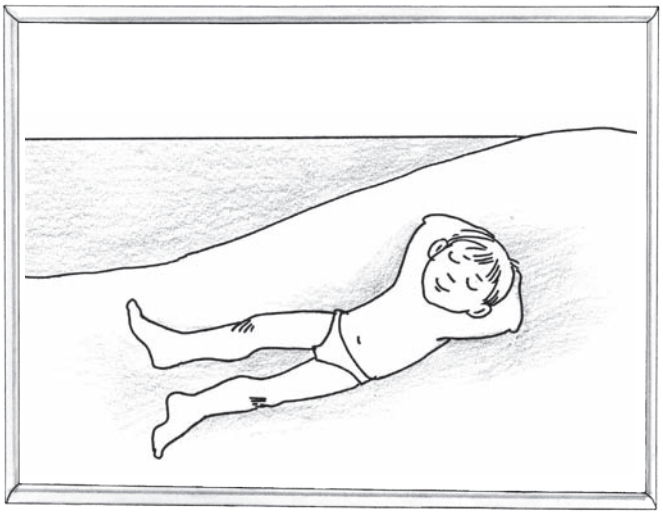

VÄRVI. SUVEL OLID PEEBUL JALAS KOLLASED PÜKSID.
TALVEL OLID PEEBUL JALAS PUNASED PÜKSID.

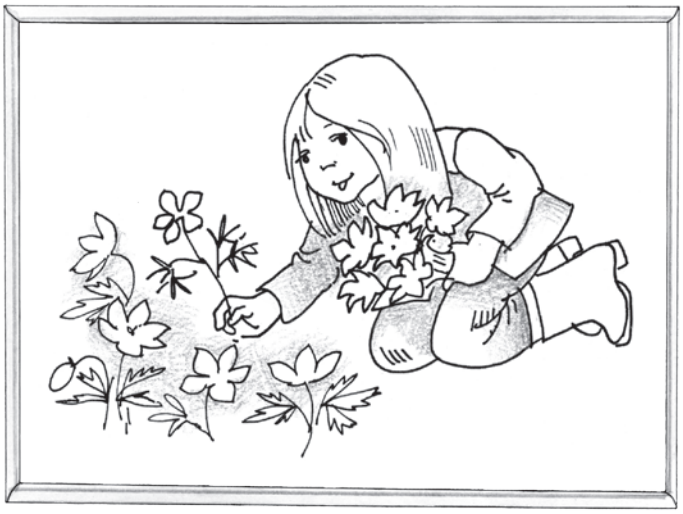

MIS AASTA+AJAL PILDISTATI ANU?

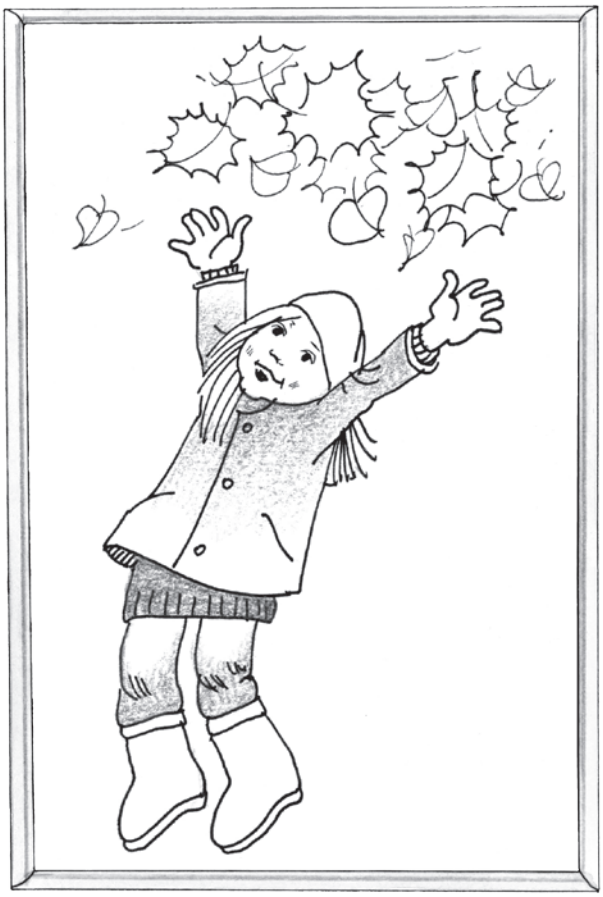

VÄRVI. SÜGISEL OLID ANUL JALAS PRUUNID SAAPAD.
KEVADEL OLID ANUL JALAS SINISED SAAPAD.

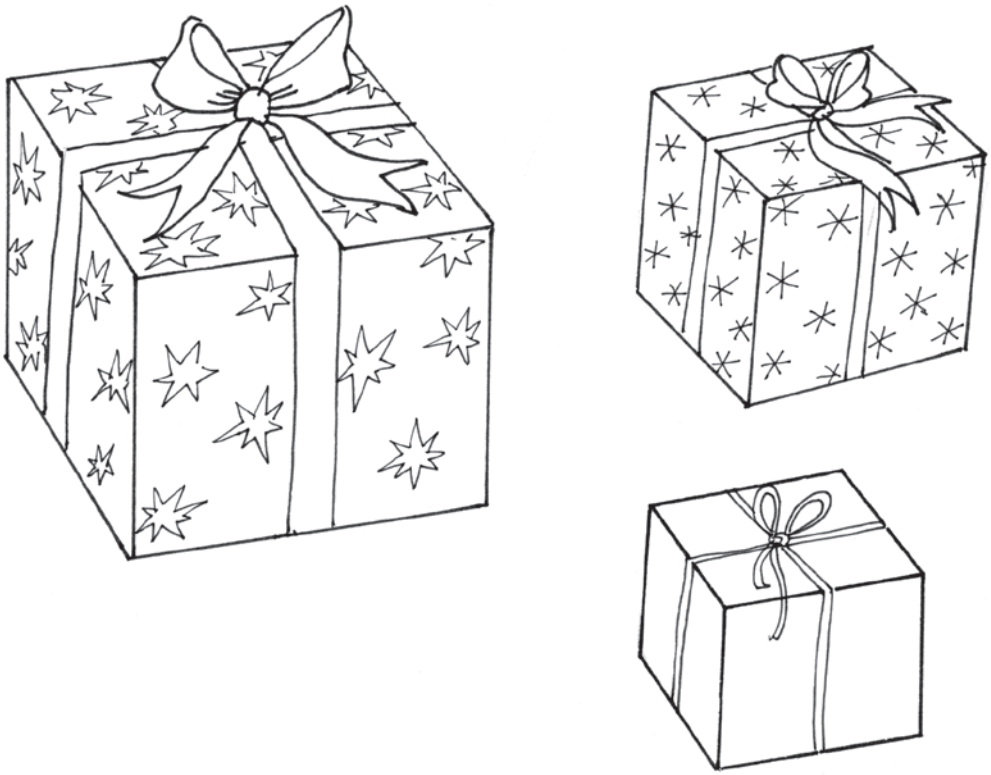

PIIRA JOONEGA SUUR KINGI+PAKK. **PIIRA** JOONEGA VÄIKESED KINGI+PAKID. **PIIRA** PAKID JOONEGA.

PIIRA JOONEGA KINGADE HULK. **PIIRA** JOONEGA SAABASTE HULK. **PIIRA** JOONEGA JALA+NÕUDE HULK.

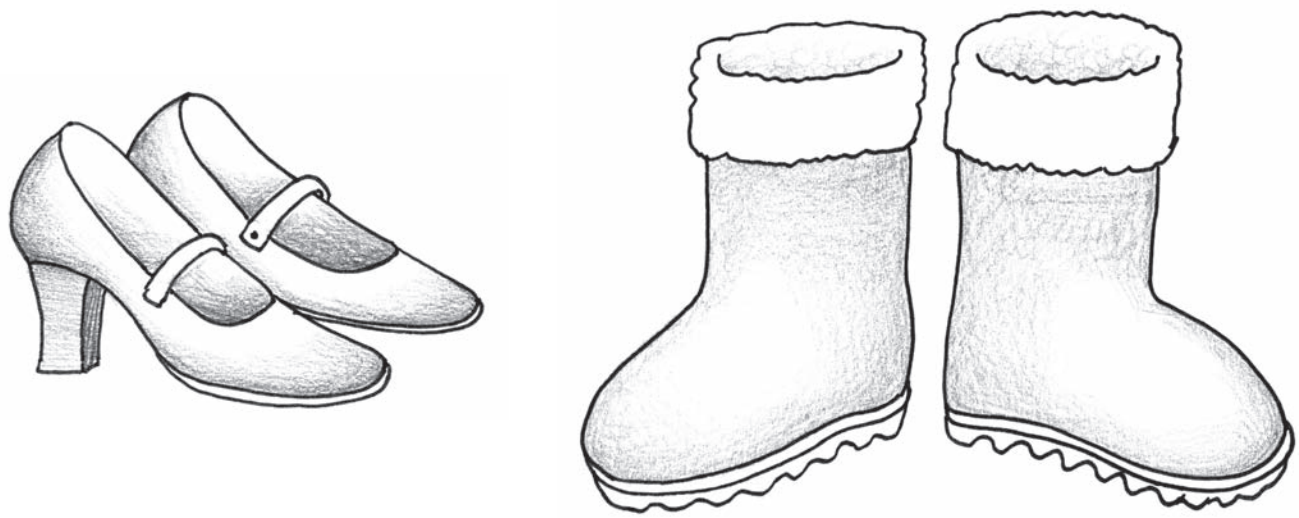

RÄÄGI. PILDIL ON ..... KINGA.
PILDIL ON ..... SAABAST.
PILDIL ON ..... JALATSIT.

ÜKS
KAKS
KOLM
NELI

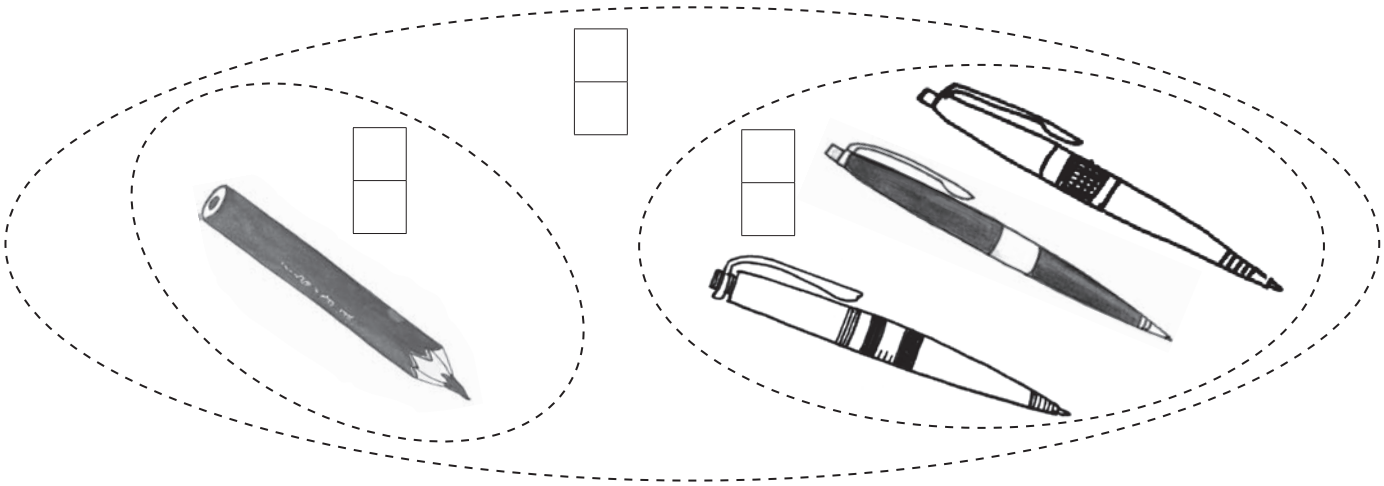

PIIRA JOONEGA PASTA+PLIIATSID. **PIIRA** JOONEGA VÄRVI+PLIIATS.
PIIRA JOONEGA KÕIK PLIIATSID. **KIRJUTA** PUUDUVAD ARVUD.

RÄÄGI. PILDIL ON ..... VÄRVI+PLIIATS.
PILDIL ON ..... PASTA+PLIIATSIT.
PILDIL ON KOKKU ..... PLIIATSIT.

ÜKS
KAKS
KOLM
NELI

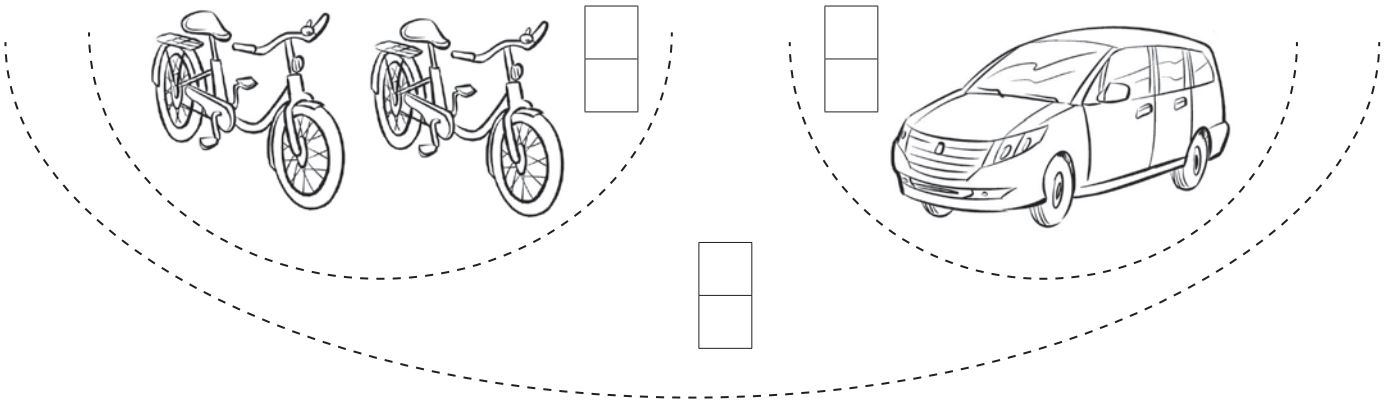

PIIRA JOONEGA JALG+RATASTE HULK. **PIIRA** JOONEGA AUTODE HULK.
PIIRA JOONEGA SÕIDU+VAHENDITE HULK. **KIRJUTA** PUUDUVAD ARVUD.

RÄÄGI. PILDIL ON ..... AUTO.
PILDIL ON ..... JALG+RATAST.
PILDIL ON ..... SÕIDUKIT.

ÜKS
KAKS
KOLM
NELI

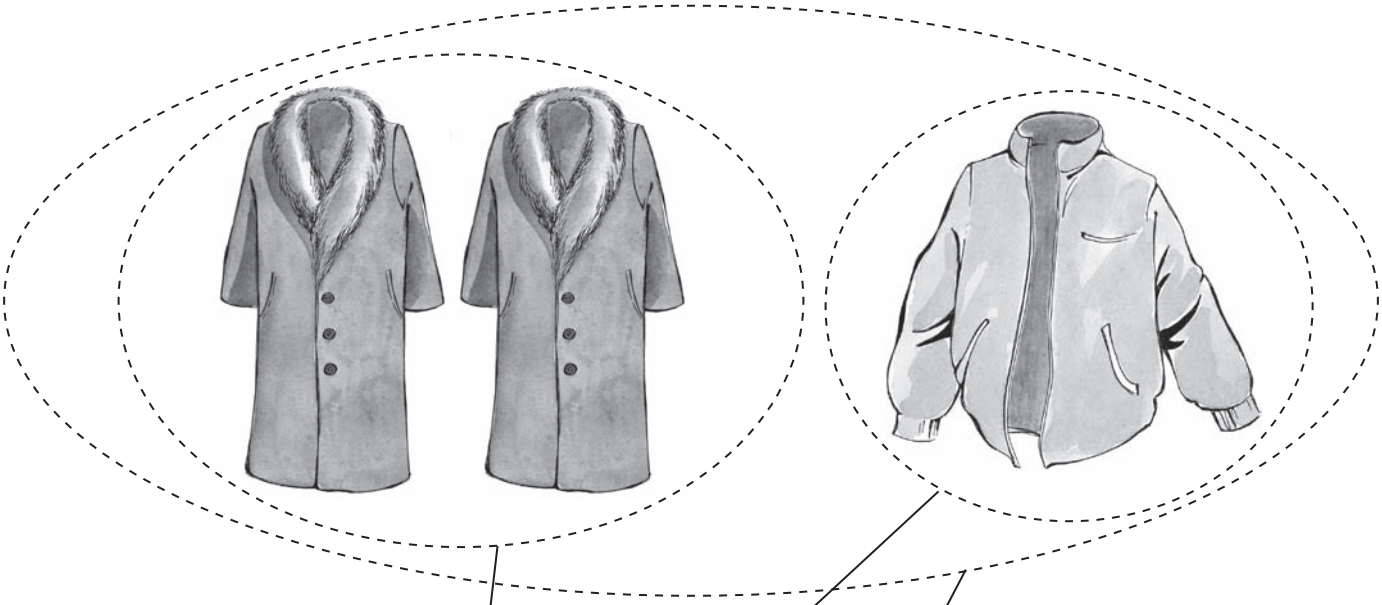

PIIRA JOONEGA ÜHESUGUSED ESEMED. **ÜHENDA** HULGAD.

2 + 1 = 3

+ ON **LIITMIS+MÄRK**.

LOE LIITMIS+ÜLESANNET NII:

2 + 1 = 3

KAKS **PLUSS** ÜKS **ON** KOLM.

JÄTKA RIDA.

ÜHENDA HULGAD. **KIRJUTA** PILDI JÄRGI LIITMIS+ÜLESANNE.

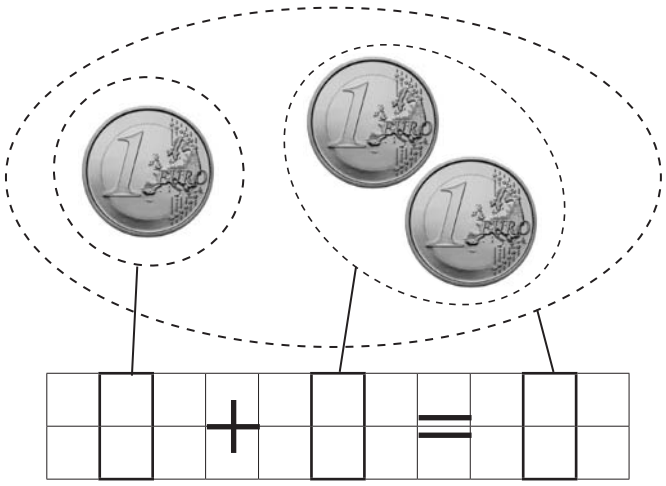

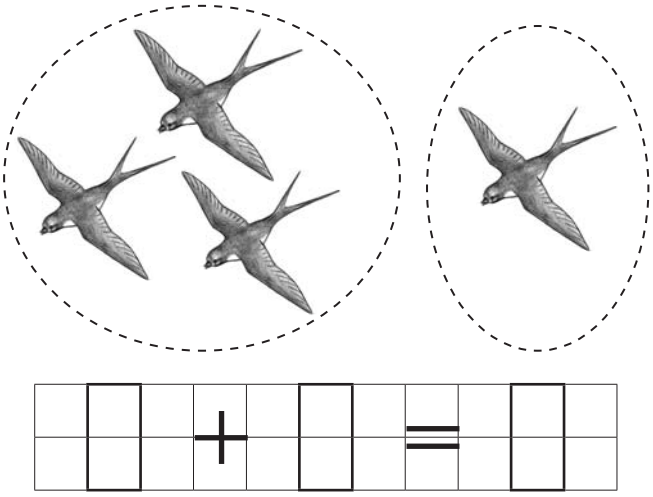

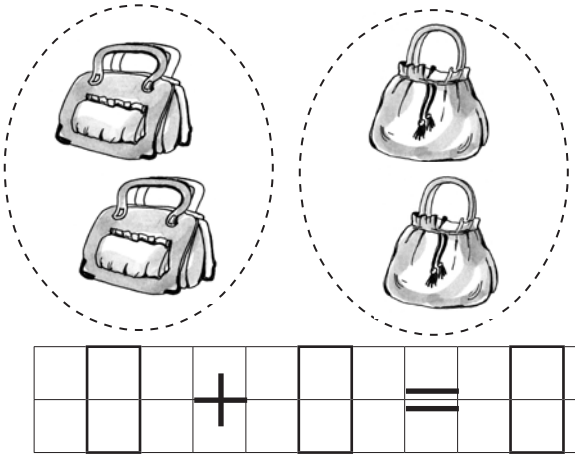

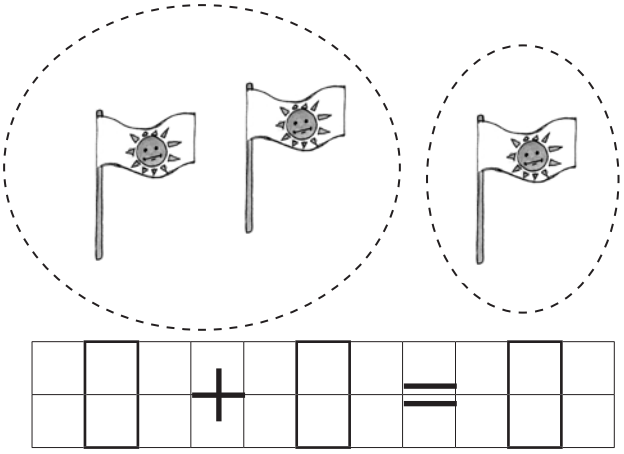

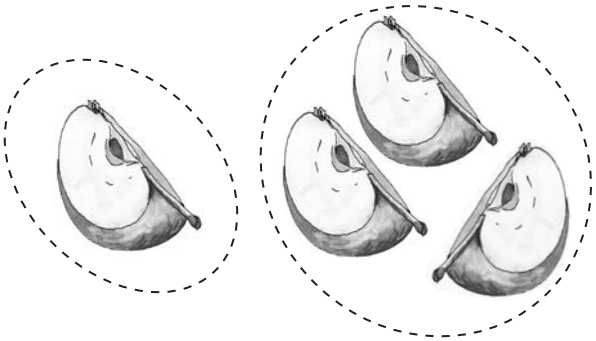

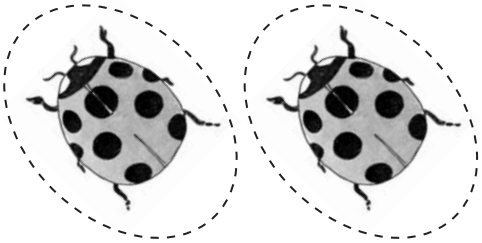

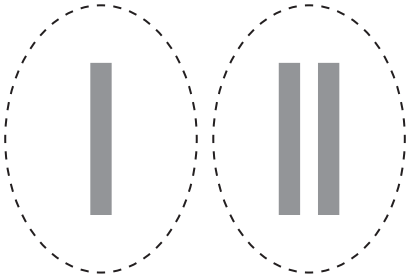

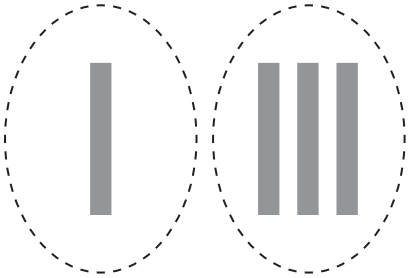

ARVUTA. LOE.

JOONISTA LIITMIS+ÜLESANDE JÄRGI VAJALIK ARV KUJUNDEID.
ÜHENDA HULGAD JOONEGA. **ARVUTA. LOE.**

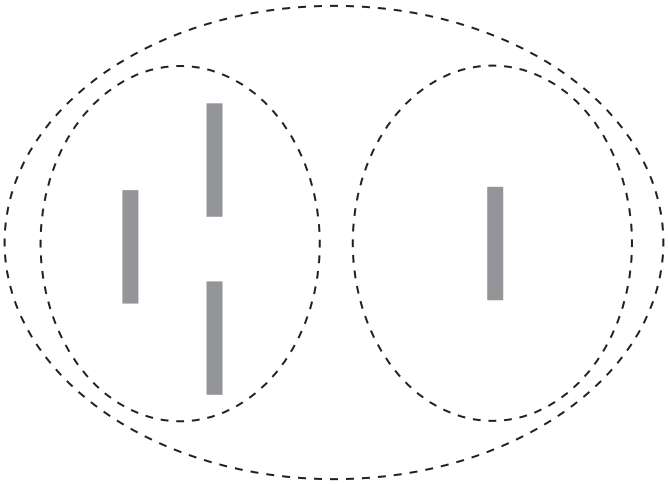

3 + 1 = □

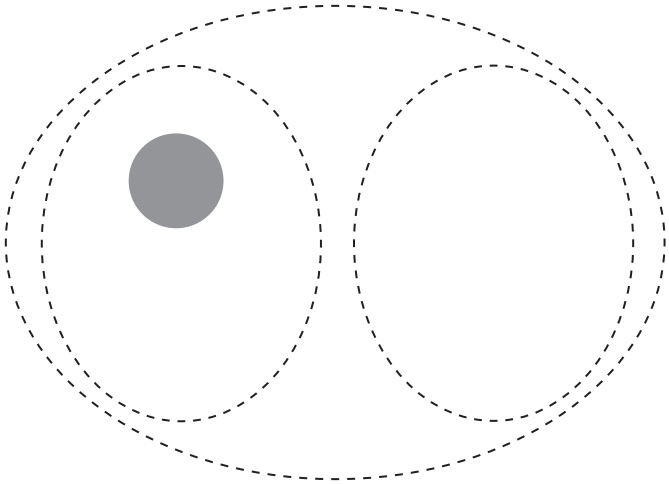

2 + 1 = □

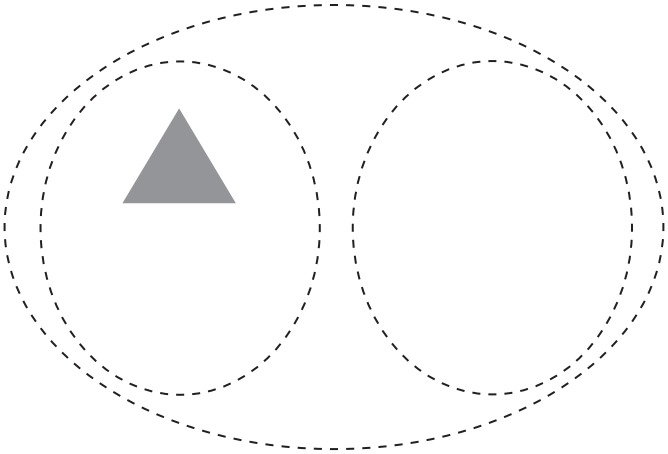

2 + 2 = □

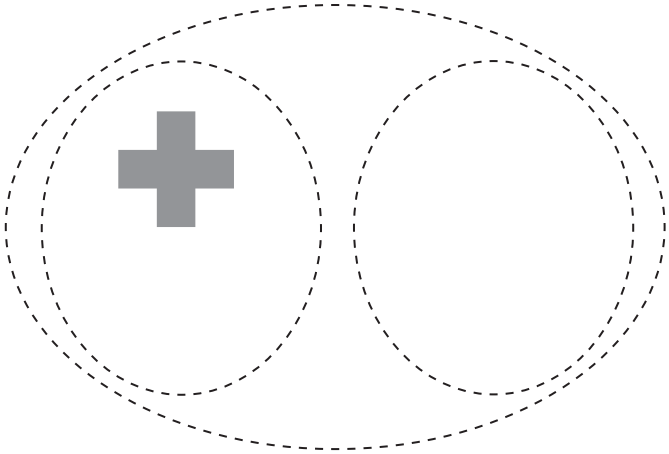

1 + 1 = □

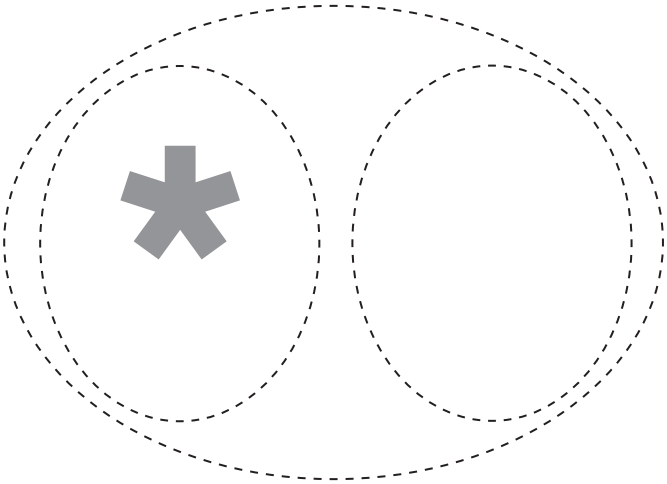

1 + 2 = □

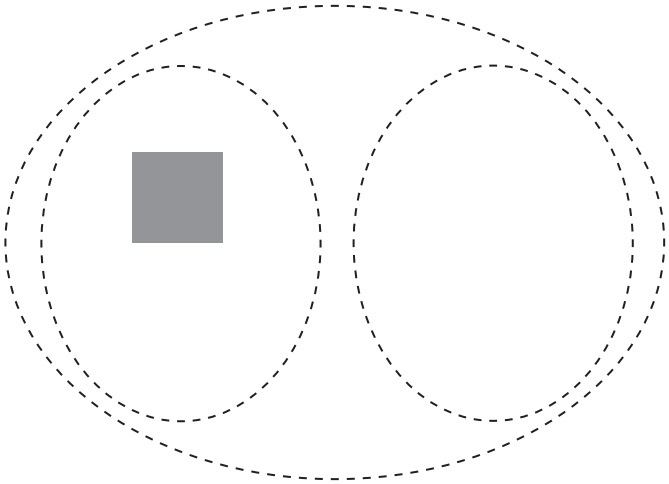

1 + 3 = □

JOONISTA VAJALIK ARV KRIIPSE. **ÜHENDA** HULGAD. **ARVUTA. LOE.**

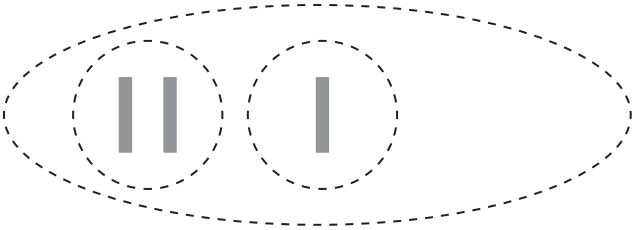

2 + 1 = □

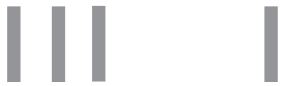

3 + 1 = □

2 + 2 = □

1 + 1 = □

1 + 2 = □

1 + 3 = □

ARVUTA JA VÄRVI (= **2** SININE, = **3** ROHELINE, = **4** KOLLANE).

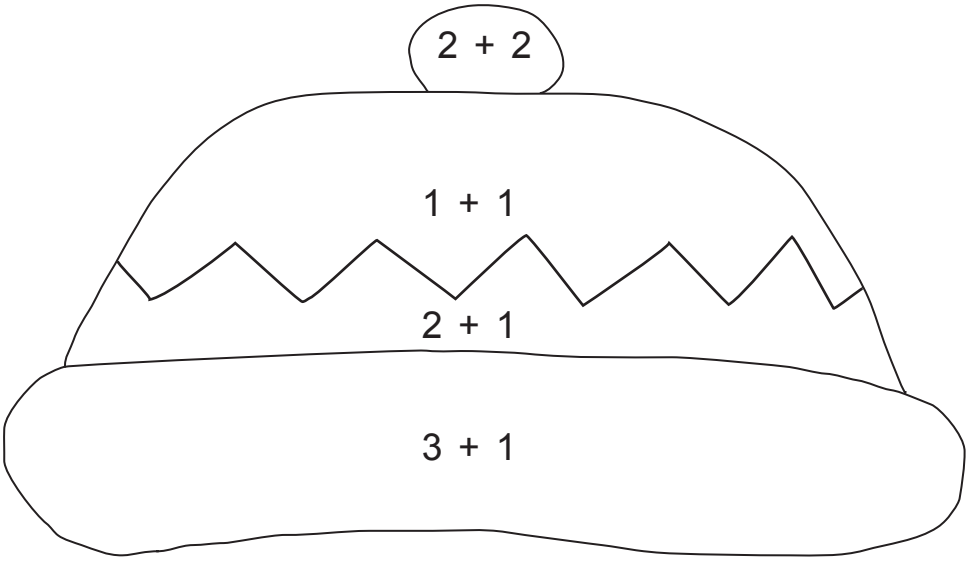

KIRJUTA PILDI JÄRGI LIITMIS+ÜLESANNE. **LOE.**

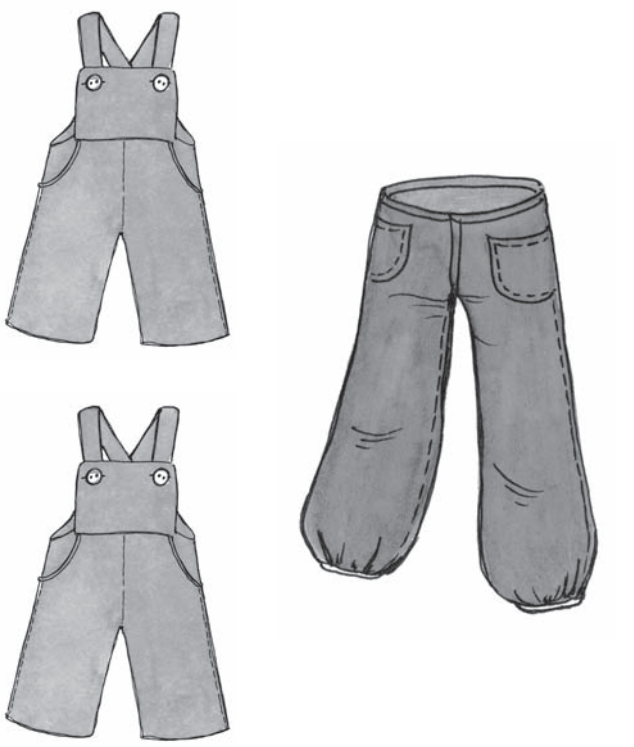

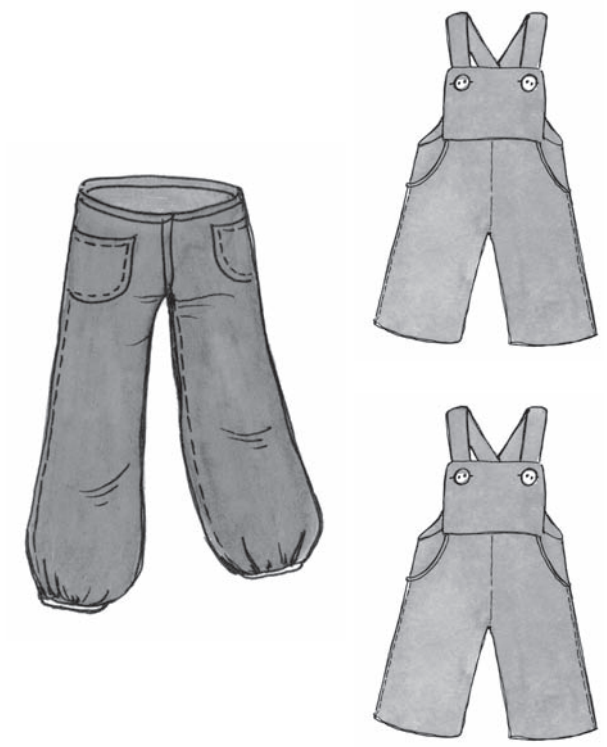

			+				=				

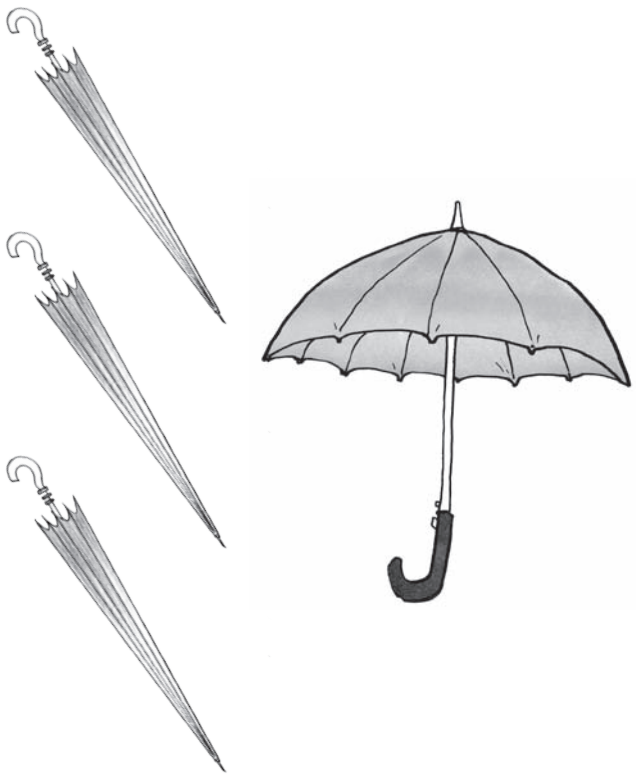

			+				=				

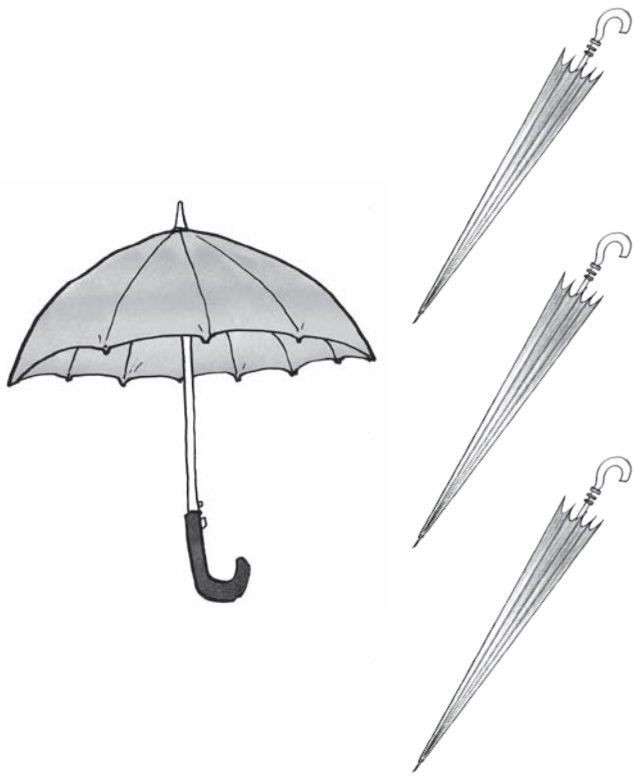

			+				=				

			+				=				

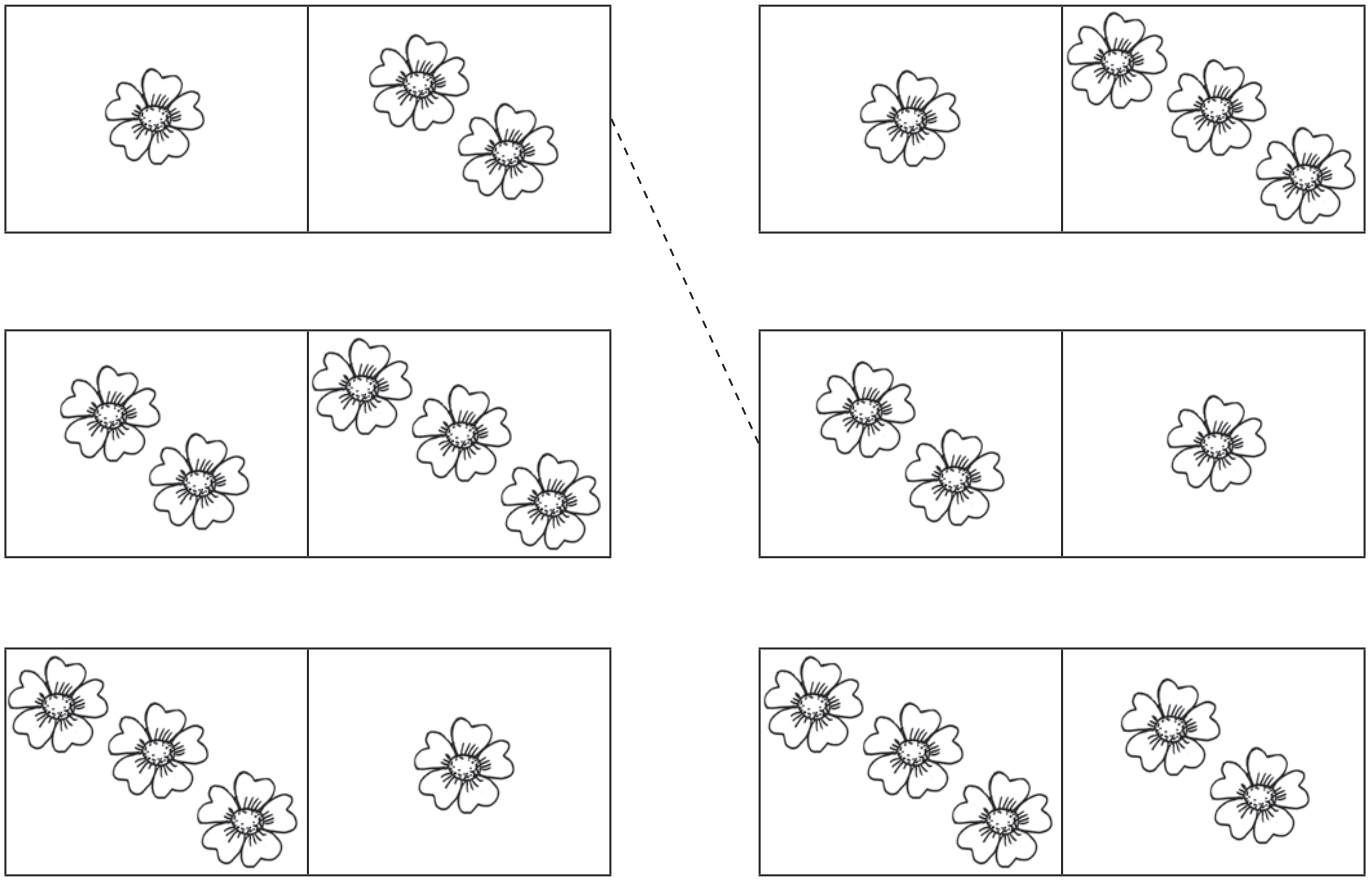

ÜHENDA JOONEGA SARNASED PILDID.

VÄRVI LILLED SARNASTEL PILTIDEL SAMA VÄRVIGA.

ARVUTA. ÜHENDA JOONEGA SARNASED ÜLESANDED.

LOE SARNASED ÜLESANDED.

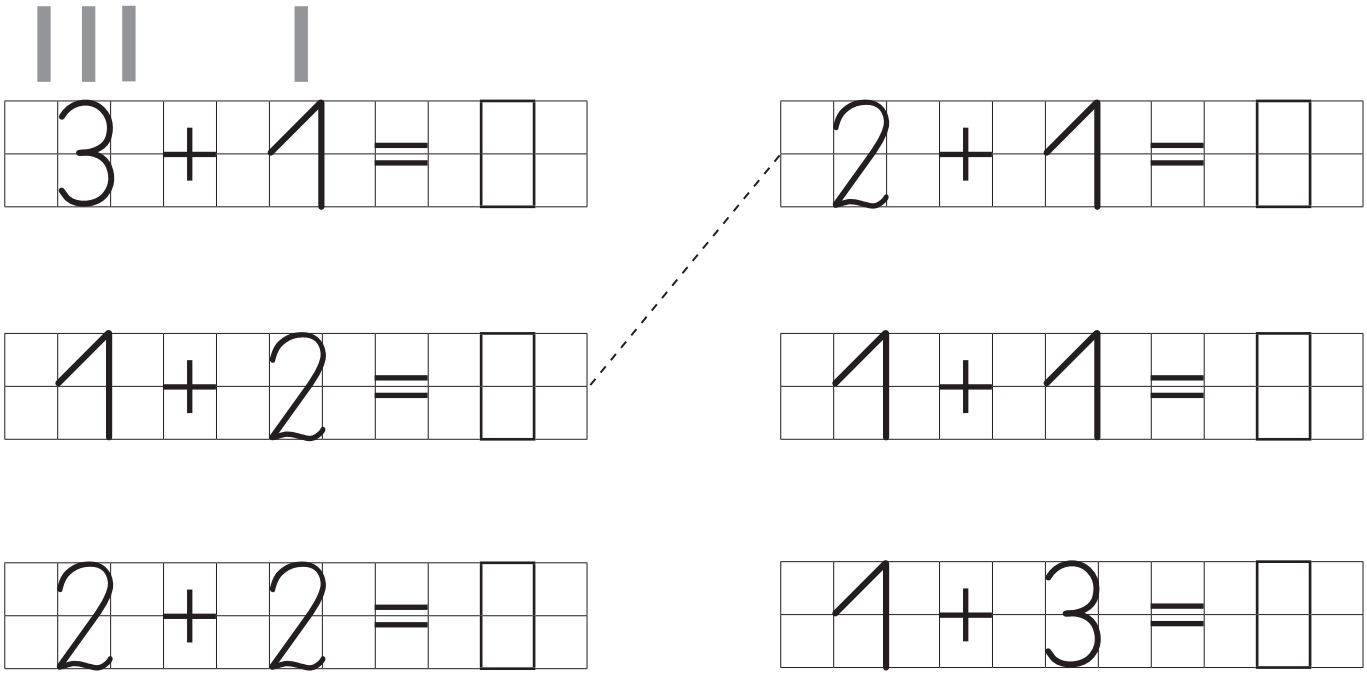

KIRJUTA PILDI JÄRGI KAKS LIITMIS+ÜLESANNET.

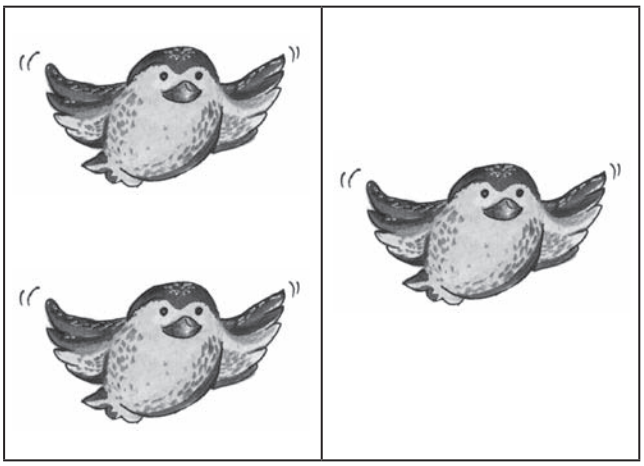

2 + 1 = □

1 + 2 = □

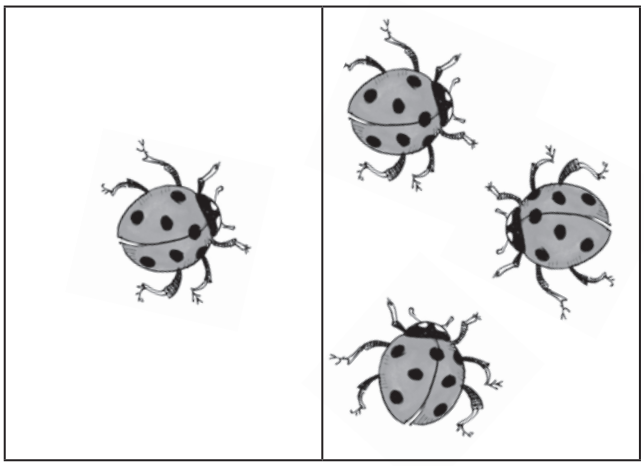

□ + □ = □

□ + □ = □

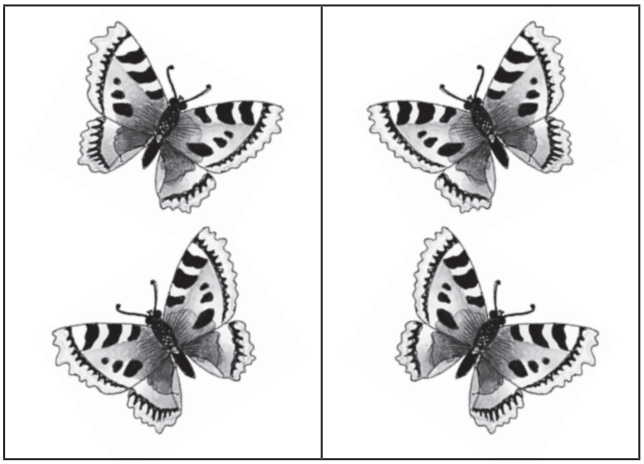

□ + □ = □

□ + □ = □

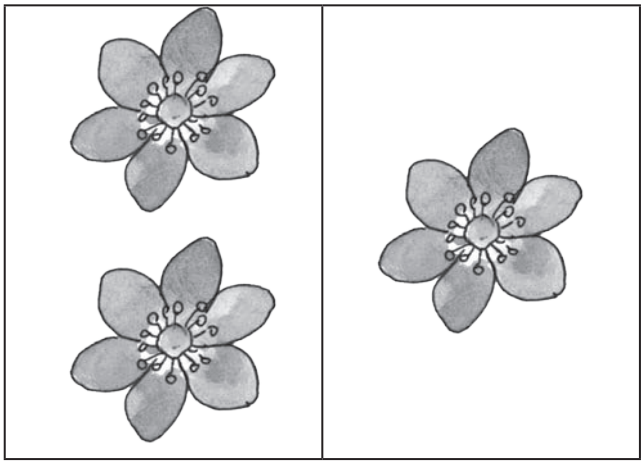

□ + □ = □

□ + □ = □

KIRJUTA ÜLESANNE VIHIKUSSE. **ARVUTA.**

1 + 1	2 + 2
2 + 1	1 + 2
3 + 1	1 + 3

ARVUTA. ÜHENDA JOONEGA ÜLESANNE JA SOBIV VAGUN.

VÄRVI NEED SAMA VÄRVIGA.

2 + 1 3 + 1 1 + 1

2 + 2 1 + 2

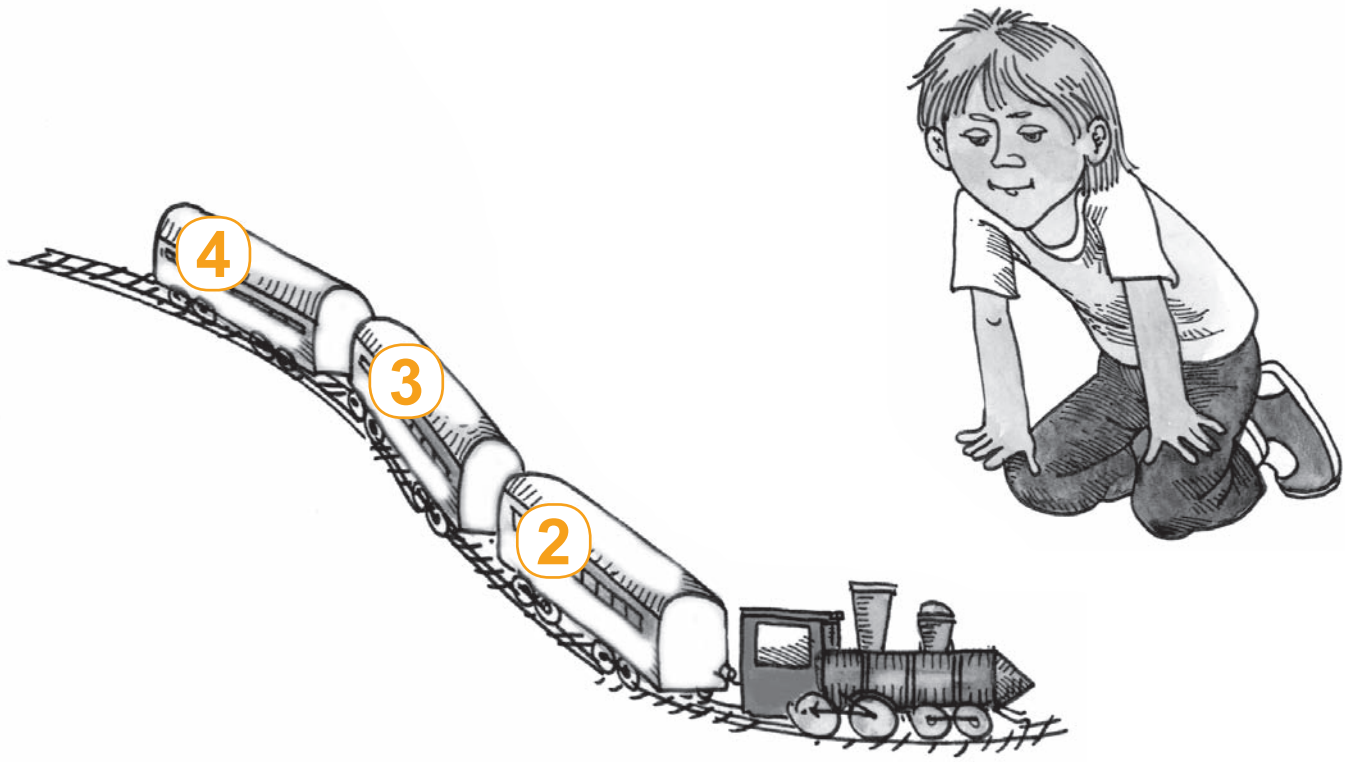

MITU POISSI OLI? MITU POISSI SÕIDAB JUURDE? MITU POISSI NÜÜD ON?

OLI _____ . _____ SÕIDAB JUURDE. NÜÜD ON _____ .

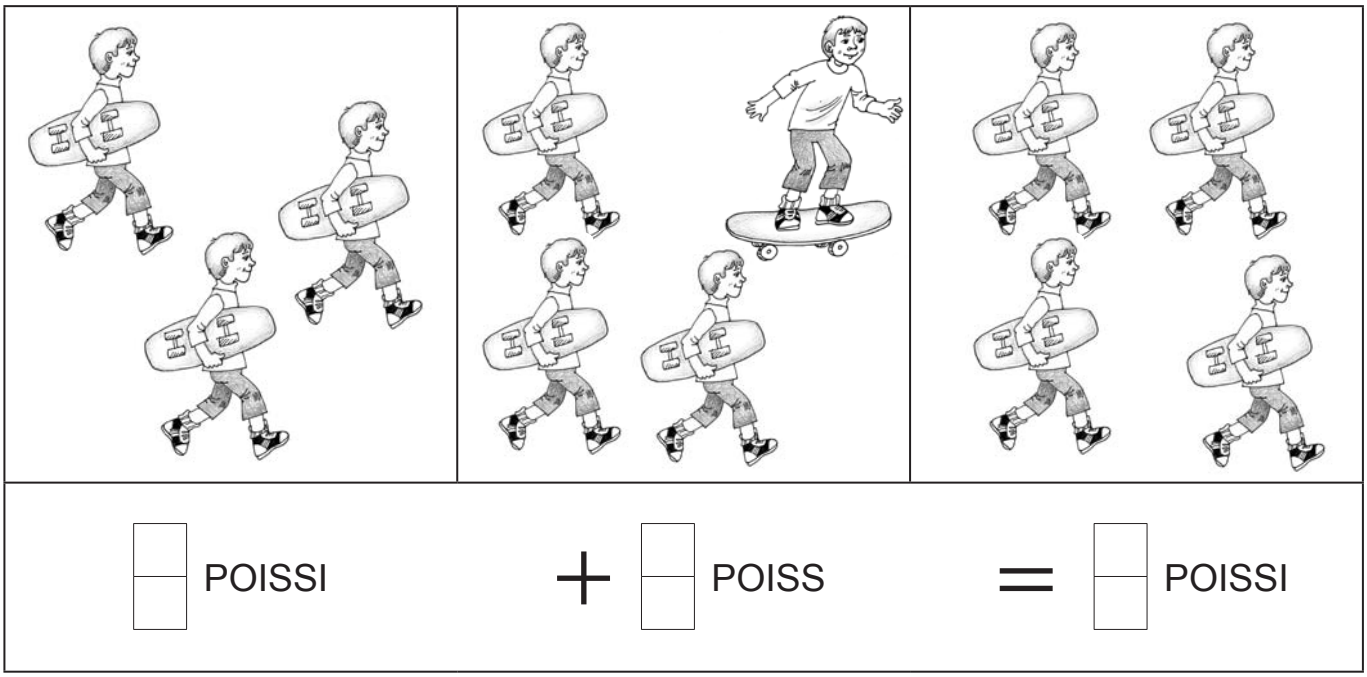

MITU _____? MITU _____? MITU _____?

OLI _____ . _____ PANEB JUURDE _____ . NÜÜD ON _____ .

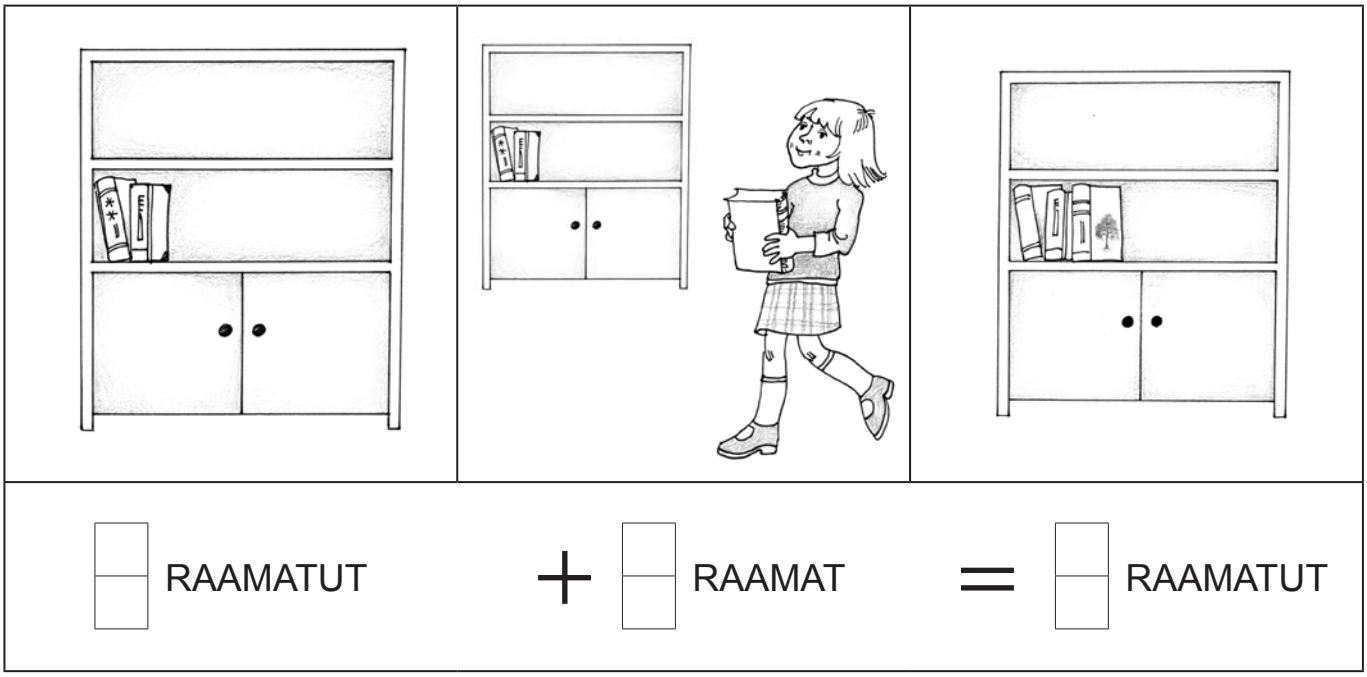

MÕTLE IGA PILDI KOHTA KÜSIMUS. **KOOSTA** LIITMIS+ÜLESANNE.
KIRJUTA PUUDUVAD NUMBRID. **LOE** ÜLESANDE LAHENDUS.

OLI _____ . _____ PANEB JUURDE _____ . NÜÜD ON _____ .

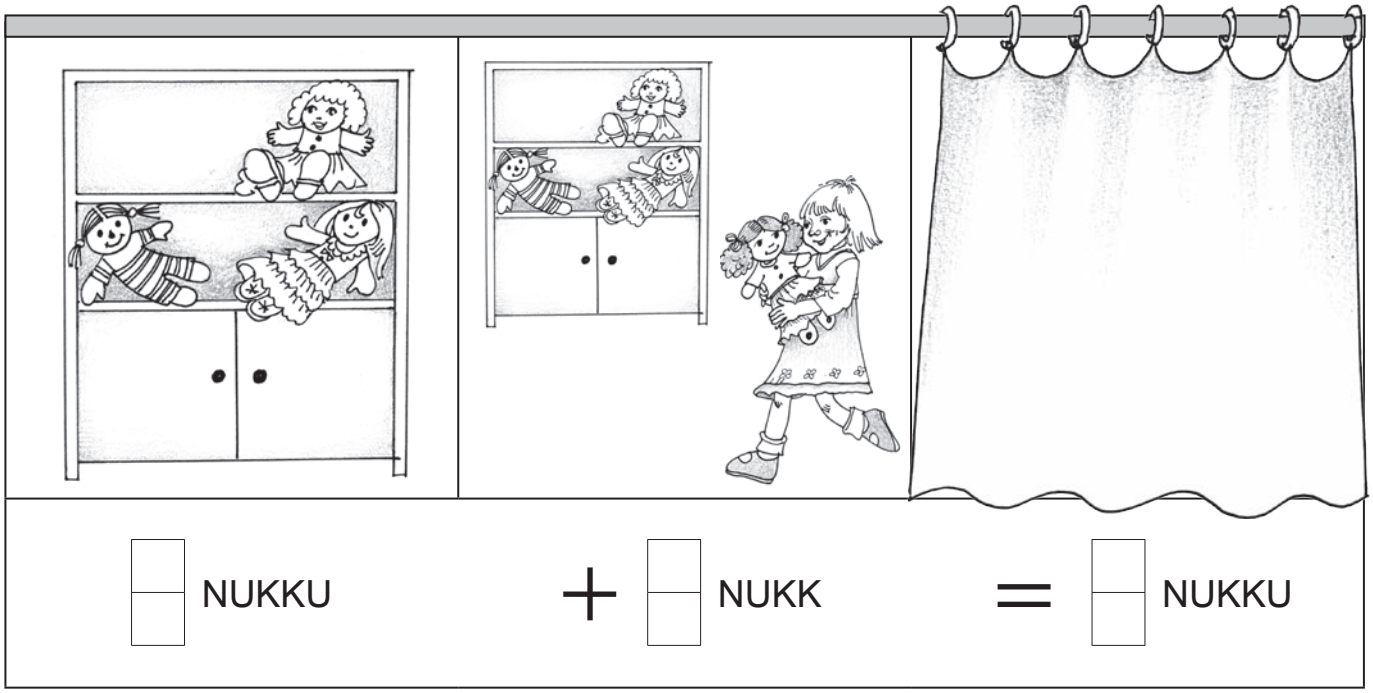

NUKKU + NUKK = NUKKU

OLI _____ . _____ SÕIDAB JUURDE. NÜÜD ON _____ .

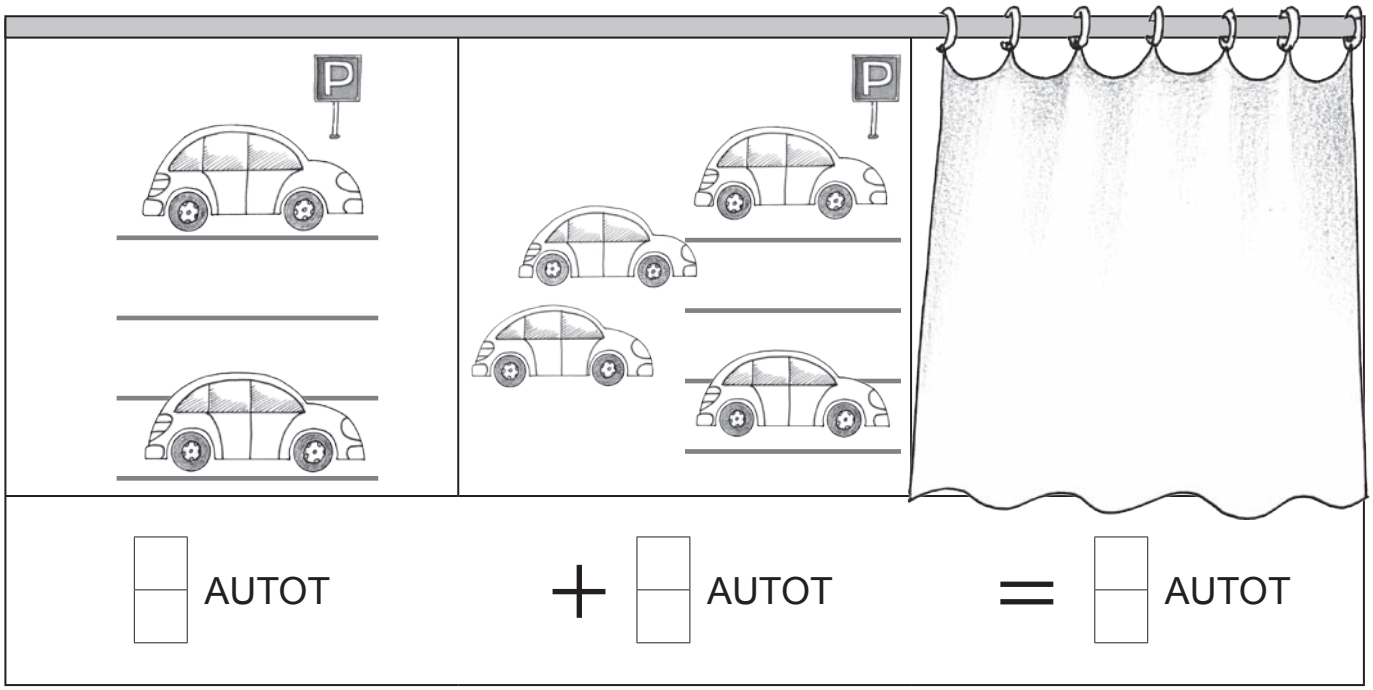

AUTOT + AUTOT = AUTOT

MÕTLE PEIDETUD PILDI KOHTA KÜSIMUS.

KOOSTA TEKST+ÜLESANNE. **KIRJUTA** PUUDUVAD NUMBRID.

LOE ÜLESANDE LAHENDUS.

5 VIIS

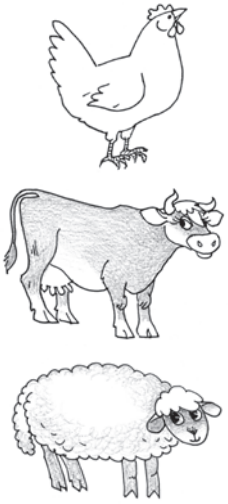

1 2 3 4 5

MIS ON PILDIL? MITU?

VÄRVI NII+SAMA PALJU RUUTE.

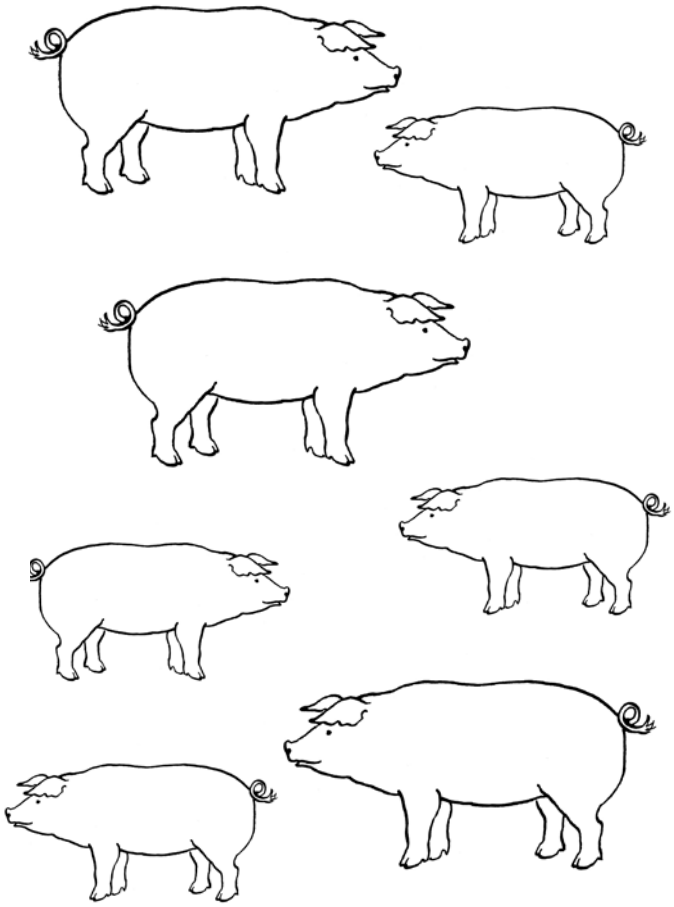

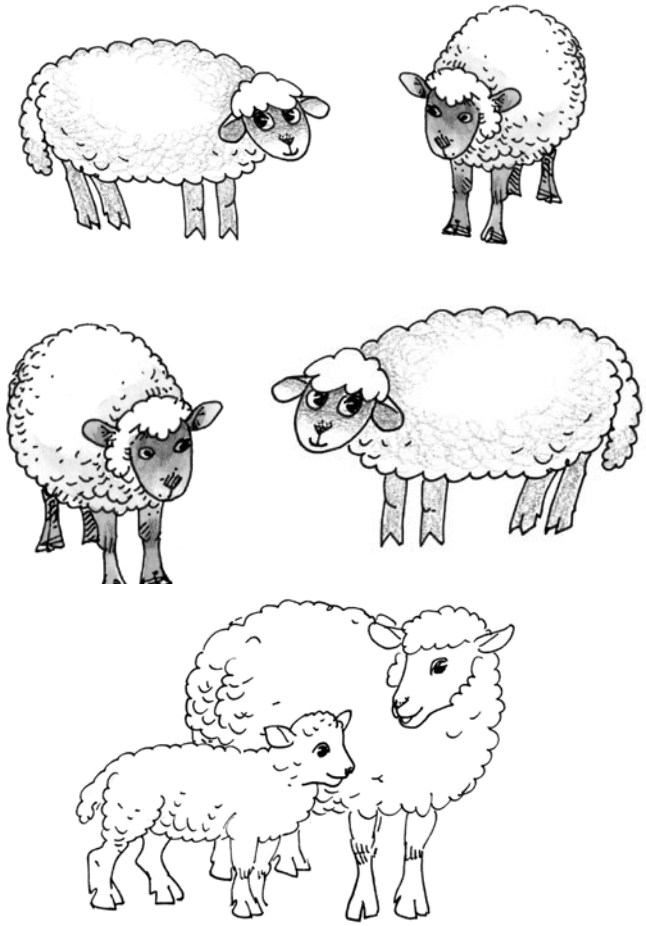

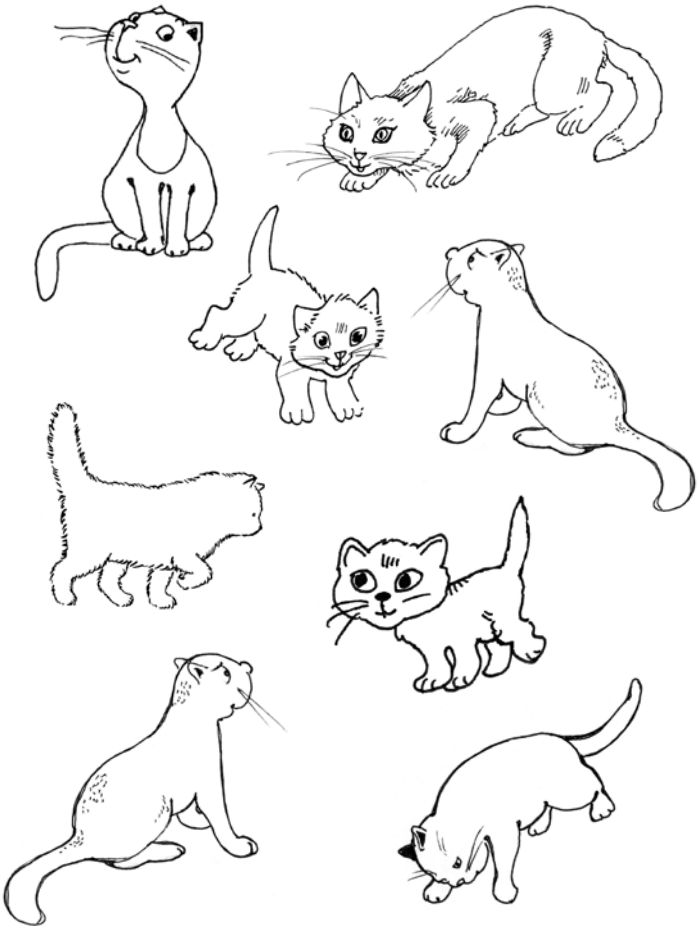

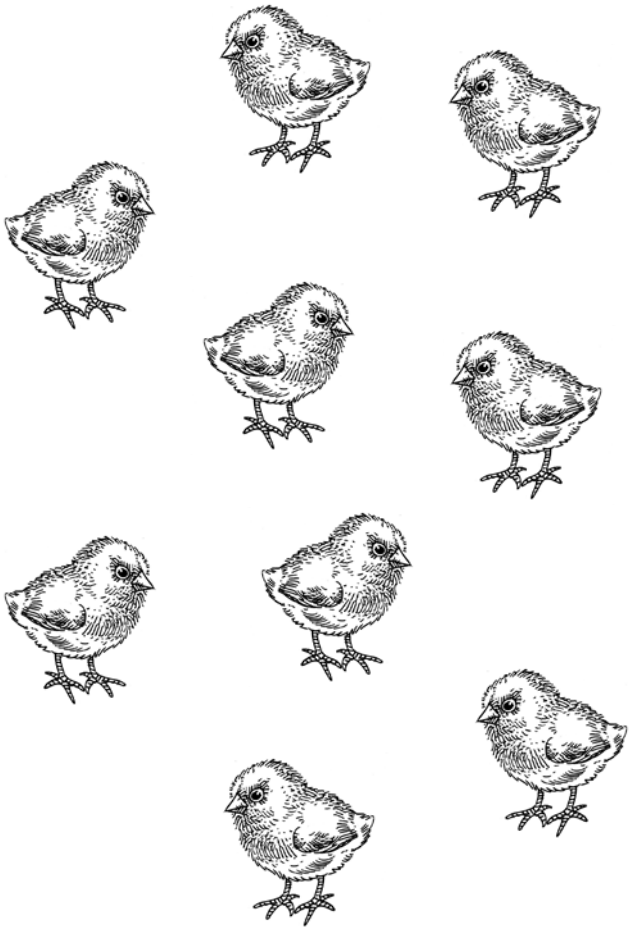

ERALDA IGAST HULGAST VIIS LOOMA. **VÄRVI** NEED.

MITU LOOMA ON HULGAS? **TÕMBA** ÕIGELE ARVULE RING ÜMBER.
VÄRVI HULK, MILLES ON VIIS LOOMA.

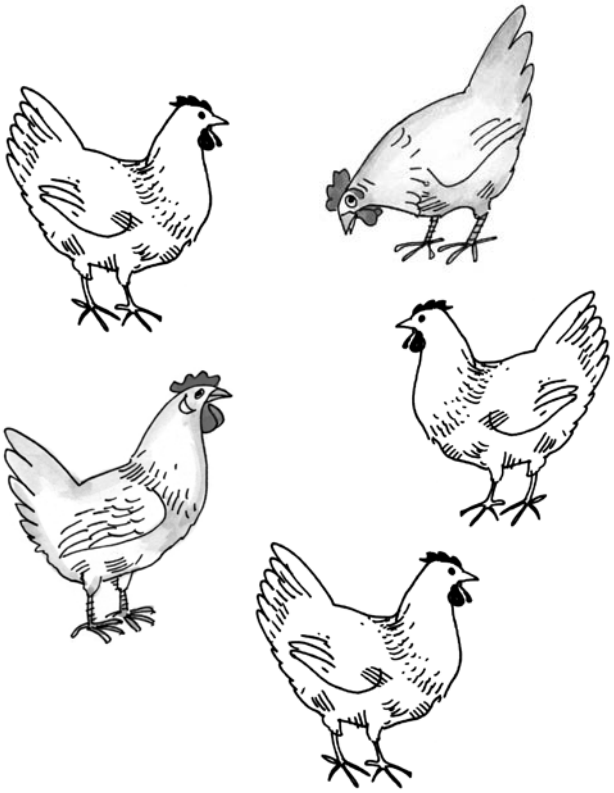

1 2 3 4 5

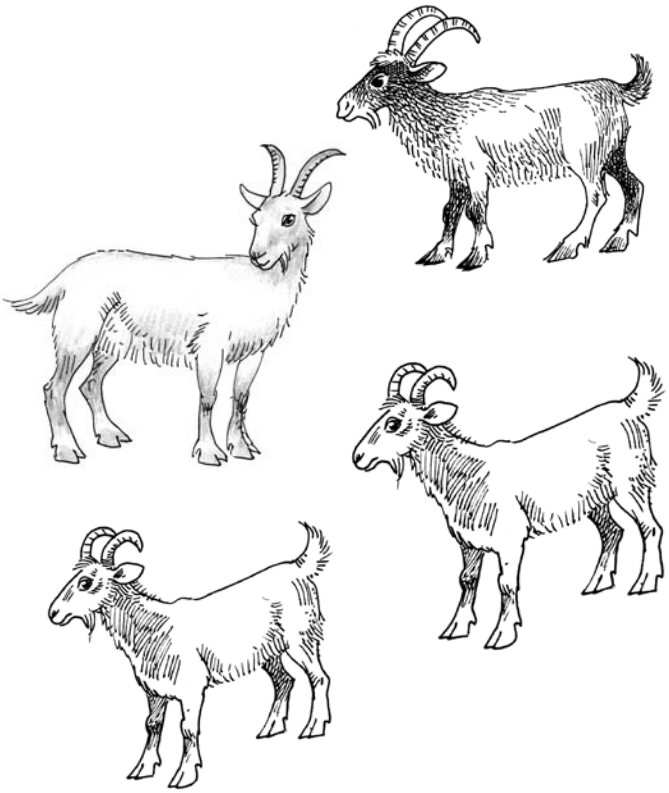

1 2 3 4 5

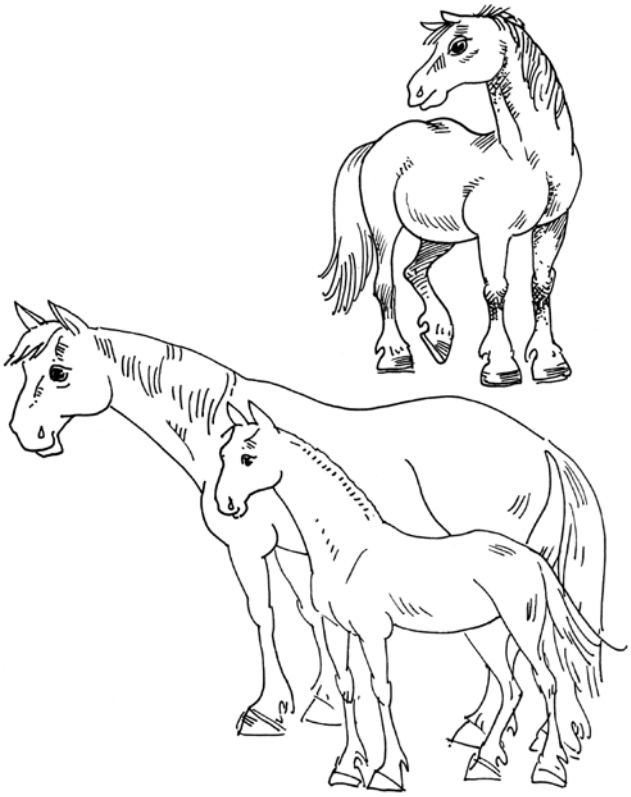

1 2 3 4 5

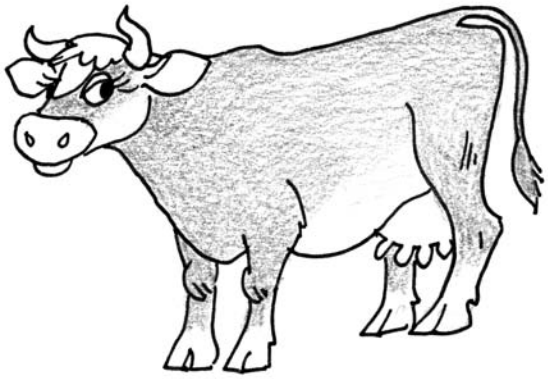

1 2 3 4 5

JÄTKA RIDA.

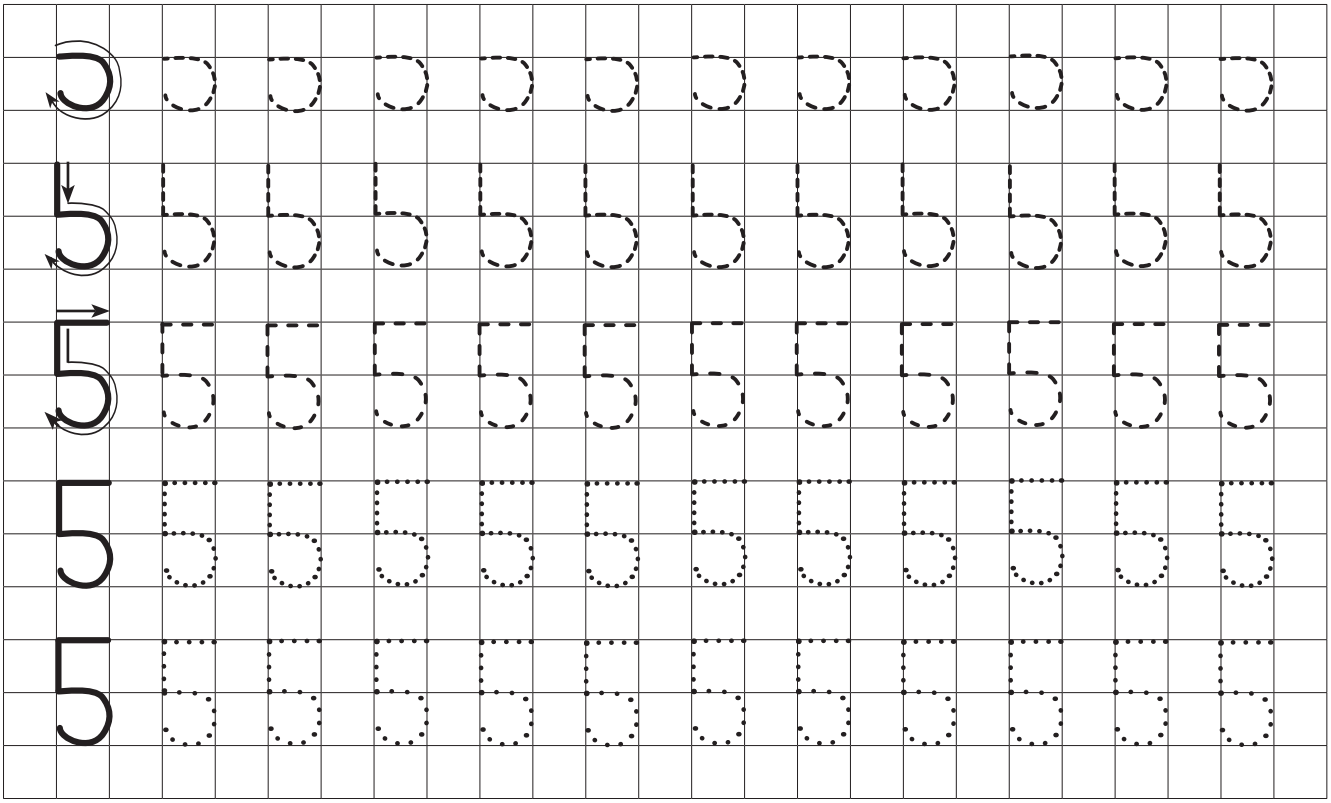

KIRJUTA PUUDUVAD NUMBRID. **LOE** ARVU+RIDA. **VÄRVI** RUUDUD.

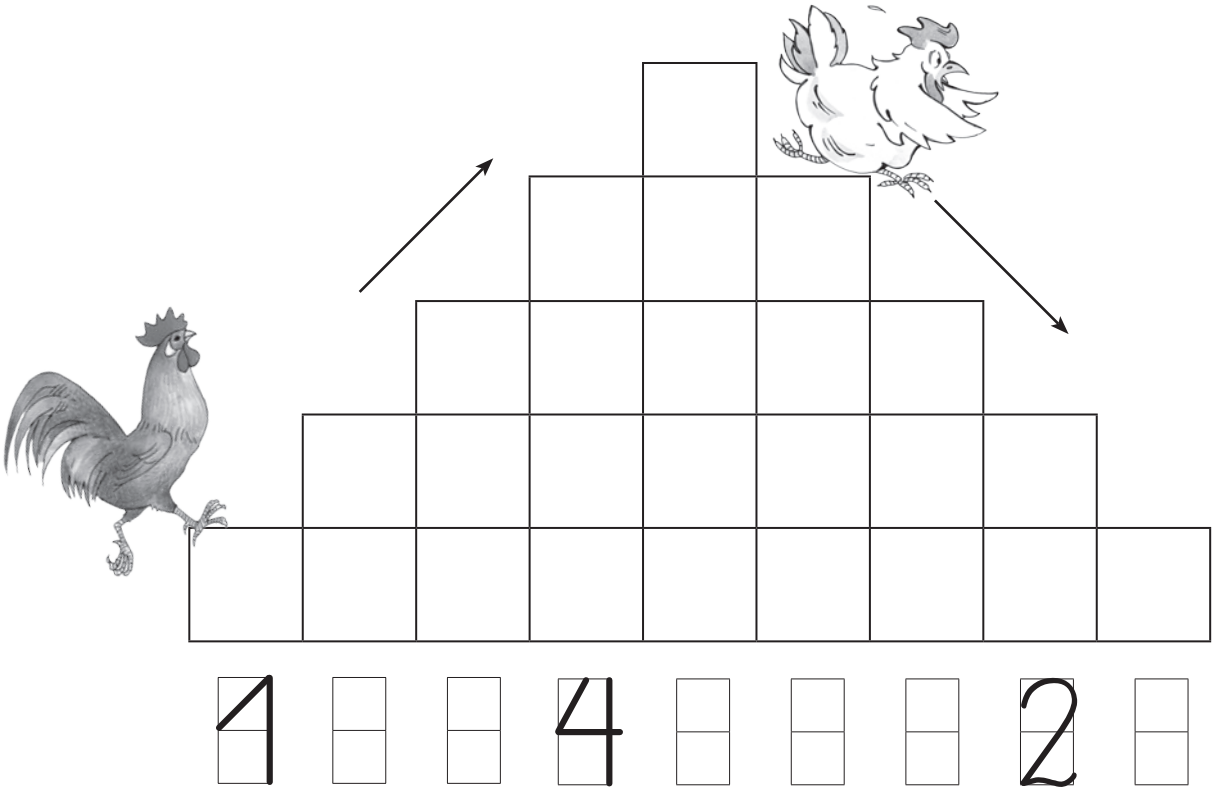

KIRJUTA PILDI JUURDE ÕIGE ARV. **VÄRVI** HULK, MILLES ON VIIS LINDU.

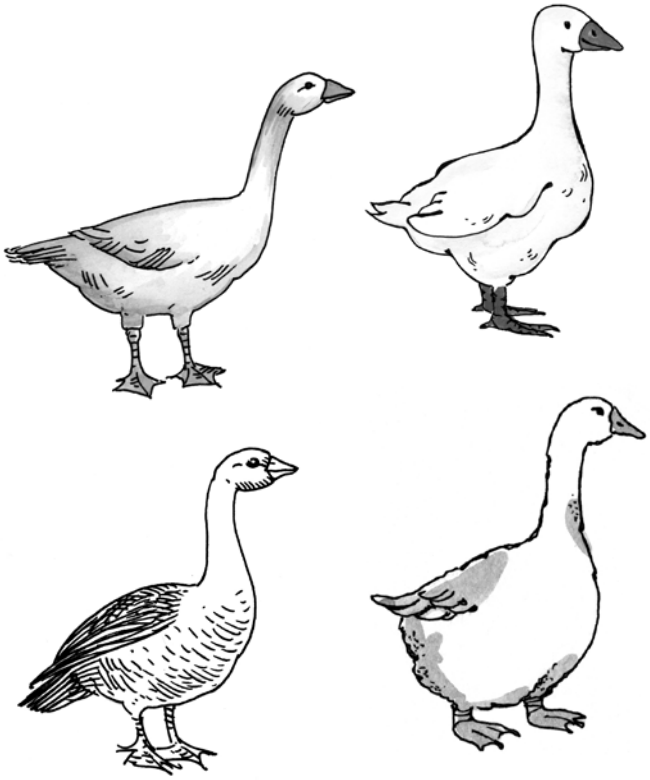

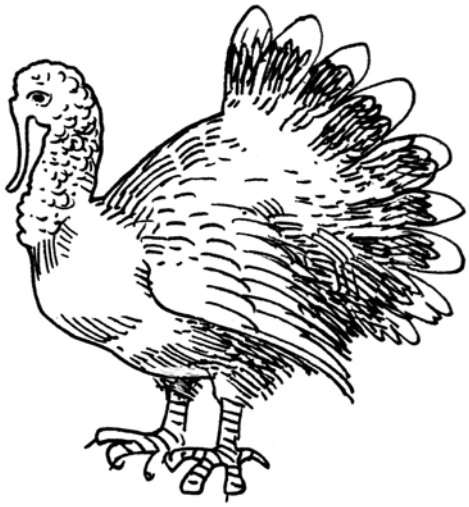

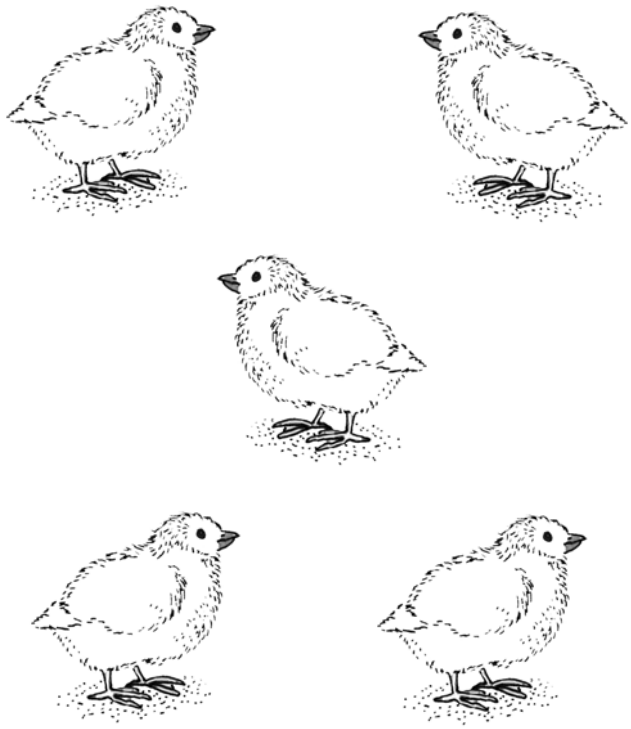

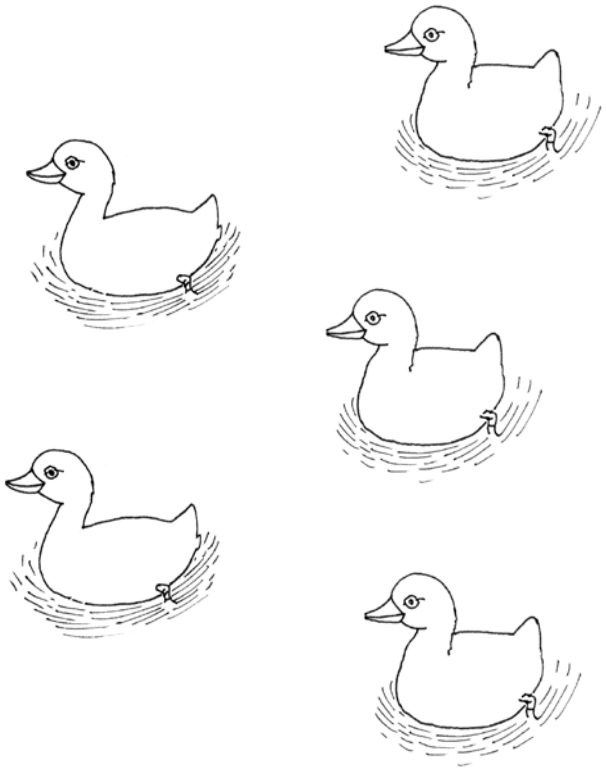

LEIA VALESTI KIRJUTATUD NUMBER. **PÕHJENDA.**

ÕIGESTI KIRJUTATUD NUMBER KIRJUTA ÜLE.

KIRJUTA ÕIGESTI.

PIIRA LOOMADE HULGAD JOONEGA.

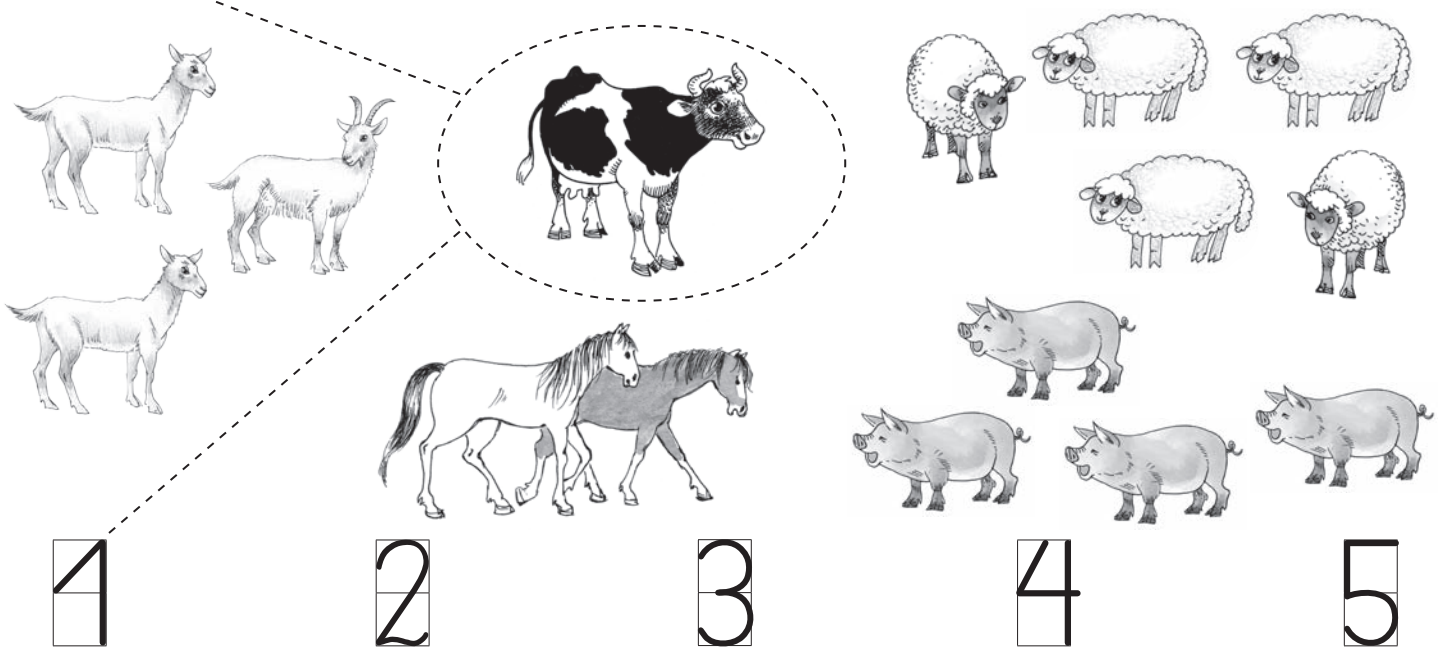

ÜHENDA JOONEGA ARV, SÕNA JA HULK.

ÜKS	KAKS	KOLM	NELI	VIIS

1 2 3 4 5

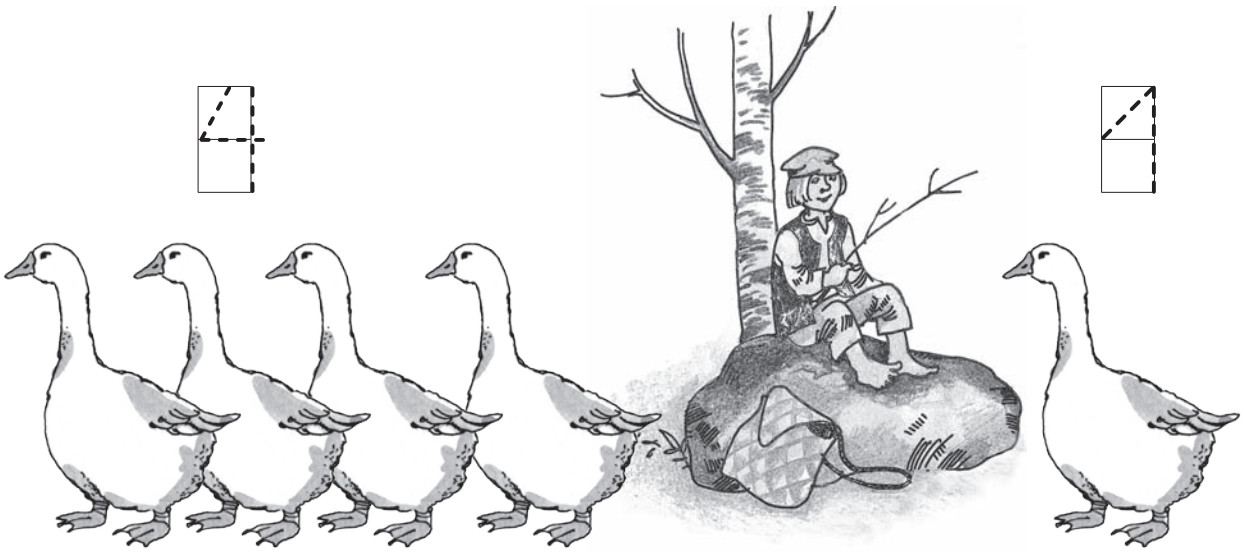

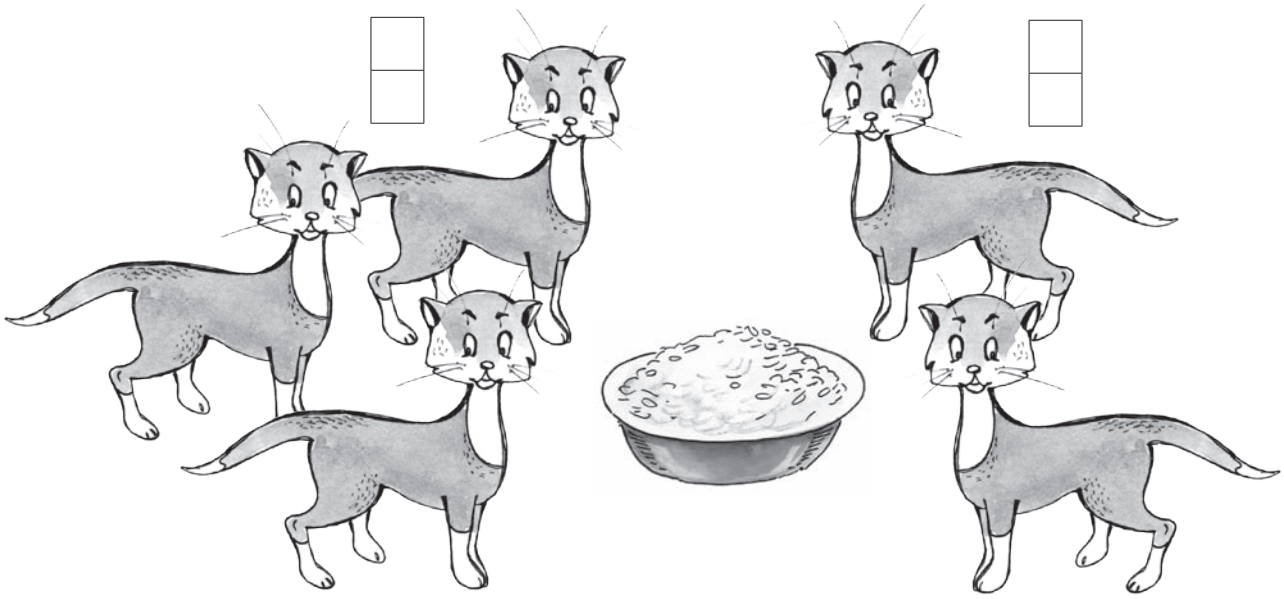

KIRJUTA PUUDUVAD ARVUD. **RÄÄGI.**

5

ON JA

5

ON JA

KIRJUTA PUUDUVAD ARVUD. **RÄÄGI.**

5

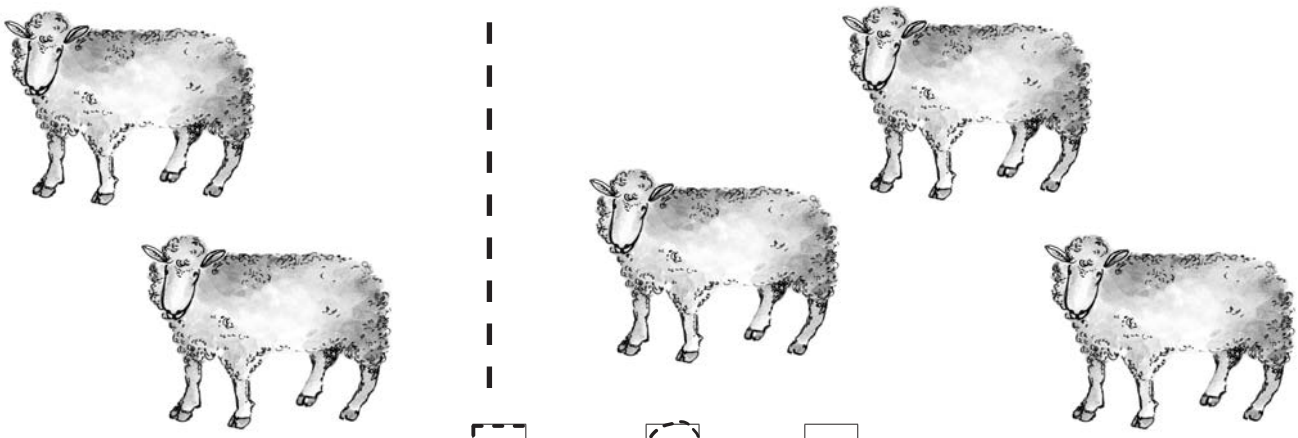

ON JA

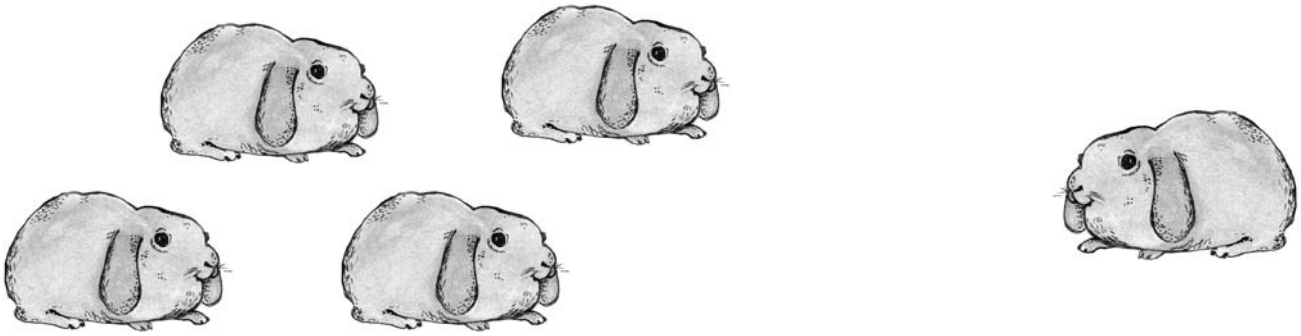

ON JA

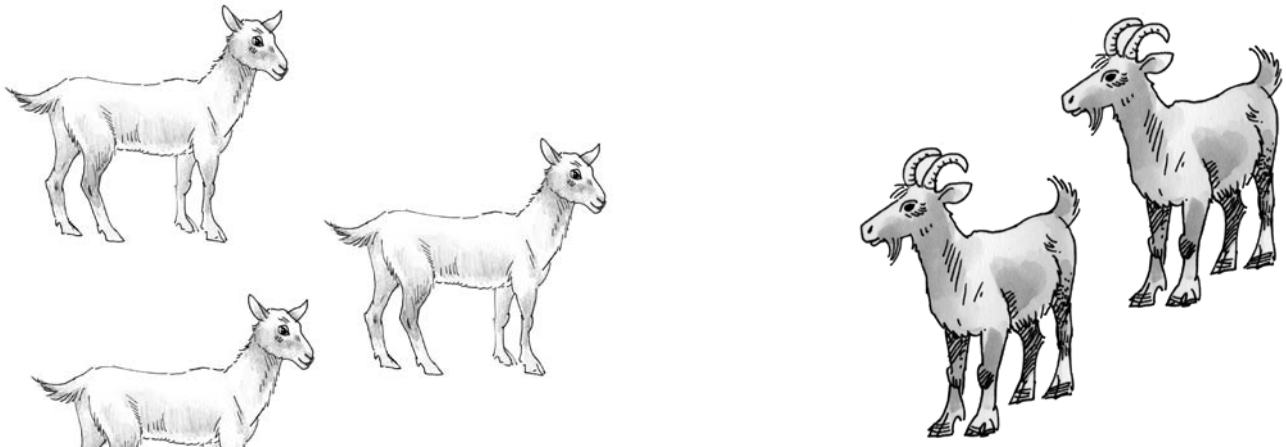

ON JA

JOONISTA VAJALIK ARV RINGE. **RÄÄGI.**

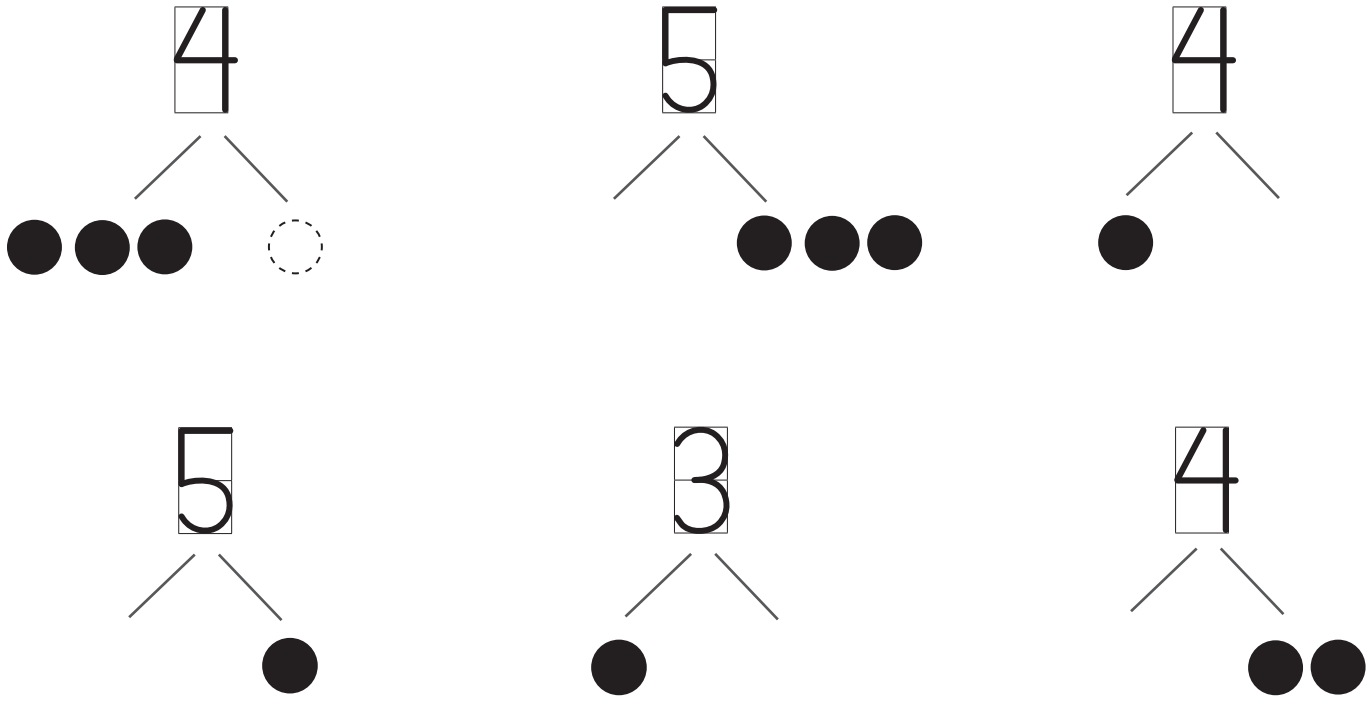

KIRJUTA PUUDUVAD NUMBRID. **RÄÄGI.**

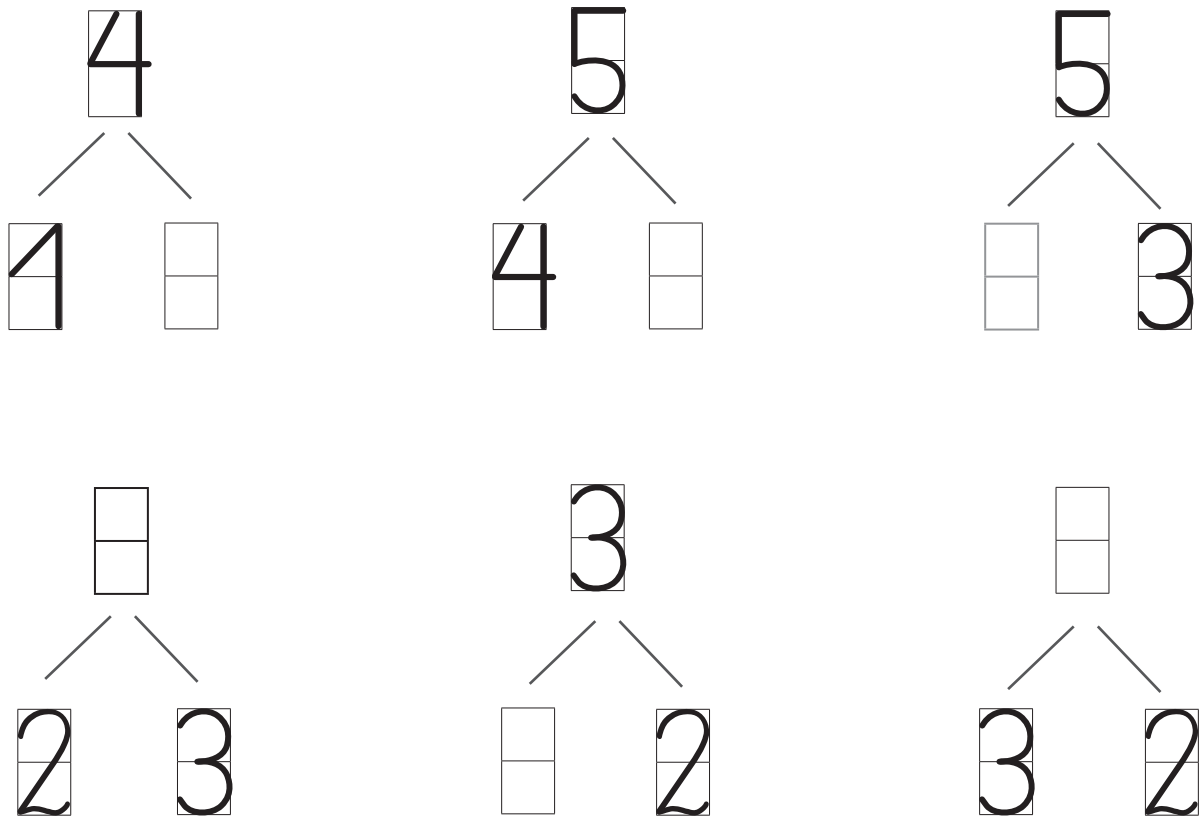

KIRJUTA PUUDUVAD ARVUD.

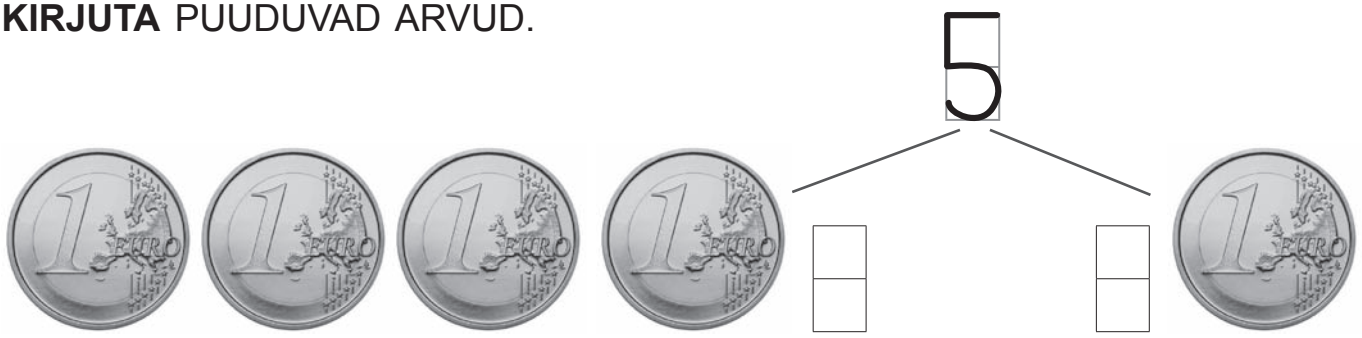

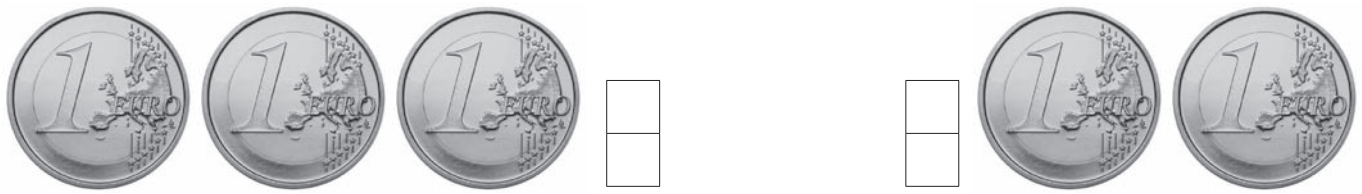

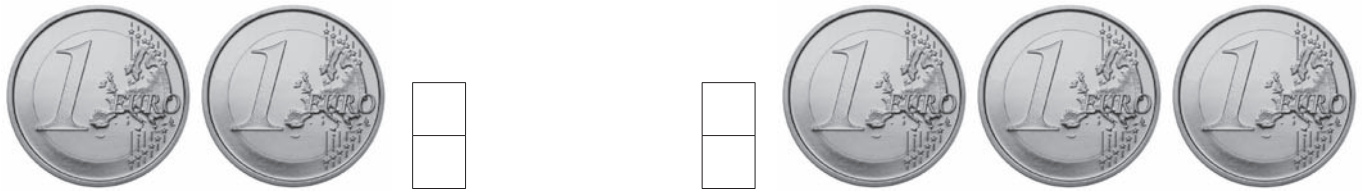

RÄÄGI.

ON JA

KIRJUTA PUUDUVAD ARVUD.

RÄÄGI.

ON JA

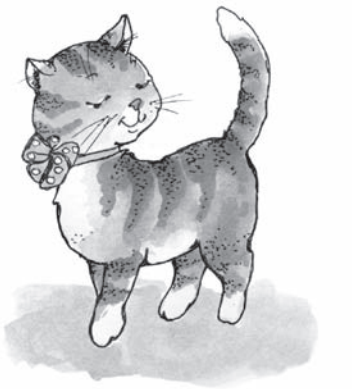

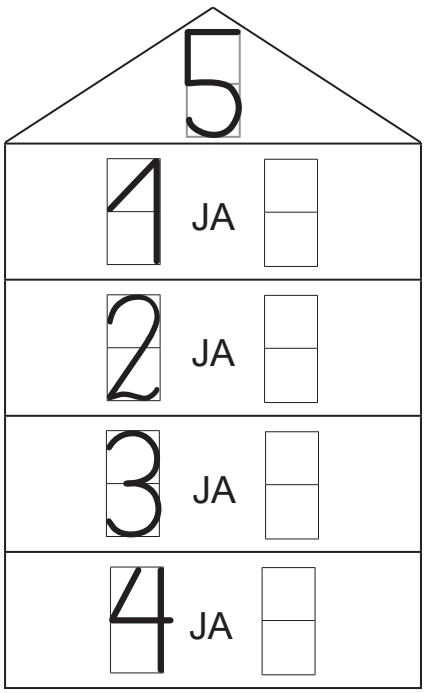

VÕRDLE HULKI JA ARVE. **KIRJUTA** PUUDUVAD ARVUD JA MÄRGID.

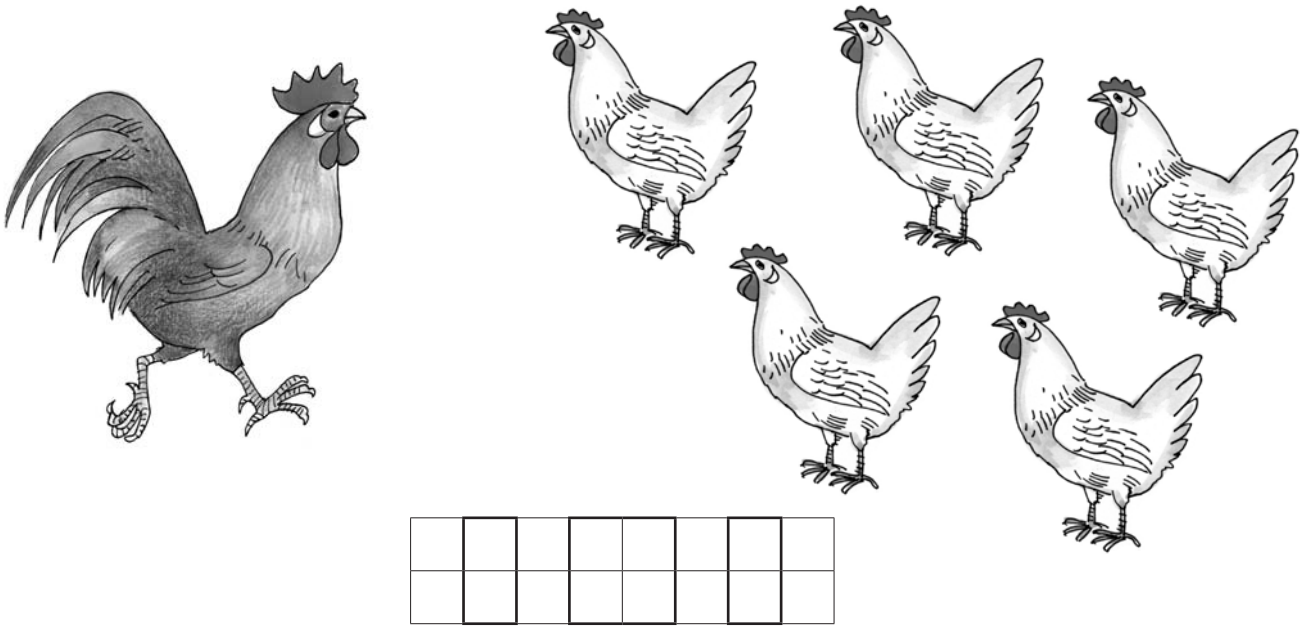

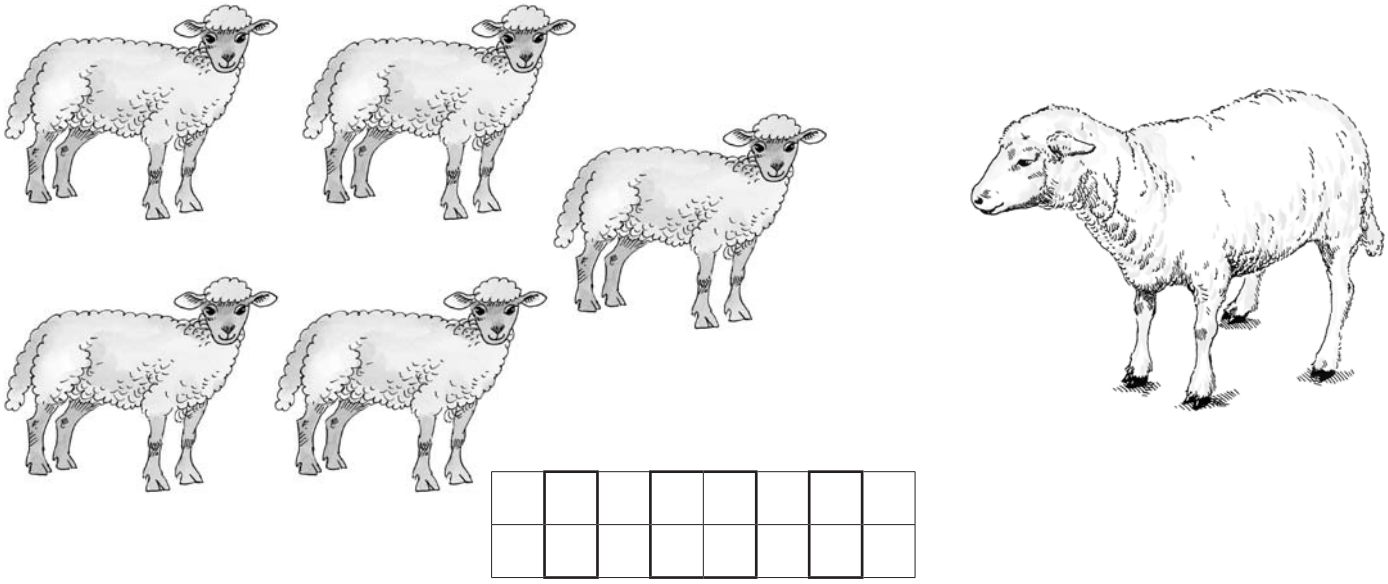

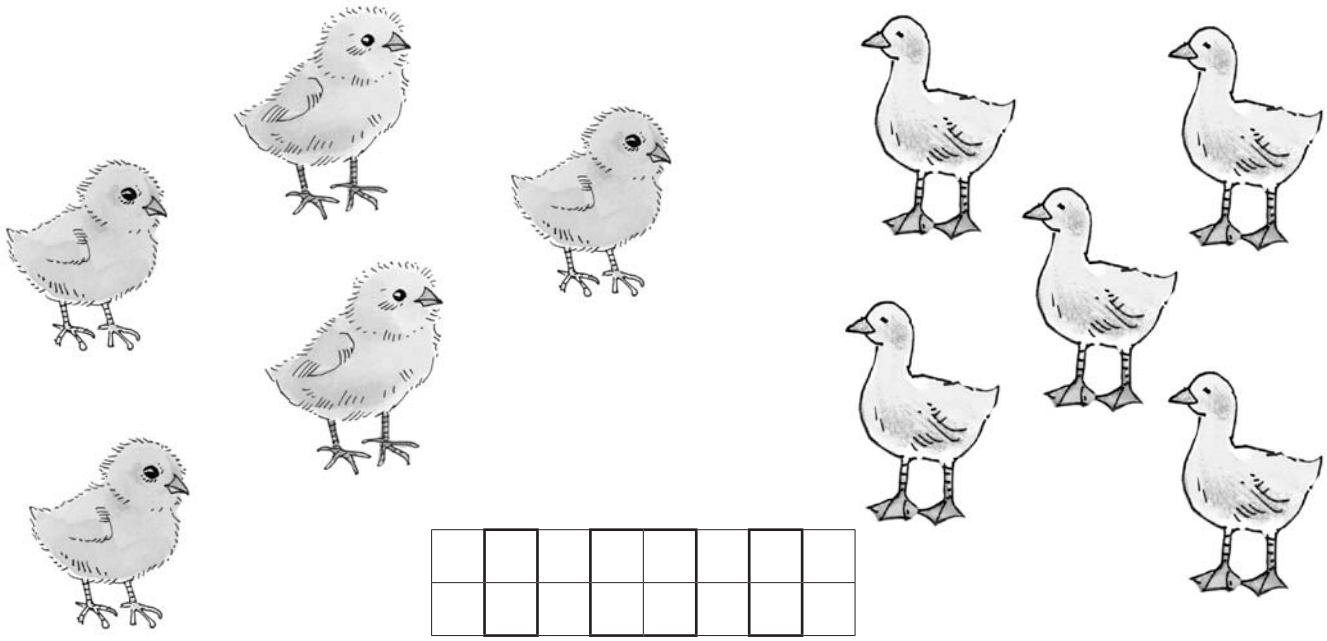

VÄRVI VAJALIK ARV RUUTE. **VÕRDLE.**

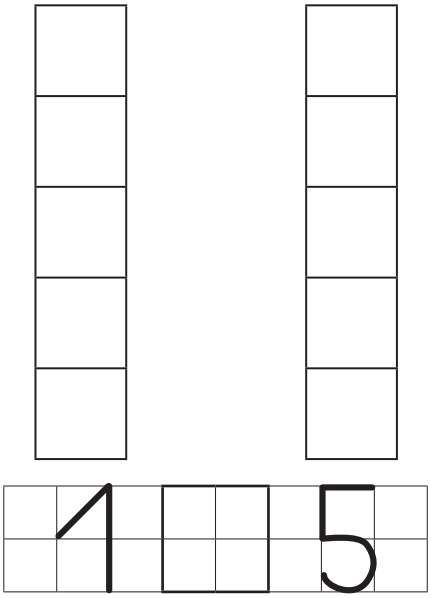

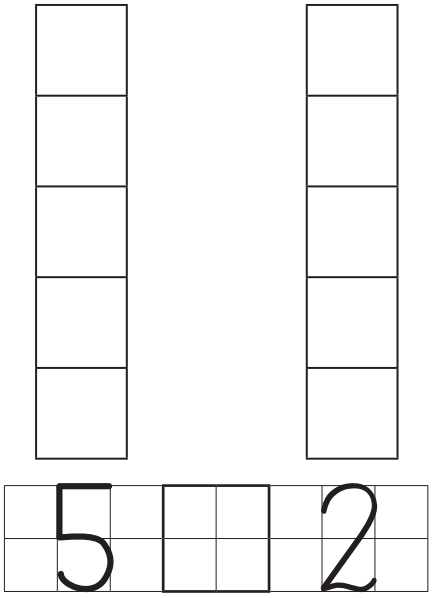

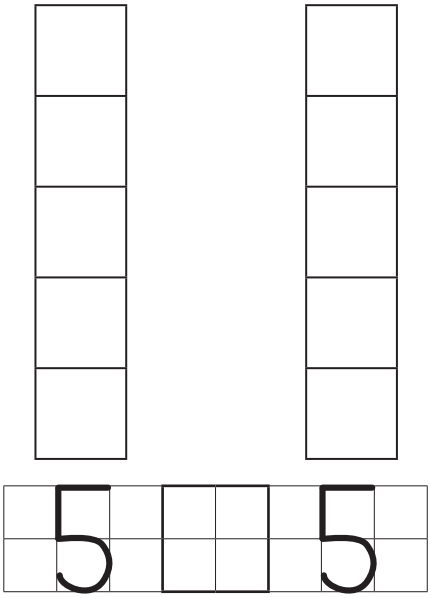

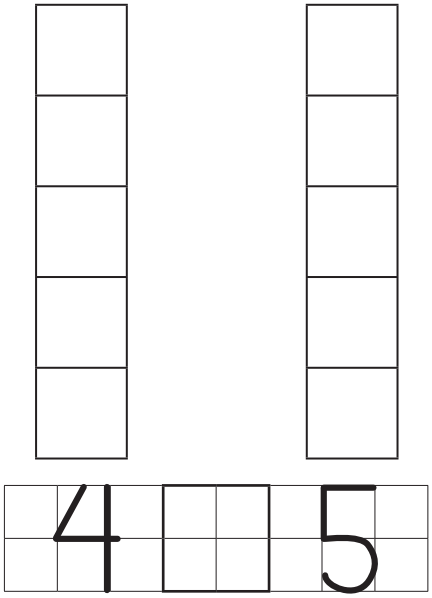

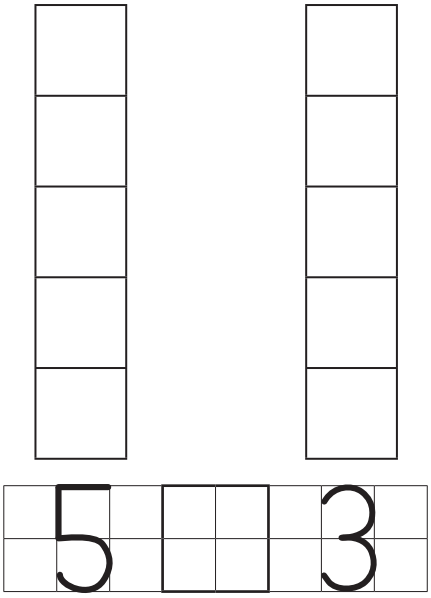

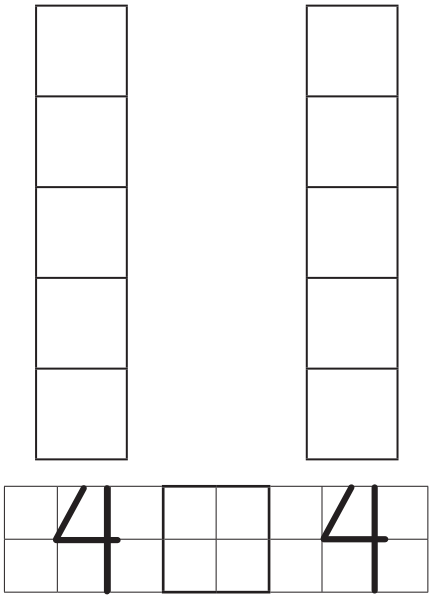

MITU? MITMES?

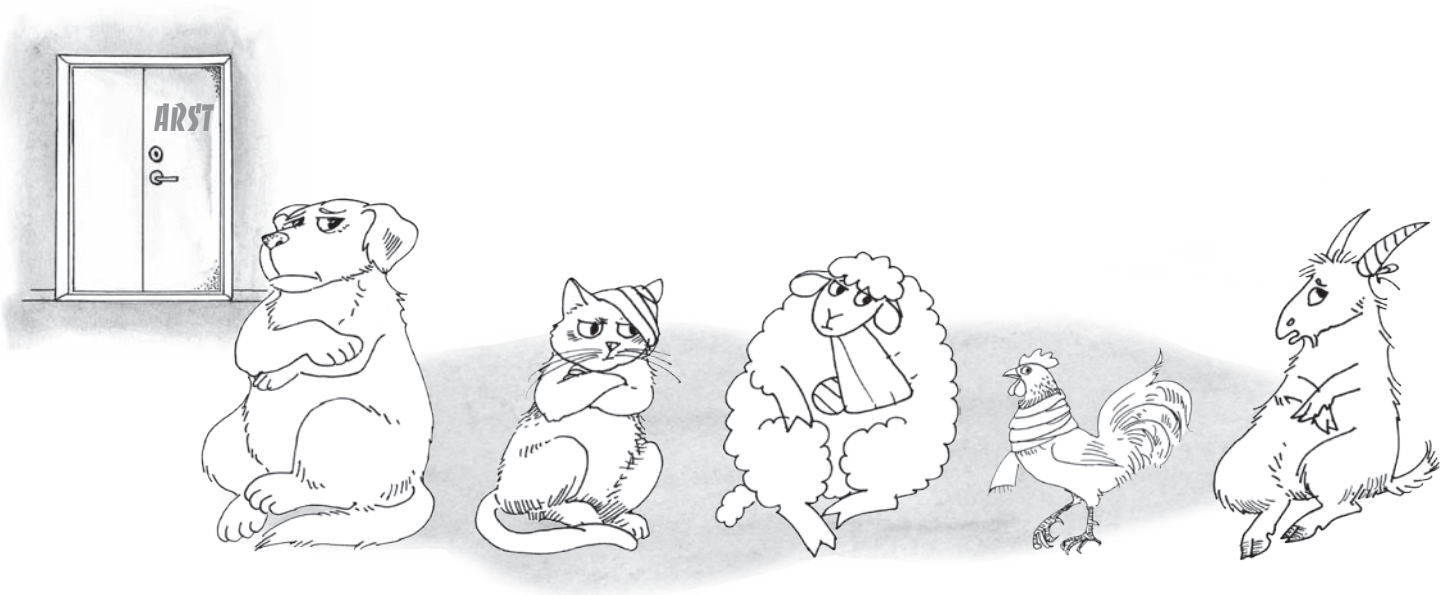

MITU LOOMA ON?

KASS ON ..... .

LAMMAS ON ..... .

KUKK ON ..... .

KOER ON ..... .

KITS ON ..... .

ESIMENE

TEINE

KOLMAS

NELJAS

VIIES

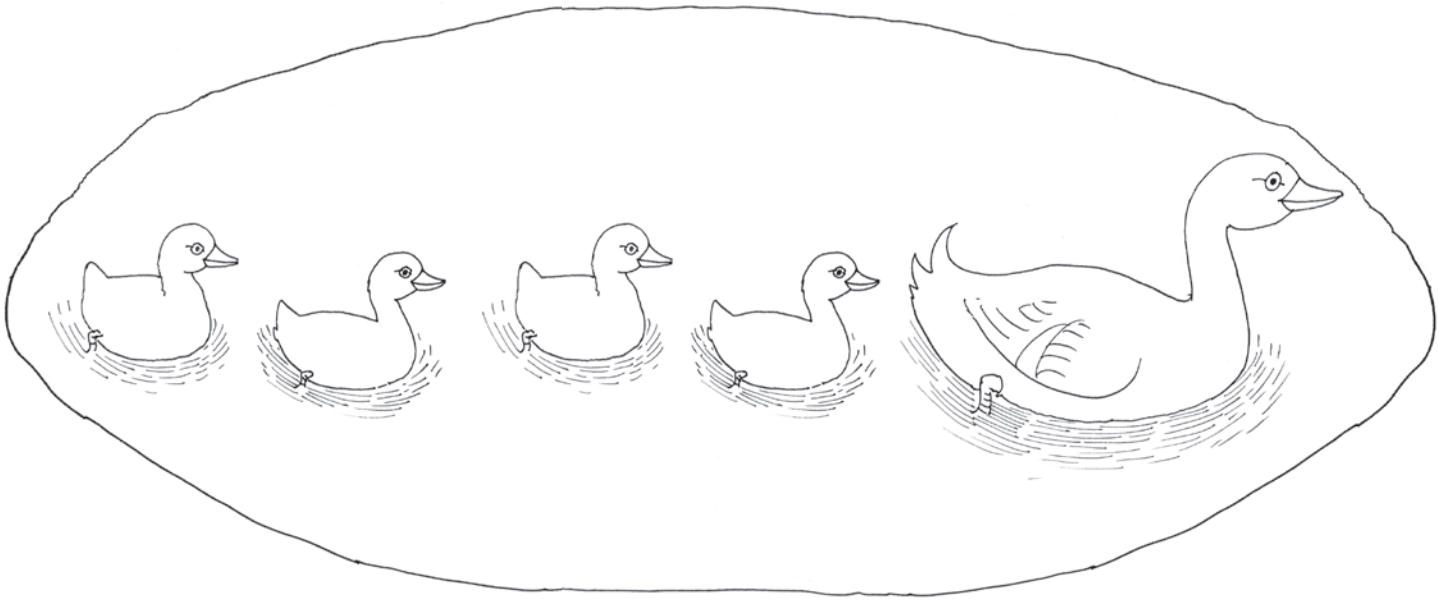

MITU PARTI ON?

MITU PARDI+POEGA ON?

MITMES ON PARDI+EMA?

KIRJUTA PILDI JÄRGI LIITMIS+ÜLESANNE. **ARVUTA. LOE.**

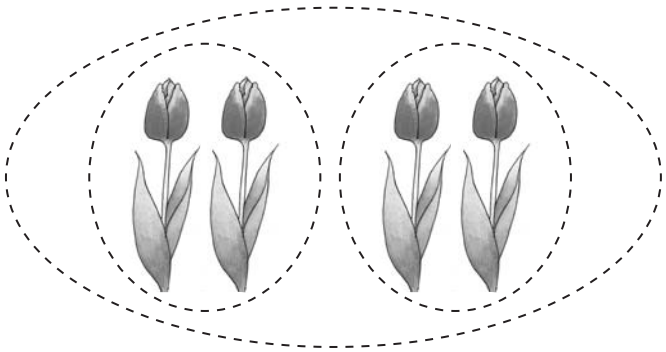

			+				=			

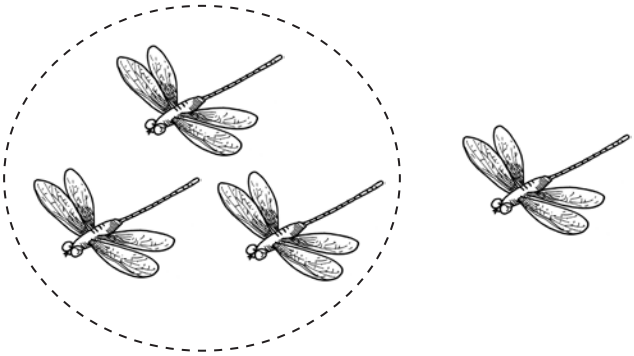

			+				=			

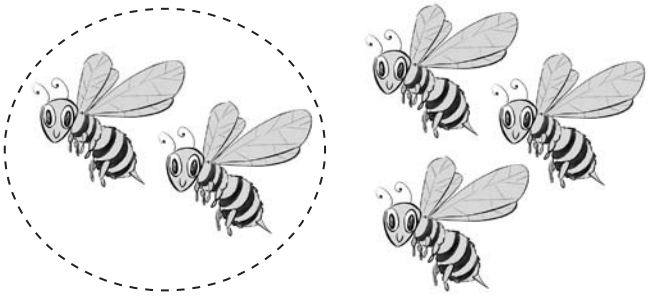

			+				=			

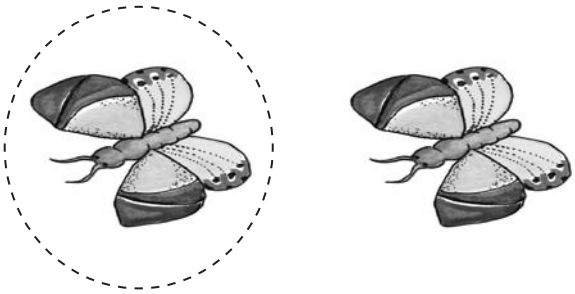

			+				=			

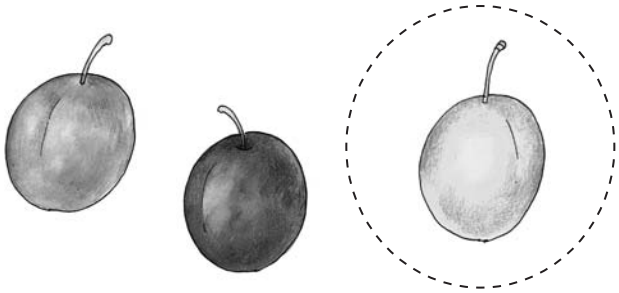

			+				=			

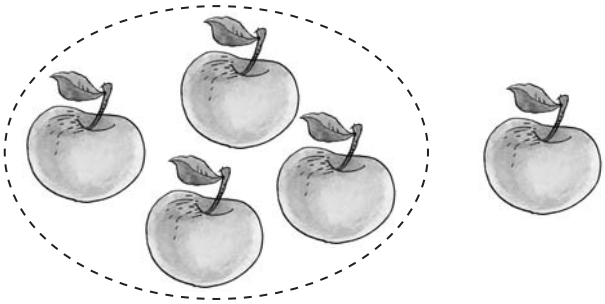

			+				=			

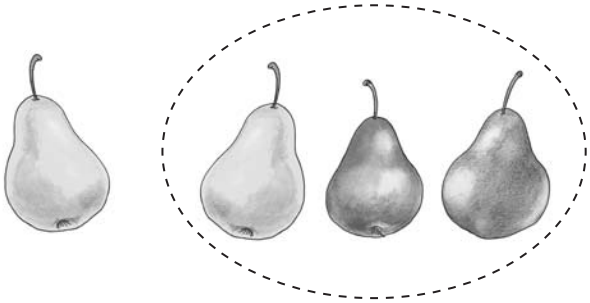

			+				=			

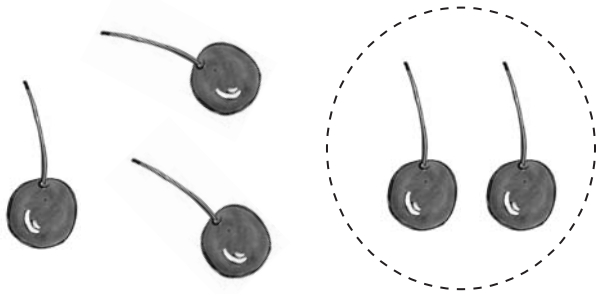

			+				=			

JOONISTA LIITMIS+ÜLESANDE JÄRGI VAJALIK ARV KUJUNDEID.
ÜHENDA HULGAD JOONEGA. **ARVUTA. LOE.**

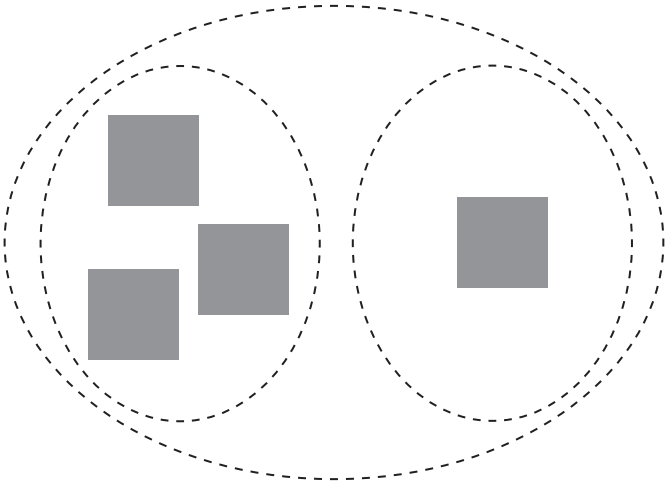

3 + 1 = □

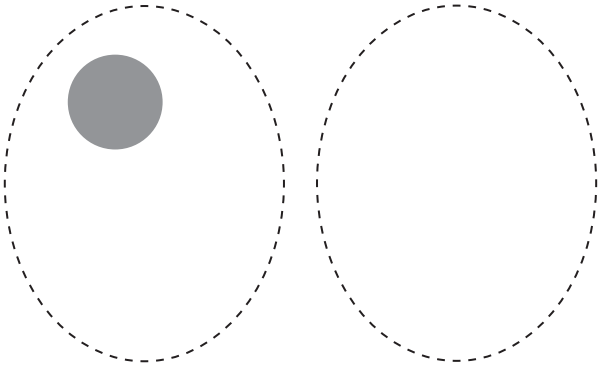

4 + 1 = □

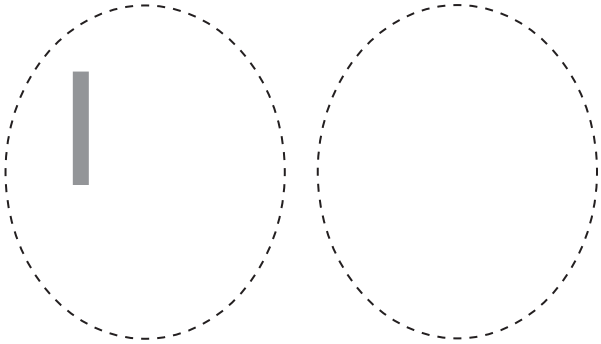

2 + 2 = □

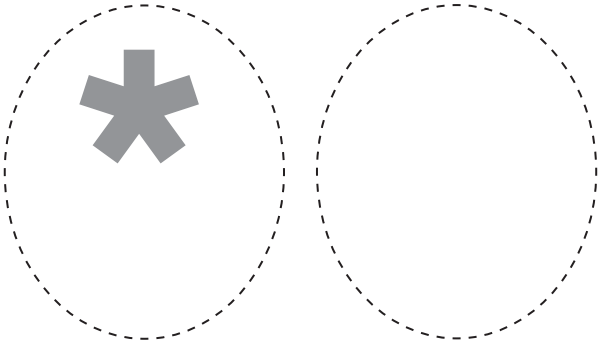

2 + 3 = □

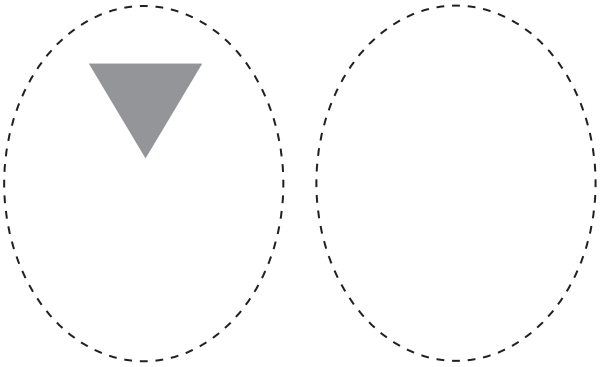

1 + 4 = □

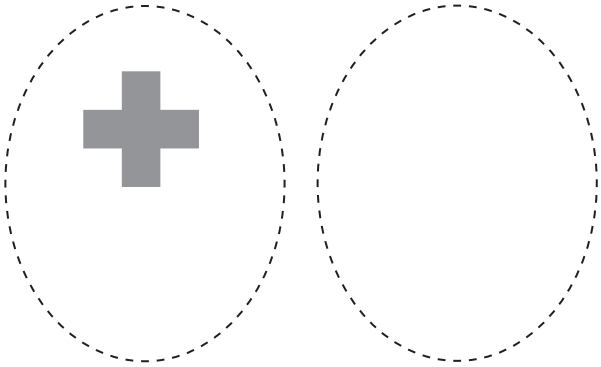

1 + 2 = □

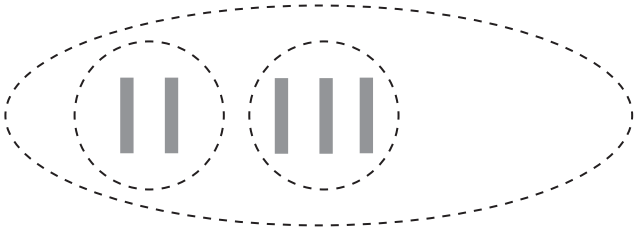

JOONISTA VAJALIK ARV KRIIPSE. **ÜHENDA** HULGAD JOONEGA. **ARVUTA.** **LOE** ÜLESANDED.

2 + 3 = □

2 + 2 = □

4 + 1 = □

3 + 2 = □

KOOSTA PILDI JÄRGI LIITMIS+ÜLESANNE.

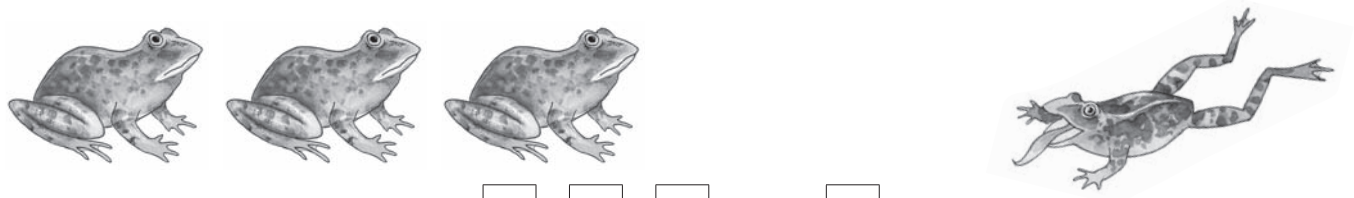

□ □ □ = □

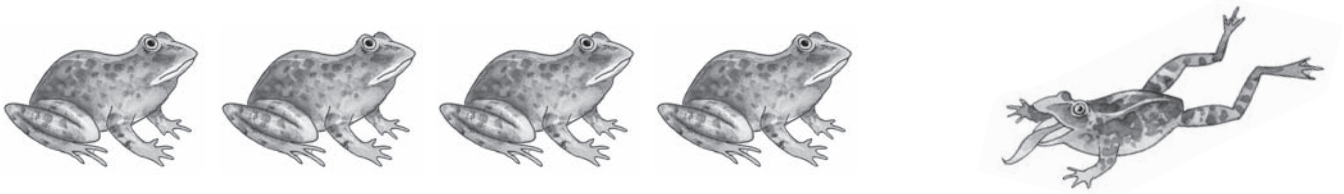

□ □ □ = □

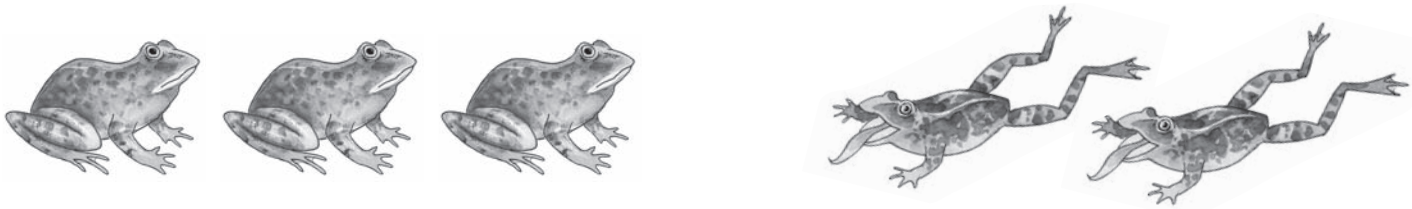

□ □ □ = □

ÜHENDA JOONEGA SARNASED PILDID.

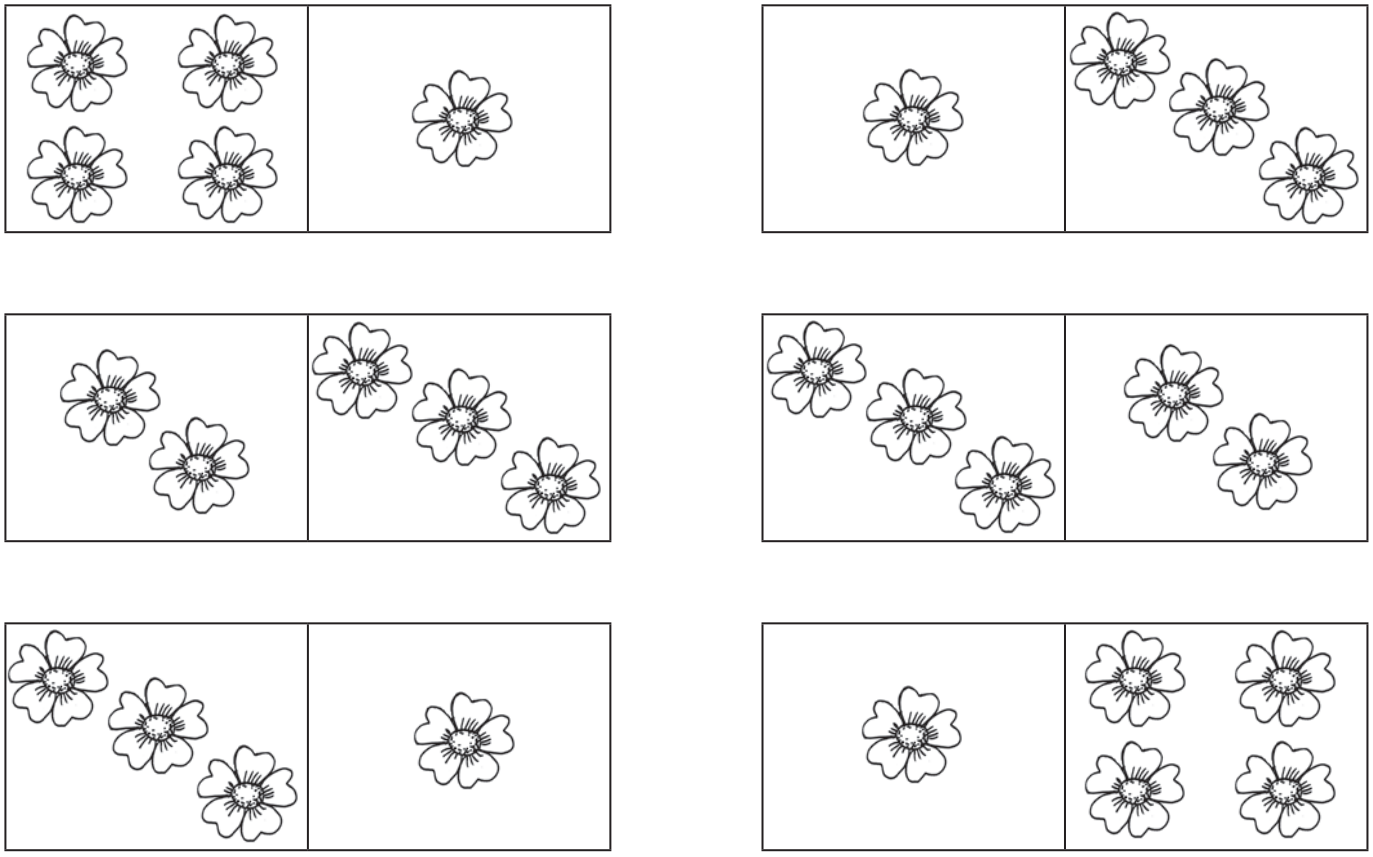

VÄRVI LILLED SARNASTEL PILTIDEL SAMA VÄRVIGA.

ARVUTA. ÜHENDA SARNASED ÜLESANDED JOONEGA. **LOE.**

4 + 1 = ☐	3 + 2 = ☐
2 + 3 = ☐	1 + 2 = ☐
3 + 1 = ☐	1 + 4 = ☐
2 + 1 = ☐	1 + 3 = ☐

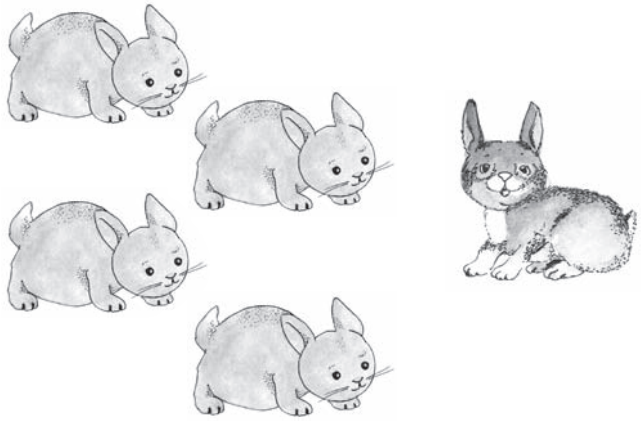

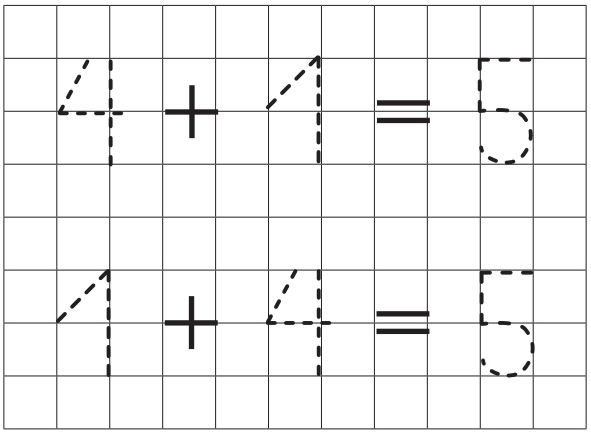

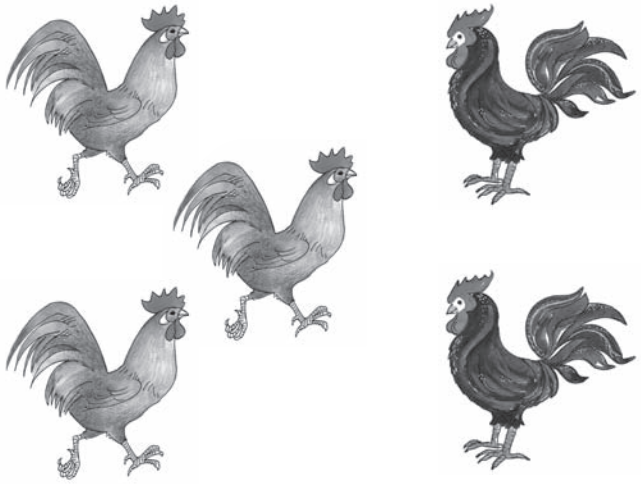

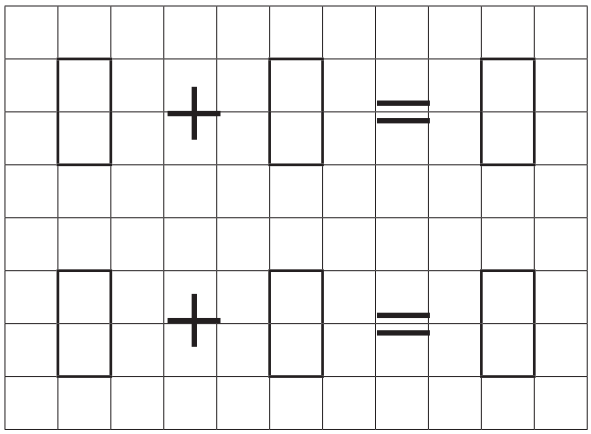

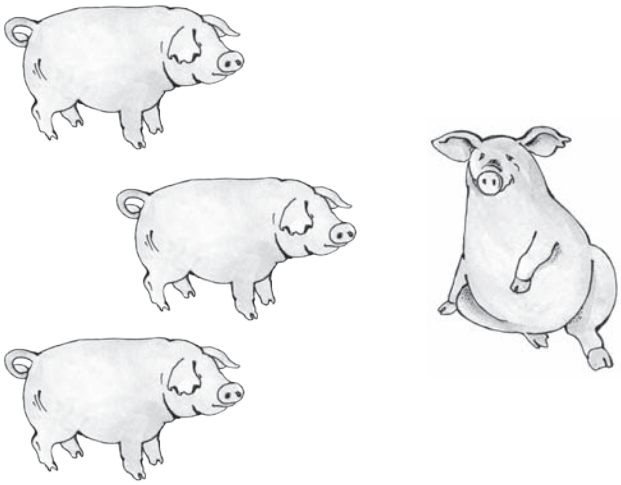

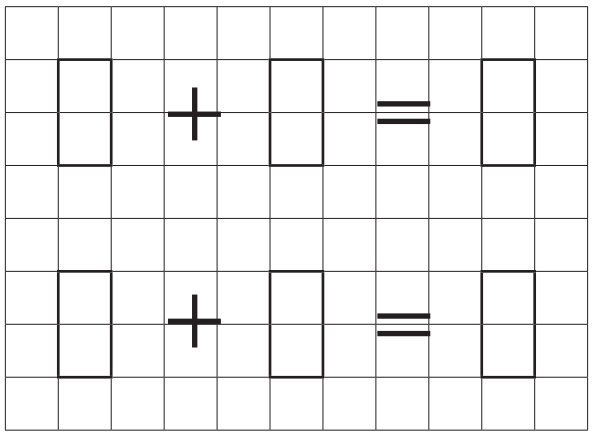

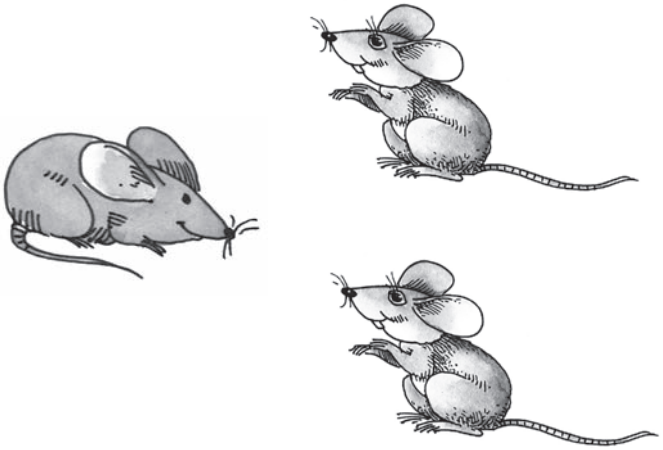

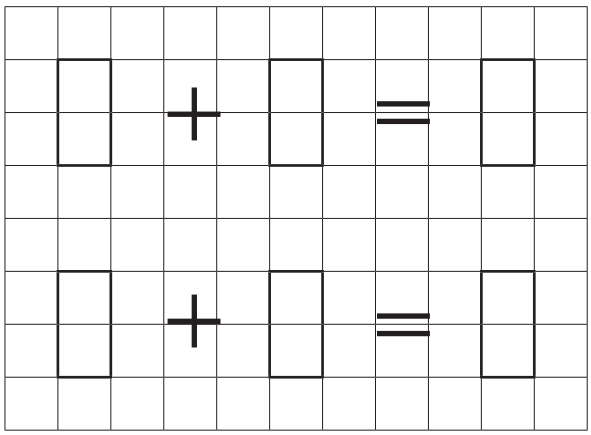

KIRJUTA IGA PILDI JÄRGI KAKS LIITMIS+ÜLESANNET.

KIRJUTA ÜLESANNE VIHIKUSSE. **ARVUTA.**

4 + 1	3 + 2
3 + 1	2 + 2
2 + 1	1 + 2
1 + 1	2 + 3

AITA IGAL TIBUL LEIDA TEMA PESA. **ÜHENDA** JOONEGA.

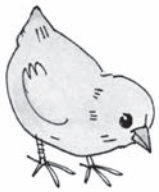

2 + 1

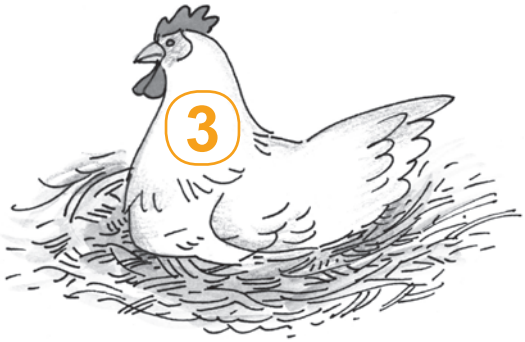

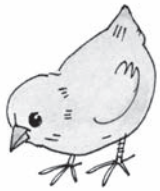

4 + 1

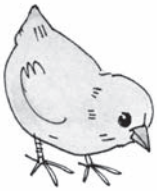

3 + 2

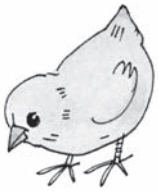

1 + 2

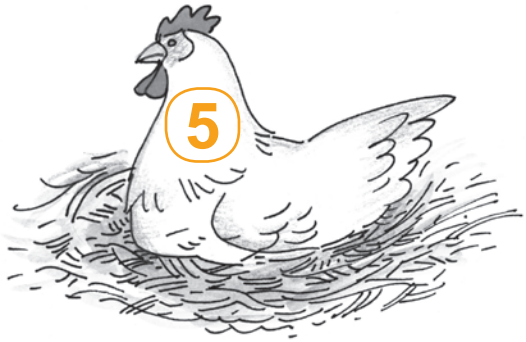

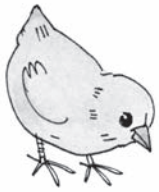

3 + 1

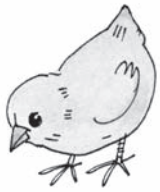

1 + 3

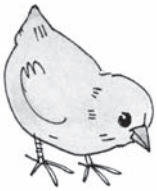

1 + 4

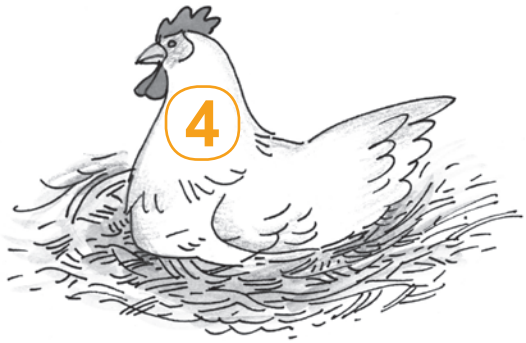

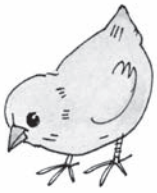

2 + 3

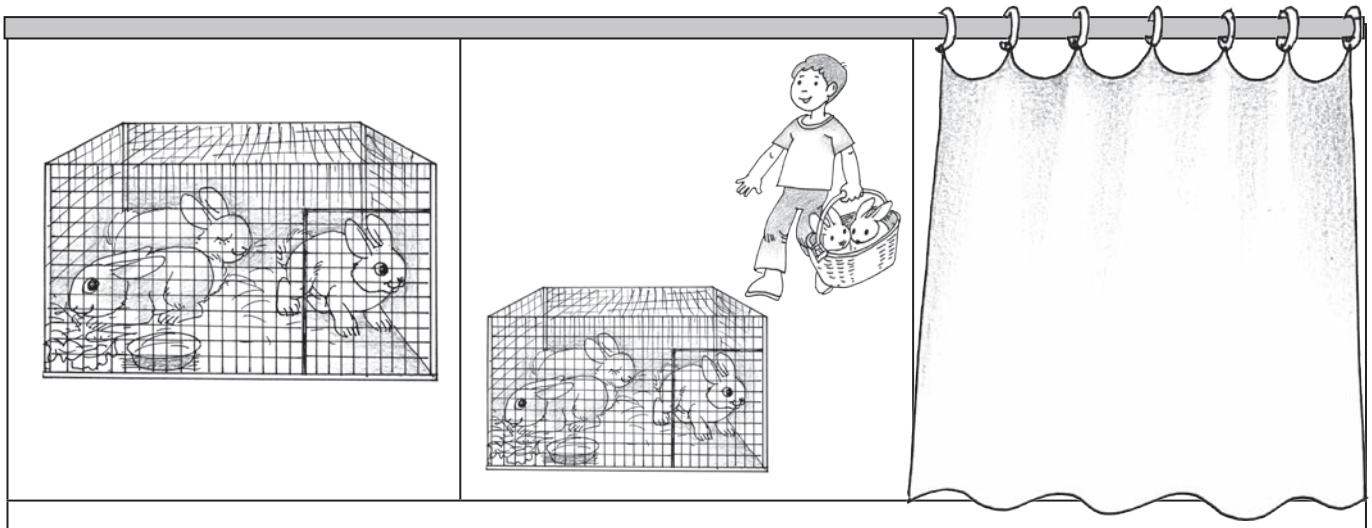

OLI _____ . _____ TOOB JUURDE _____ . MITU _____ ?

☐ KÜÜLIKUT ☐☐ KÜÜLIK = ☐ KÜÜLIKUT

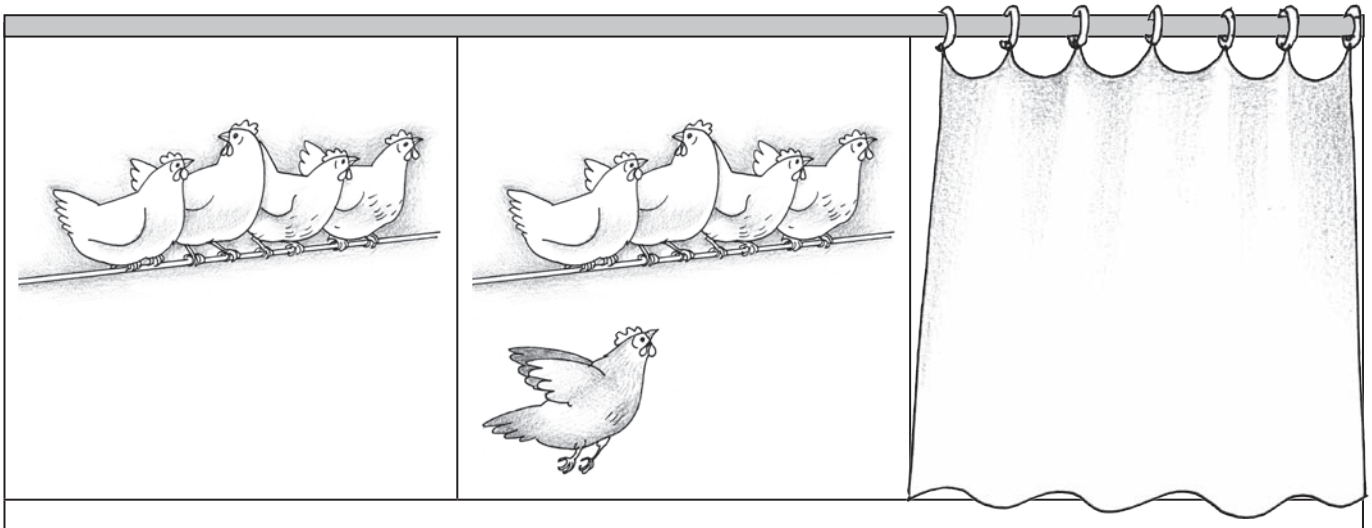

OLI _____ . _____ LENDAB JUURDE. MITU _____ .

☐ KANA ☐☐ KANA = ☐ KANA

KOOSTA PILTIDE JÄRGI TEKST+ÜLESANNE.

VALI SOBIV TEHTE+MÄRK. **KIRJUTA** ÜLESANDE LAHENDUS. **LOE.**

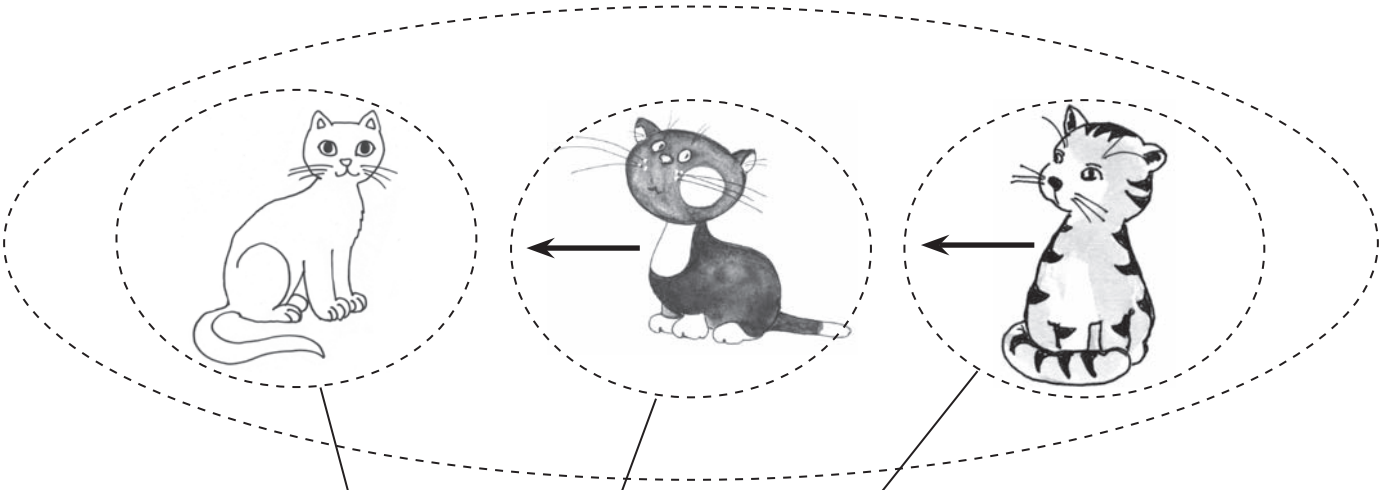

PIIRA JOONEGA SAMA VÄRVI LOOMAD. **ÜHENDA** JOONEGA KASSIDE HULK. **LOE.**

1 + 1 + 1 = 3

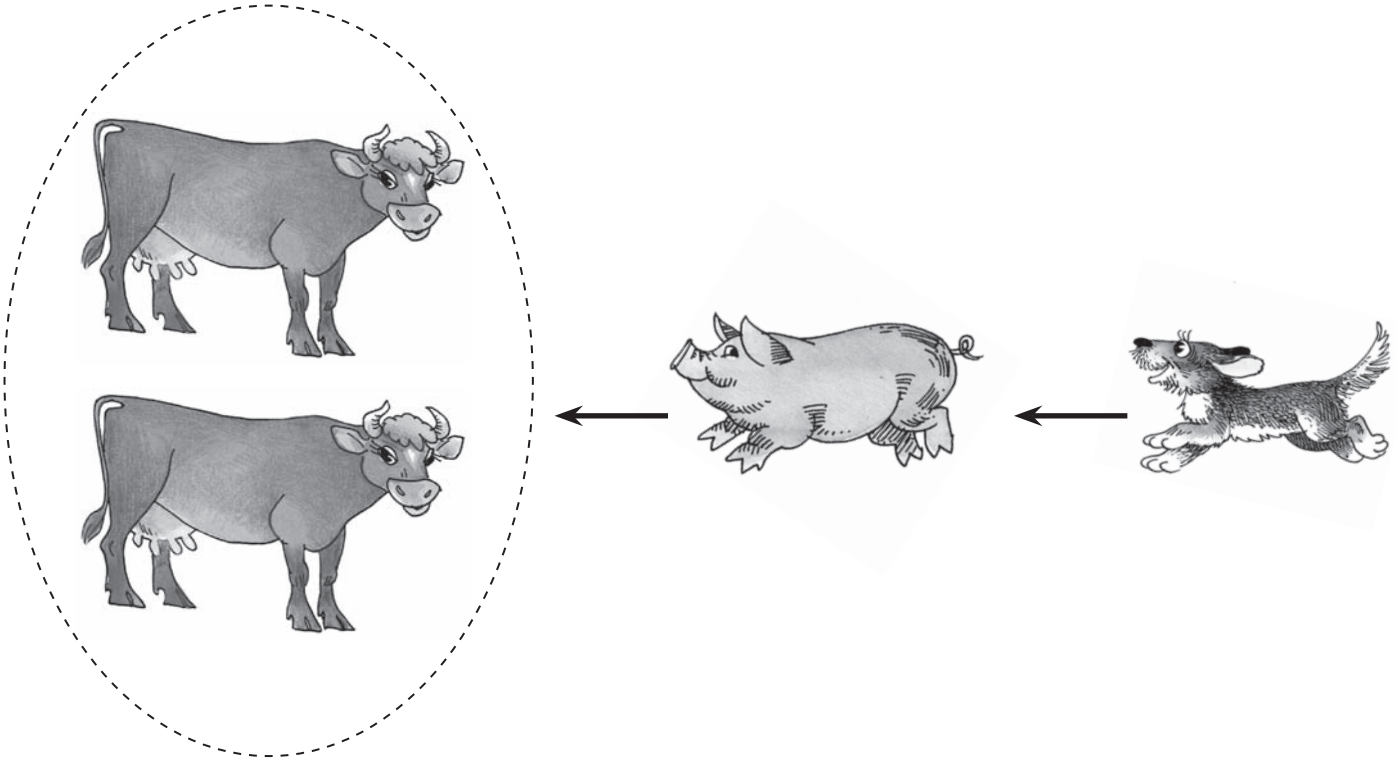

PIIRA JOONEGA SARNASED LOOMAD. **ÜHENDA** JOONEGA KODU+LOOMADE HULK. **KIRJUTA** PUUDUVAD NUMBRID. **LOE.**

2 + 1 + 1 = ☐

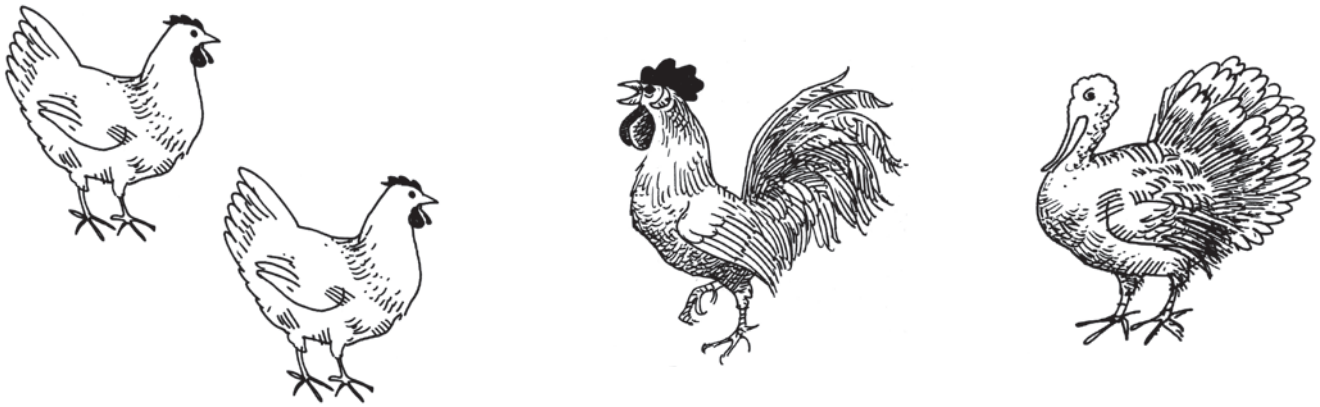

PIIRA JOONEGA SARNASED LINNUD. **ÜHENDA** JOONEGA KODU+LINDUDE HULK. **KIRJUTA** PUUDUVAD NUMBRID. **LOE.**

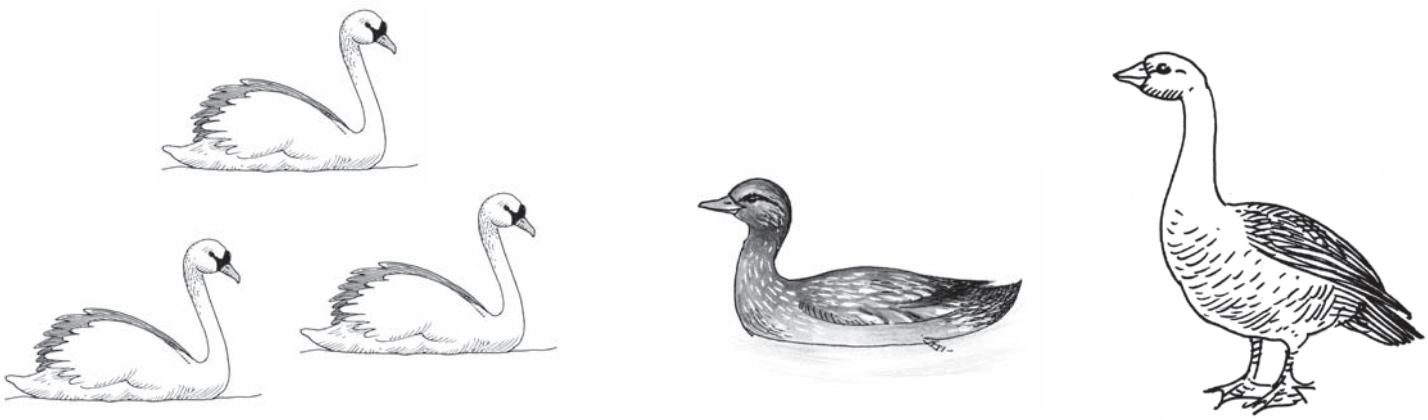

	2		+		1		+		1		=		□	

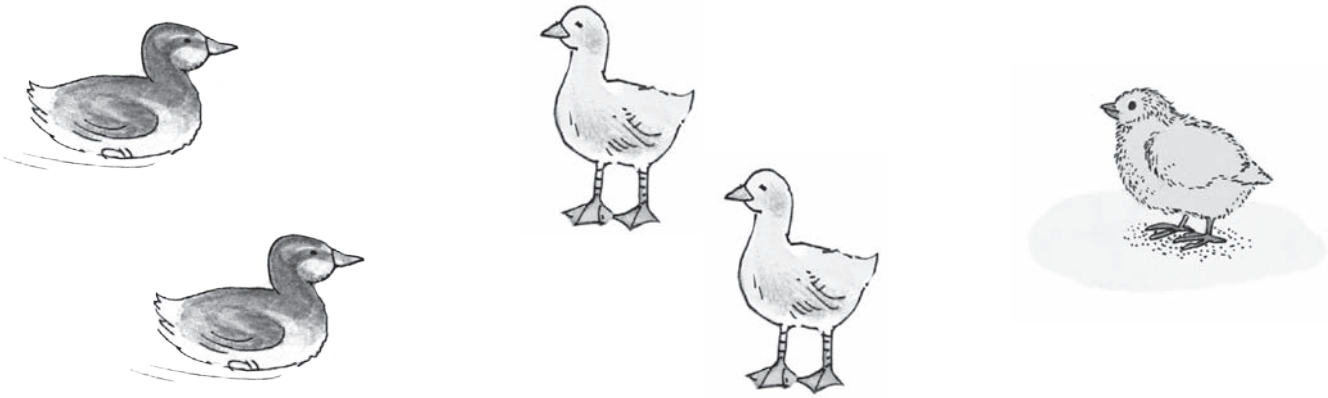

	□		+		□		+		□		=		□	

	□		+		□		+		□		=		□	

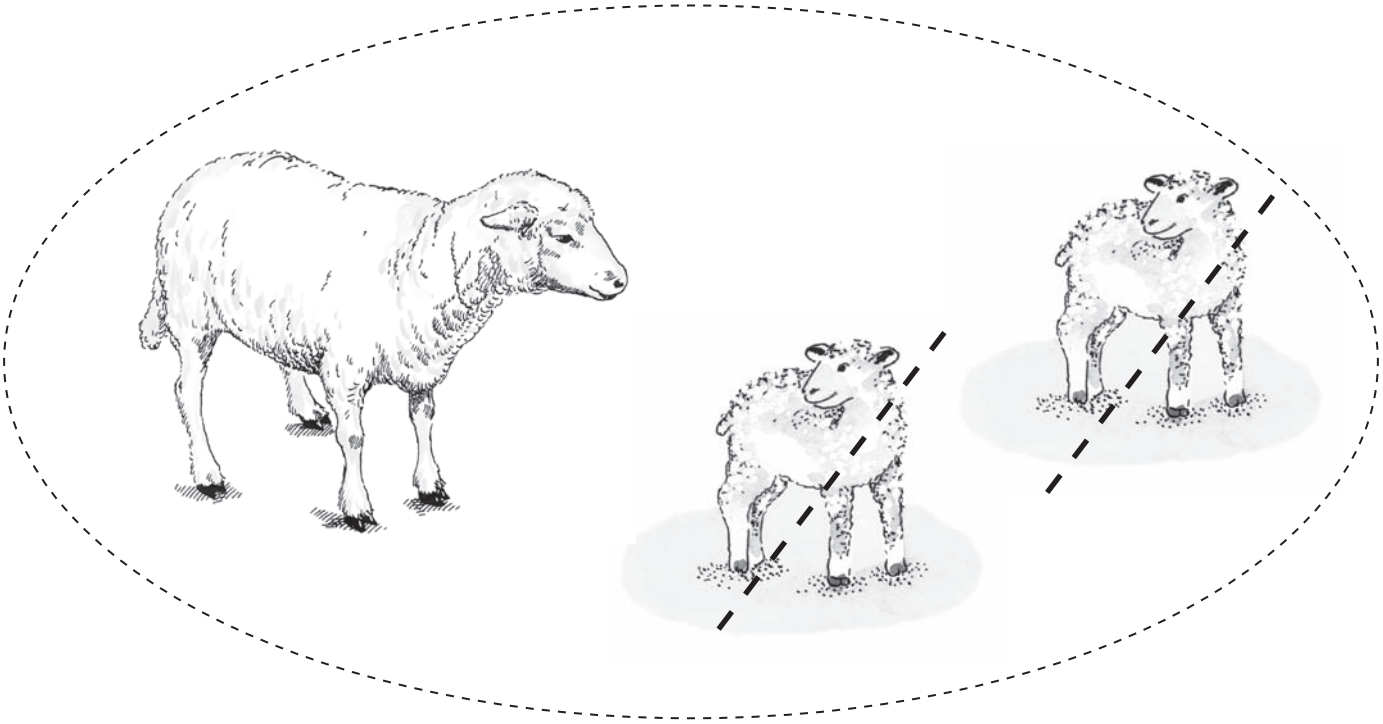

PIIRA LAMMASTE HULK JOONEGA. **ERALDA** JOONEGA VÄIKESED LAMBAD.

PIIRA JÄNESTE HULK JOONEGA. **ERALDA** JOONEGA HALL JÄNES. **VÄRVI** ÜLE+JÄÄNUD JÄNESED.

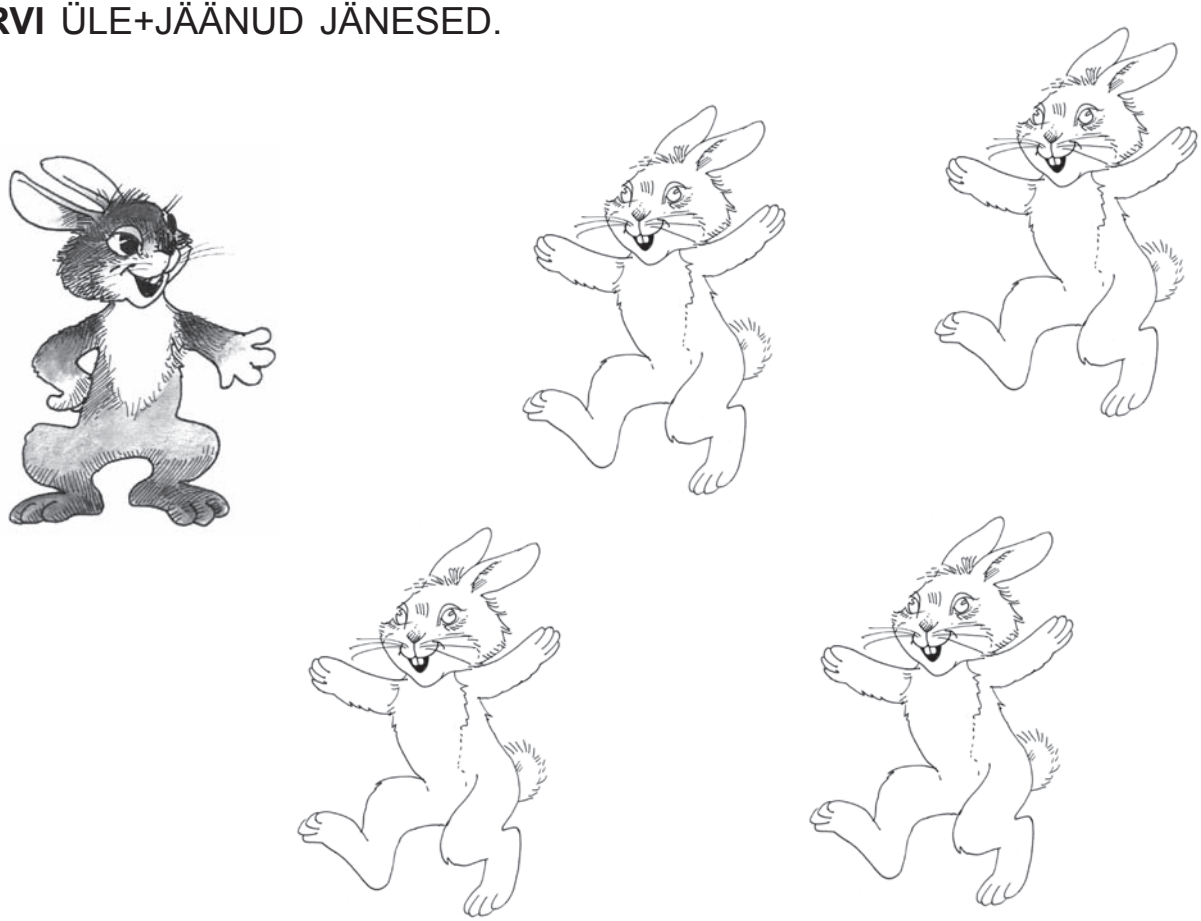

PIIRA HOBUSTE HULK JOONEGA. **ERALDA** JOONEGA HOBUNE, KES LÄHEB ÄRA.

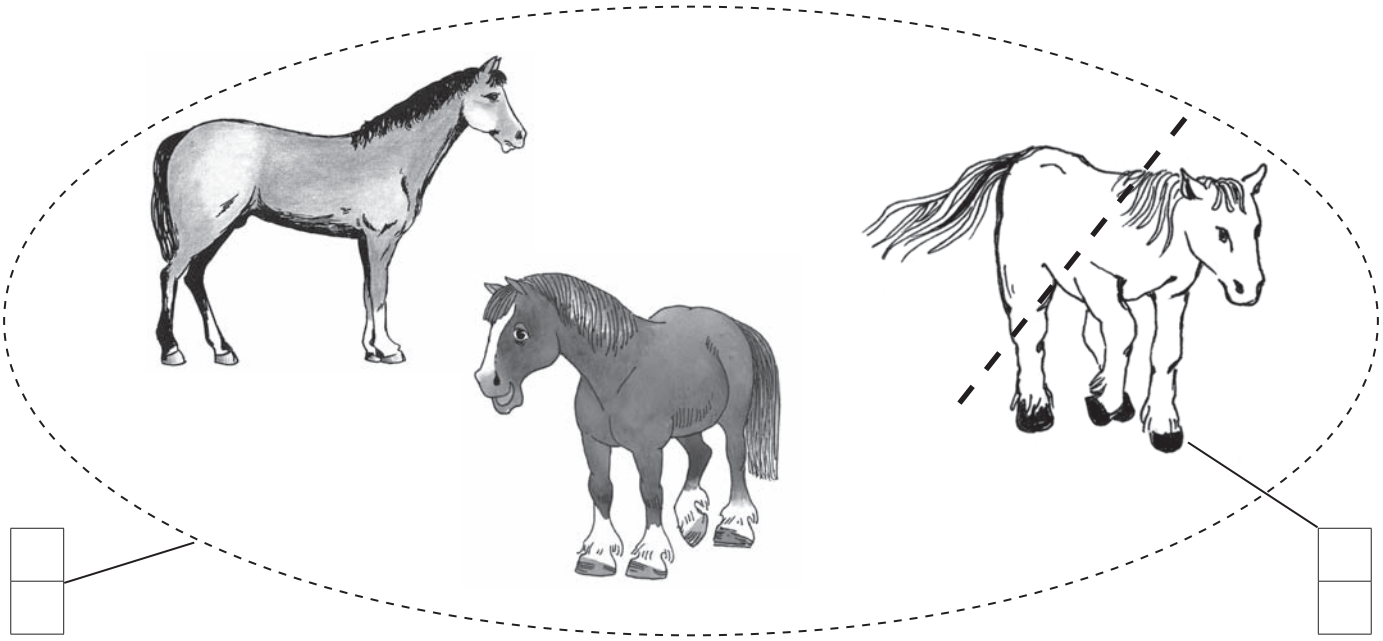

RÄÄGI. OLI ..... HOBUST.
LÄHEB ÄRA ..... HOBUNE.
JÄÄB ..... HOBUST.

ÜKS
KAKS
KOLM

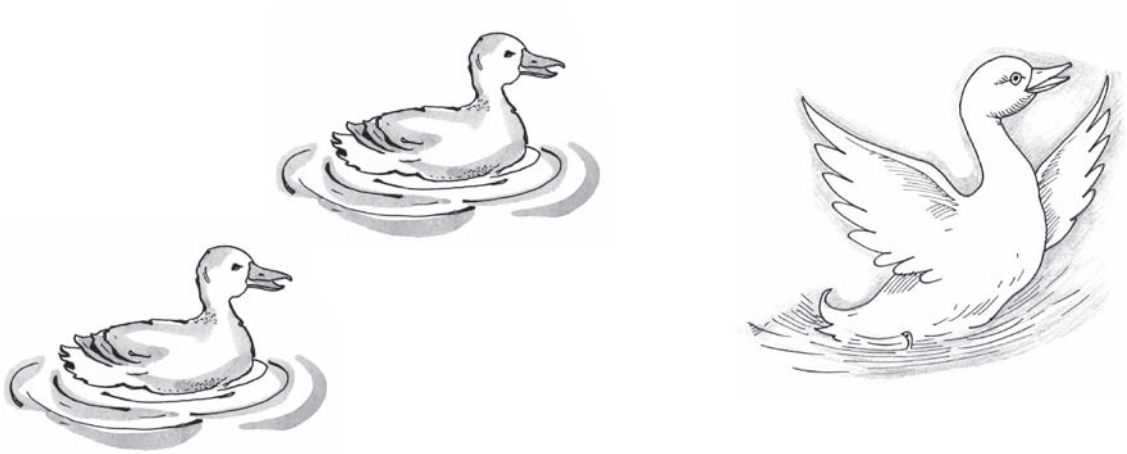

PIIRA PARTIDE HULK JOONEGA. **ERALDA** JOONEGA PART, KES LENDAB ÄRA.

RÄÄGI.
OLI ..... PARTI.
LENDAS ÄRA ..... PARTI.
JÄÄB ..... PARTI.

ÜKS
KAKS
KOLM
NELI

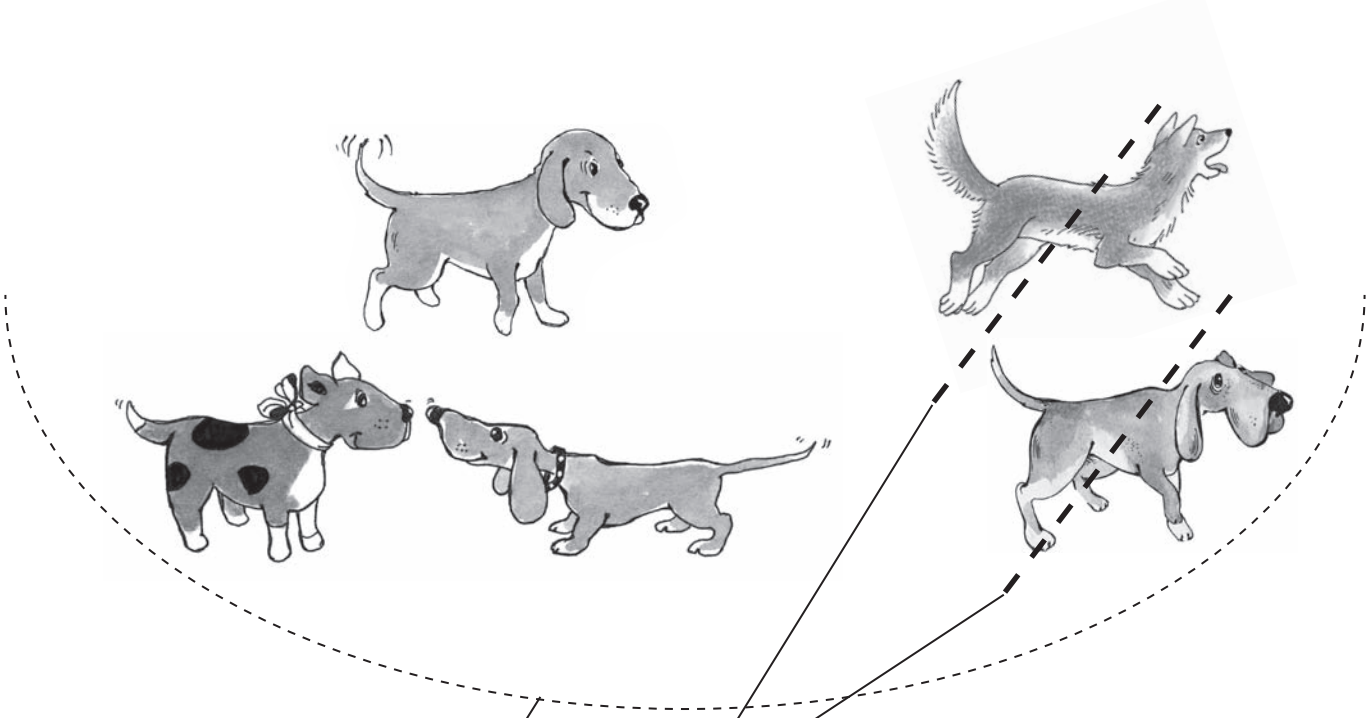

5 – 2 = 3

RÄÄGI. OLI ____ KOERA.

LÄHEB ÄRA ____ KOERA.

JÄÄB JÄRELE ____ KOERA.

– ON **LAHUTAMIS+MÄRK**.

LOE LAHUTAMIS+ÜLESANNET NII:

5 – 2 = 3

VIIS **MIINUS** KAKS **ON** KOLM.

JÄTKA RIDA.

ERALDA HULGAST VAJALIK ARV ESEMEID.

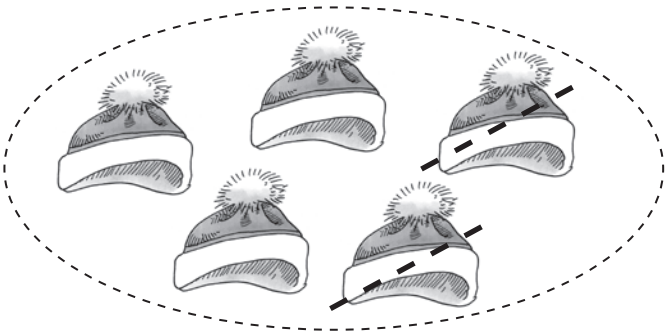

– 2

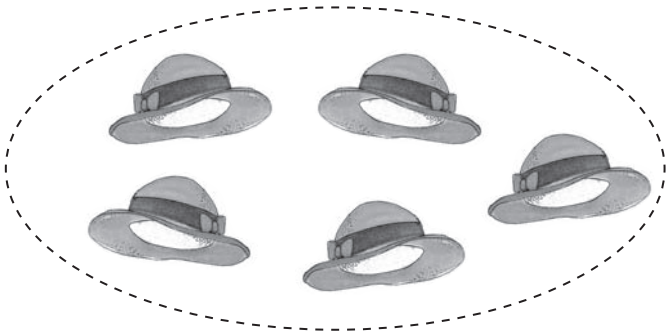

– 4

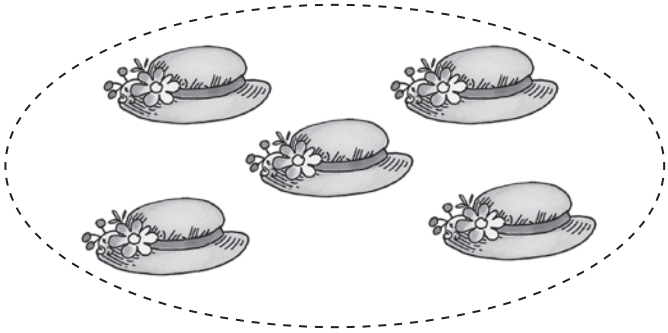

– 3

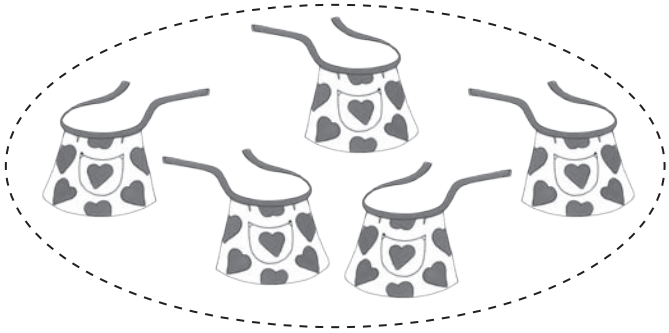

– 2

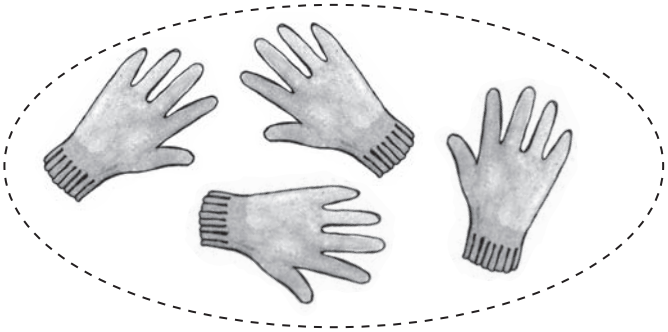

– 2

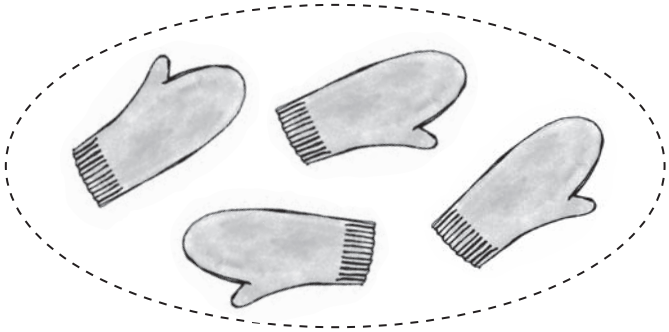

– 4

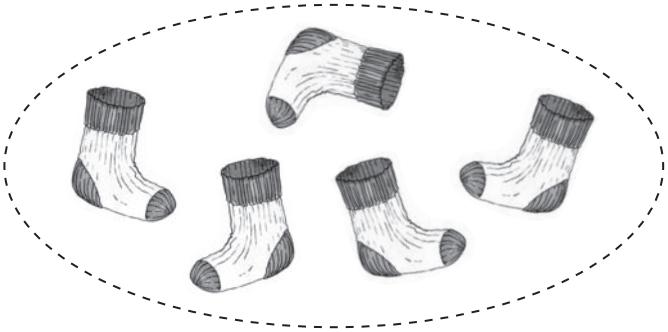

– 5

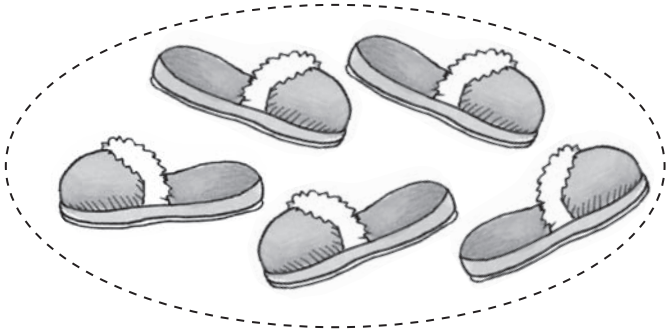

– 3

KIRJUTA PILDI JÄRGI LAHUTAMIS+ÜLESANDESSE PUUDUV NUMBER.

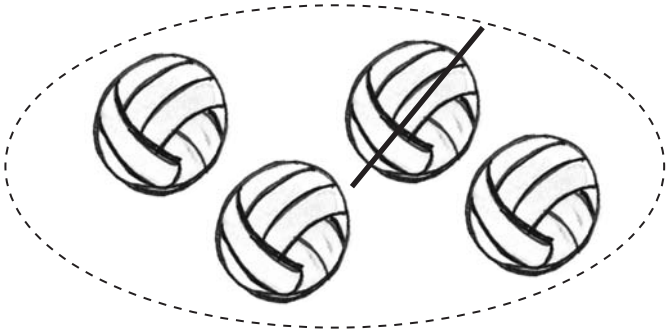

LOE LAHUTAMIS+ÜLESANDED.

4 – 1

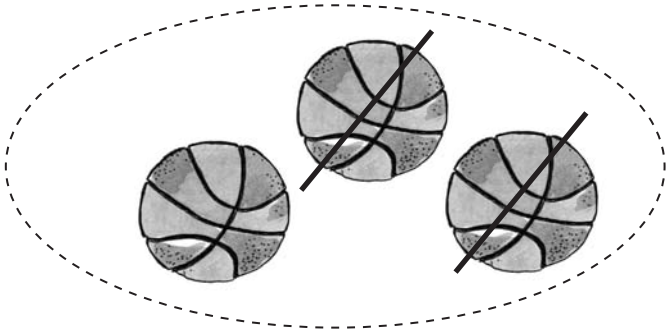

3 – □

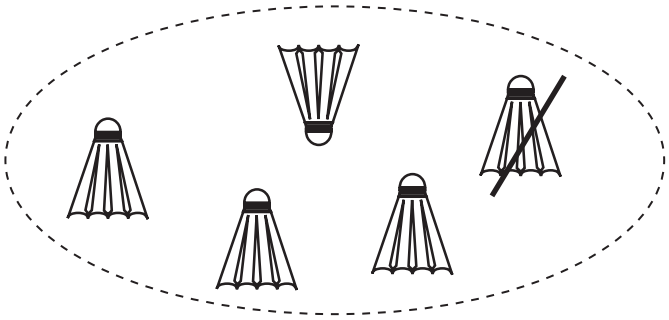

5 – □

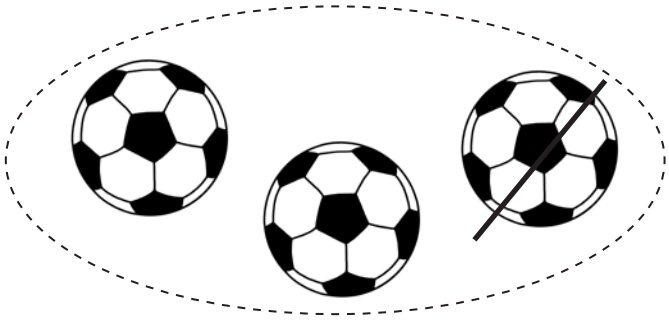

3 – □

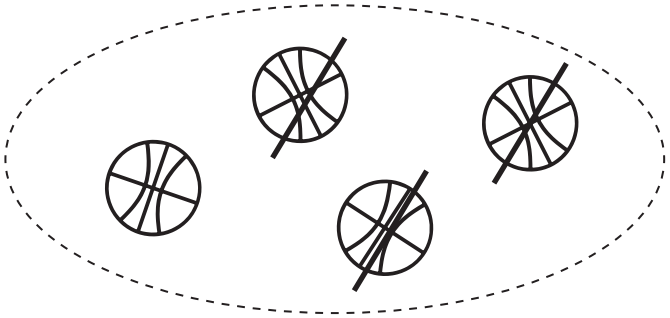

4 – □

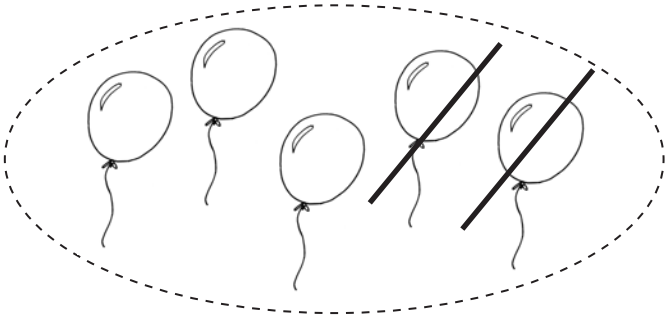

5 – □

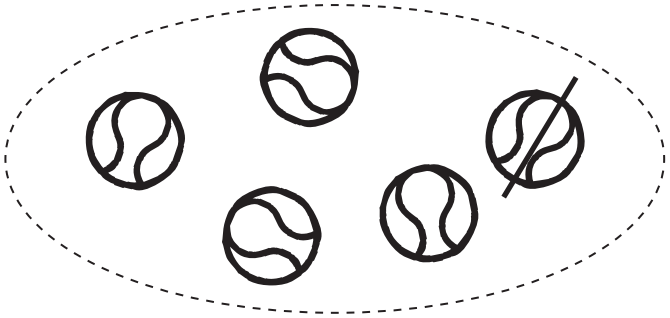

5 – □

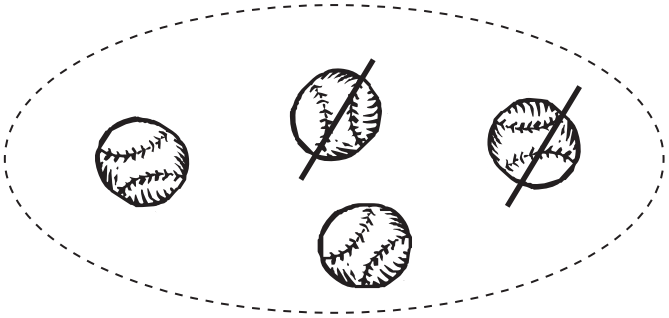

4 – □

JOONISTA LAHUTAMIS+ÜLESANDE JÄRGI VAJALIK ARV KUJUNDEID.
ARVUTA. LOE LAHUTAMIS+ÜLESANDED.

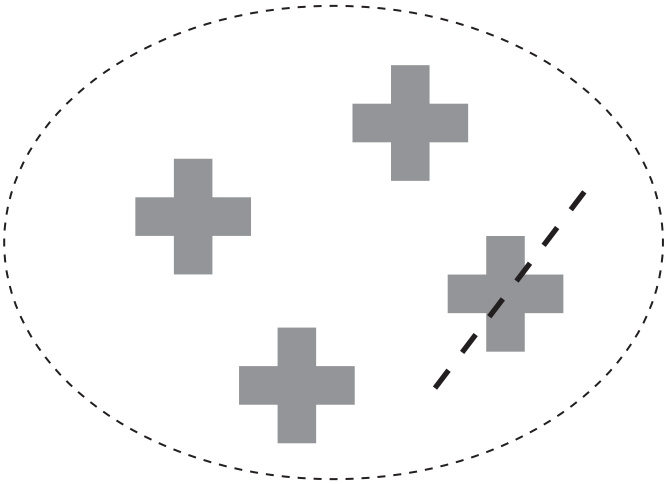

4 − 1 = □

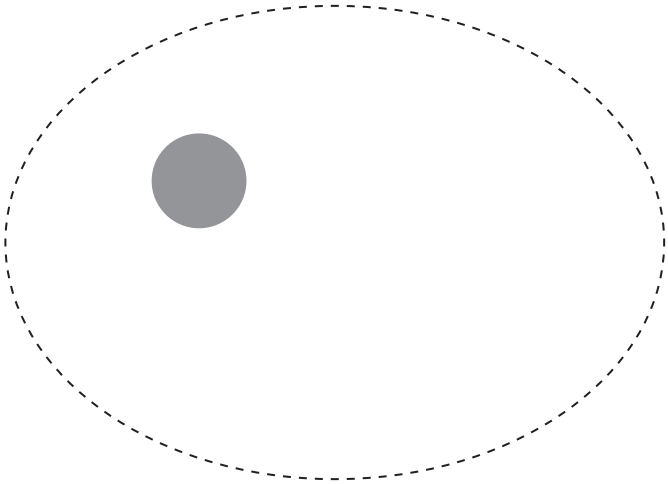

5 − 2 = □

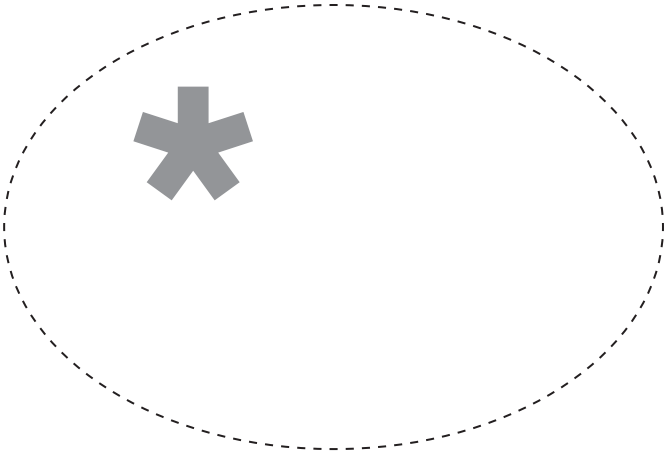

3 − 2 = □

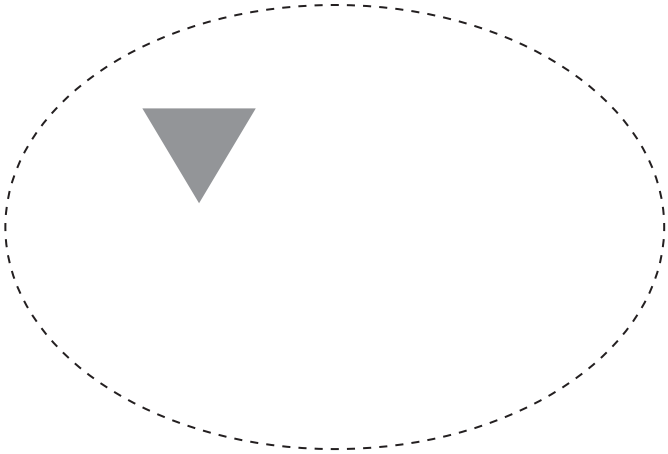

4 − 3 = □

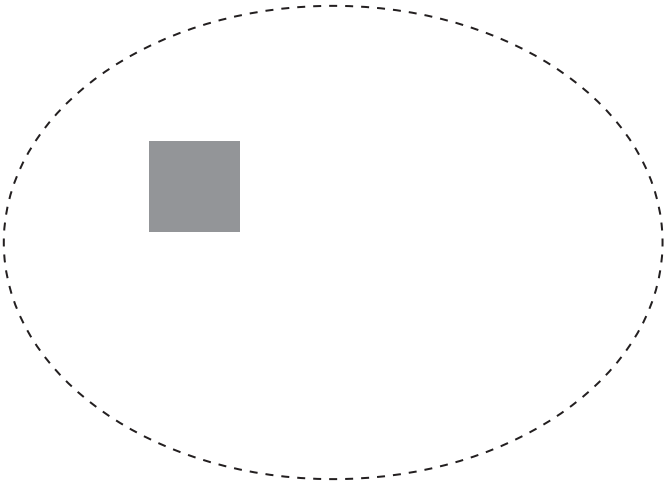

5 − 4 = □

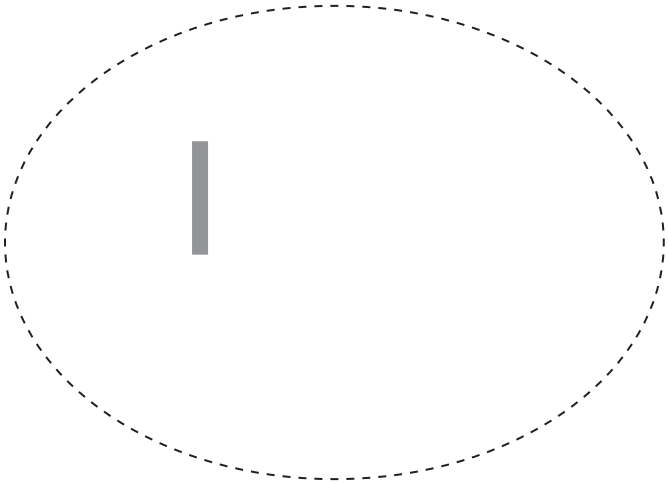

4 − 2 = □

JOONISTA VAJALIK ARV KRIIPSE. **LAHENDA** ÜLESANNE.
KIRJUTA ÜLESANDE VASTUS.

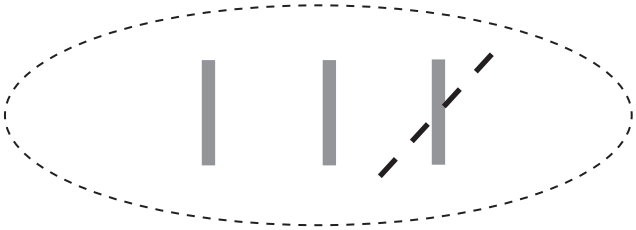

3 – 1 = 2

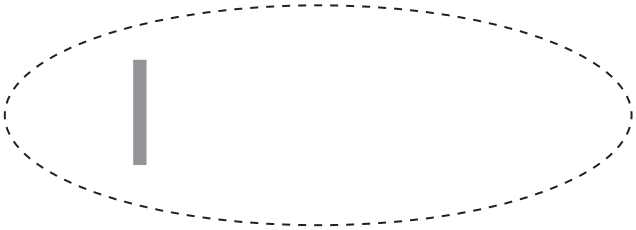

4 – 1 = □

5 – 2 = □

5 – 4 = □

KIRJUTA PILDI JÄRGI LAHUTAMIS+ÜLESANNE. **ARVUTA.**

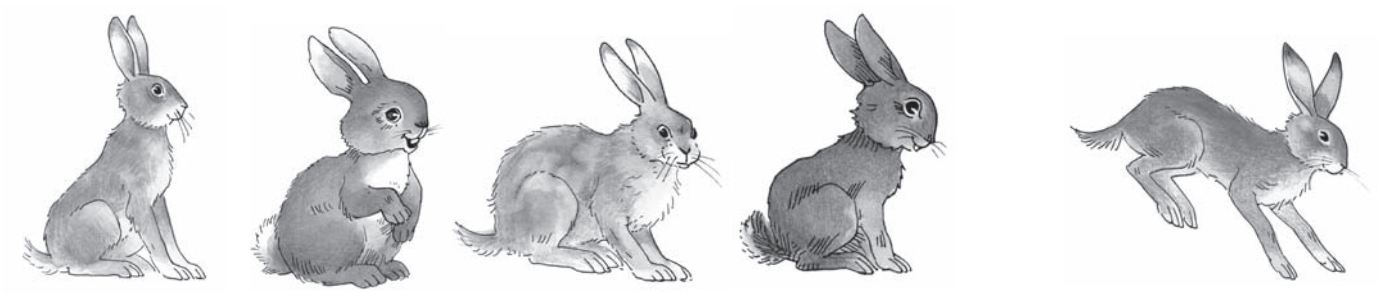

□ □ □ = □

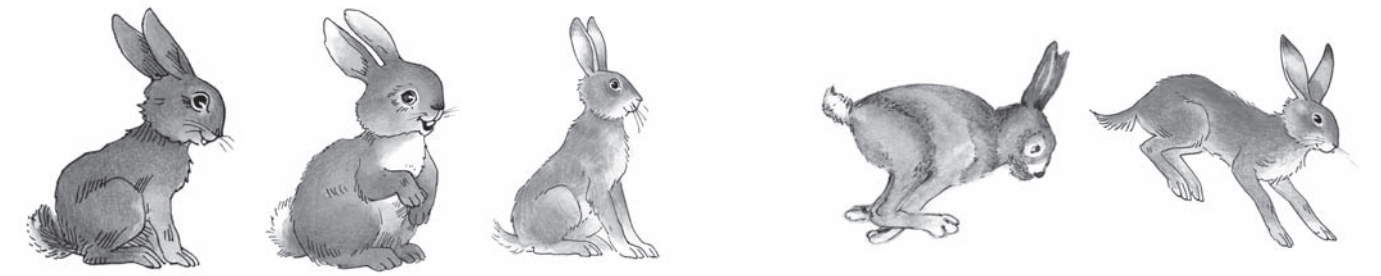

□ □ □ = □

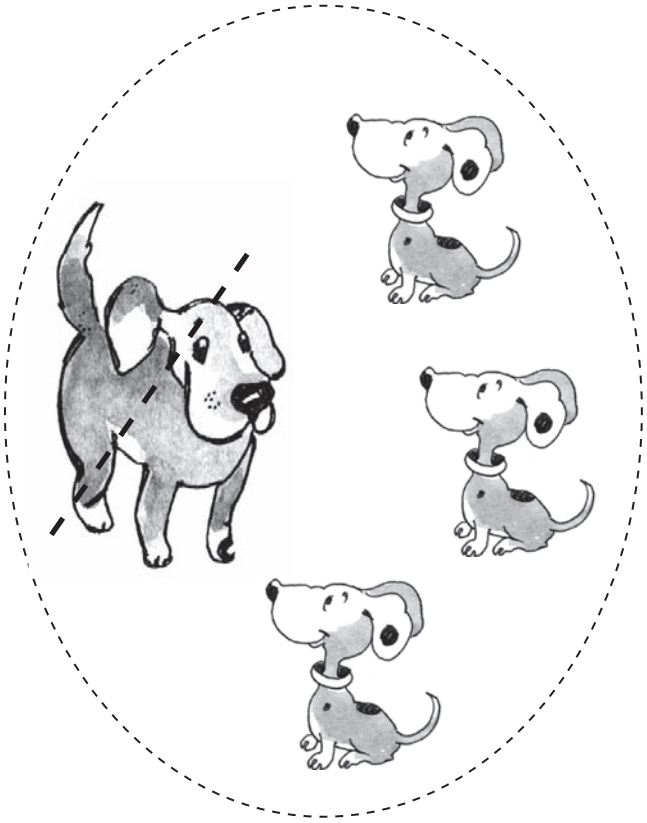

KIRJUTA PILDI JÄRGI LAHUTAMIS+ÜLESANNE. **ARVUTA.**

4 – 1 = □

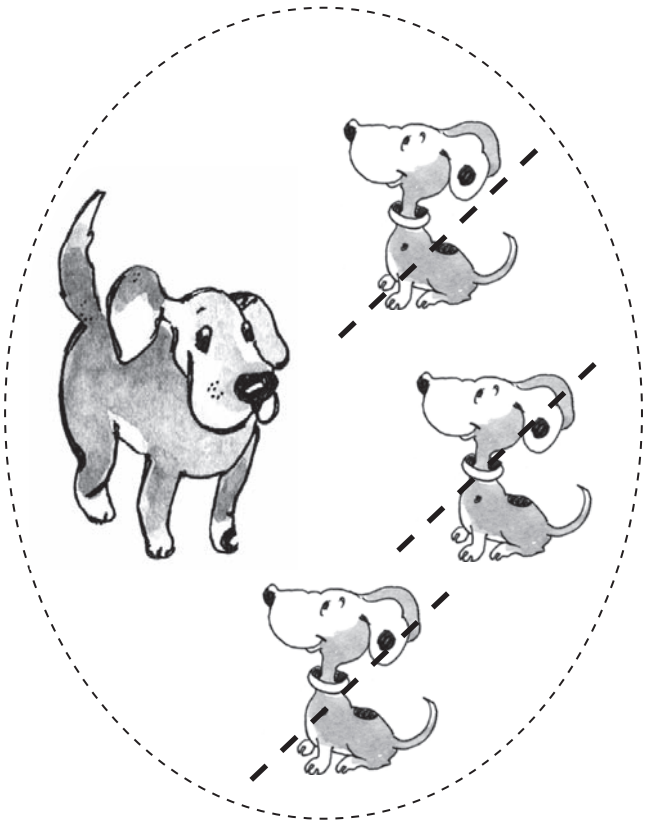

□ – □ = □

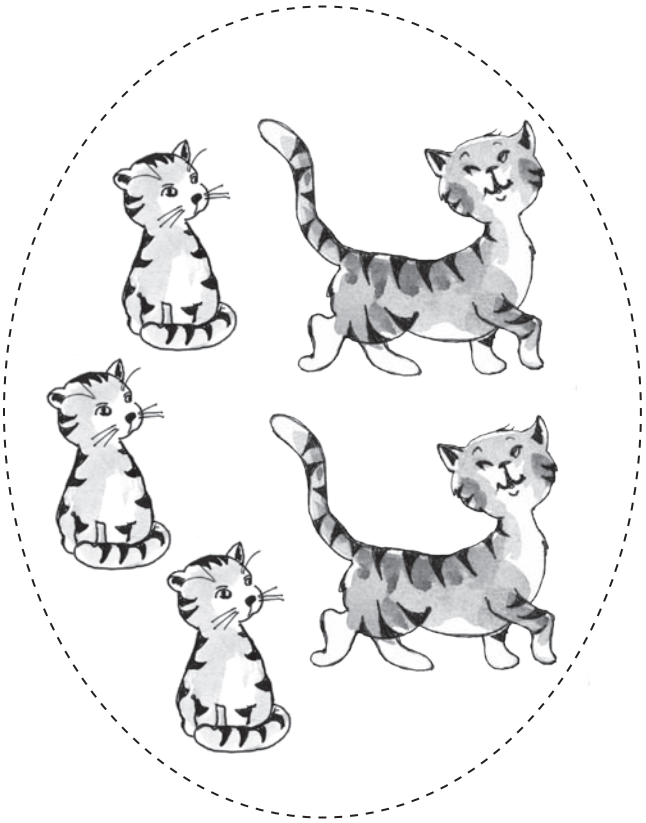

□ – 2 = □

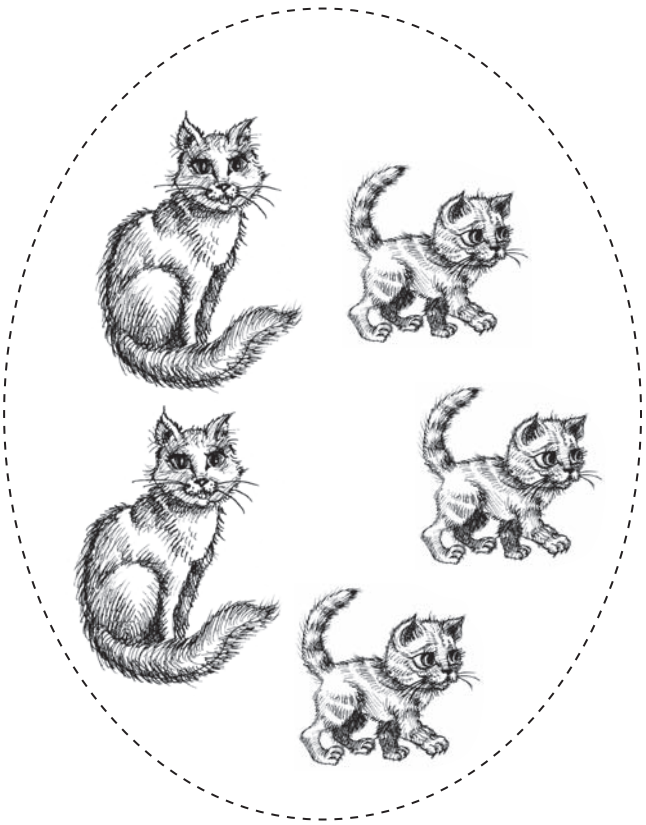

□ – 3 = □

ARVUTA. ÜHENDA JOONEGA SARNASED ÜLESANDED.

LOE ÜLESANDED, MIS SA ÜHENDASID.

5 – 1 =

5 – 2 =

5 – 3 =

4 – 3 =

4 – 1 =

5 – 4 =

KIRJUTA LAHUTAMIS+ÜLESANDE JÄRGI VEEL ÜKS LAHUTAMIS+ÜLESANNE.

3 – 1 = 2

3 – 2 = 1

5 – 1 = □

□ – □ = □

5 – 2 = □

□ – □ = □

4 – 1 = □

□ – □ = □

KIRJUTA ÜLESANNE VIHIKUSSE. **ARVUTA.**

2 – 1	3 – 2
3 – 1	4 – 2
4 – 1	5 – 2
5 – 1	4 – 3

ARVUTA JA VÄRVI.

1 = SININE
2 = HELE+PRUUN
3 = PUNANE
4 = MUST

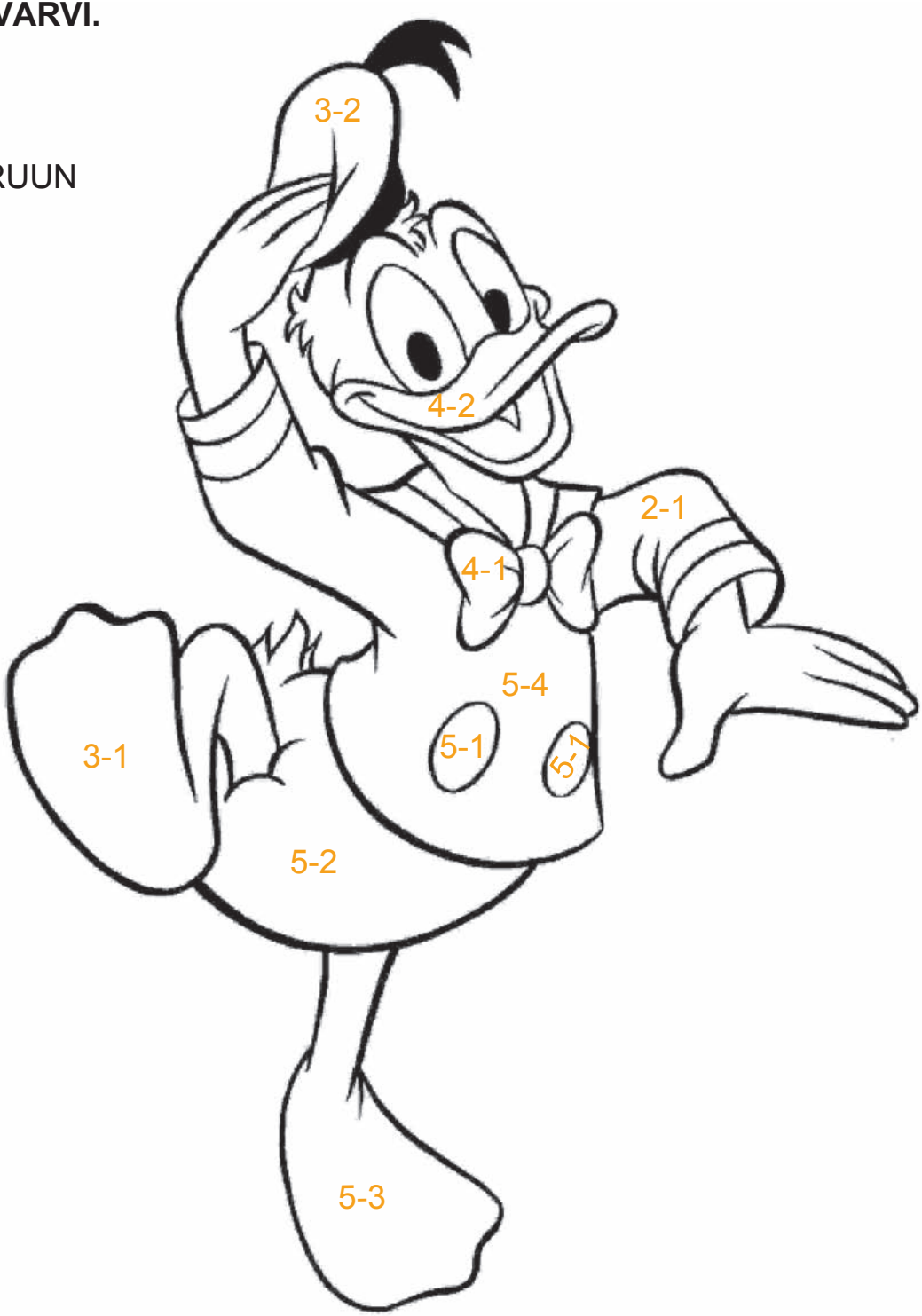

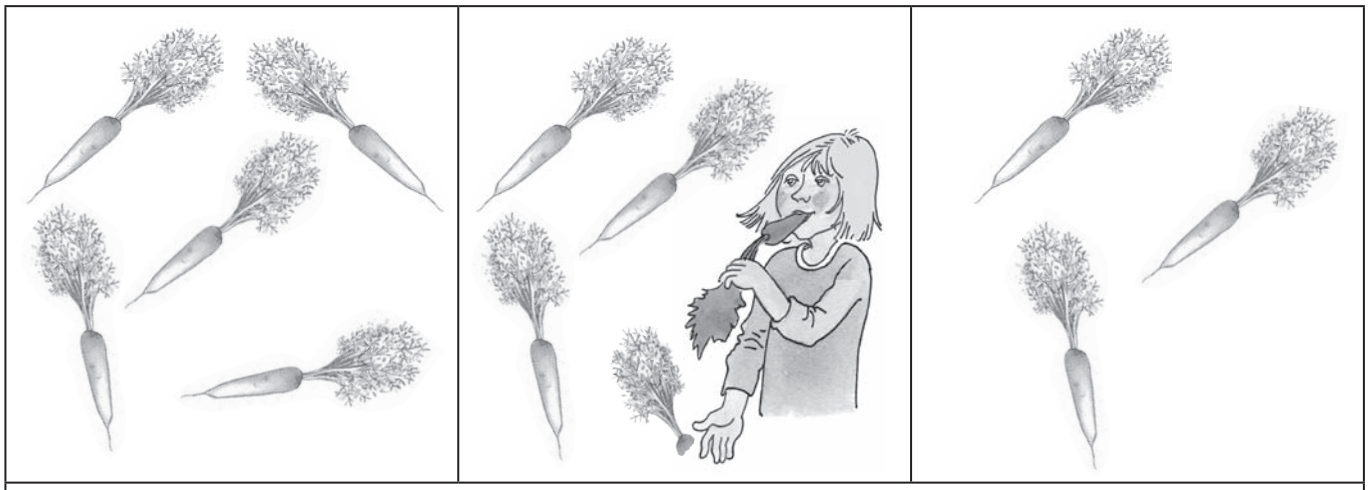

MITU PORGANDIT OLI? MITU _____? MITU _____?

OLI _____ . _____ SÖÖB ÄRA. NÜÜD ON _____ .

☐ PORGANDIT — ☐ PORGANDIT = ☐ PORGANDIT

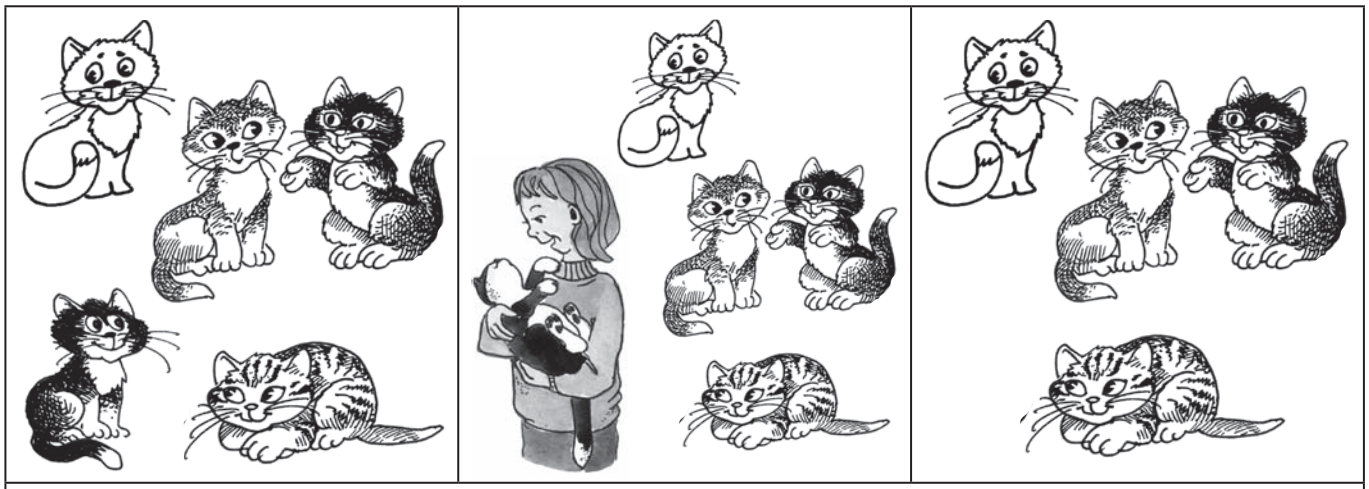

MITU _____? MITU _____? MITU _____?

OLI _____ . _____ VIIB ÄRA _____ . NÜÜD ON _____

☐ KASSI — ☐ KASS = ☐ KASSI

MÕTLE IGA PILDI KOHTA KÜSIMUS. **KOOSTA** PILDI JÄRGI ÜLESANNE. **KIRJUTA** PUUDUVAD NUMBRID. **LOE** ÜLESANDE LAHENDUS .

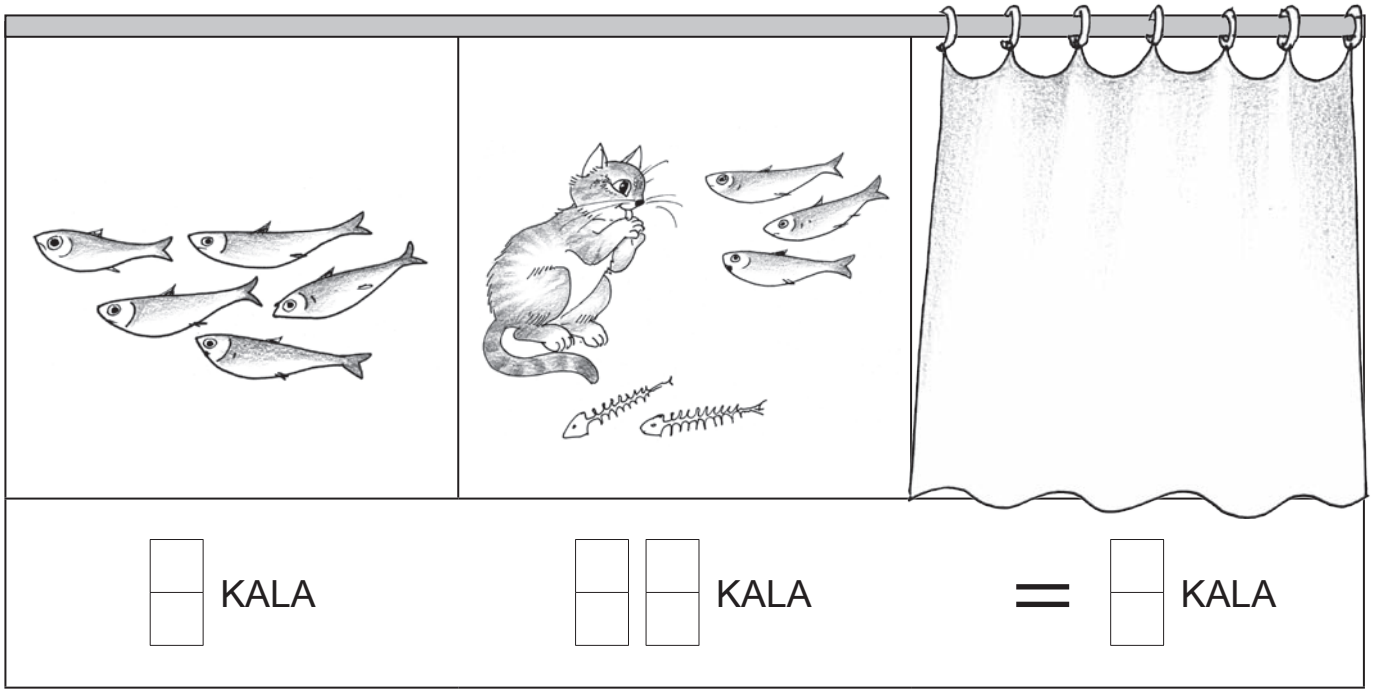

OLI _____ . _____ SÖÖB ÄRA. MITU _____ ?

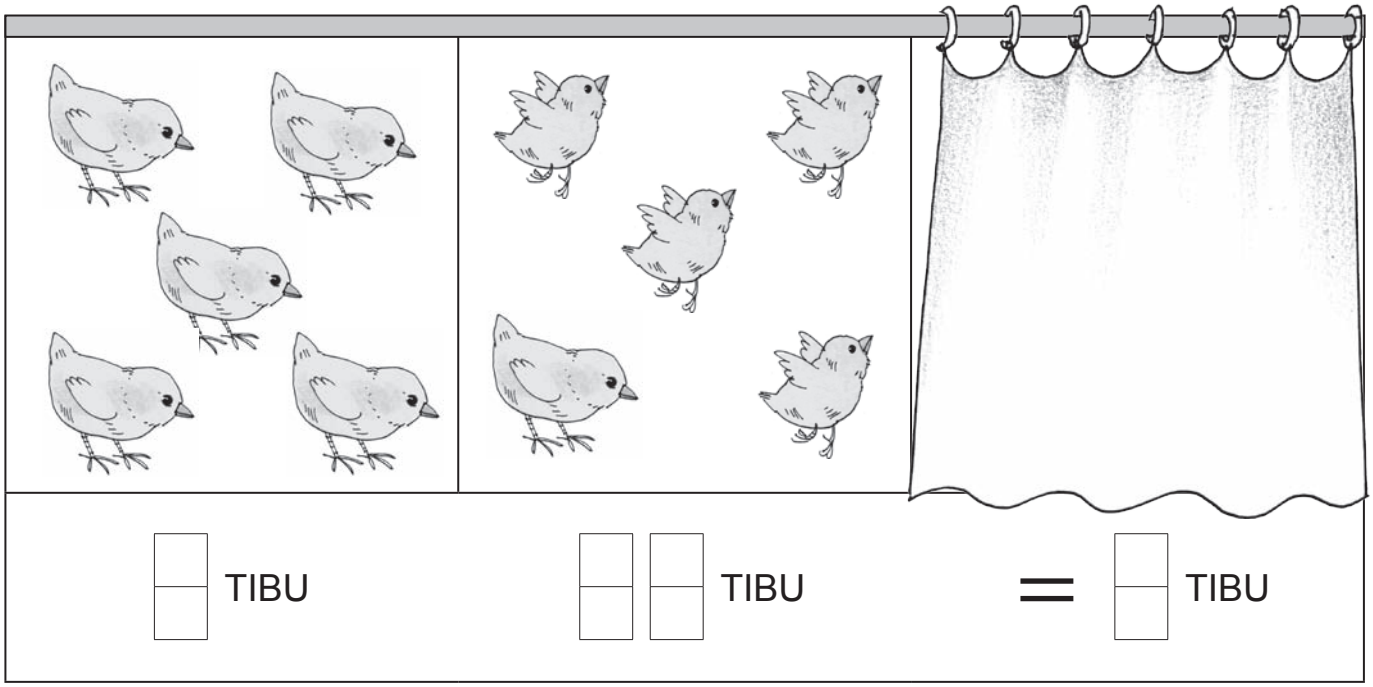

OLI _____ . _____ LÄHEB ÄRA. MITU _____ ?

MÕTLE PEIDETUD PILDI KOHTA KÜSIMUS. **VALI** SOBIV TEHTE+MÄRK.
KOOSTA PILTIDE JÄRGI TEKST+ÜLESANNE.
KIRJUTA PUUDUVAD NUMBRID. **LOE** ÜLESANDE LAHENDUS.

PIIRA PILDI JUURDE SOBIV ÜLESANNE JOONEGA.

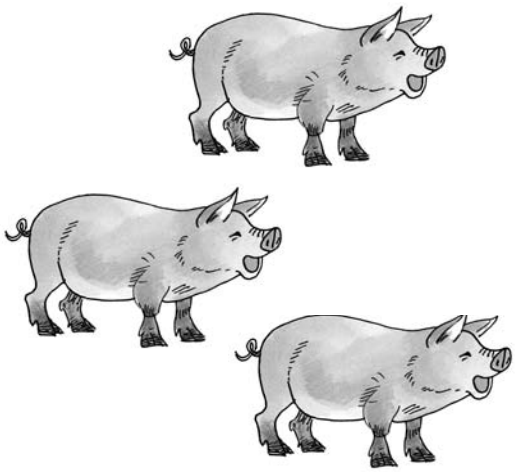

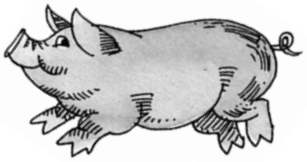

3 + 2

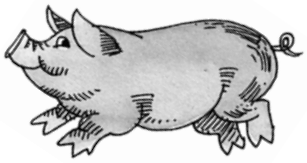

5 − 2

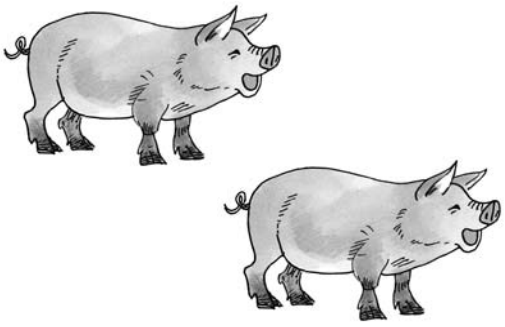

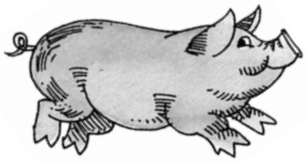

2 + 1

3 − 1

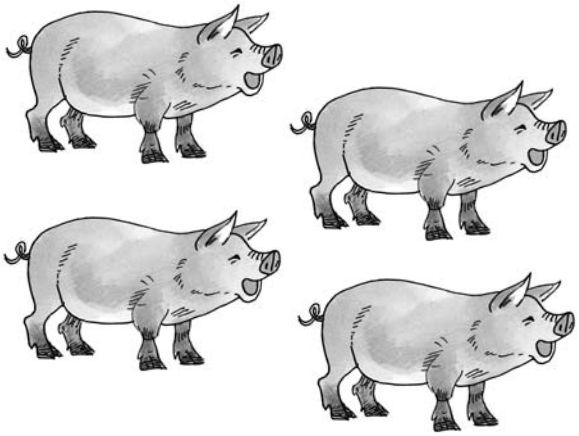

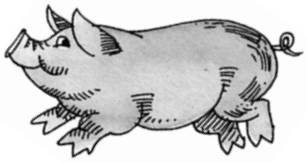

4 + 1

5 − 1

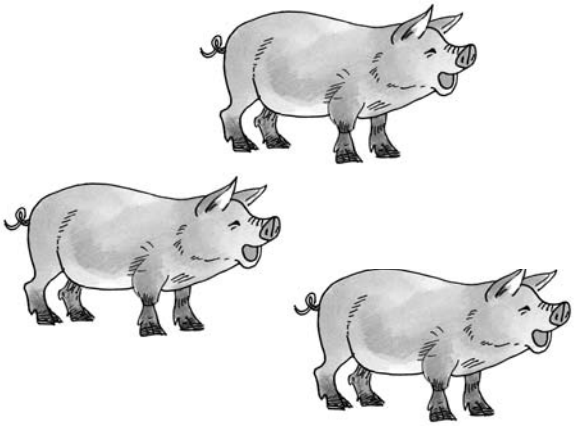

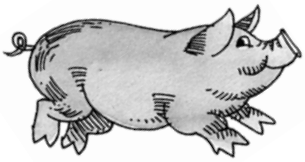

3 + 1

4 − 1

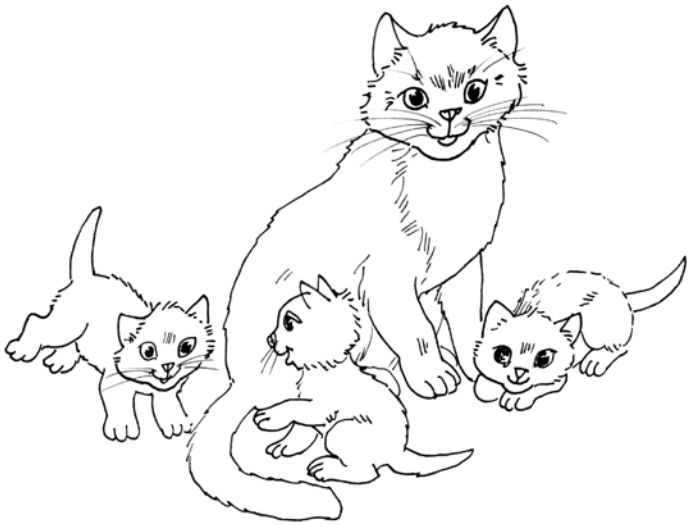

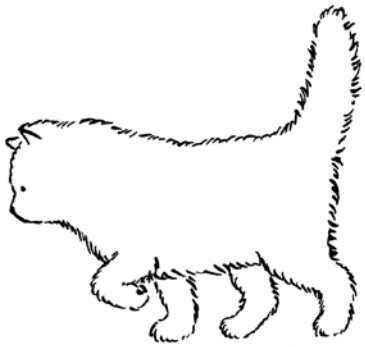

KOOSTA ÜLESANNE. **ARVUTA.**

KIRJUTA PUUDUVAD NUMBRID JA TEHTE+MÄRK.

□ □ □ = □

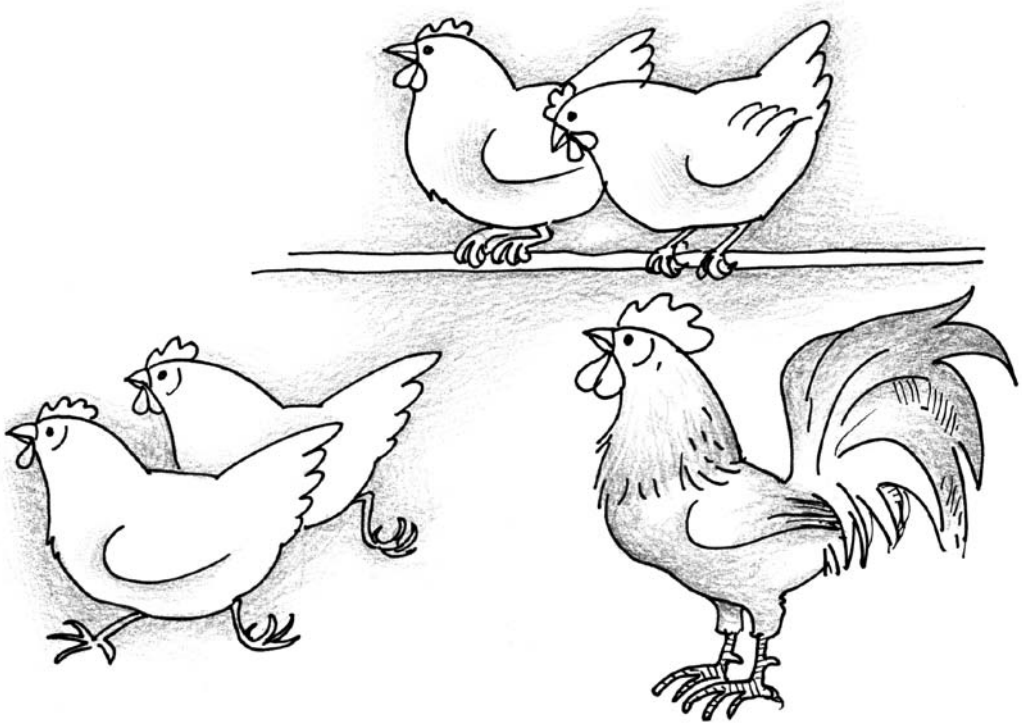

VÄRVI KASS, KES TULEB JUURDE.

□ □ □ = □

VÄRVI LINNUD, KES JÄÄVAD.

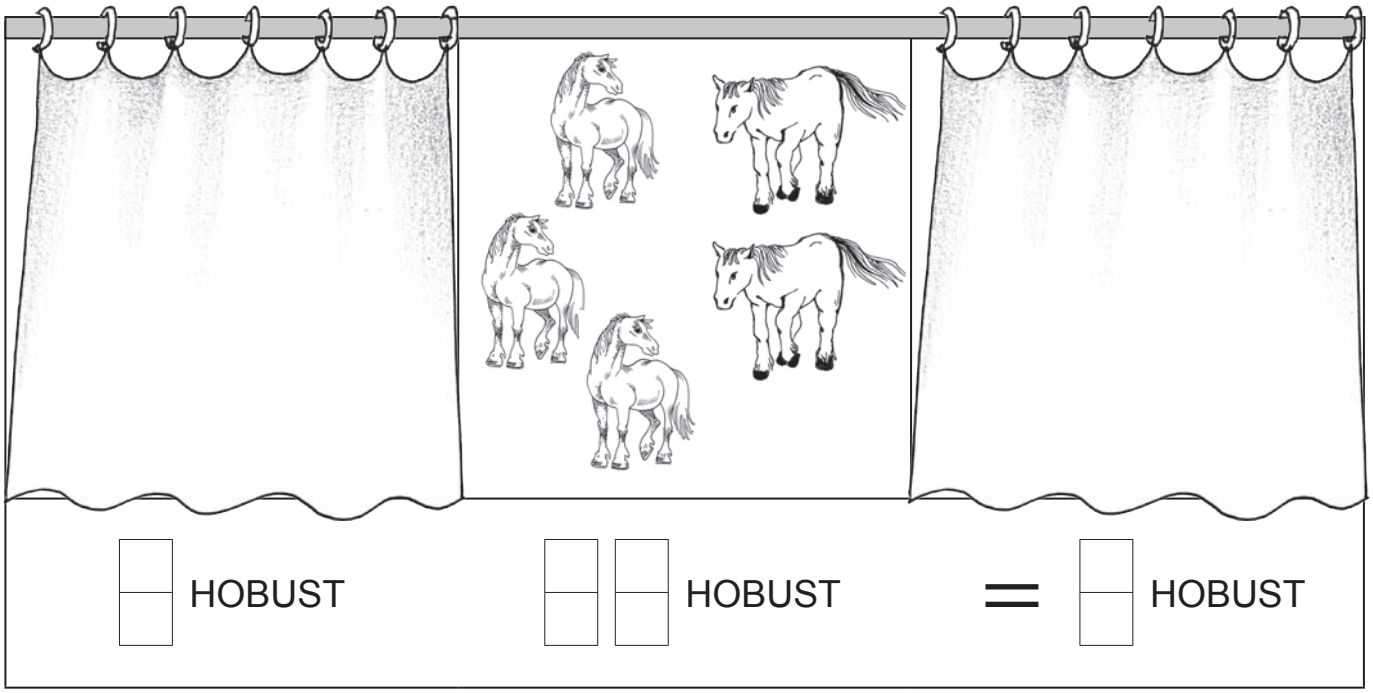

OLI _____ . _____ TULEB JUURDE. MITU _____ ?

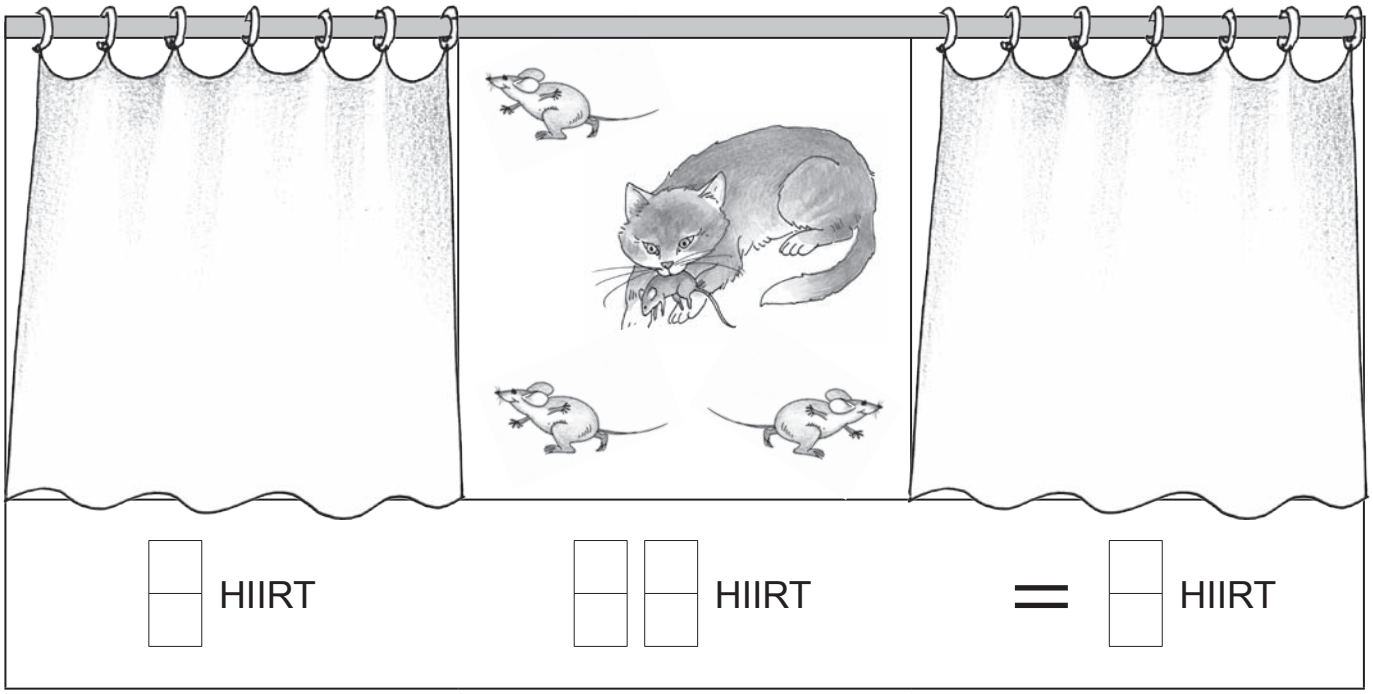

OLI _____ . _____ PÜÜAB KINNI _____ . MITU _____ ?

KOOSTA PILDI JÄRGI TEKST+ÜLESANNE. **KIRJUTA** ÜLESANDE LAHENDUS. **ÜTLE** ÜLESANDE ANDMED, KÜSIMUS JA VASTUS.

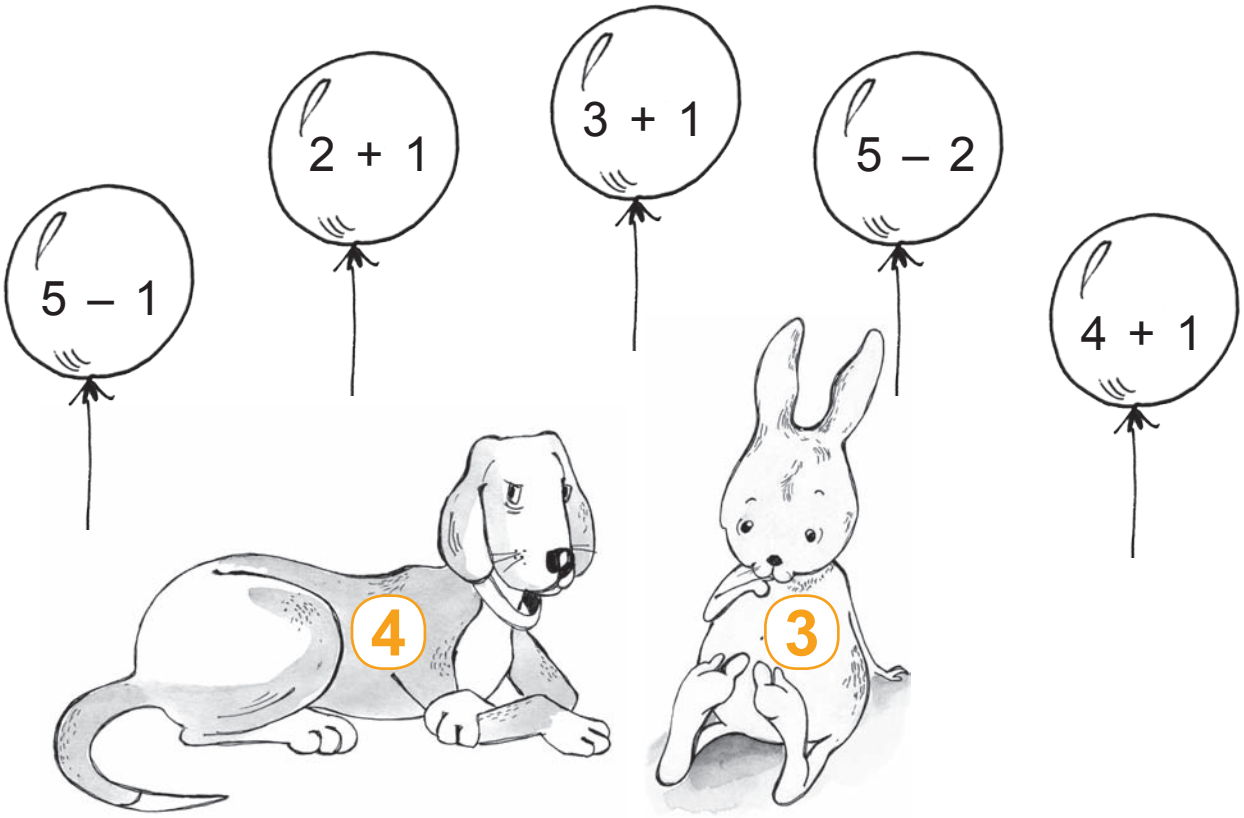

AITA LEIDA ÕIGE PALL. **ARVUTA. ÜHENDA** JOONEGA.

VÄRVI PALL, MIS JÄI ÜLE, ROHELISEKS.

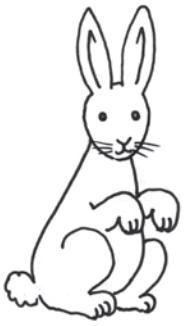

ARVUTA. LEIA ARVU 1 TEE. MIDA SÖÖB JÄNES JUTA?
LEIA ARVU 5 TEE. MIDA SÖÖB JÄNES JUSS?

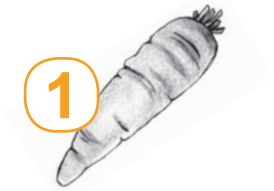

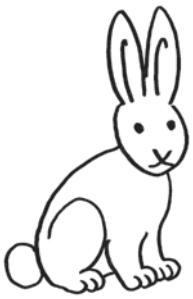

+ 1 + 1 + 1 + 1

1 ☐ ☐ ☐ ☐

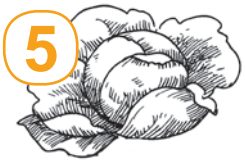

– 1 – 1 – 1 – 1

5 ☐ ☐ ☐ ☐

VÄRVI JÄNES JUTA HALLIKS JA JÄNES JUSS PRUUNIKS.

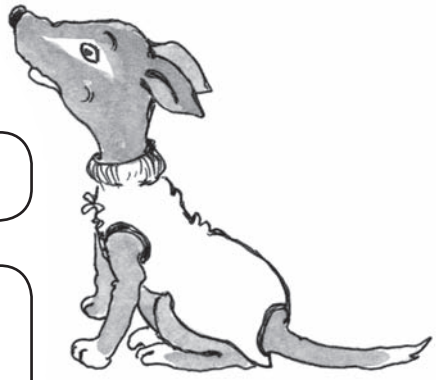

MIS ON KOERA NIMI? **ARVUTA.**

PIIRA JOONEGA VASTUSELE SOBIV TÄHT.

4 – 1	**3 + 2**	**3 + 1**	**5 – 3**
3 = R 5 = M	1 = U 5 = O	2 = R 4 = K	2 = I 3 = E

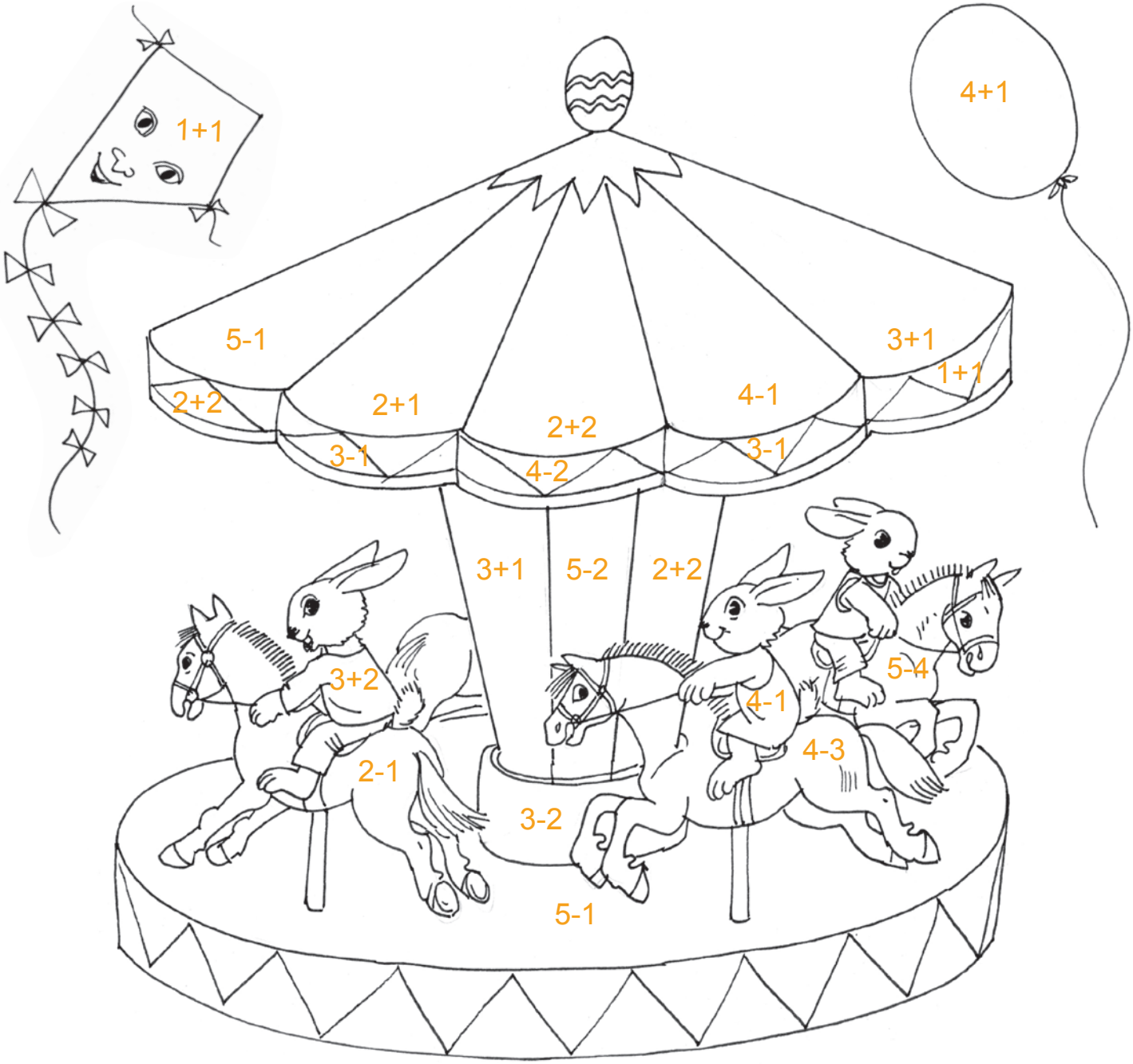

ARVUTA JA VÄRVI.

1 = PRUUN, 2 = KOLLANE, 3 = PUNANE, 4 = SININE, 5 = ROHELINE.

EURO

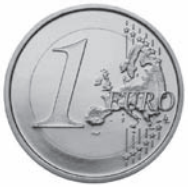

ÜKS EURO

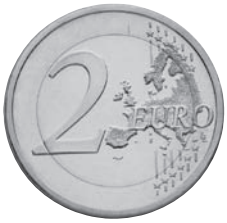

KAKS EUROT

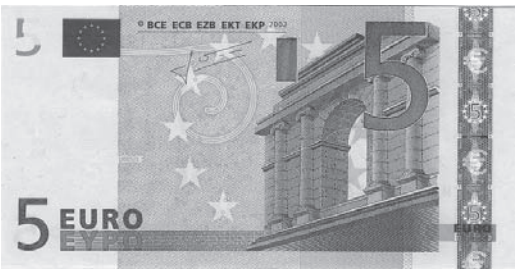

VIIS EUROT

MITU EUROT ON?

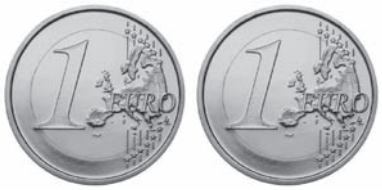

..... EUROT

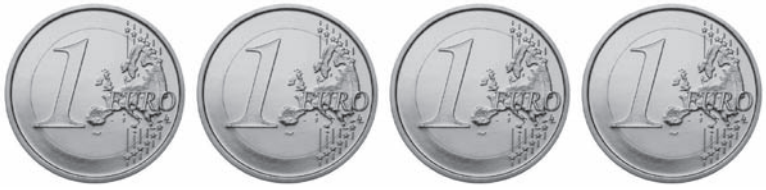

..... EUROT

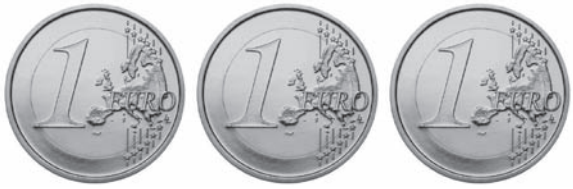

..... EUROT

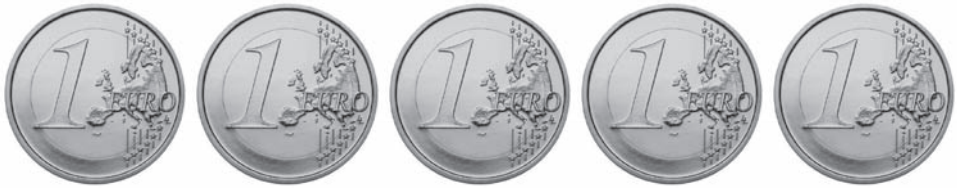

..... EUROT

TÄIDA LÜNGAD.

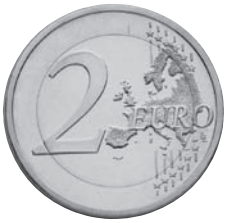

=

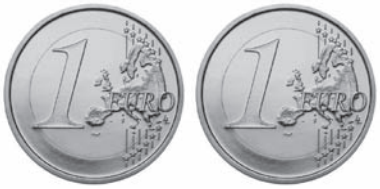

..... EUROT ..... EUROT

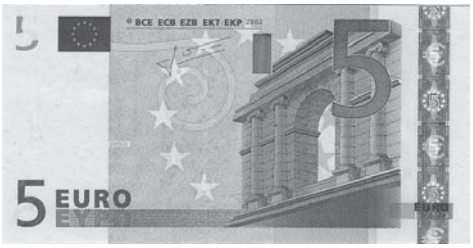

=

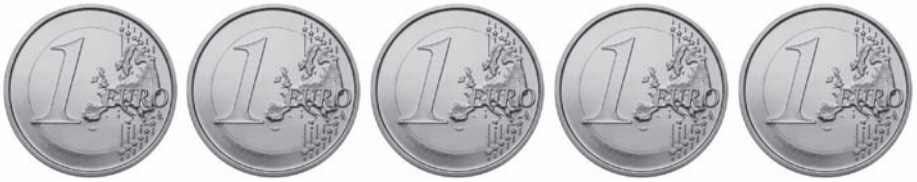

..... EUROT ..... EUROT

MITU EUROT?

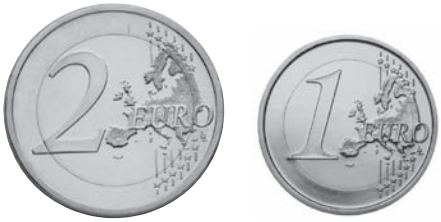

..... EUROT

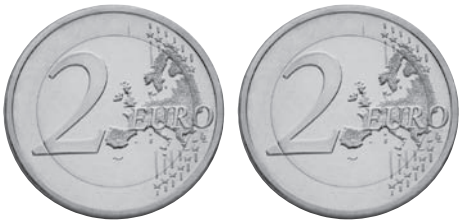

..... EUROT

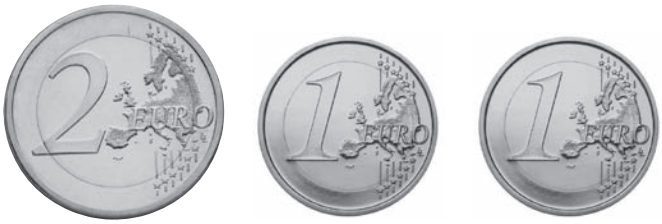

..... EUROT

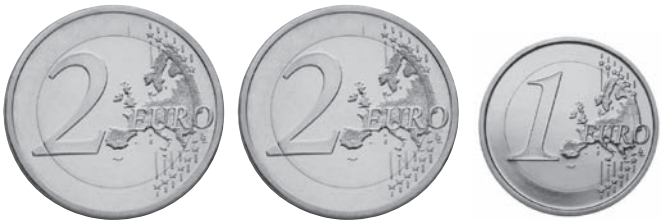

..... EUROT

MITU EUROT ON …

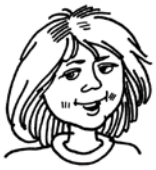

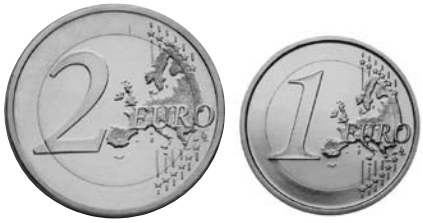

… ANNEL?

…… EUROT

… LAURIL?

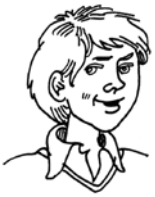

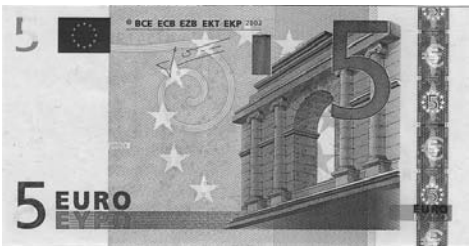

…… EUROT

… LIISIL?

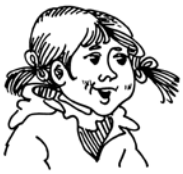

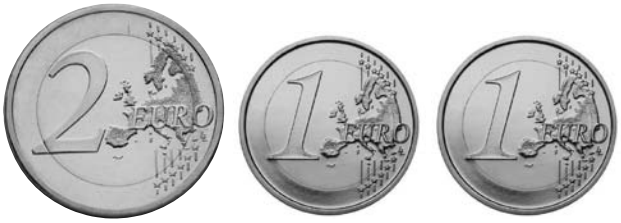

…… EUROT

… KAIEL?

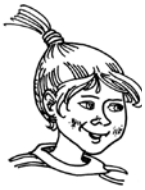

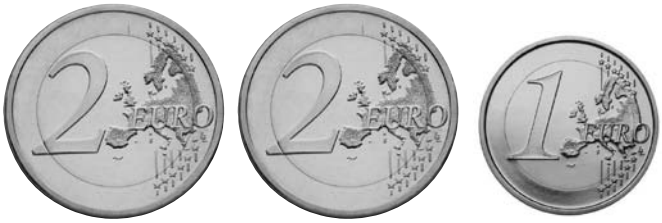

…… EUROT

… MATIL?

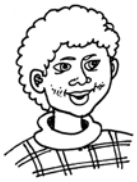

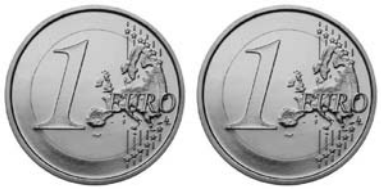

…… EUROT

… SASSIL?

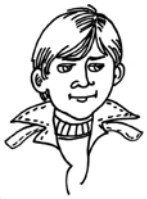

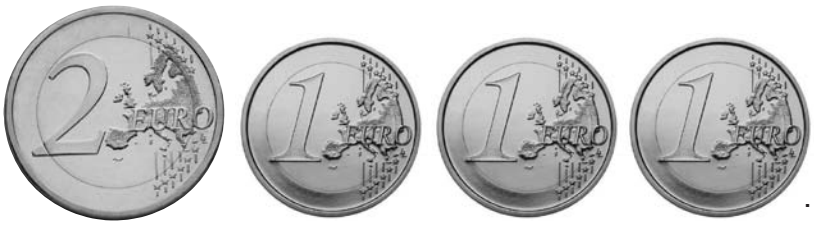

…… EUROT

ERALDA VAJALIK ARV EUROSID JOONE ABIL.

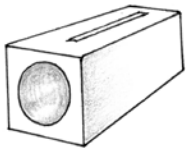

2 EUROT

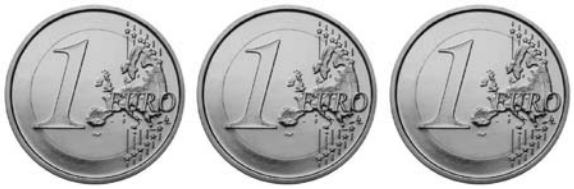

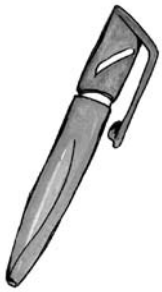

2 EUROT

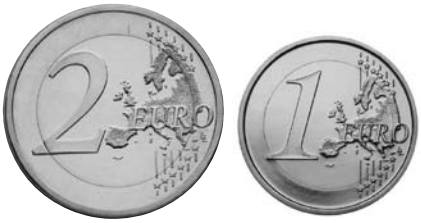

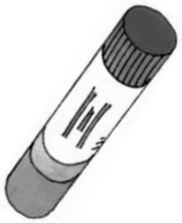

3 EUROT

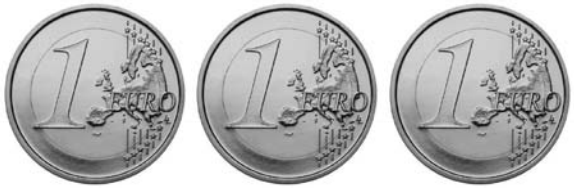

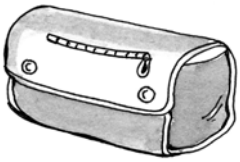

5 EUROT

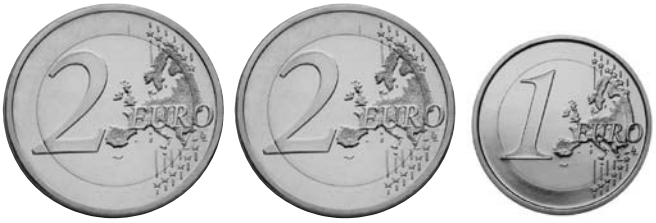

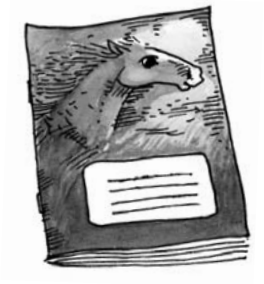

4 EUROT

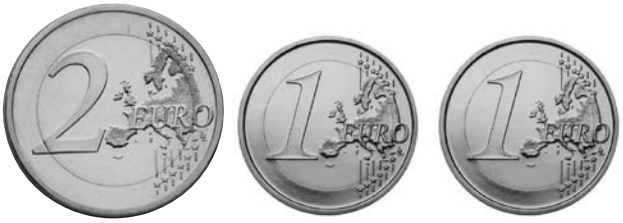

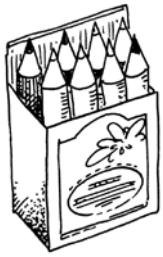

3 EUROT

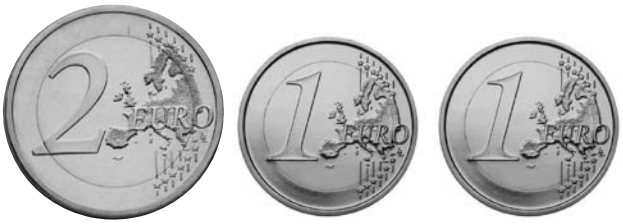

KUI PALJU RAHA ON ...

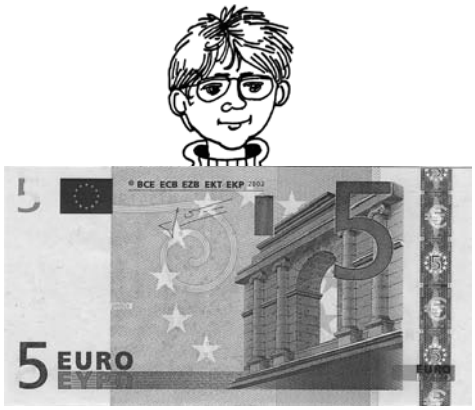

... AINIL?

..... EUROT

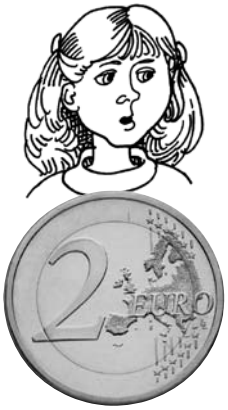

... TIINAL?

..... EUROT

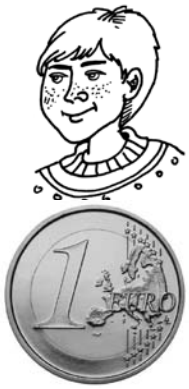

... TARMOL?

..... EURO

KUI PALJU MAKSAB ...

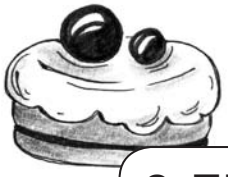

... KOOK?

2 EUROT

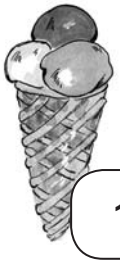

... JÄÄTIS?

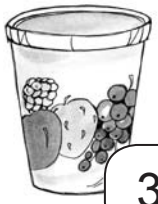

1 EURO

... JOGURT?

3 EUROT

KES SAAB OSTA ...? **PÕHJENDA.**

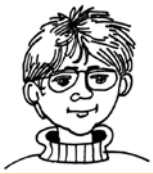	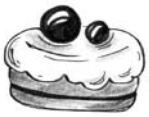	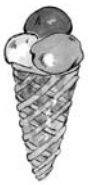	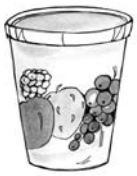
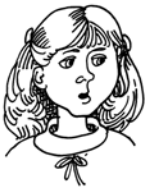	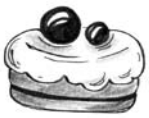	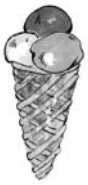	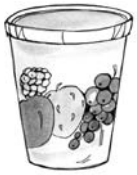
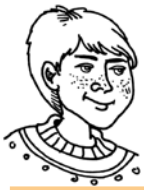	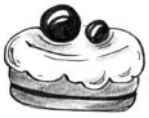	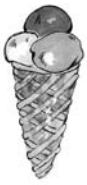	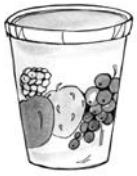

TÕMBA MAHA SEE, MIDA LAPS OSTA EI SAA.

0 NULL

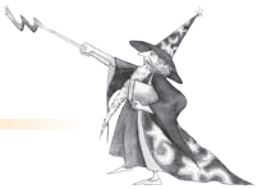

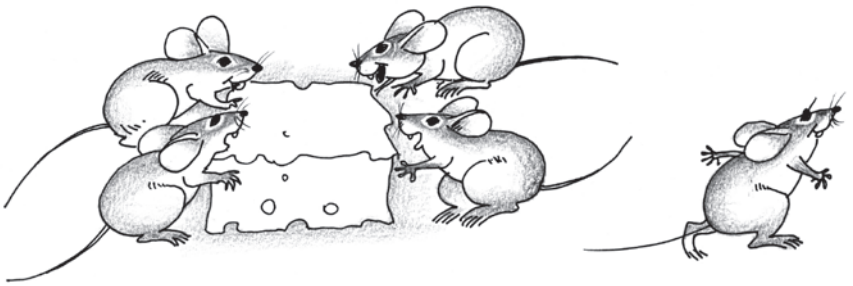	5 – 4 = ☐
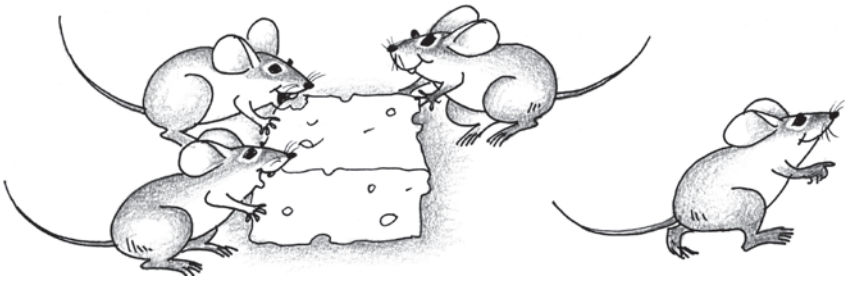	☐ – ☐ = ☐
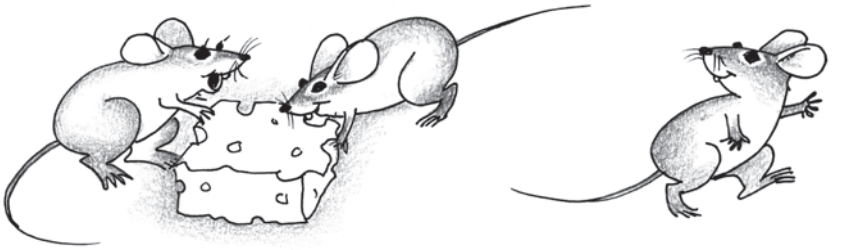	☐ – ☐ = ☐
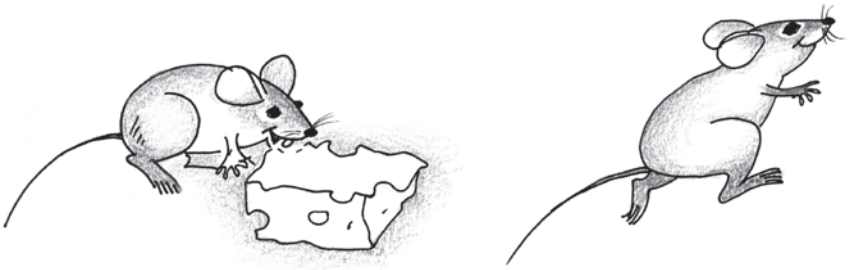	☐ – ☐ = ☐
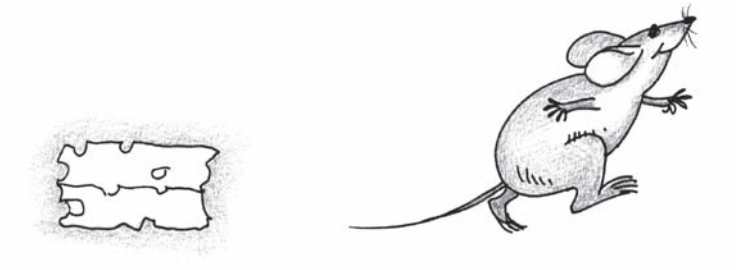	☐ – ☐ = ☐

KIRJUTA PUUDUVAD ARVUD.

VÄRVI PILTIDEL NEED HIIRED, KES JÄÄVAD JUUSTU SÖÖMA.

JÄTKA RIDA.

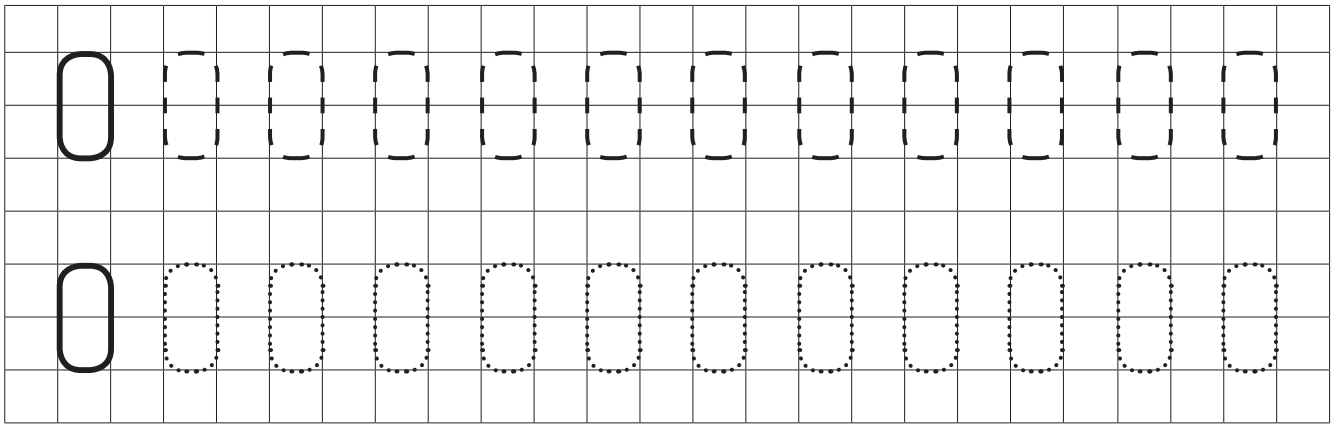

PIIRA HULGAD JOONEGA. **KIRJUTA** PUUDUVAD ARVUD.

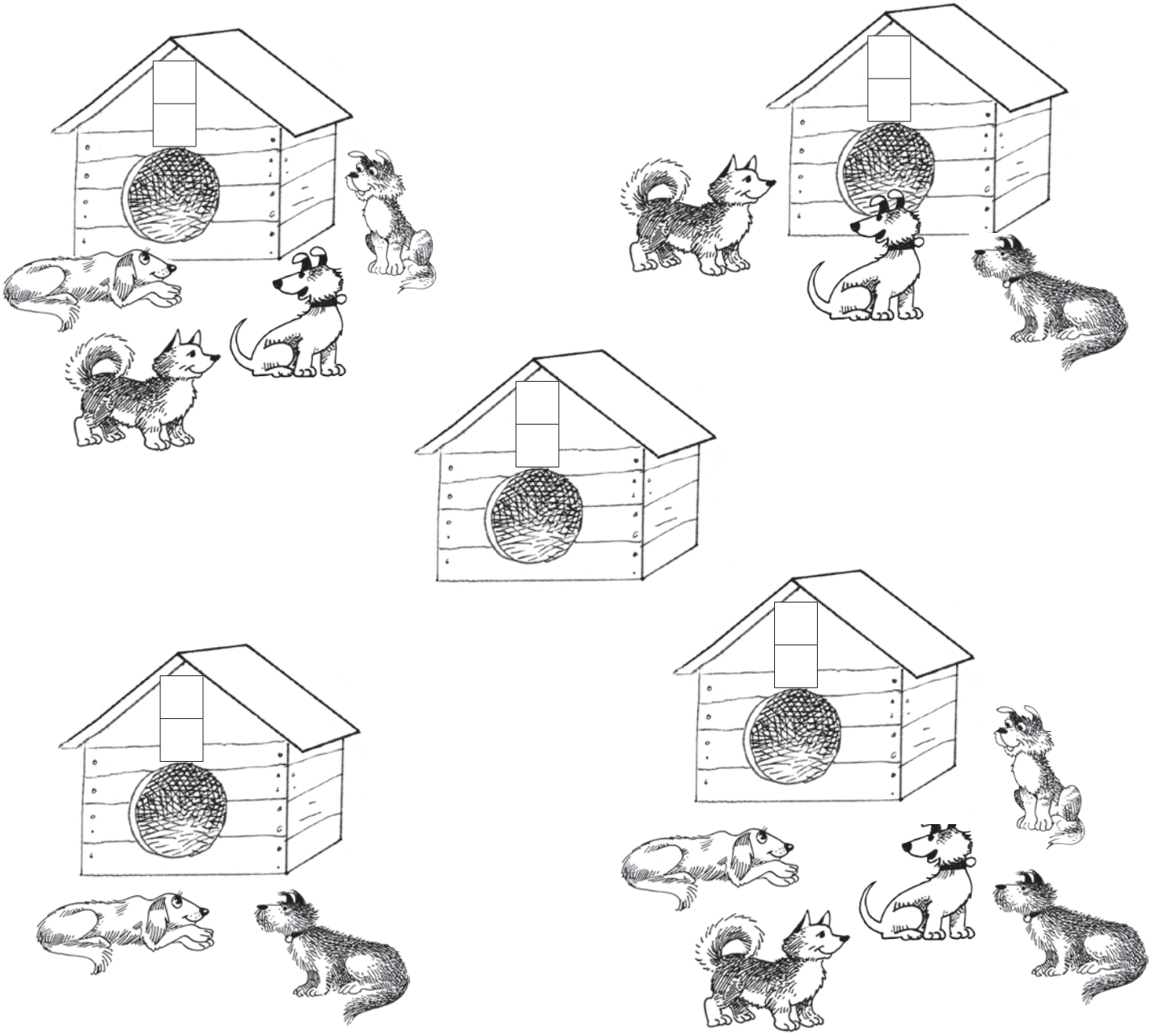

VÕRDLE HULKI JA ARVE. **KIRJUTA** PUUDUVAD ARVUD JA MÄRGID.

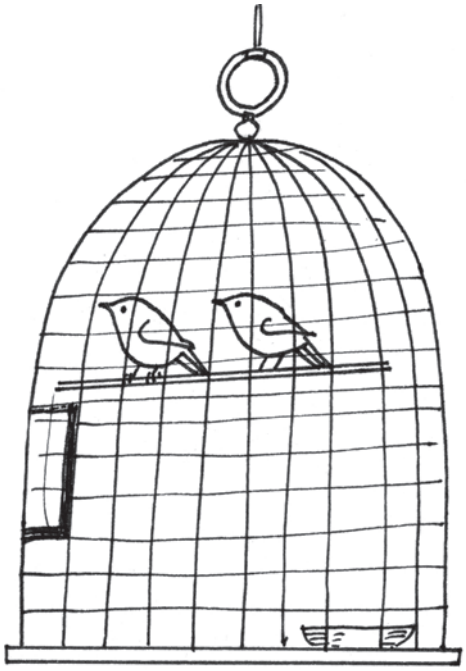

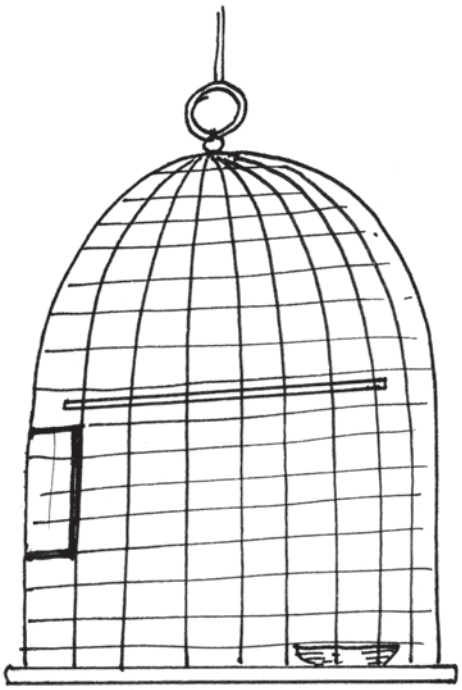

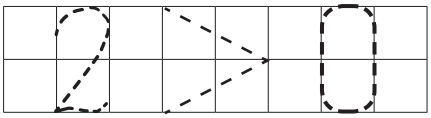

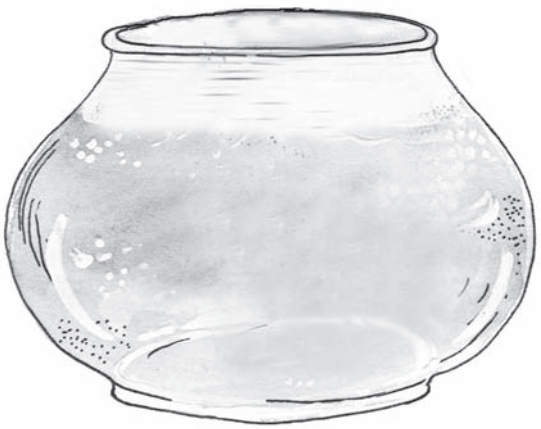

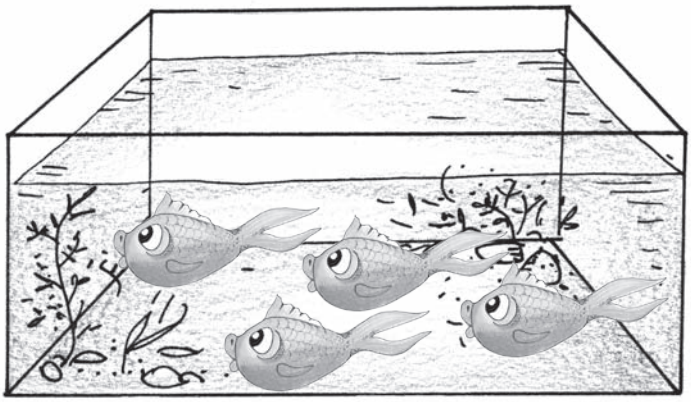

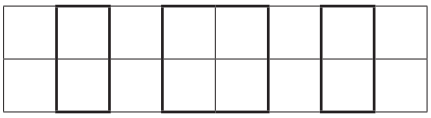

VÄRVI VAJALIK ARV RUUTE. **VÕRDLE** HULKI JA ARVE.

KIRJUTA PUUDUVAD ARVUD JA MÄRGID.

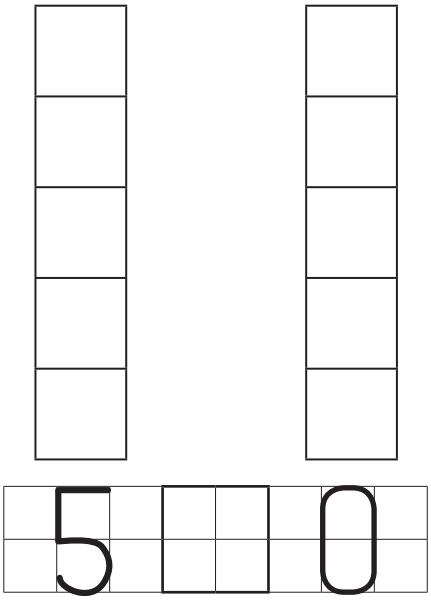

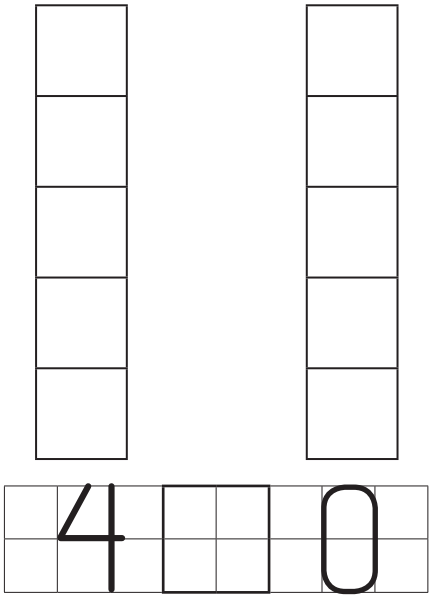

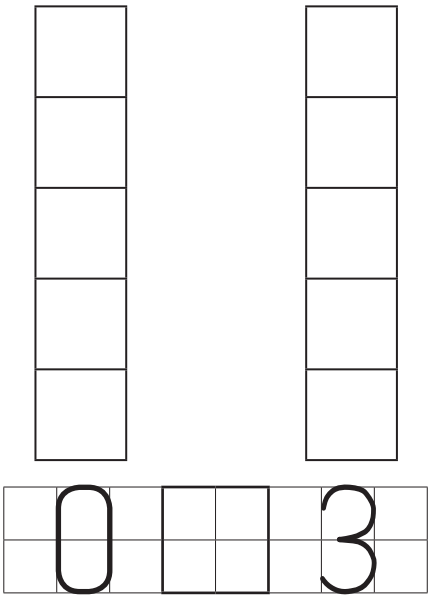

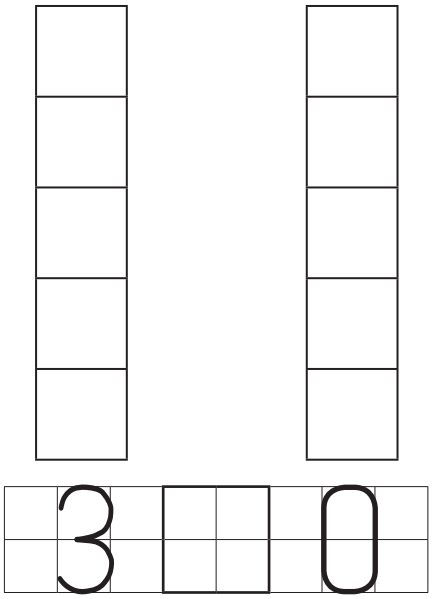

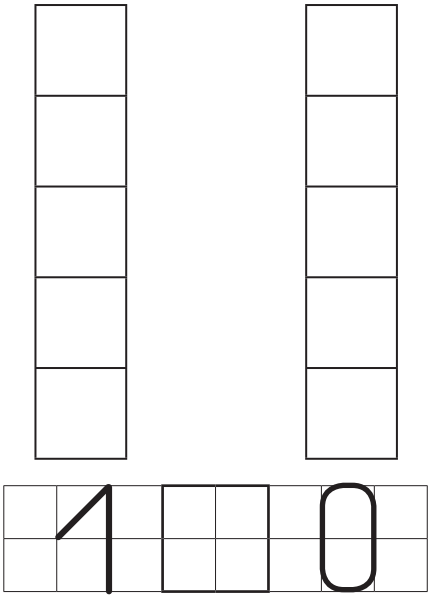

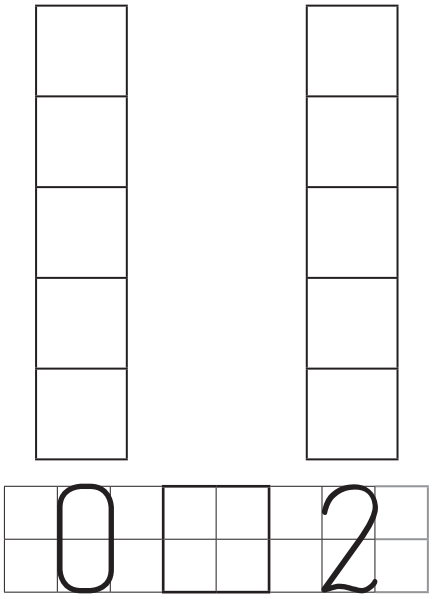

KIRJUTA PUUDUVAD ARVUD. **LOE.**

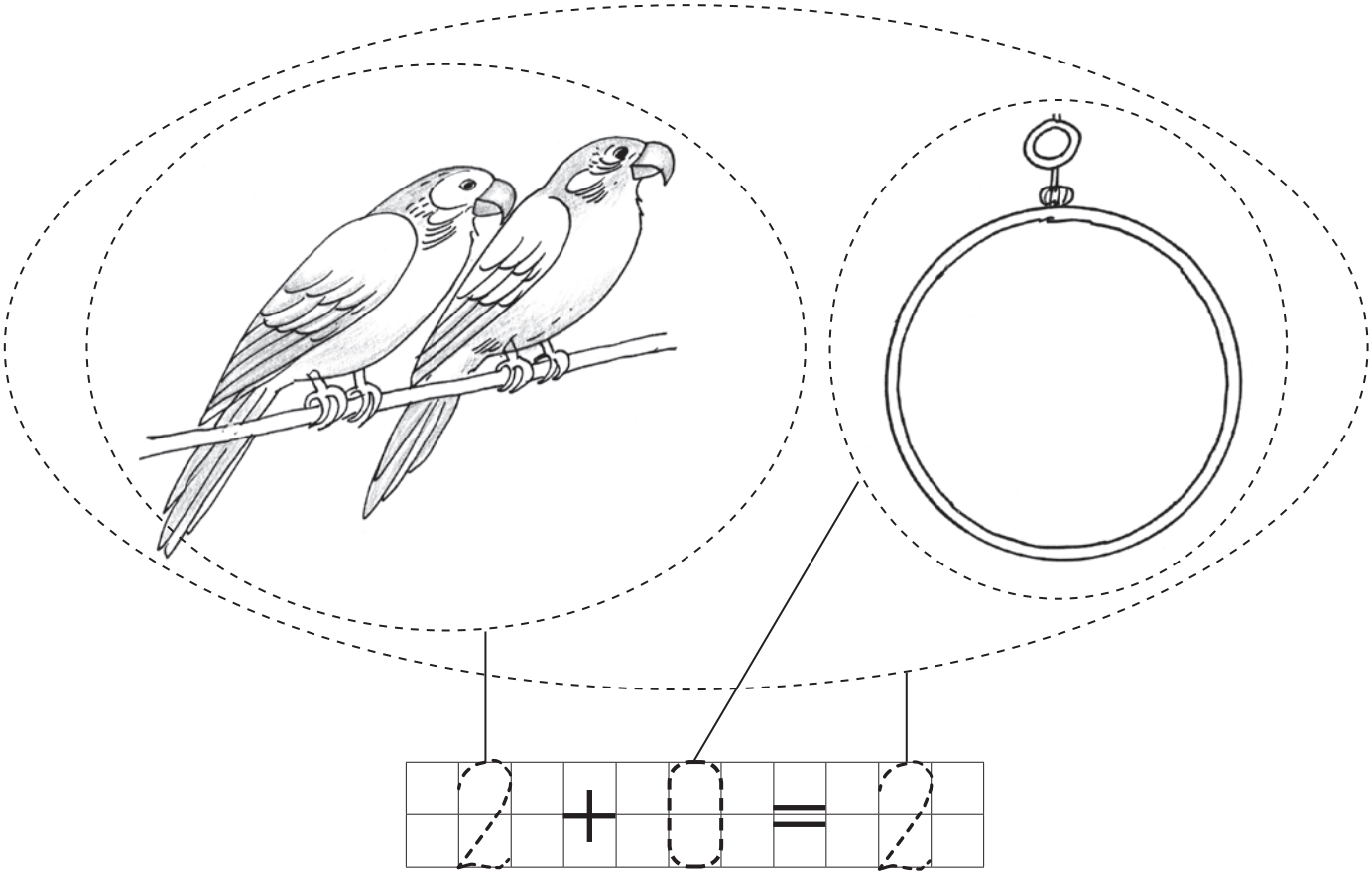

MITU PAPAGOID ISTUB PULGAL?

MITU PAPAGOID ISTUB RÕNGAL?

MITU PAPAGOID ON KOKKU?

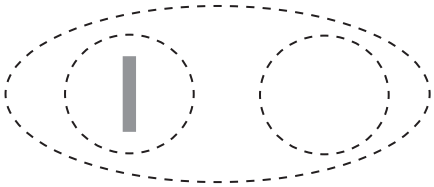

JOONISTA VAJALIK ARV KRIIPSE. **ÜHENDA** HULGAD. **LOE.**

1 + 0 = □

4 + 0 = □

3 + 0 = □

5 + 0 = □

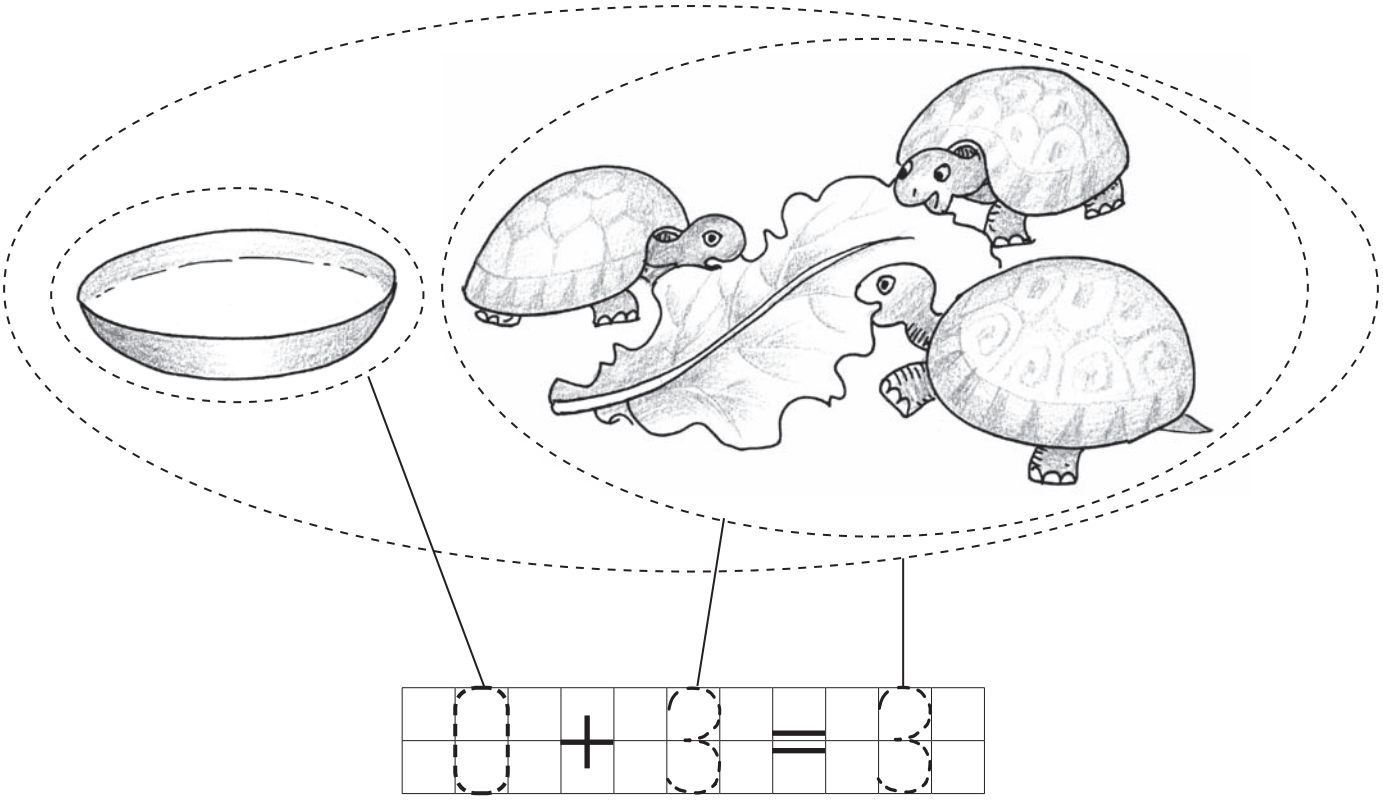

KIRJUTA PUUDUVAD ARVUD. **LOE.**

MITU KILP+KONNA SÖÖB?

MITU KILP+KONNA JOOB?

MITU KILP+KONNA ON KOKKU?

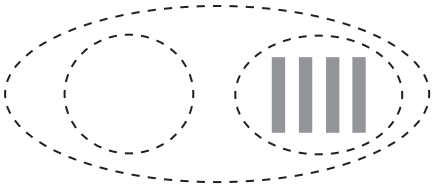

JOONISTA VAJALIK ARV KRIIPSE. **ÜHENDA** HULGAD. **ARVUTA.**

0 + 4 = □

0 + 1 = □

0 + 2 = □

0 + 5 = □

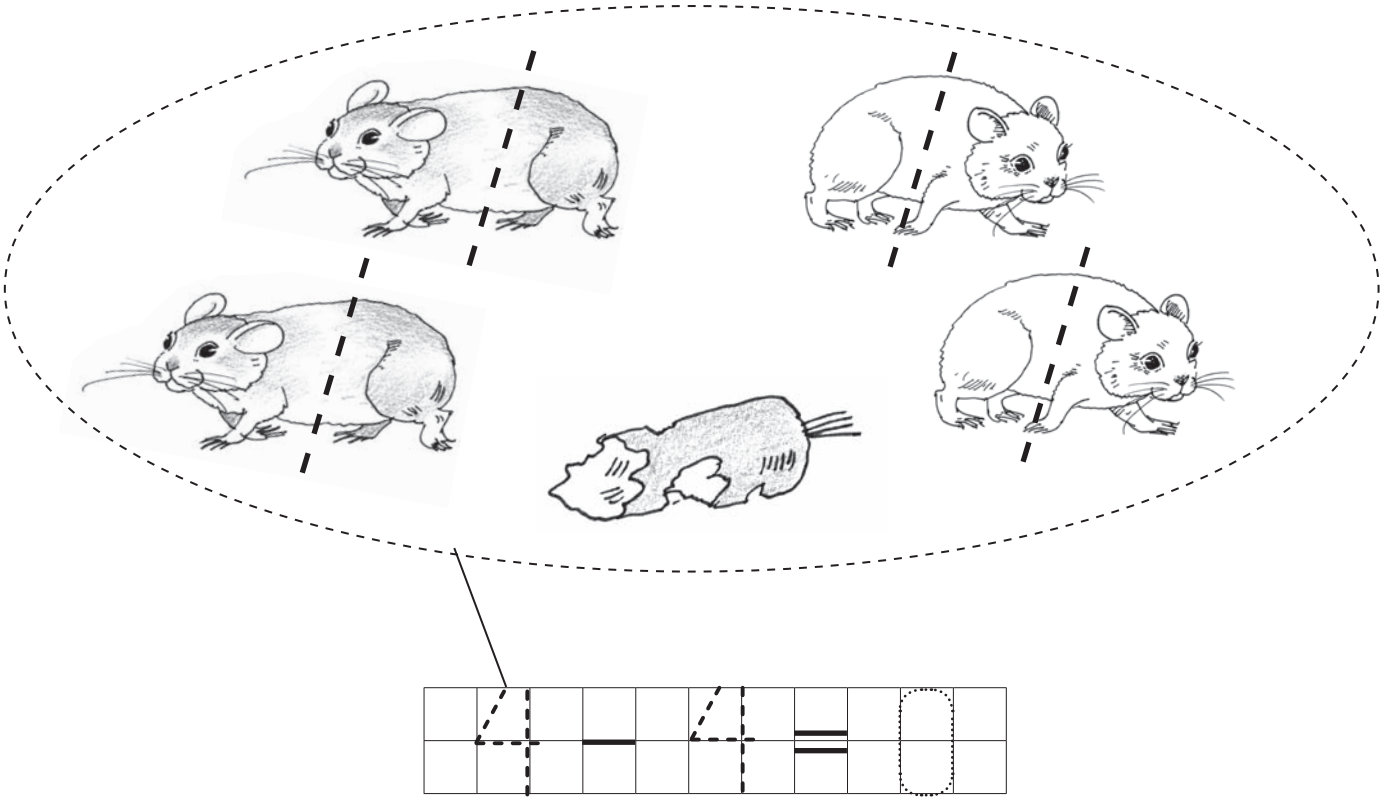

KIRJUTA PILDI JÄRGI LAHUTAMIS+ÜLESANNE. **LOE.**

MITU HAMSTRIT OLI?

MITU HAMSTRIT LÄHEB ÄRA?

MITU HAMSTRIT JÄÄB JÄRELE?

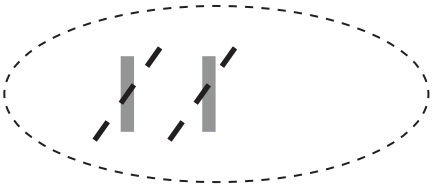

JOONISTA VAJALIK ARV KRIIPSE. **ARVUTA.**

2 – 2 = □

5 – 5 = □

3 – 3 = □

1 – 1 = □

KIRJUTA ÜLESANNE VIHIKUSSE. **ARVUTA.**

2 + 0	0 + 5
4 – 4	1 – 1
0 + 3	4 + 0
5 – 5	2 – 2

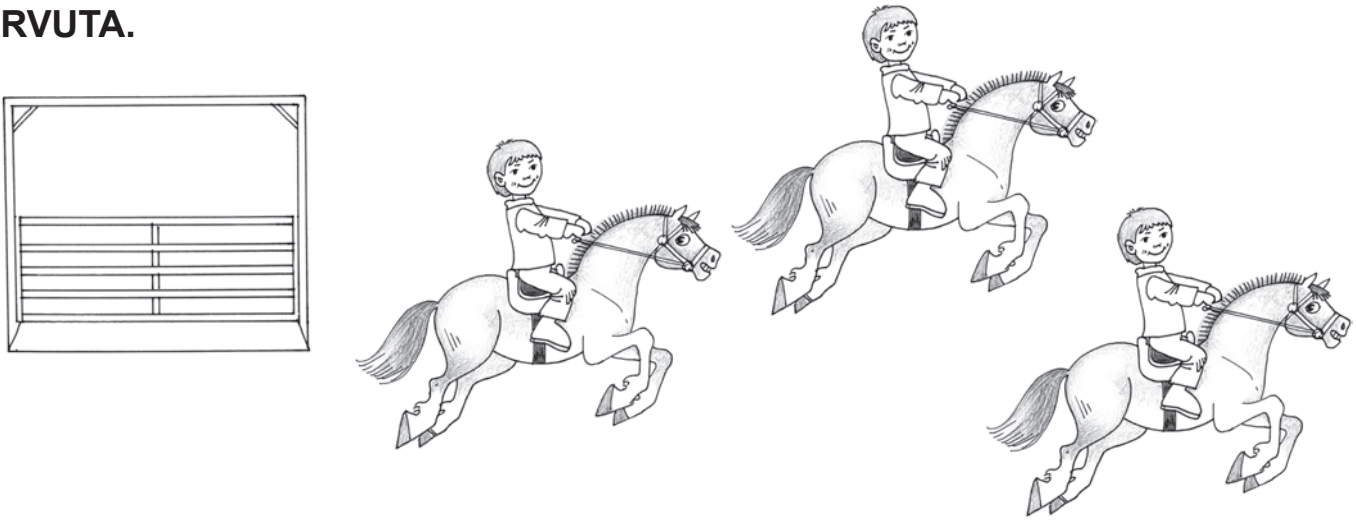

KOOSTA PILDI JÄRGI ÜLESANNE. **KIRJUTA** PUUDUVAD ARVUD. **ARVUTA.**

	□		–		□		=		□	
	□		–		□		=		□	

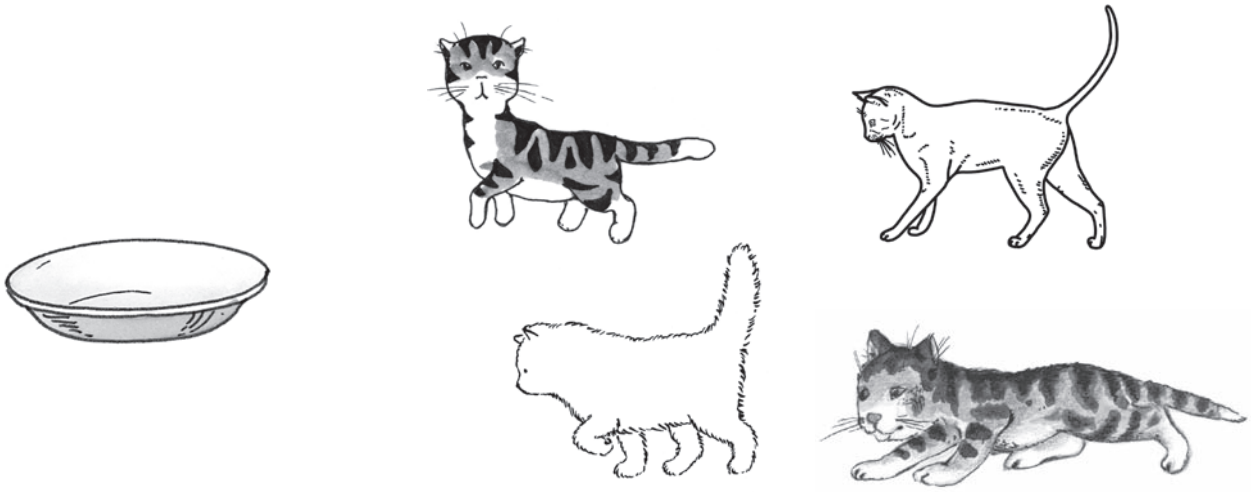

	□		+		□		=		□	
	□		+		□		=		□	

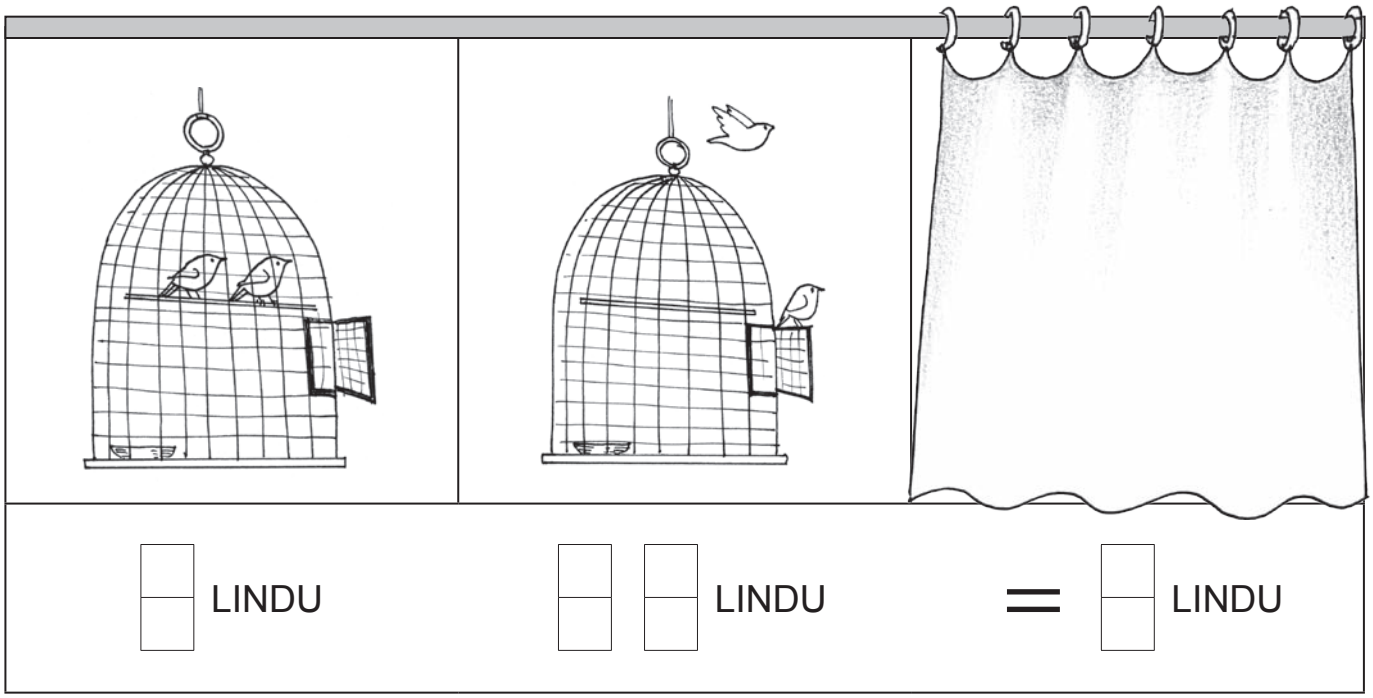

OLI _____ . _____ LENDAB ÄRA. MITU _____ ?

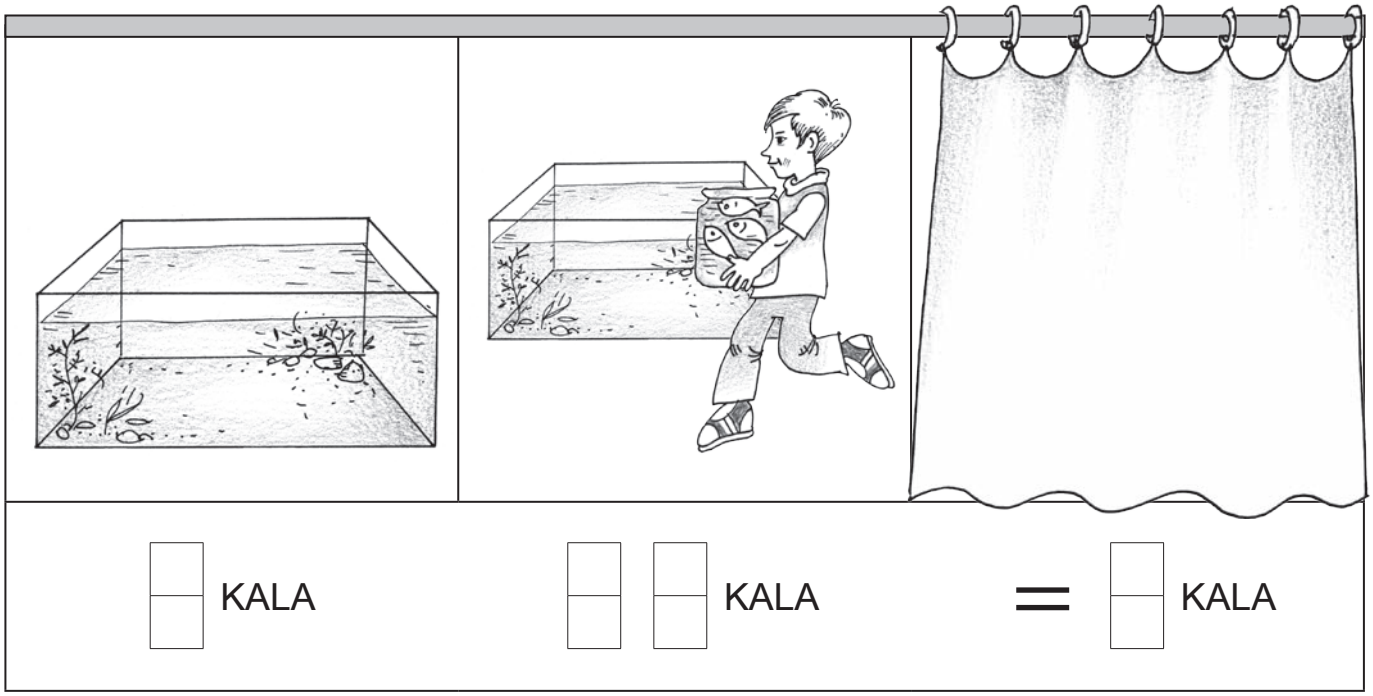

OLI _____ . _____ PANEB JUURDE _____ . MITU _____ ?

KOOSTA PILTIDE JÄRGI TEKST+ÜLESANNE. **KIRJUTA** ÜLESANDE LAHENDUS. **ÜTLE** ÜLESANDE ANDMED, KÜSIMUS JA VASTUS.

SISUKORD

ARV JA NUMBER **1** 3

ARV JA NUMBER **2** 7

MITMES? 16

MITU? MITMES? 17

ARV JA NUMBER **3** 19

MITMES? 39

MITU? MITMES? 40

ARV JA NUMBER **4** 44

MITU? MITMES? 57

KEVAD SUVI SÜGIS TALV 59

ARV JA NUMBER **5** 73

MITU? MITMES? 85

EURO 112

ARV JA NUMBER **0** 117

Euroopa Liit
Euroopa Sotsiaalfond

Eesti tuleviku heaks

Hariduslike erivajadustega
õpilaste õppevara arendamine

ISBN 978-9949-513-69-7
9 789949 513697